Time & Money

Math

1st GRADE

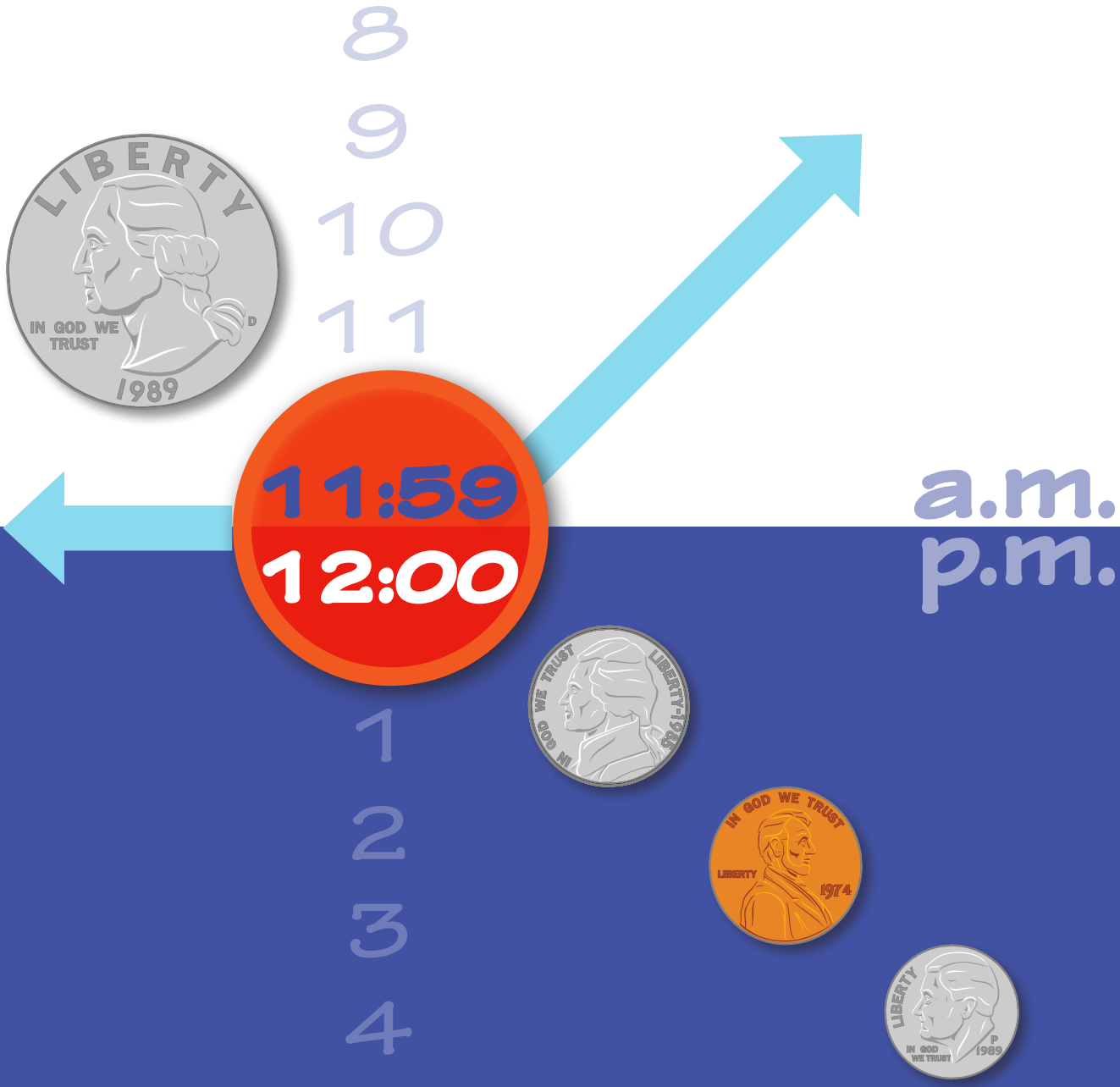

education.com

Table of Contents

Time and Money Math

Match the Clock #1
Showtime!
Tick-tock
Match the Clock #2
Draw the Correct Time #1
Draw the Correct Time #2
Draw the Correct Time #3
Digital Watch
A.M. or P.M.
The Penny
The Dime
The Nickel
The Quarter
Pennies and Cents
Dimes and Cents
Quarters and Cents
Counting Money #1
Counting Money #2
Shopping with Quarters
Money in the Bank #1
Money in the Bank #2
Money in the Bank #3
Fruit Stand
Farmers Market

Certificate of Completion

Want more workbooks? Join Education.com Plus to save time and money.
http://www.education.com/education-plus/

Copyright © 2012 Education.com. All Rights Reserved

Match the Clock

Draw a line to connect the matching times.

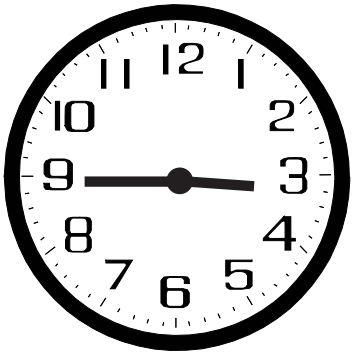

11:30

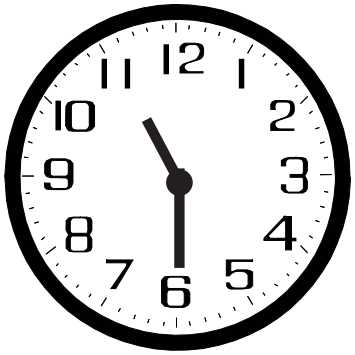

5:15

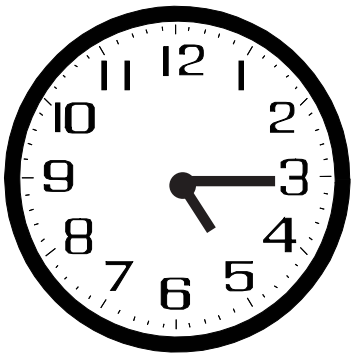

9:15

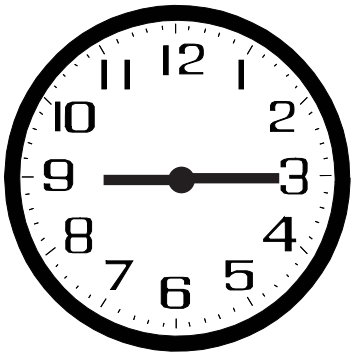

3:45

Copyright 2008-2009 Education.com

Created by : education.com
www.education.com/worksheets

Showtime!

Draw in the hands of the clock to show the time written below it.

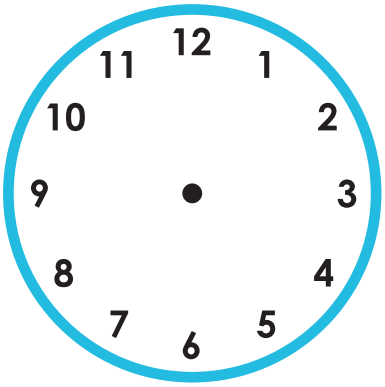

3:00

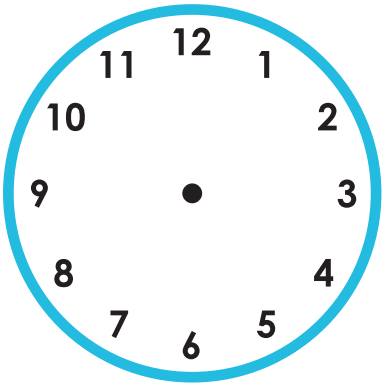

7:00

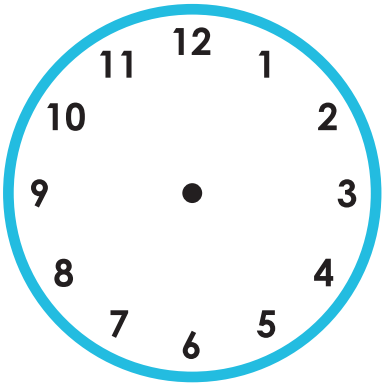

10:00

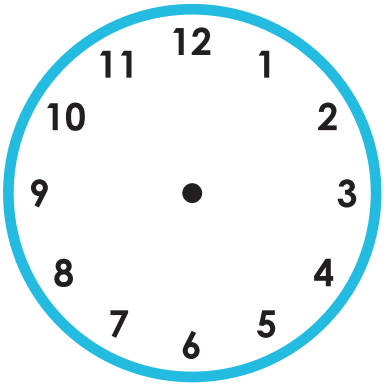

5:00

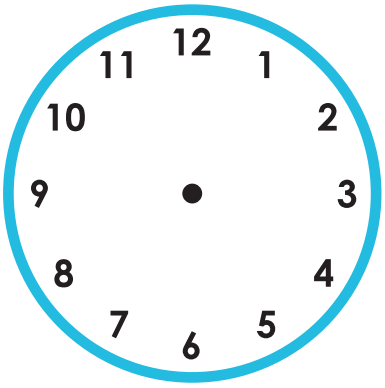

8:00

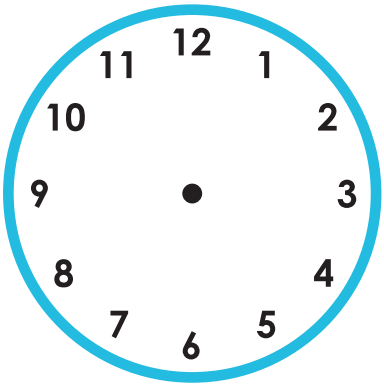

2:00

Copyright 2008-2009 Education.com

Created by : education.com
www.education.com/worksheets

Tick-tock

Below each clock, write the time the clock shows.

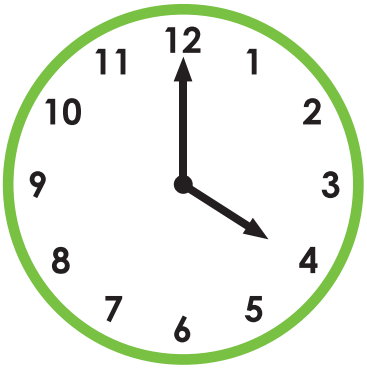

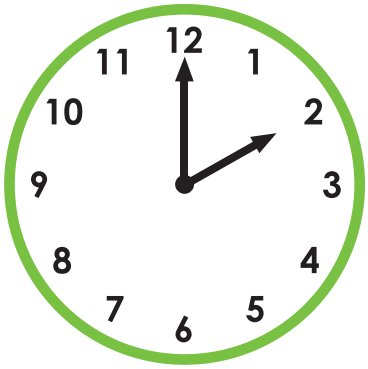

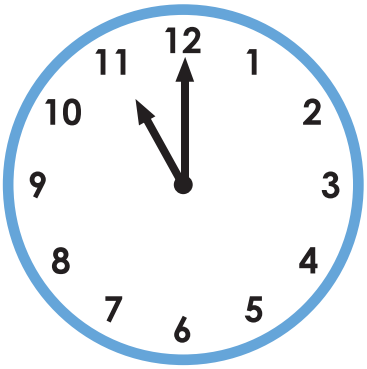

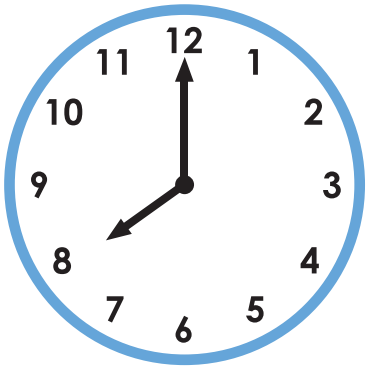

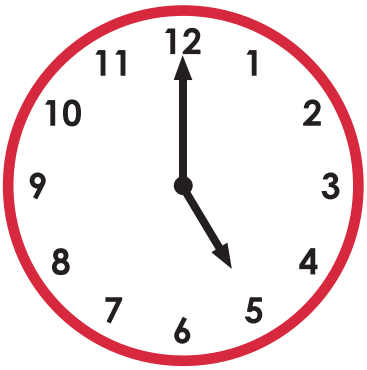

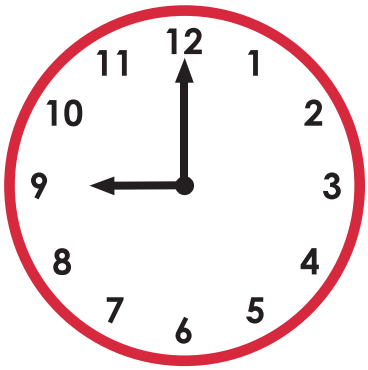

Copyright 2008-2009 Education.com

Created by : education.com
www.education.com/worksheets

Match the Clock

Draw a line to connect the matching times.

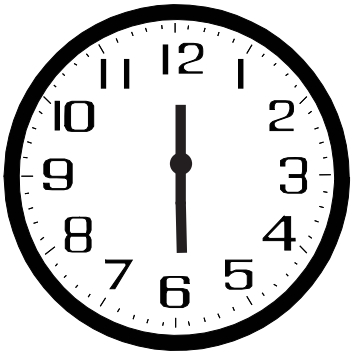

4:15

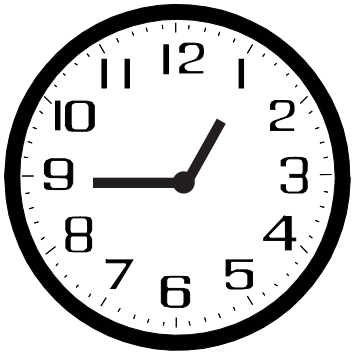

12:30

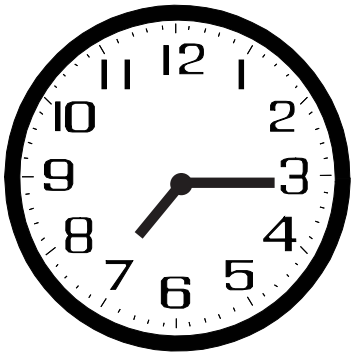

7:15

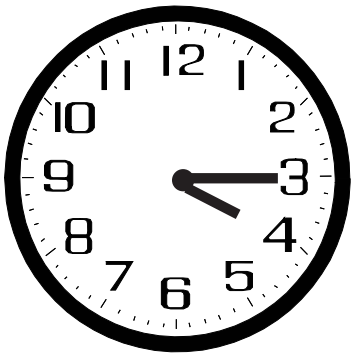

1:45

Copyright 2008-2009 Education.com

Created by : education.com
www.education.com/worksheets

Draw the Correct Time

Draw the hands on each clock to express the time shown below it.

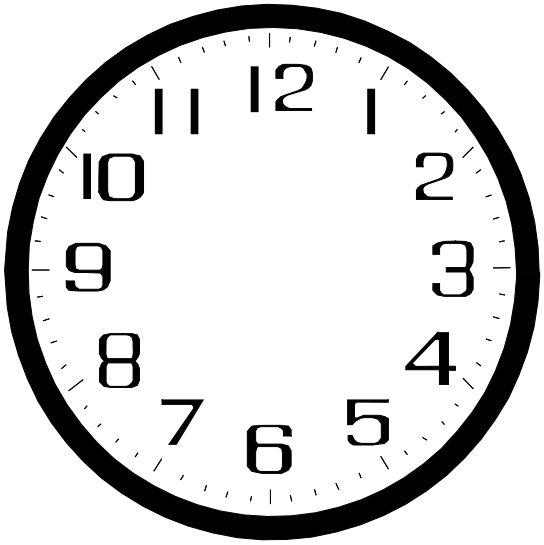

8:45

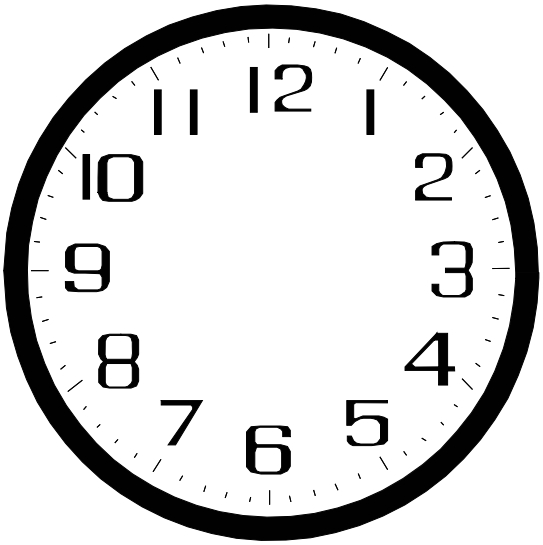

6:30

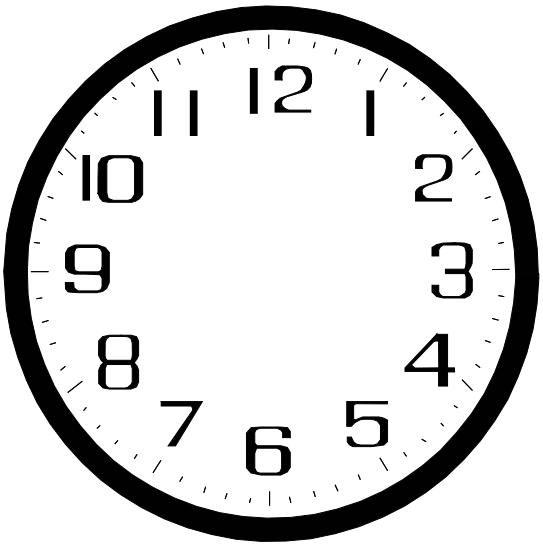

3:15

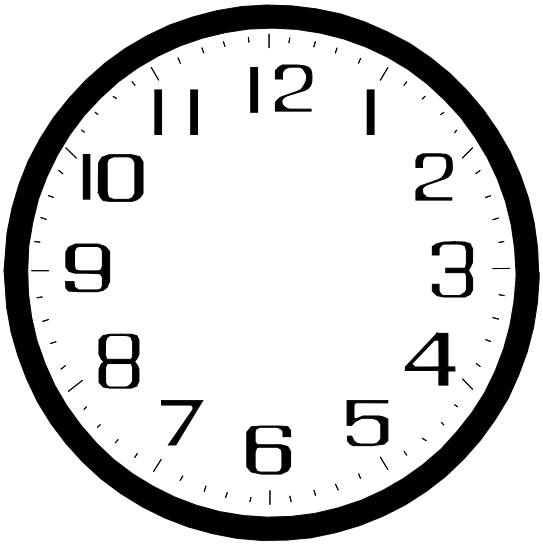

1:45

Copyright 2008-2009 Education.com

Created by : education.com
www.education.com/worksheets

Draw the Correct Time

Draw the hands on each clock to express the time shown below it.

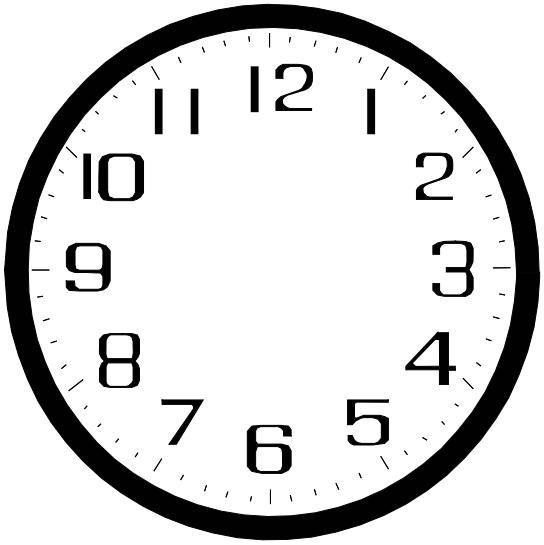

12:15

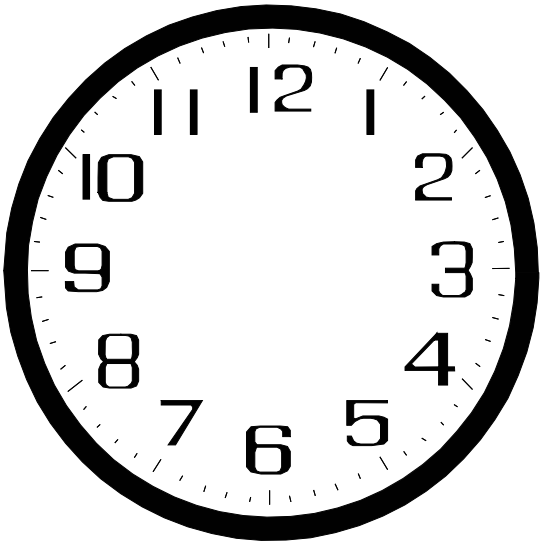

2:45

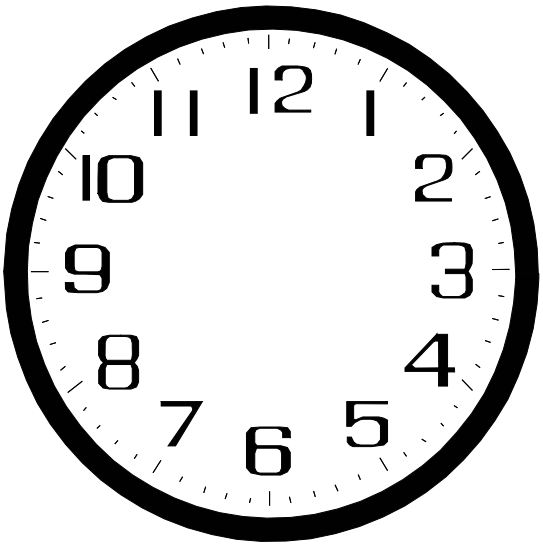

5:30

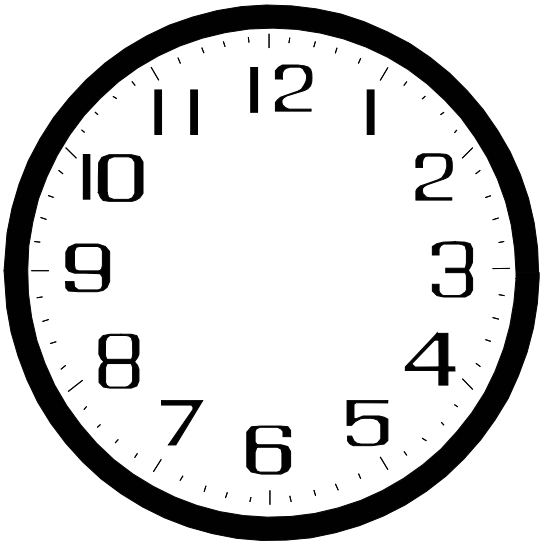

11:45

Created by : education.com
www.education.com/worksheets

Copyright 2008-2009 Education.com

Draw the Correct Time

Draw the hands on each clock to express the time shown below it.

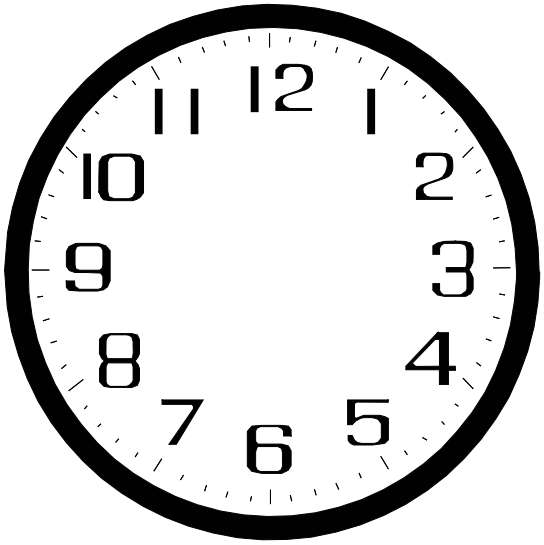

10:30

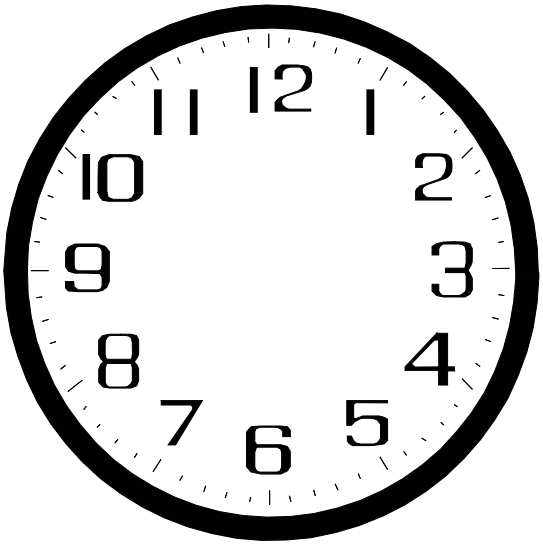

7:45

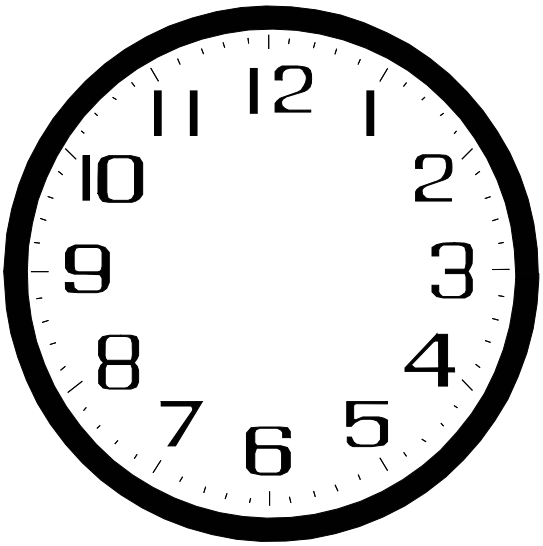

9:15

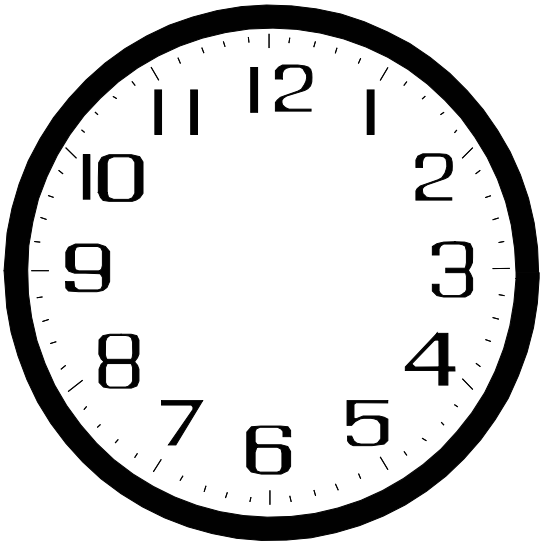

4:00

Created by : education.com
www.education.com/worksheets

Copyright 2008-2009 Education.com

1st Grade

Math

Time

Digital Watch

Read the time on the analog watch and write it in digital form.
See the example below.

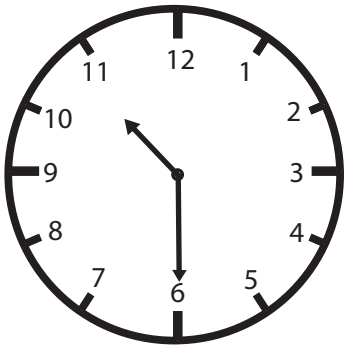

10 : 30

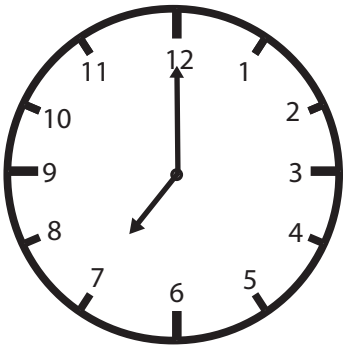

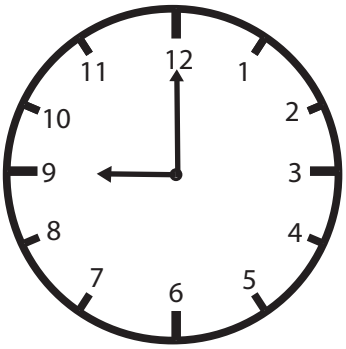

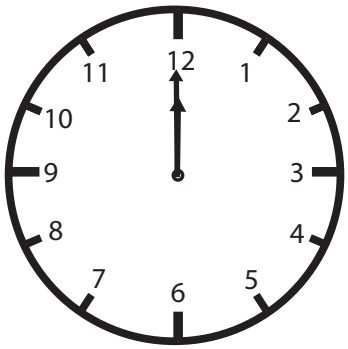

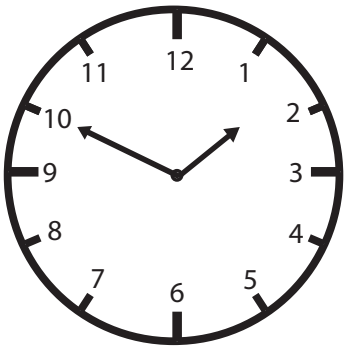

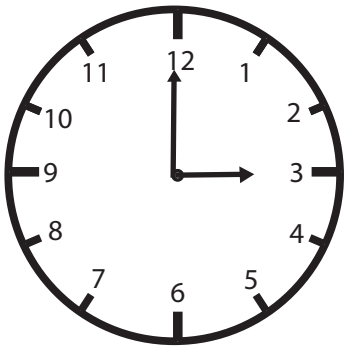

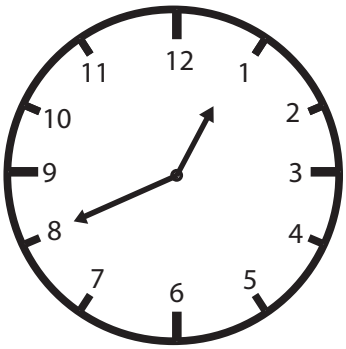

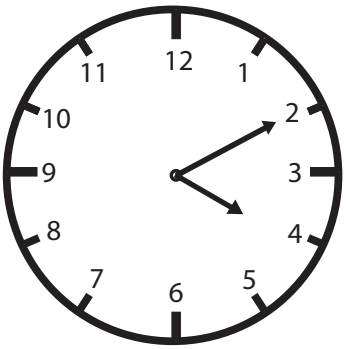

education.com Copyright © 2010-2011 by Education.com

1st Grade

Math

Time

a.m. Or p.m.

a.m. means "before midday" (12 o'clock at night to 12 o'clock noon).
p.m. means "after midday" (12 o'clock noon to 12 o'clock at night).
Read the sentences and write whether the events happened in the a.m. or p.m. See the example.

		Answer
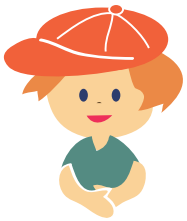	Tylor goes to school at 7 o'clock every morning.	a.m.
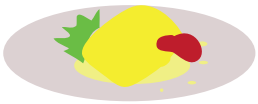	At 9 o'clock. Neil fried scramble eggs for his breakfast.	
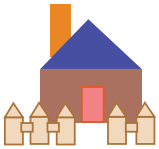	We come back from school in the afternoon.	
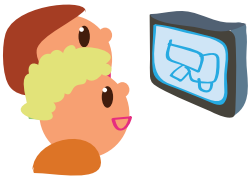	We watch television after dinner every day.	
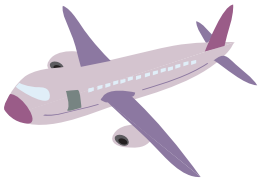	The plane will take off before noon.	
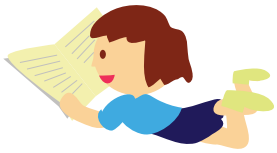	I love bedtime stories.	
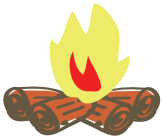	What about a campfire?	

education.com Copyright © 2010-2011 by Education.com

The Penny

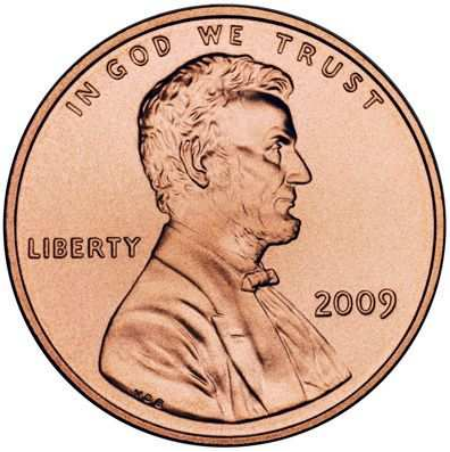

The penny is called 1¢, 1 cent, or one cent. Abraham Lincoln was our 16th President and he is on the front of the penny.

Trace the word below.

penny penny penny

Count and add up all of the coins.

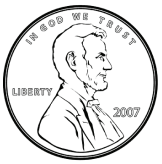

= _____¢

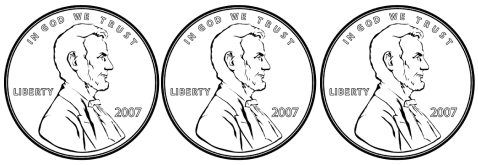

= _____¢

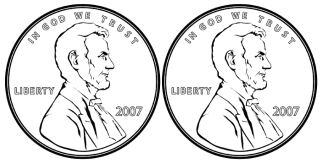

= _____¢

Color the penny.

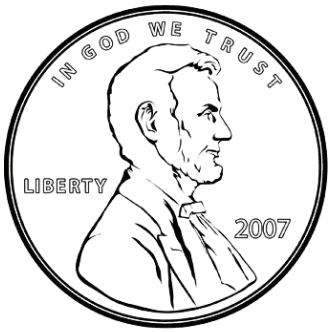

front

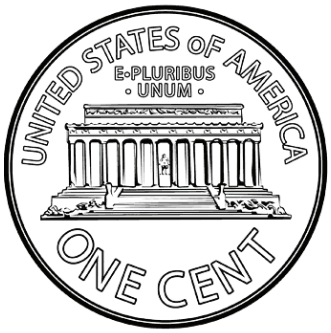

back

education.com Copyright © 2010-2011 by Education.com

The Dime

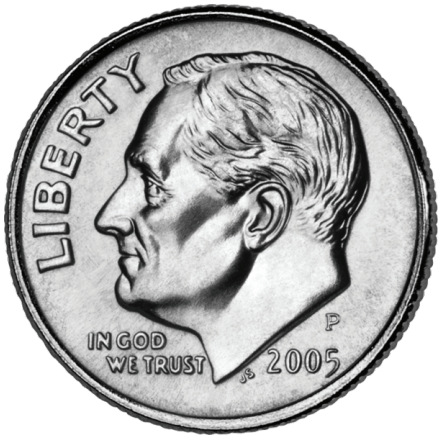

The dime is called 10¢, 10 cents, or ten cents. Franklin Roosevelt was our 32nd President and he is on the front of the dime.

Trace the word below.

dime dime dime

Count and add up all of the coins.

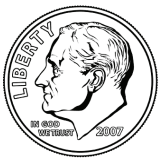

= _____¢

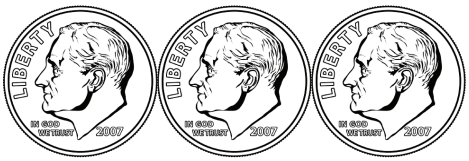

= _____¢

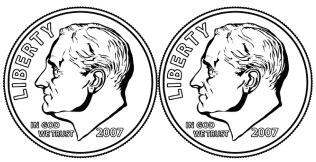

= _____¢

Color the dime.

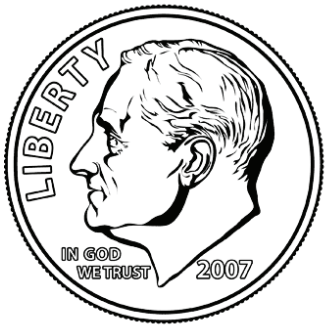

front

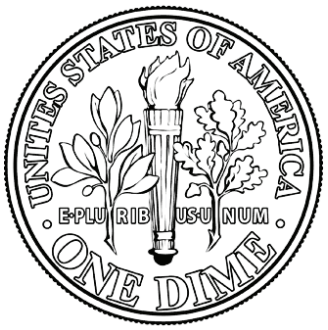

back

education.com Copyright © 2010-2011 by Education.com

The Nickel

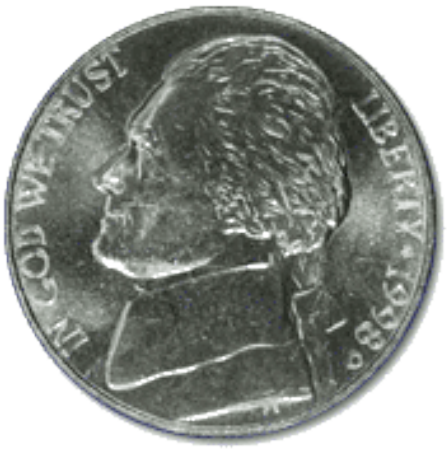

The nickel is called 5¢, 5 cents, or five cents. Thomas Jefferson was our 3rd President and he is on the front of the nickel.

Trace the words below.

nickel nickel nickel

Count and add up all of the coins.

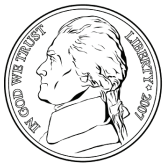

= _____ ¢

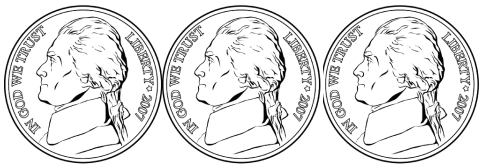

= _____ ¢

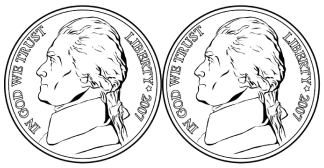

= _____ ¢

Color the nickel.

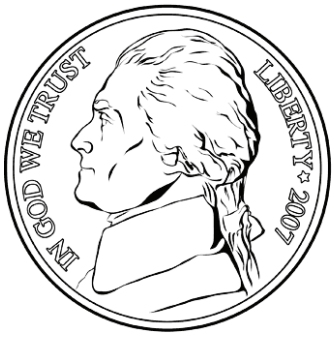

front

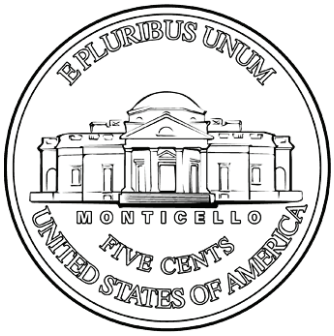

back

education.com Copyright © 2010-2011 by Education.com

The Quarter

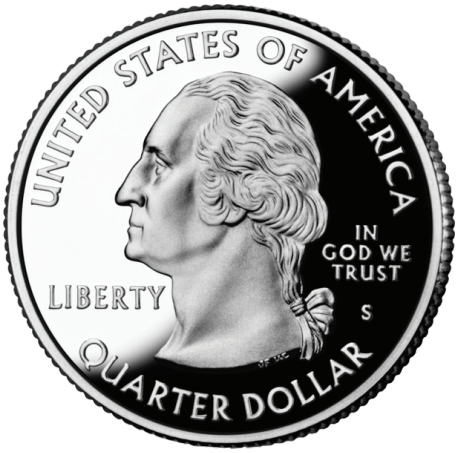

The quarter is called 25¢, 25 cents, or twenty five cents. George Washington was our 1st President and he is on the front of the quarter.

Trace the word below.

quarter quarter

Count and add up all of the coins.

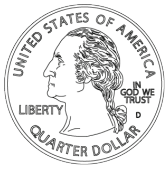

= _____¢

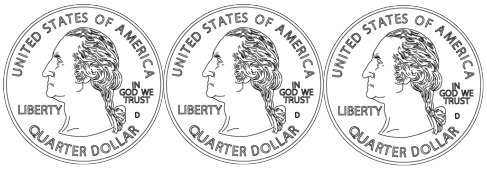

= _____¢

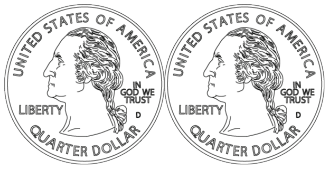

= _____¢

Color the quarter.

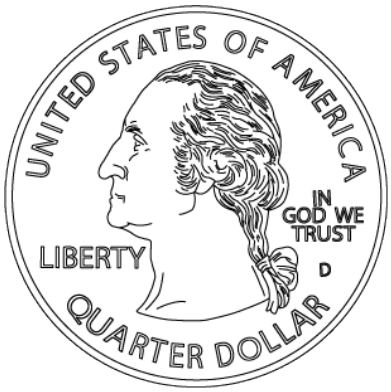

front

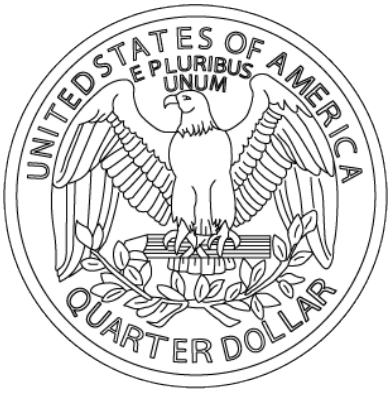

back

education.com Copyright © 2010-2011 by Education.com

Pennies and Cents

1 PENNY is the same as **1 CENT.**

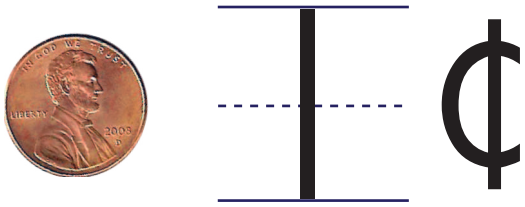

Count the **PENNIES** and write the number of **CENTS** on each line.

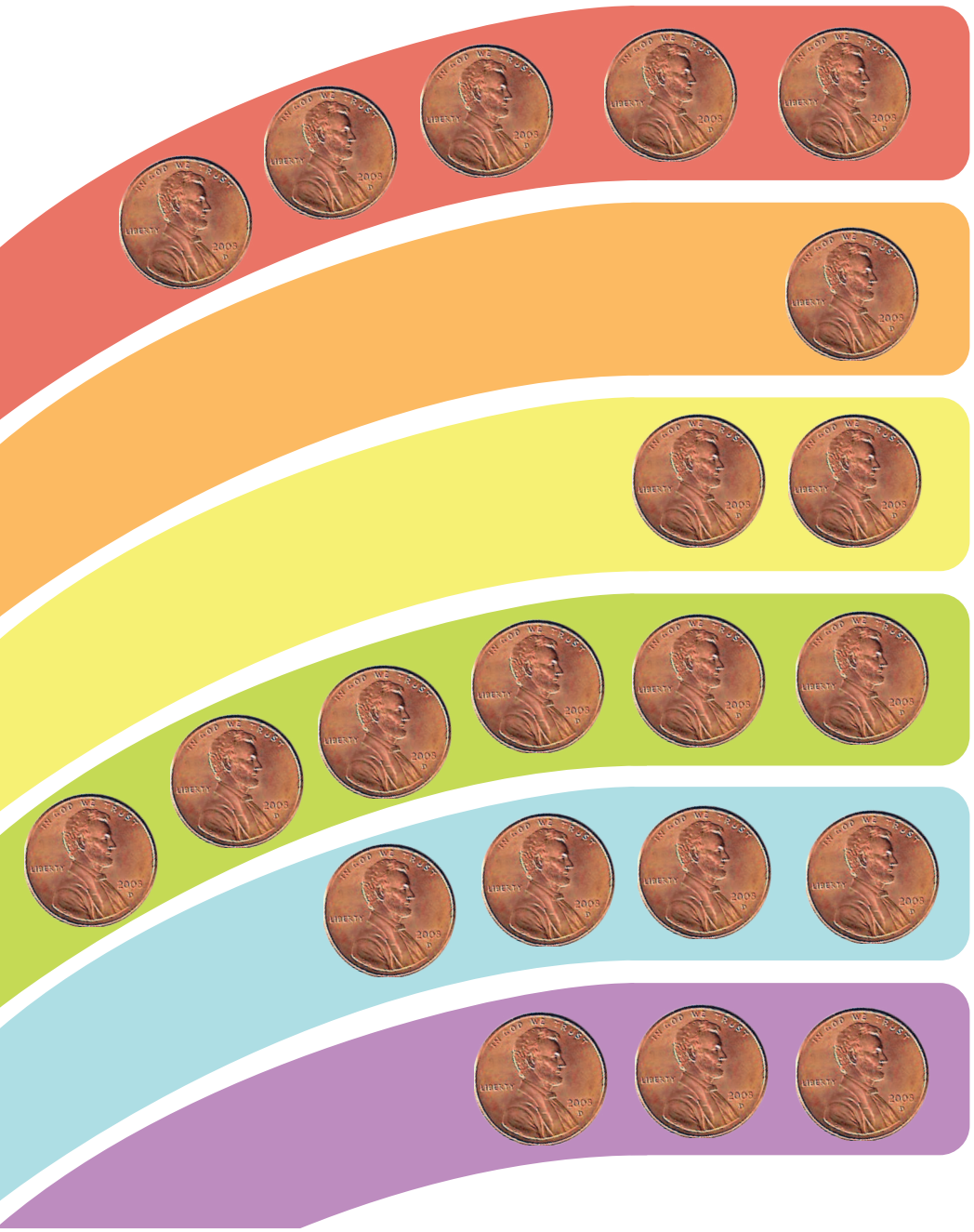

_____ ¢

_____ ¢

_____ ¢

_____ ¢

_____ ¢

_____ ¢

Copyright 2008-2009 Education.com

Created by : education.com
www.education.com/worksheets

Dimes and Cents

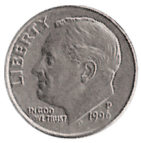

1 DIME is the same as **10 CENTS.**

10¢

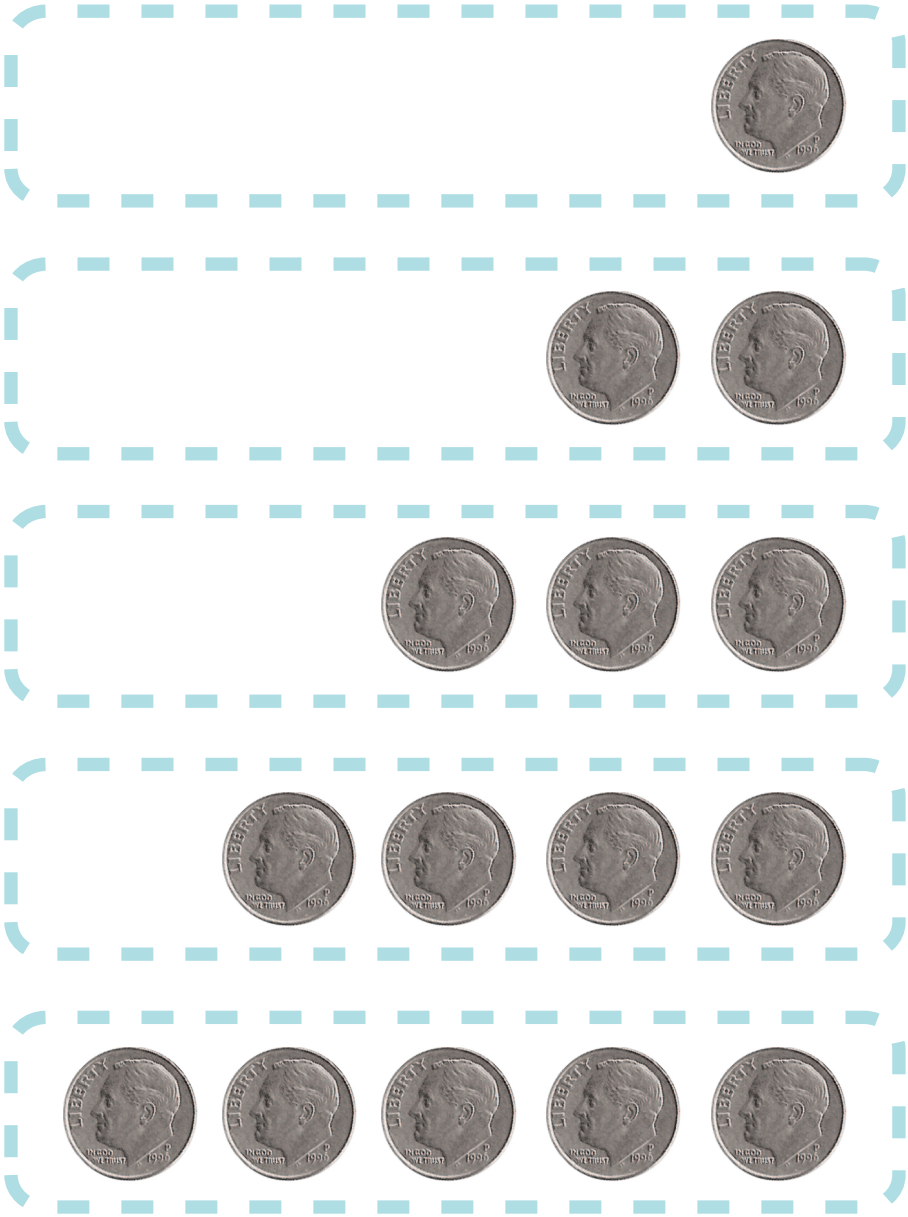

Count the **DIMES** and write the number of **CENTS** on each line.

_____ ¢

_____ ¢

_____ ¢

_____ ¢

_____ ¢

Copyright 2008-2009 Education.com

Created by : education.com
www.education.com/worksheets

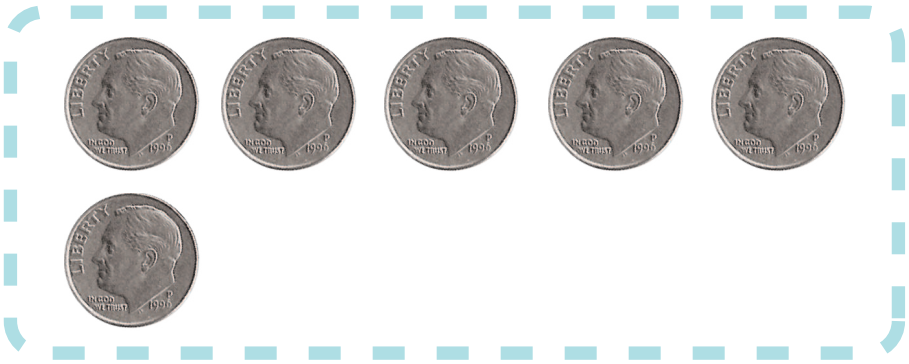

_____ ¢

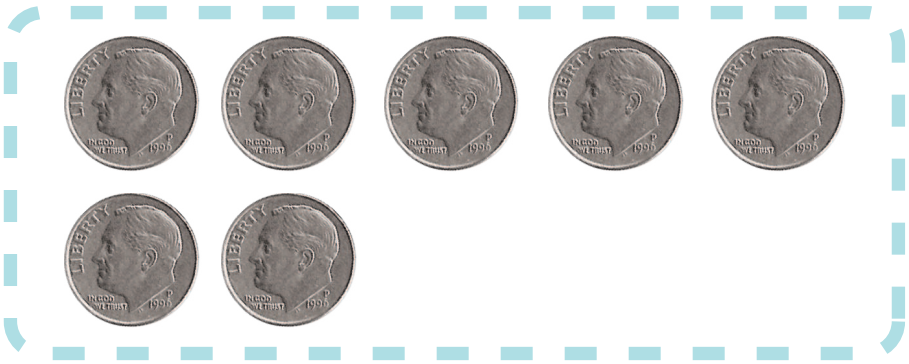

_____ ¢

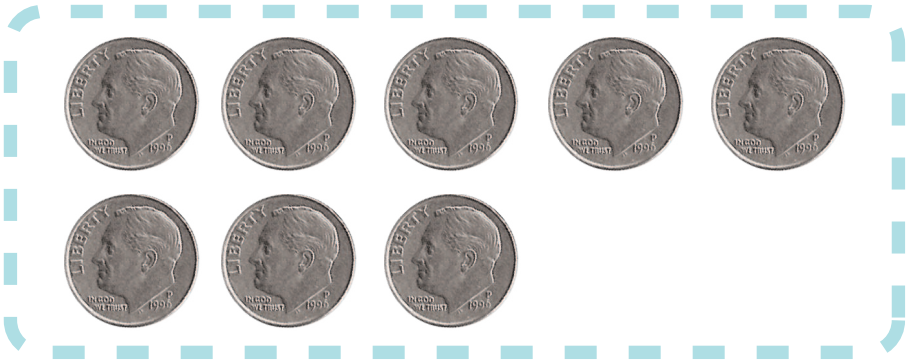

_____ ¢

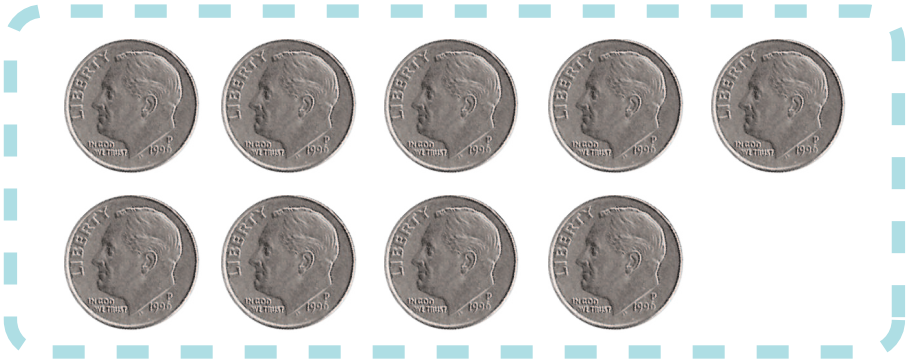

_____ ¢

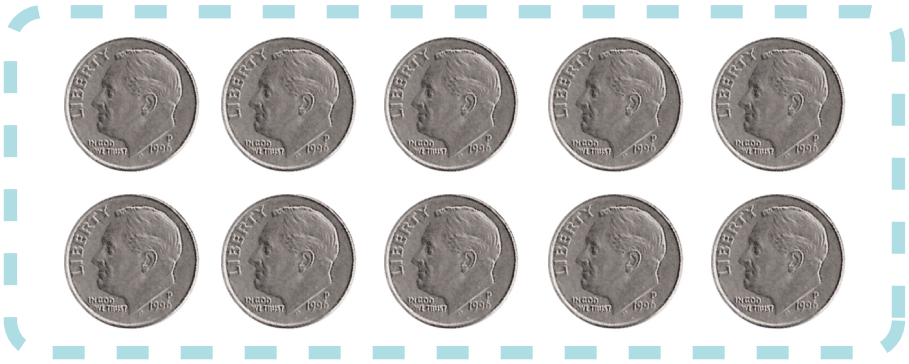

_____ ¢

Copyright 2008-2009 Education.com

Created by : education.com
www.education.com/worksheets

Quarters and Cents

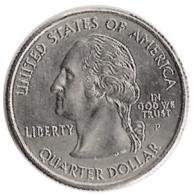

1 QUARTER is the same as **25 CENTs.**

25¢

Count the **QUARTERS** and write the number of **CENTS** on each line.

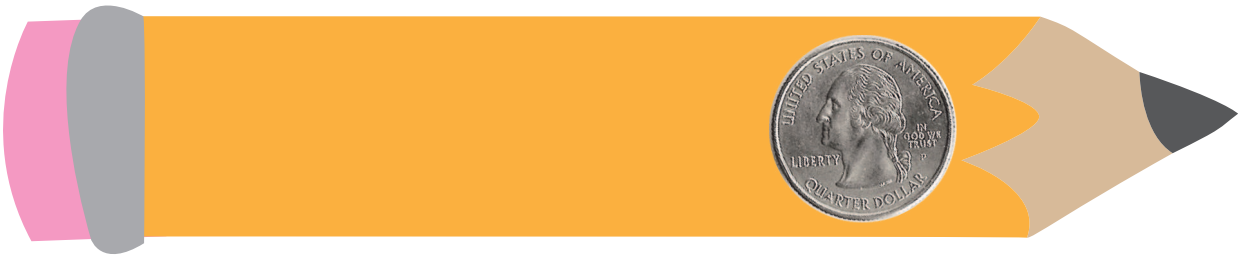

_____ ¢

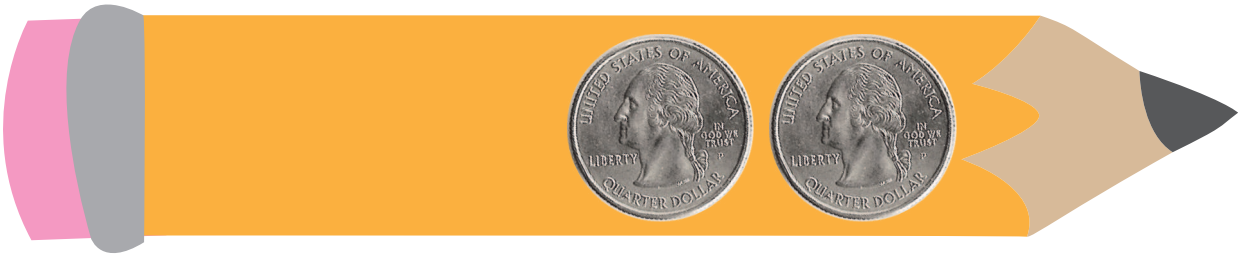

_____ ¢

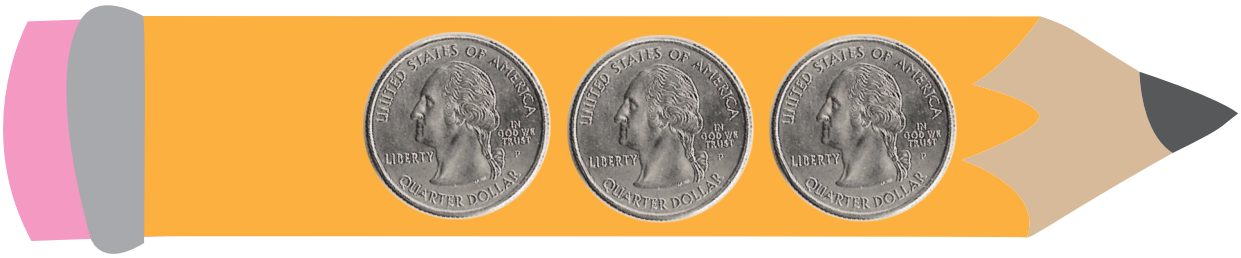

_____ ¢

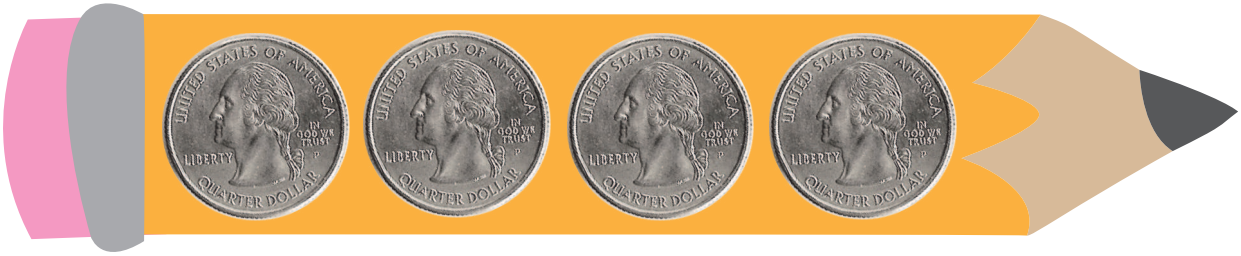

Count the **QUARTERS** and write the number of **DOLLARS** on the line.

$ _____

Copyright 2008-2009 Education.com

Created by : education.com
www.education.com/worksheets

Counting Money

Cut out the coins and glue them
to equal the amount shown.

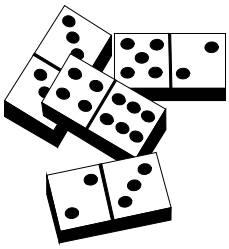

11 ¢

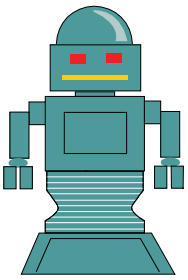

30¢

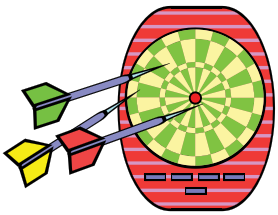

75 ¢

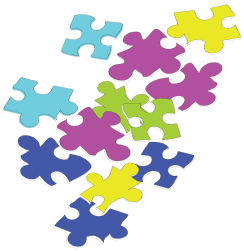

26¢

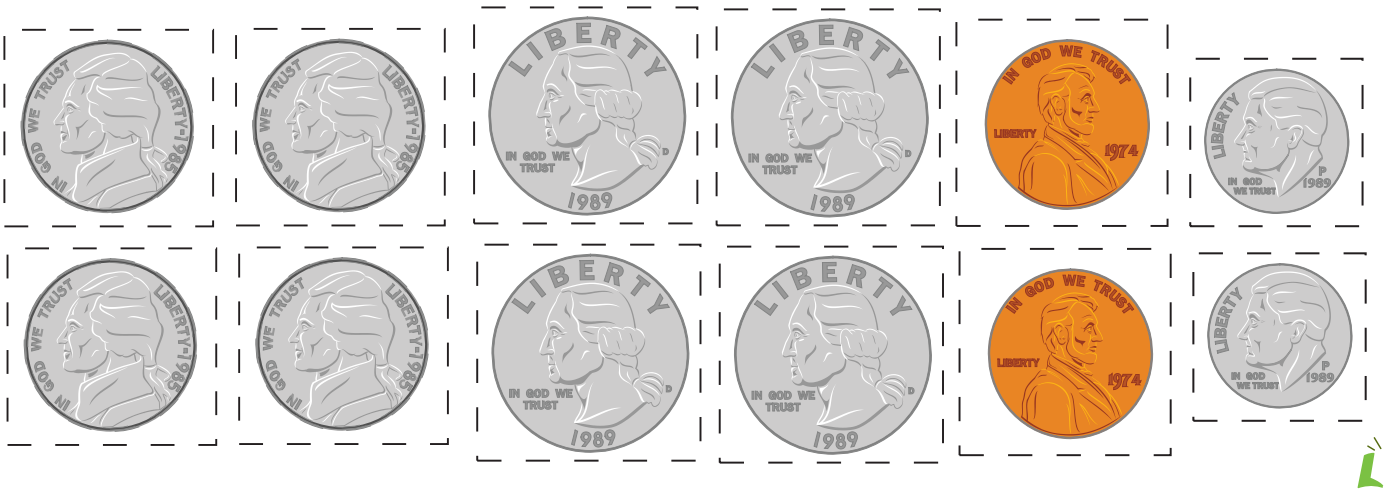

Copyright 2008-2009 Education.com

Created by : education.com
www.education.com/worksheets

Counting Money

Cut out the coins and glue them
to equal the amount shown.

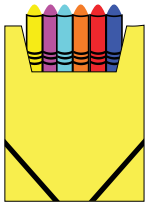

65¢

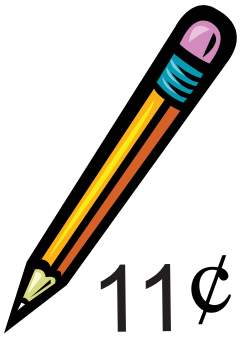

11¢

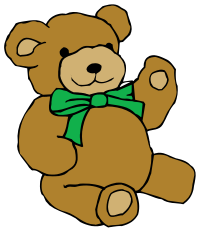

46 ¢

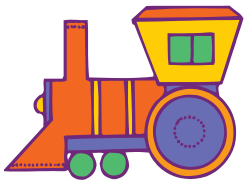

30¢

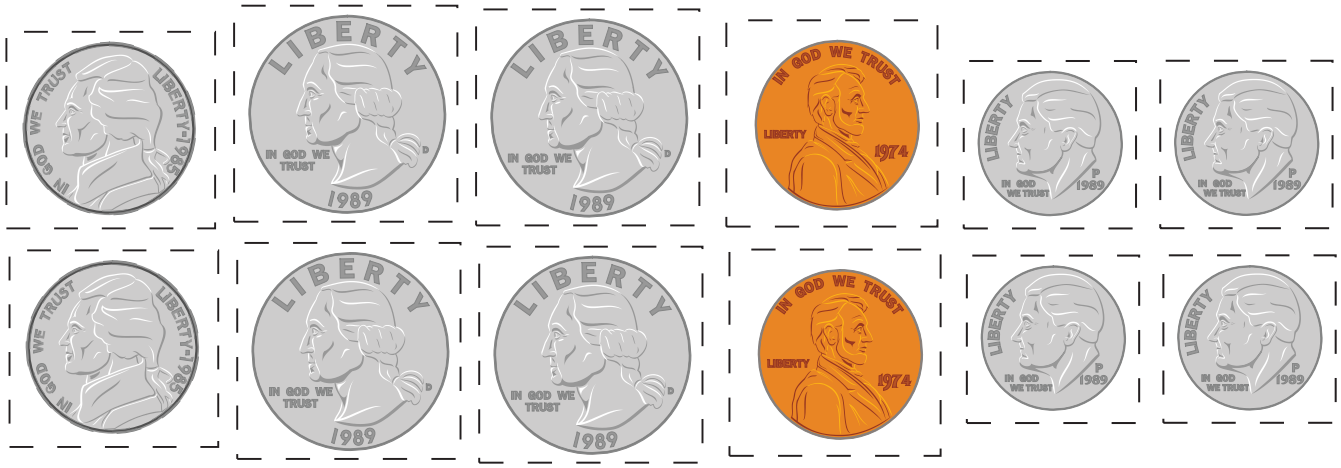

Copyright 2008-2009 Education.com

Created by : education.com
www.education.com/worksheets

Shopping with Quarters

How many quarters do you need to buy each piece of candy?
Cut out the quarters and glue the correct amount next to the candy.

50¢

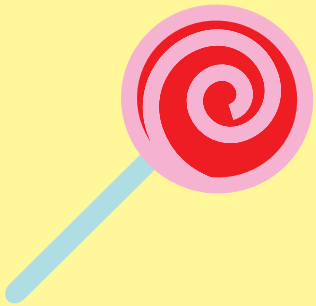

$1

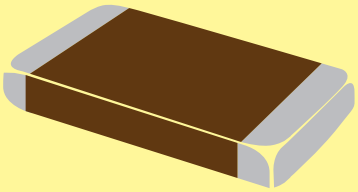

25¢

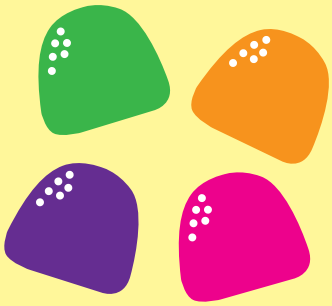

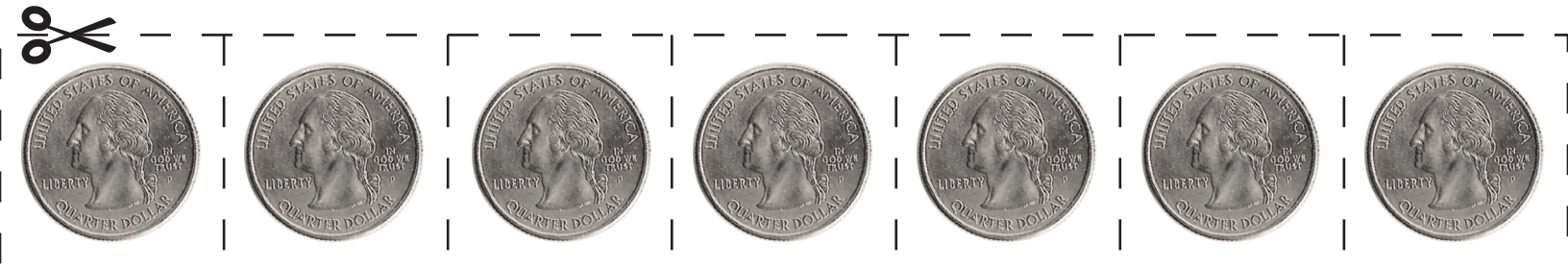

Copyright 2008-2009 Education.com

Created by : education.com
www.education.com/worksheets

Money in the Bank #1

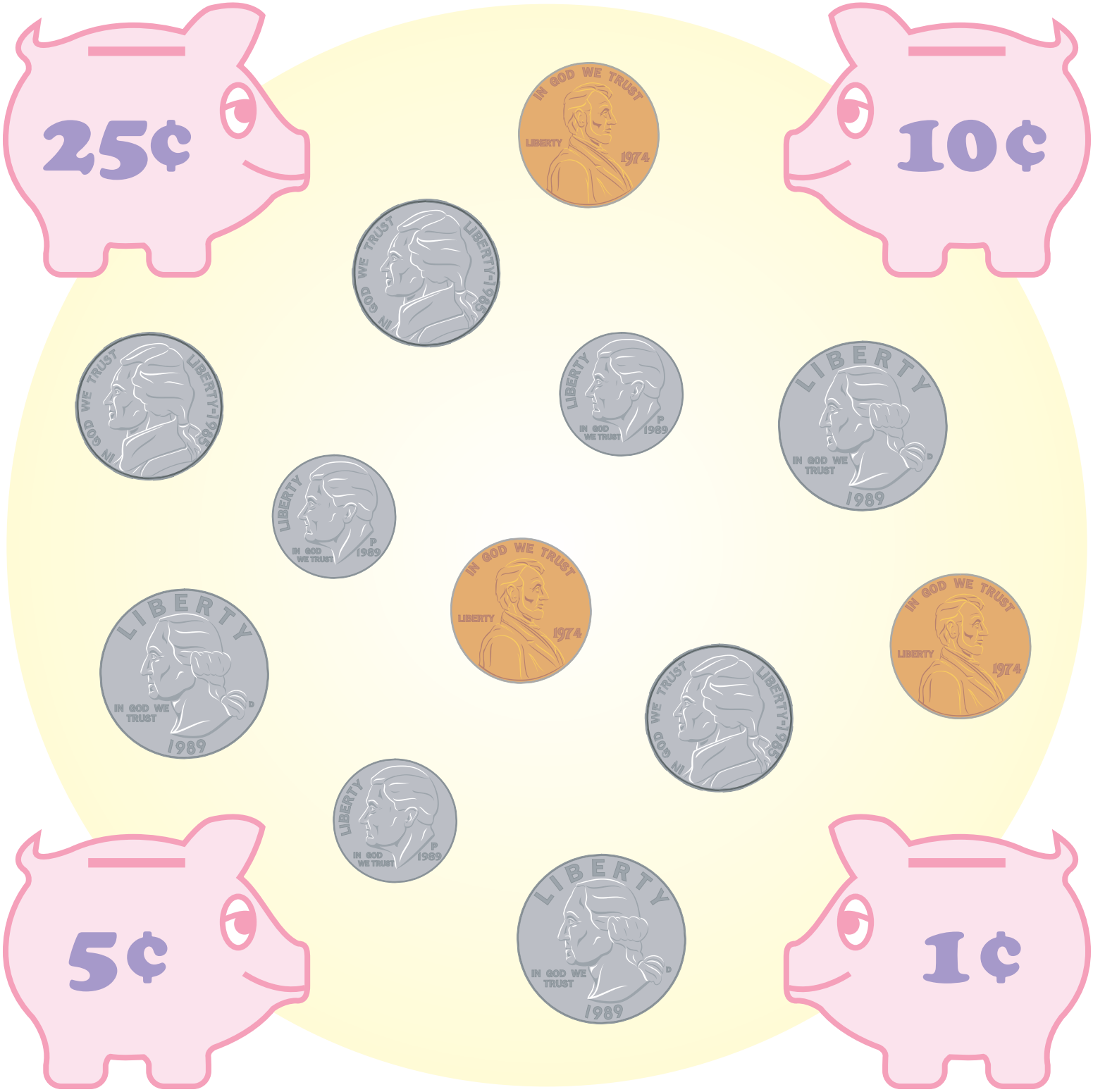

Deposit the coins below by drawing an arrow from each coin to the piggy bank showing its amount.

education.com Copyright © 2011-2012 by Education.com

Money in the Bank #2

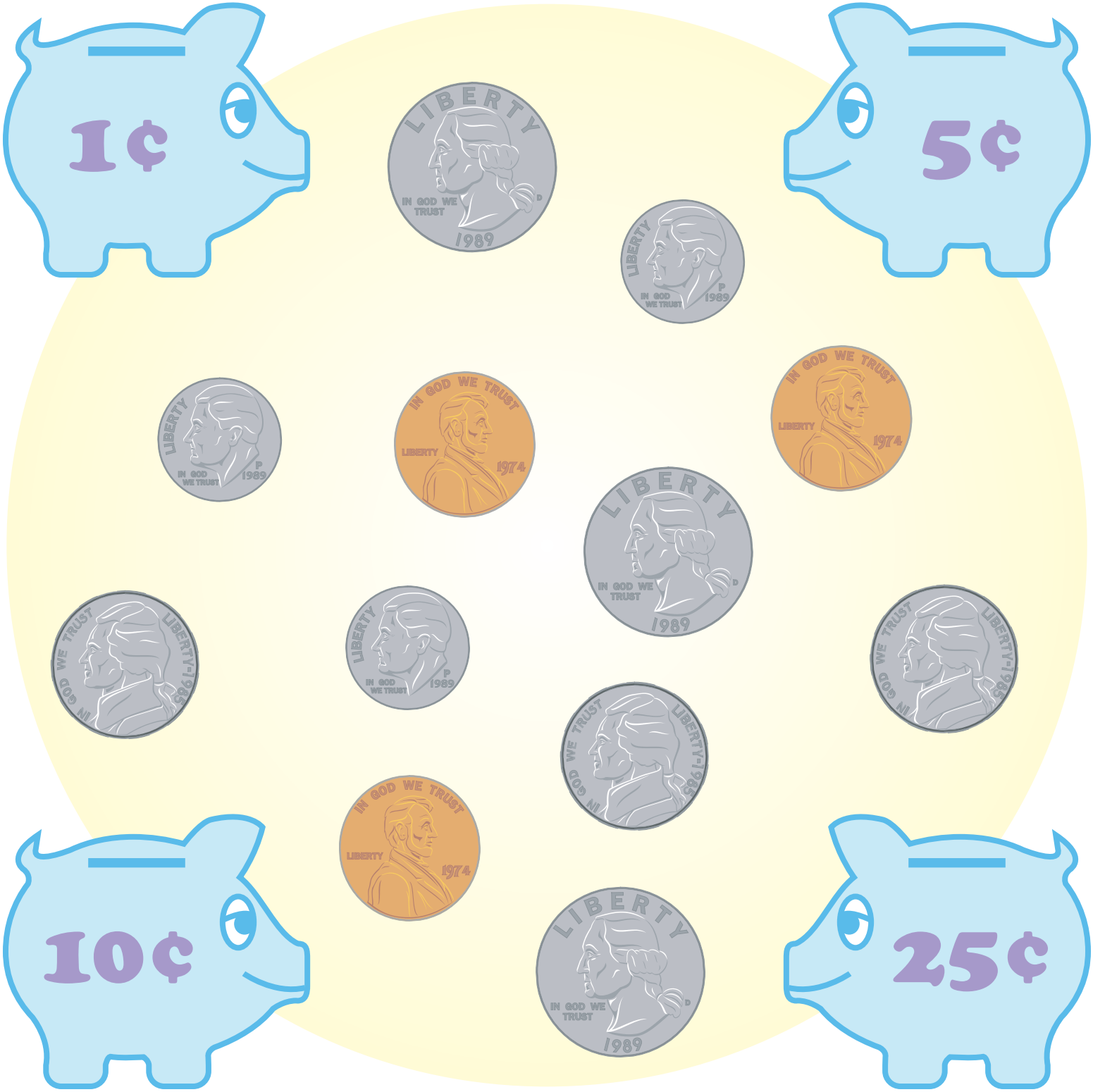

Deposit the coins below by drawing an arrow from each coin to the piggy bank showing its amount.

education.com Copyright © 2011-2012 by Education.com

Money in the Bank #3

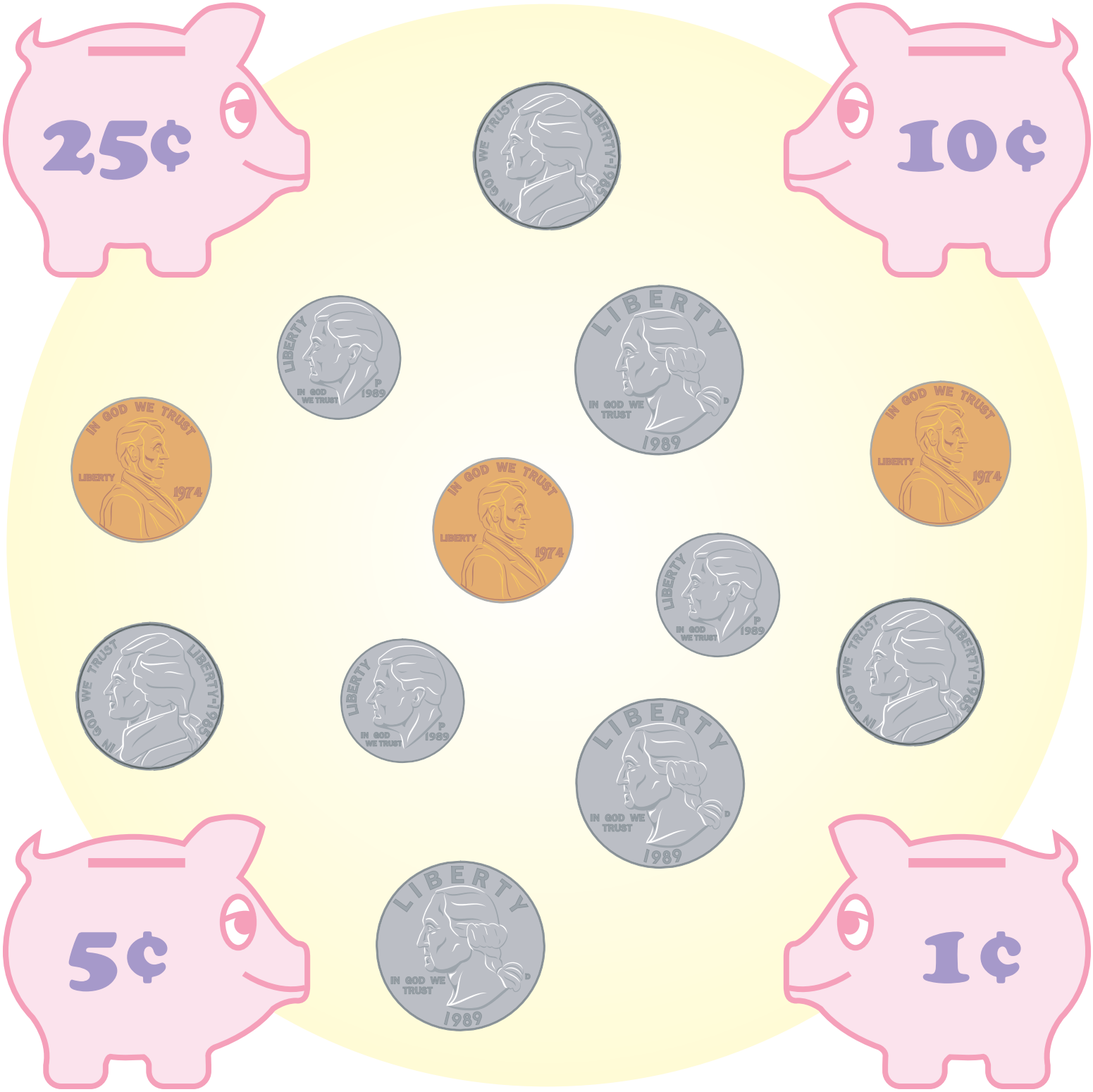

Deposit the coins below by drawing an arrow from each coin to the piggy bank showing its amount.

education.com Copyright © 2011-2012 by Education.com

Fruit Stand

Read the price for each fruit.
Draw a line to the money you need to buy it.

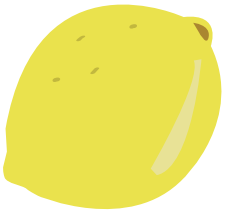

12¢

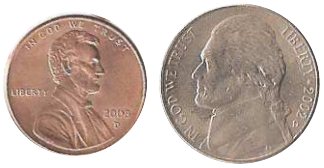

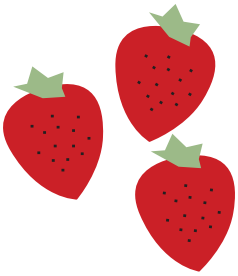

6¢

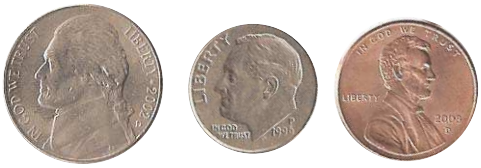

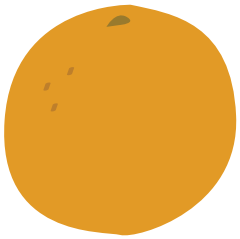

20¢

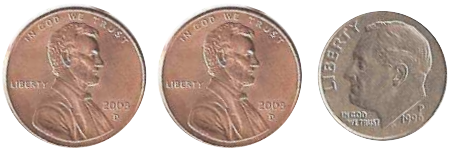

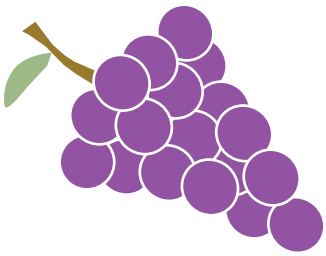

27¢

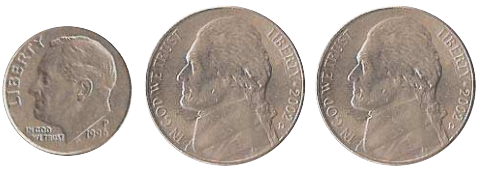

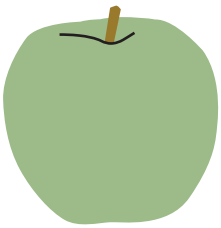

16¢

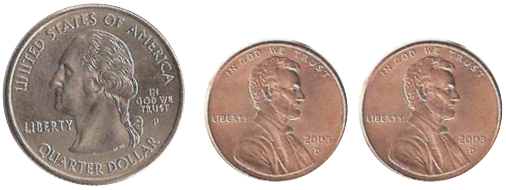

Copyright 2008-2009 Education.com

Created by : education.com
www.education.com/worksheets

Farmers Market

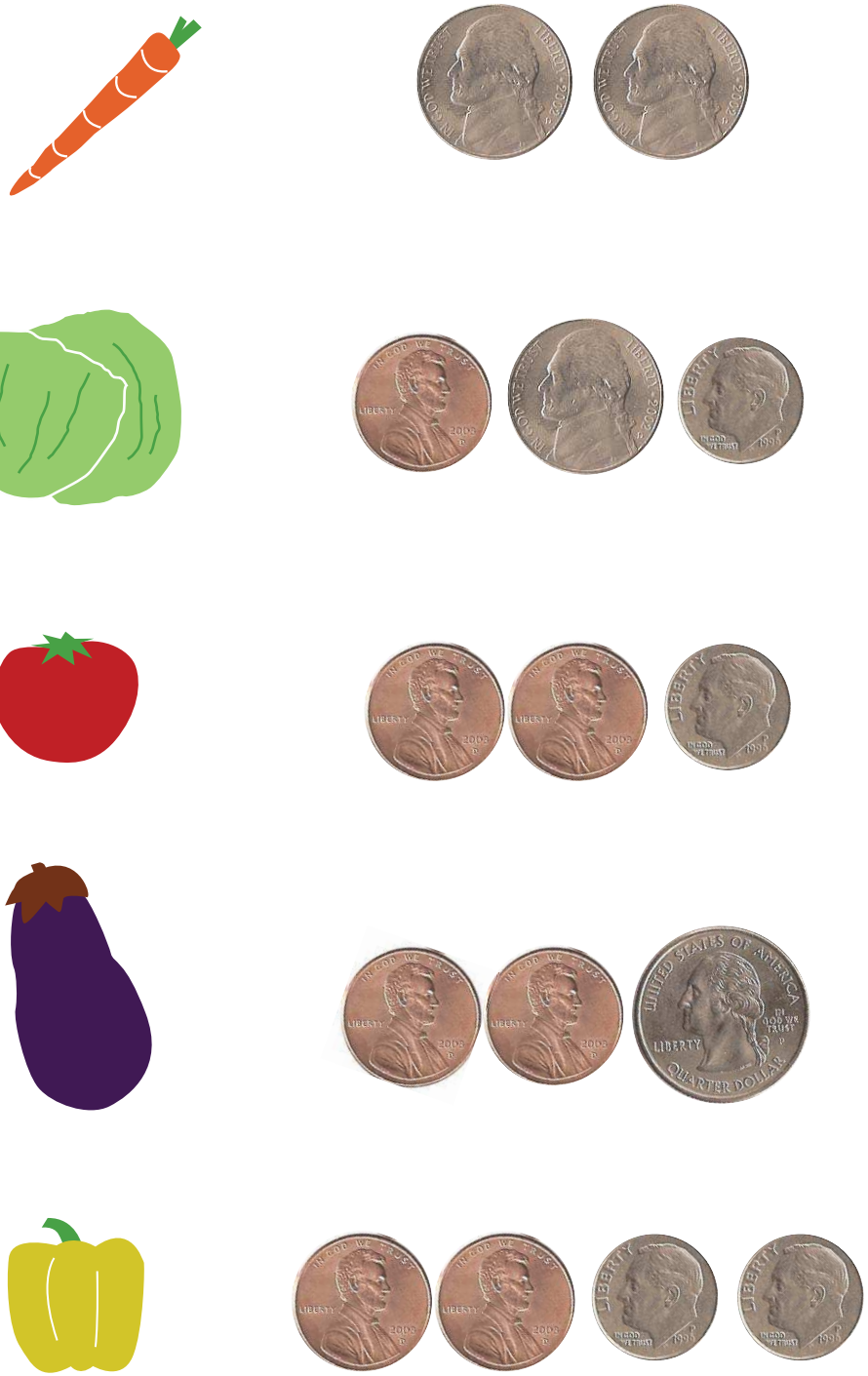

Next to each item is the the amount of money you need to buy the item. Count the coins and write how much each item costs.

_____ ¢

_____ ¢

_____ ¢

_____ ¢

_____ ¢

Copyright 2008-2009 Education.com

Created by : education.com
www.education.com/worksheets

Great job!

_____

is an Education.com math superstar

education.com