The Results Are In:

Interpreting Data

2nd GRADE

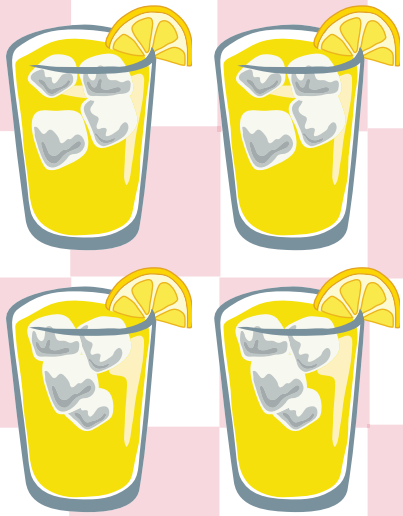

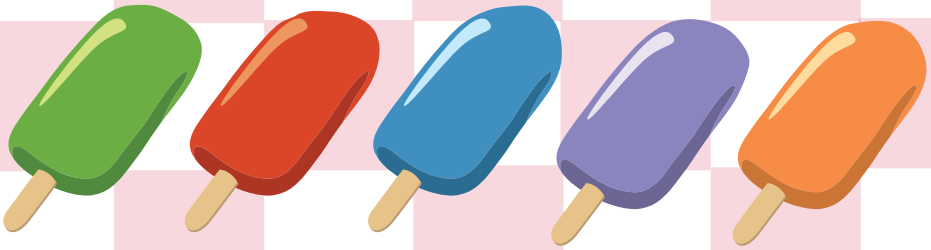

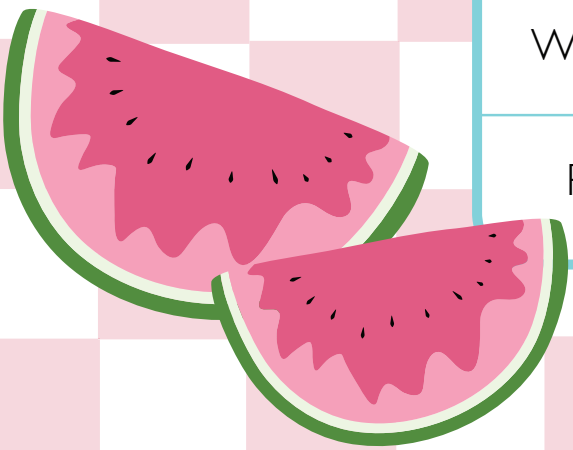

Type of Food	Tally	Total
Lemonade	////	4
Watermelon	//	2
Popsicles		
		Grand Total:

What food is the **most** common?

What food is the **least** common?

How many **more** popsicles than watermelon are there?

education.com

Table of Contents

The Results Are In: Interpreting Data

The BBQ
Fruit Survey
Picnic Bar Graph
Favorite BBQ Food
Favorite Picnic Spots
Cold Drinks
Hiking Bar Graph
Jake's Nature Hike
Hiking Buddies Graph
Pick a Flower Pictograph
Lemonade Stand
Summer Hobbies
BBQ Food
Pool Toys
In the Band Diagram
A Slice of the Fair
Coming Up with Questions
Pictograph Questions
Venn Diagram Questions
Pie Chart Questions

Certificate of Completion

Want more workbooks? Join Education.com Plus to save time and money.
http://www.education.com/education-plus/

Copyright © 2014 Education.com. All Rights Reserved

The BBQ

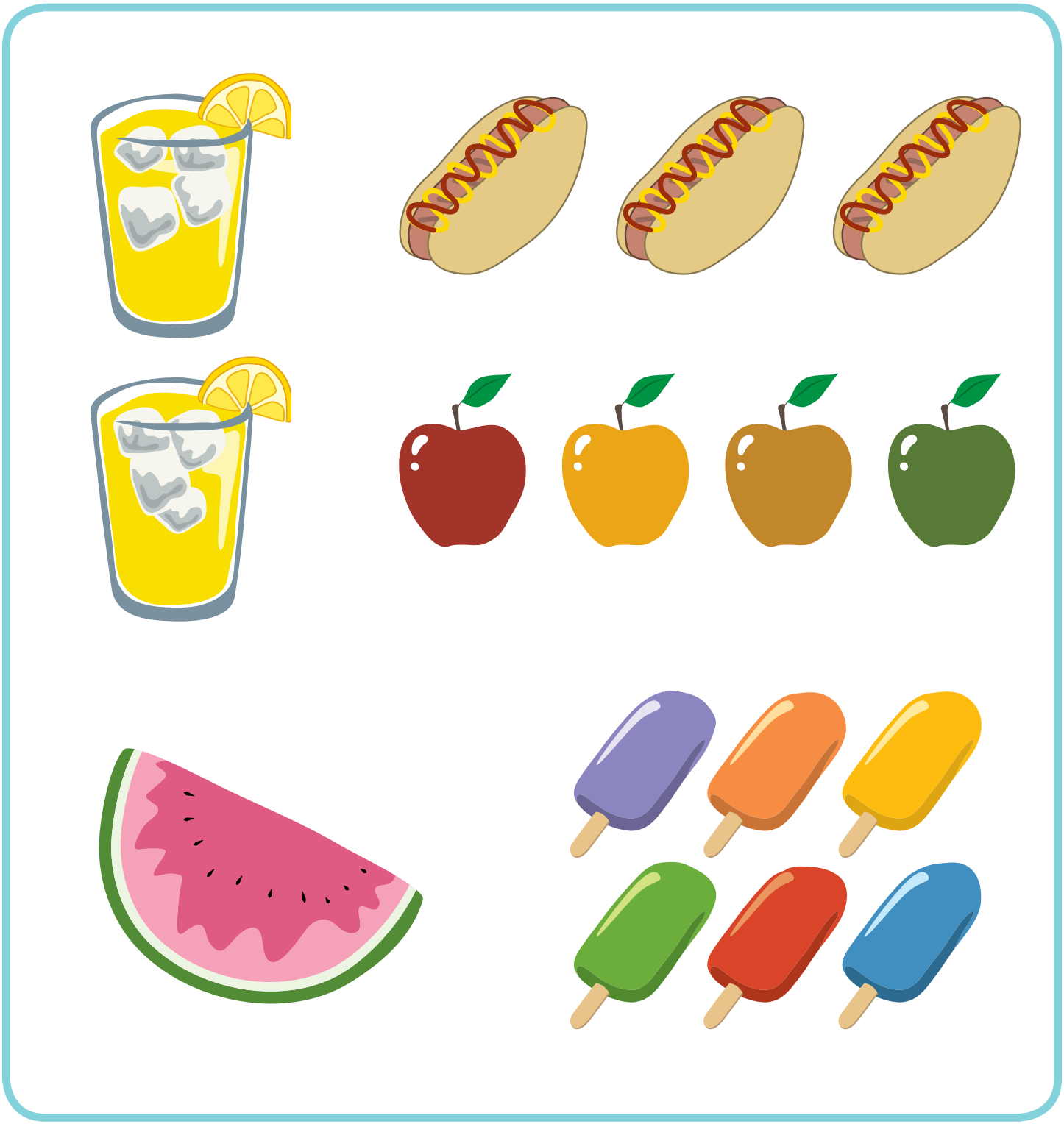

Look at the pictures from Katy's barbecue. Count and record the numbers of each kind of food in the tally chart on the next page. Then answer the questions below.

education.com

Copyright © 2014 Education.com LLC All Rights Reserved
More worksheets at www.education.com/worksheets

The BBQ Tally Sheet

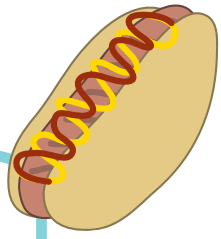

Type of Food	Tally	Total
Lemonade	//	2
Hot dogs		
Apples		
Watermelon		
Popsicles		
	Grand Total:	

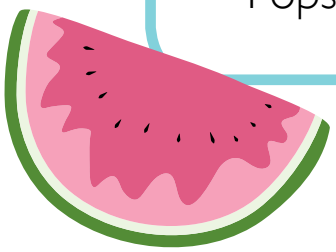

What food is the most common?

What food is the least common?

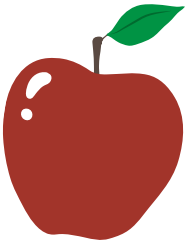

How many more popsicles than apples are there?

education.com

Copyright © 2014 Education.com LLC All Rights Reserved
More worksheets at www.education.com/worksheets

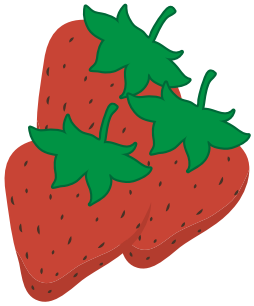

Fruit Survey

Survey your friends and family about their favorite fruit.
Then record it in the chart, and answer the questions below.

Name	Favorite Types of Fruit (can be more than one)

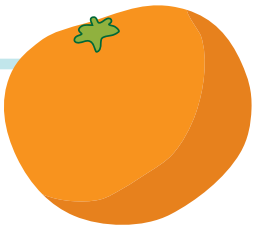

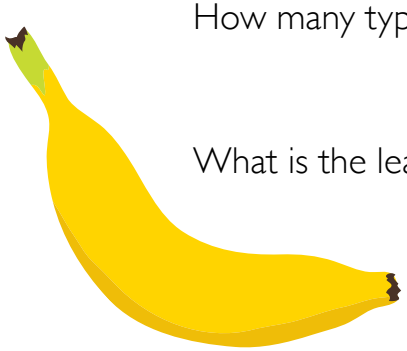

What is the most common fruit that people liked?

How many types of fruits did people like in total?

What is the least common fruit that people liked?

education.com

Copyright © 2014 Education.com LLC All Rights Reserved
More worksheets at www.education.com/worksheets

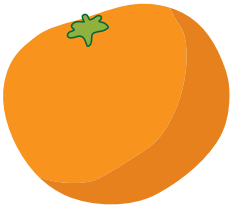

Fruit Tally Sheet

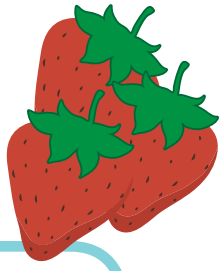

Type of Fruit	Tally of People Favored	Number of People Favored
	Grand Total:	

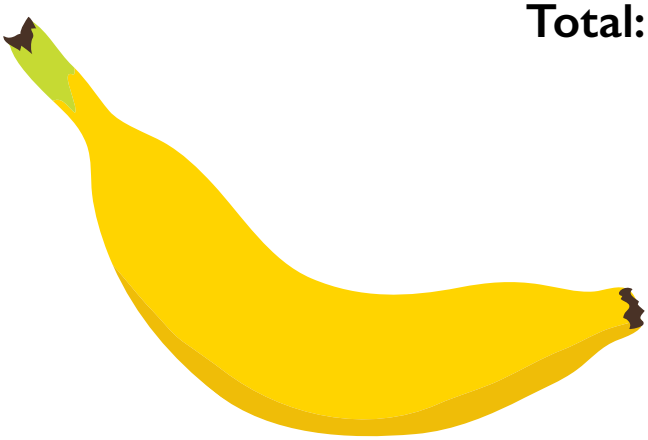

education.com

Copyright © 2014 Education.com LLC All Rights Reserved
More worksheets at www.education.com/worksheets

Picnic Bar Graph

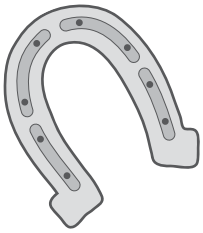

Read the bar graph to learn which picnic games were the most popular. Then answer the questions below. Show your work when possible.

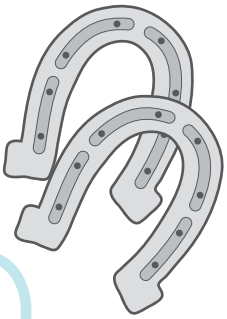

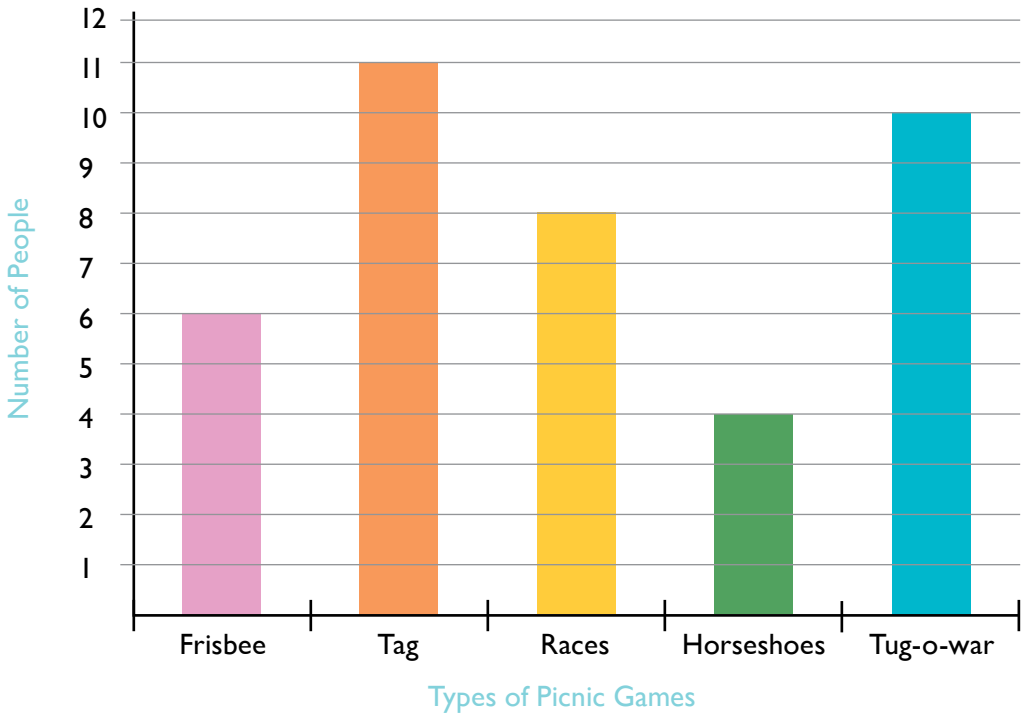

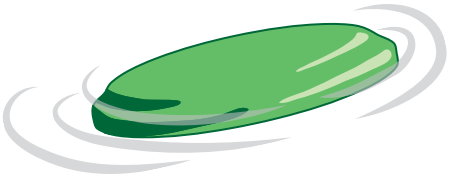

1. How many people love races?

2. How many more people chose tug-o-war than frisbee?

3. Add the number of people who love horseshoes and the number of people who love races. What's the difference between that total and the number of people who love tag?

4. How many more people would it take to make frisbee the most loved picnic activity?

5. List the activities in order from most favorite to least favorite.

education.com

Copyright © 2014 Education.com LLC All Rights Reserved
More worksheets at www.education.com/worksheets

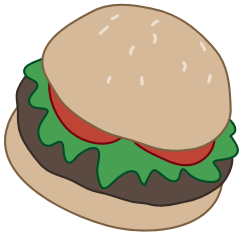

Favorite BBQ Food

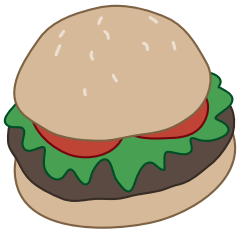

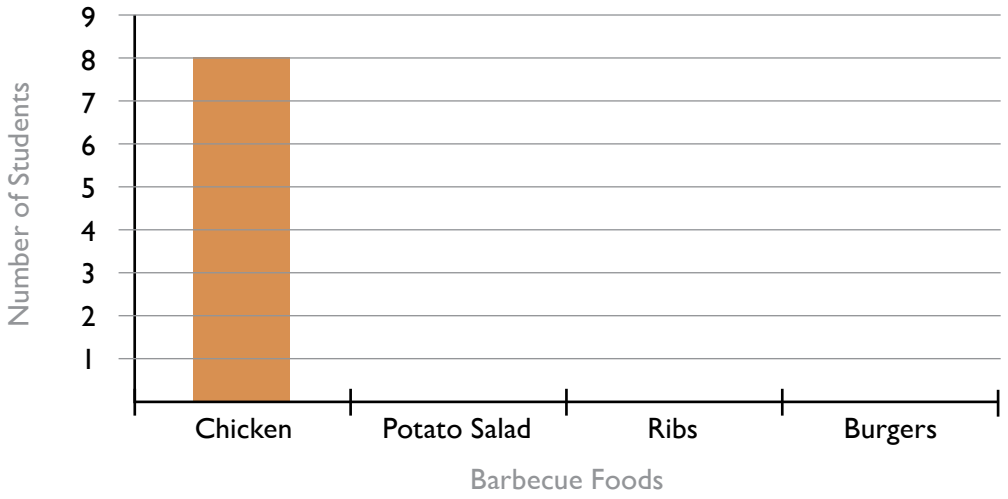

Based on the information given, fill out the chart.
Then complete the graph and answer the questions.

A group of students were asked what their favorite barbecue foods are:

~~||||~~ ||| Chicken

~~||||~~ | Potato Salad

||| Ribs

~~||||~~ Burgers

BBQ Food	Students
Chicken	8
Potato Salad	
Ribs	
Burgers	

Mode is the term for the most common response in a set of data. What is the most popular barbecue food? The food that has the highest number of responses is the **mode**.

Which BBQ food is the least popular?

education.com

Copyright © 2014 Education.com LLC All Rights Reserved
More worksheets at www.education.com/worksheets

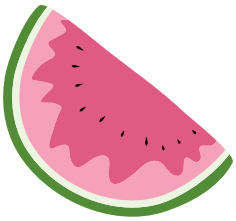

Favorite Picnic Spots

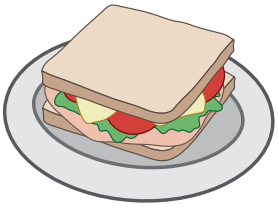

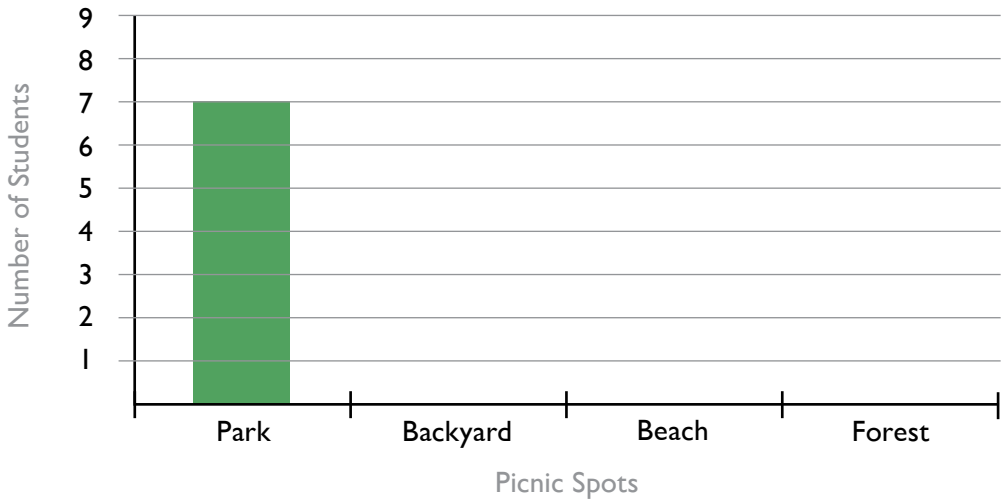

Based on the information given, fill out the chart.
Then complete the graph and answer the questions.

A group of students were asked what their favorite picnic spots are:

~~||||~~ || Park

~~||||~~ ||| Backyard

~~||||~~ | Beach

|||| Forest

Picnic Spots	Students
Park	7
Backyard	
Beach	
Forest	

Mode is the term for the most common response in a set of data. What is the most popular picnic spot? The spot that people picked the most is the **mode**.

Which picnic spot is the least popular?

education.com

Copyright © 2014 Education.com LLC All Rights Reserved
More worksheets at www.education.com/worksheets

Cold Drinks

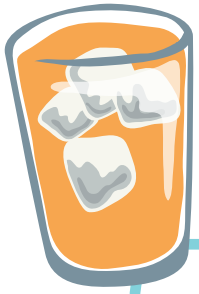

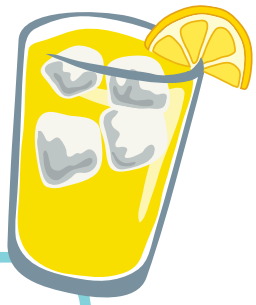

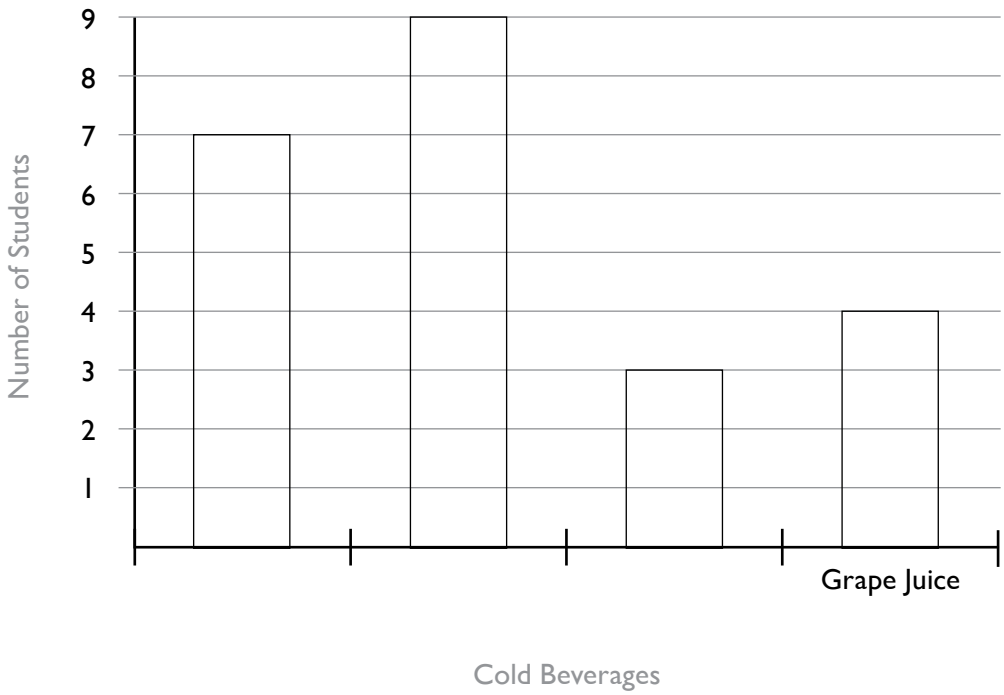

You poll your classmates about their favorite cold beverages.
Now fill in the bar graph using the information below.

1. Seven students like apple juice. Find that bar and label it "Apple Juice."

2. Nine students like lemonade. Find that bar and label it "Lemonade."

3. Three students like iced tea. Find that bar and label it "Iced Tea."

4. Color the most popular drink red.

5. Color the least popular drink blue.

6. How many people like grape juice?

education.com

Copyright © 2014 Education.com LLC All Rights Reserved
More worksheets at www.education.com/worksheets

Hiking Bar Graph

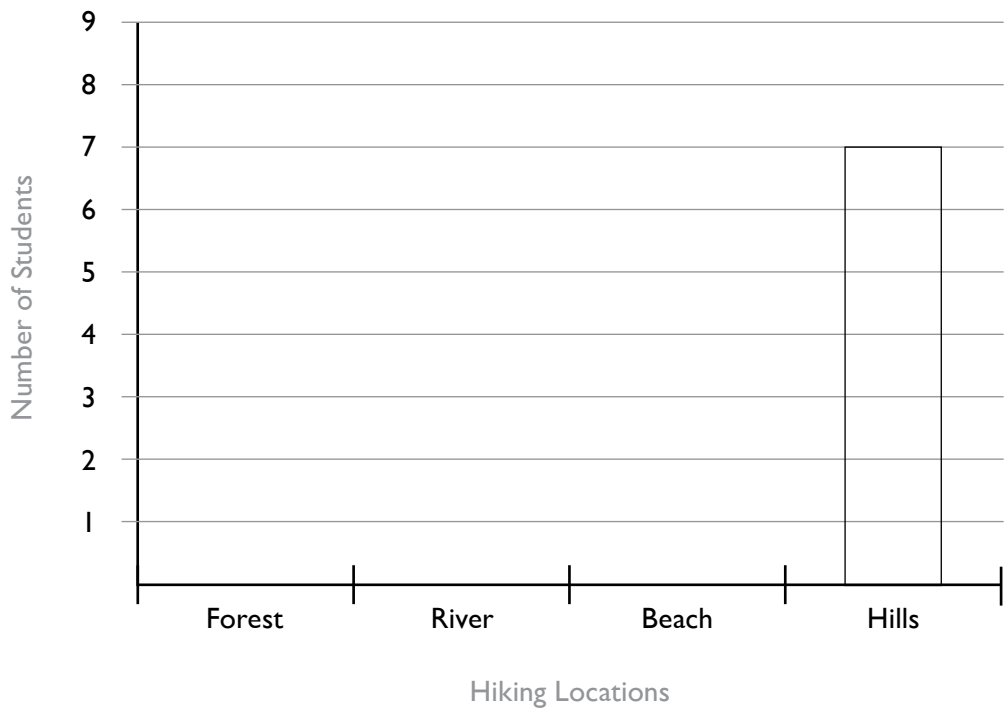

Read the sentences below and complete the bar graph by drawing bars.
Then answer the questions.

Number of students that like to hike:

In Forests – 5

Near Rivers – 3

At the Beach – 8

In the Hills – 7

1. Color the **mode** red.

2. Which hiking location is the most popular?

3. Which hiking location is the least popular?

4. What is the difference in votes between hiking in the hills and hiking near rivers?

education.com

Copyright © 2014 Education.com LLC All Rights Reserved
More worksheets at www.education.com/worksheets

Jake's Nature Hike

Jake went on a nature hike. He saw deer, turkeys, hummingbirds, lizards, and geese.
Help Jake make a bar graph of the animals he saw!

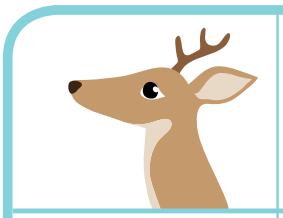	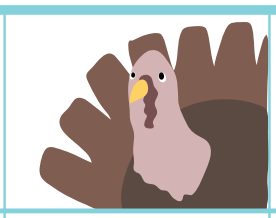	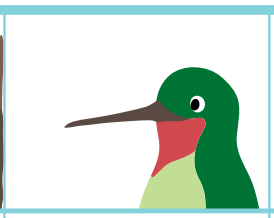	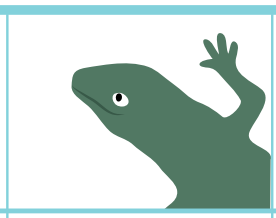	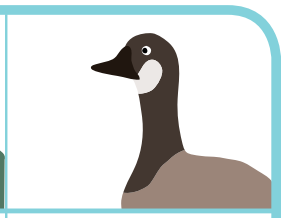
Deer	Turkeys	Hummingbirds	Lizards	Geese
3	4	2	11	8

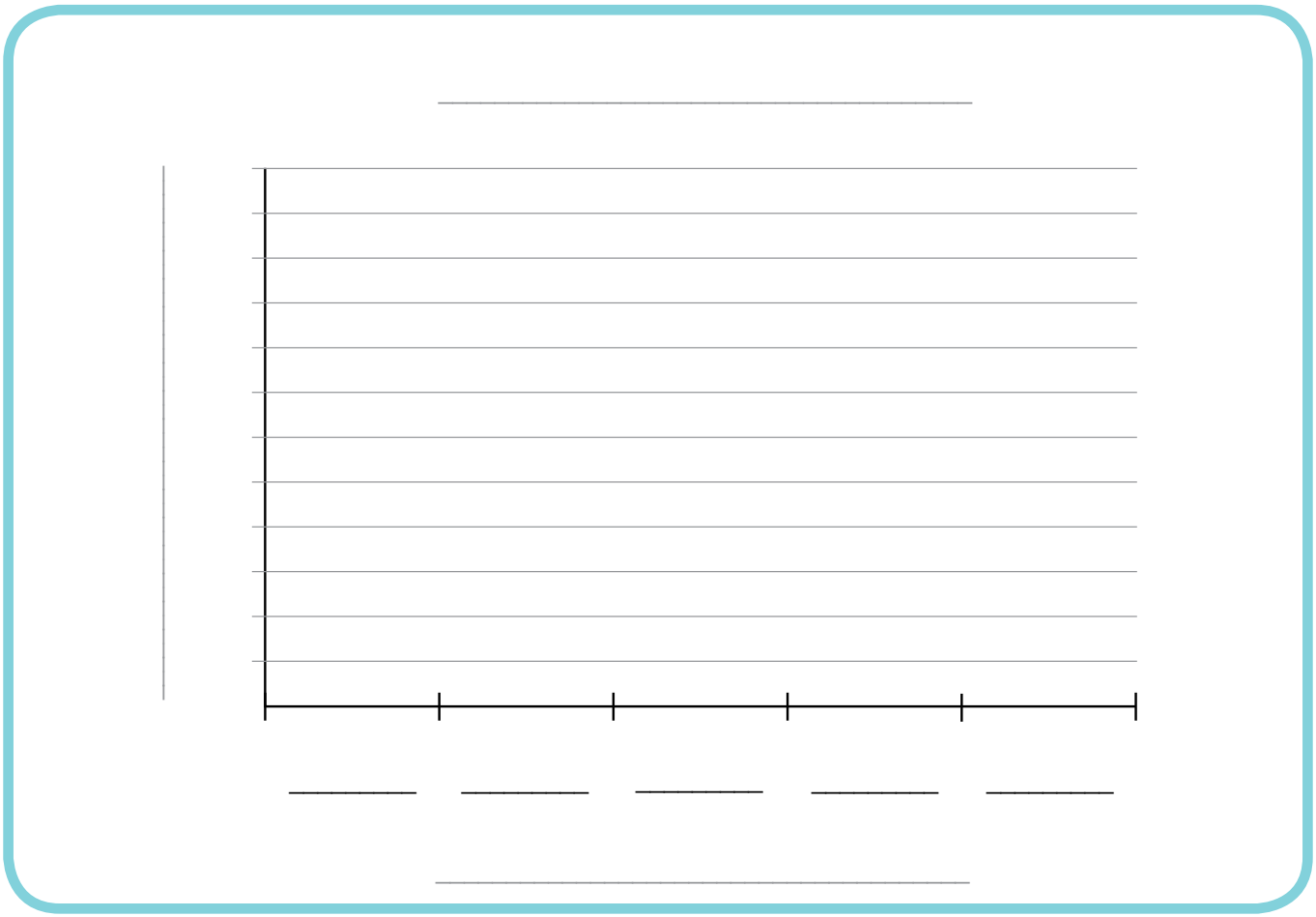

Directions:

1) Title your graph!
2) Label the parts of your graph.
3) Figure out a scale to fit the number of animals Jake saw.
4) Graph the information.

education.com

Copyright © 2014 Education.com LLC All Rights Reserved
More worksheets at www.education.com/worksheets

Hiking Buddies Graph

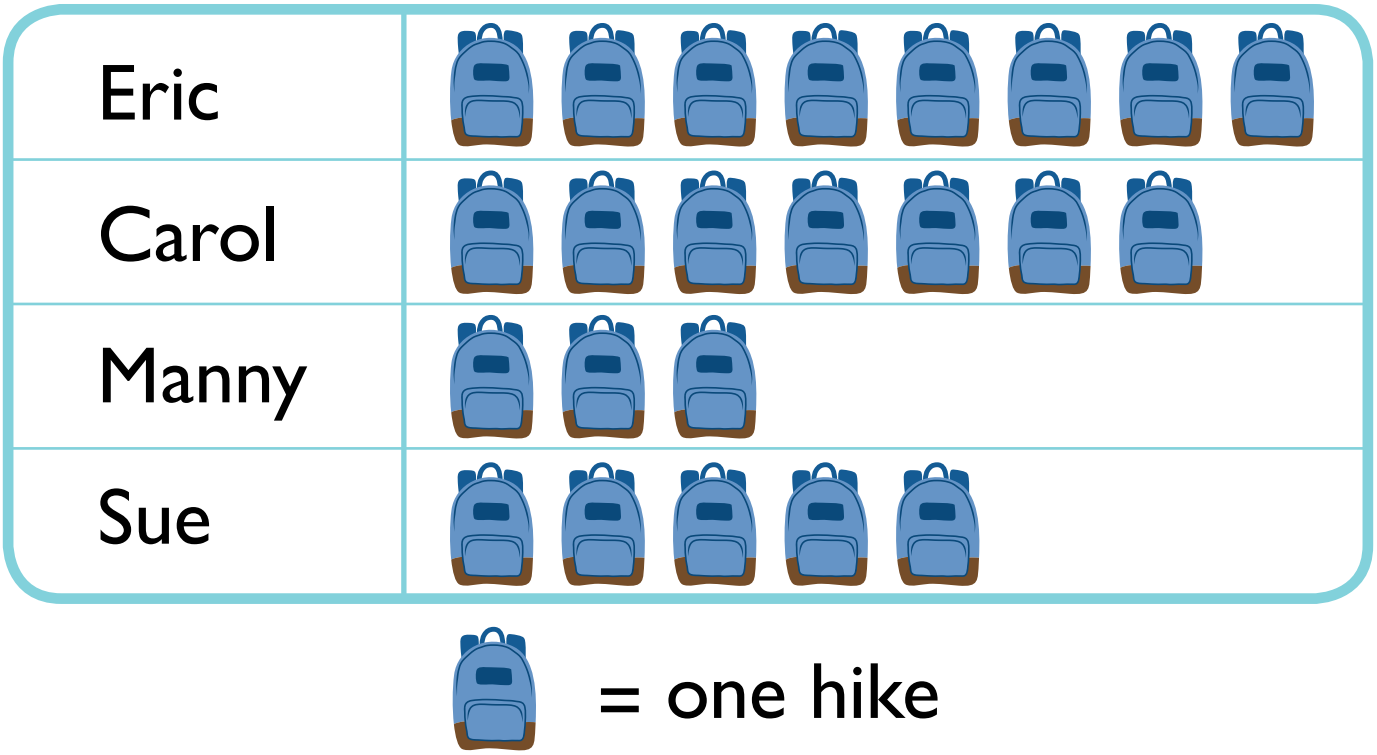

Eric, Carol, Manny and Sue all like to go hiking.
This pictograph shows how many hikes they went on this month.

1) Who went on the most hikes?

2) Compare Eric and Carol. How many more hikes did Eric go on?

3) How many hikes did Sue take?

4) How many fewer hikes did Manny go on than Sue?

5) Who hiked the least?

6) How many hikes did they take in total?

education.com

Copyright © 2014 Education.com LLC All Rights Reserved
More worksheets at www.education.com/worksheets

Pick a Flower Pictograph

Stefanie is helping her mom plant flowers in the garden. Find out how many flowers Stefanie planted in the past few days by reading the pictograph below. Then answer the questions. Remember: each flower in the pictograph stands for 2 flowers.

Sunday	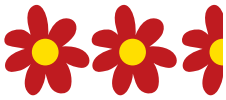
Monday	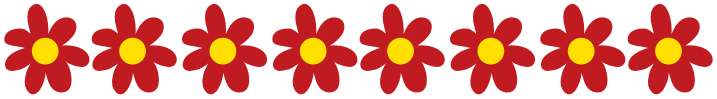
Wednesday	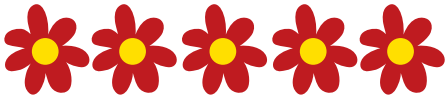
Friday	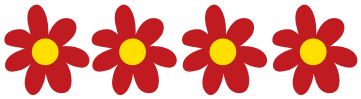
Saturday	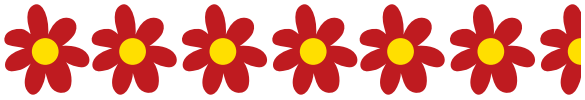

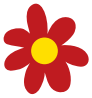 = 2 flowers

1. What does this symbol represent? 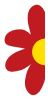

2. How many flowers did Stefanie plant on Wednesday?

3. On which day did Stefanie plant the fewest flowers? How many did she plant that day?

4. On which day did Stefanie plant the most flowers? How many more did she plant on that day than on Sunday?

5. Draw symbols to represent 5 flowers.

education.com

Copyright © 2014 Education.com LLC All Rights Reserved
More worksheets at www.education.com/worksheets

Lemonade Stand

Susie set up a lemonade stand in her front yard. These two pictographs compare how many cups of lemonade Susie sold in two weeks. Read the pictographs and answer the questions below.

Week 1	Cups of Lemonade
Day 1	
Day 2	
Day 3	

Week 2	Cups of Lemonade
Day 1	
Day 2	
Day 3	

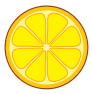 = 2 cups

1. What does this symbol represent? 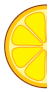

2. How many cups of lemonade did Susie sell in the first week?

3. How many cups of lemonade did Susie sell in the second week?

4.

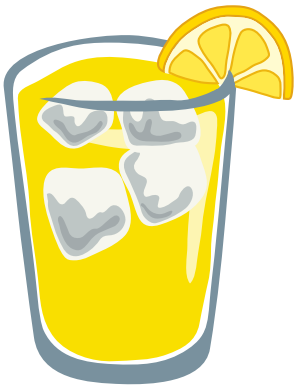

How many more or fewer cups of lemonade did Susie sell in week one than in week two? Draw lemonade symbols to show the difference below. Remember, one symbol equals two cups of lemonade.

education.com

Copyright © 2014 Education.com LLC All Rights Reserved
More worksheets at www.education.com/worksheets

Summer Hobbies

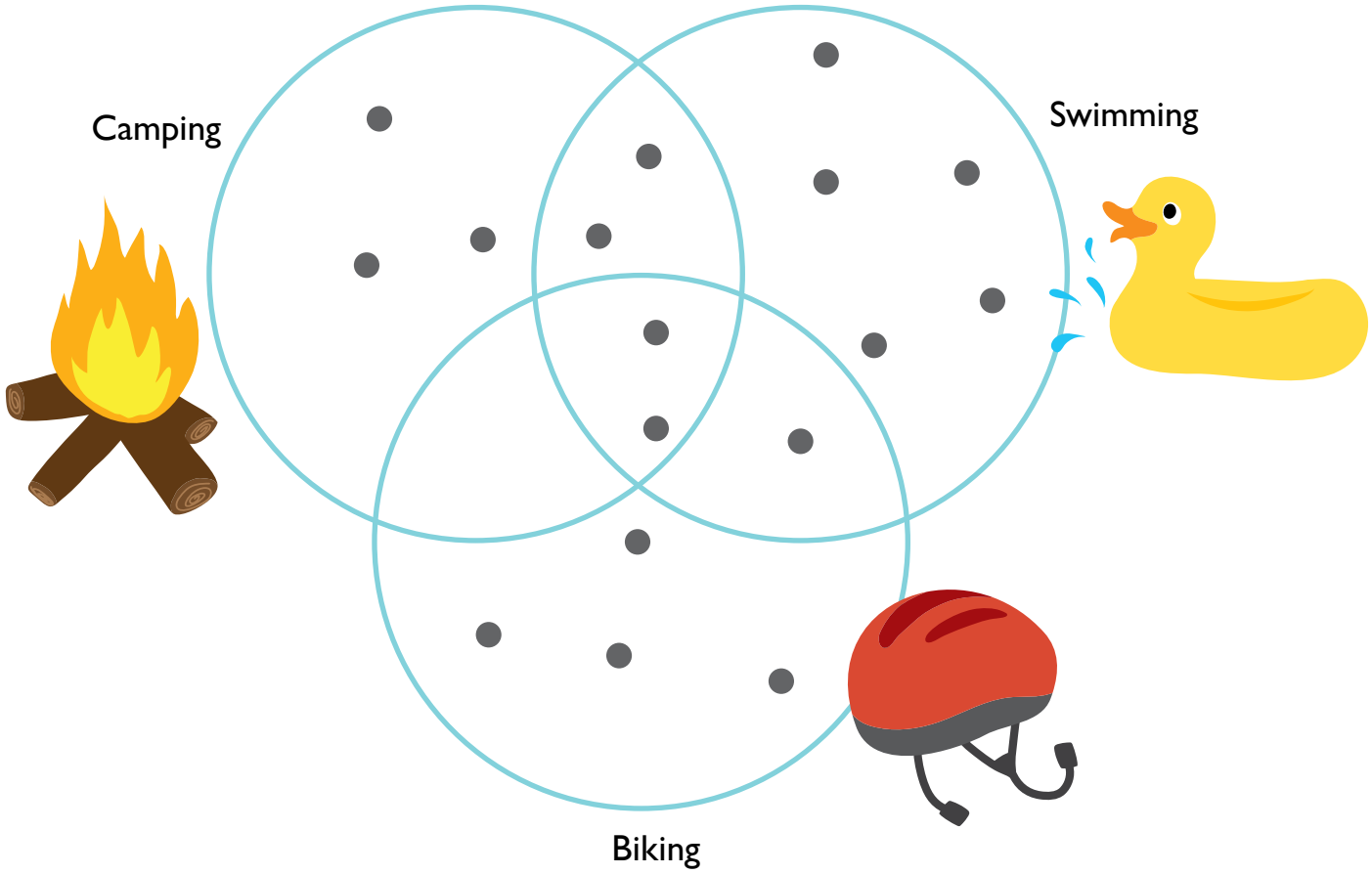

Read the Venn diagram below and answer the questions. The diagram shows three favorite summertime hobbies. Each dot represents one person.

1. How many people love only camping?

2. How many people love only swimming?

3. How many people love to only bike and swim?

4. How many people love only camping and swimming?

5. How many people love all three hobbies?

education.com

Copyright © 2014 Education.com LLC All Rights Reserved
More worksheets at www.education.com/worksheets

BBQ Food

Read the Venn diagram below and answer the questions.

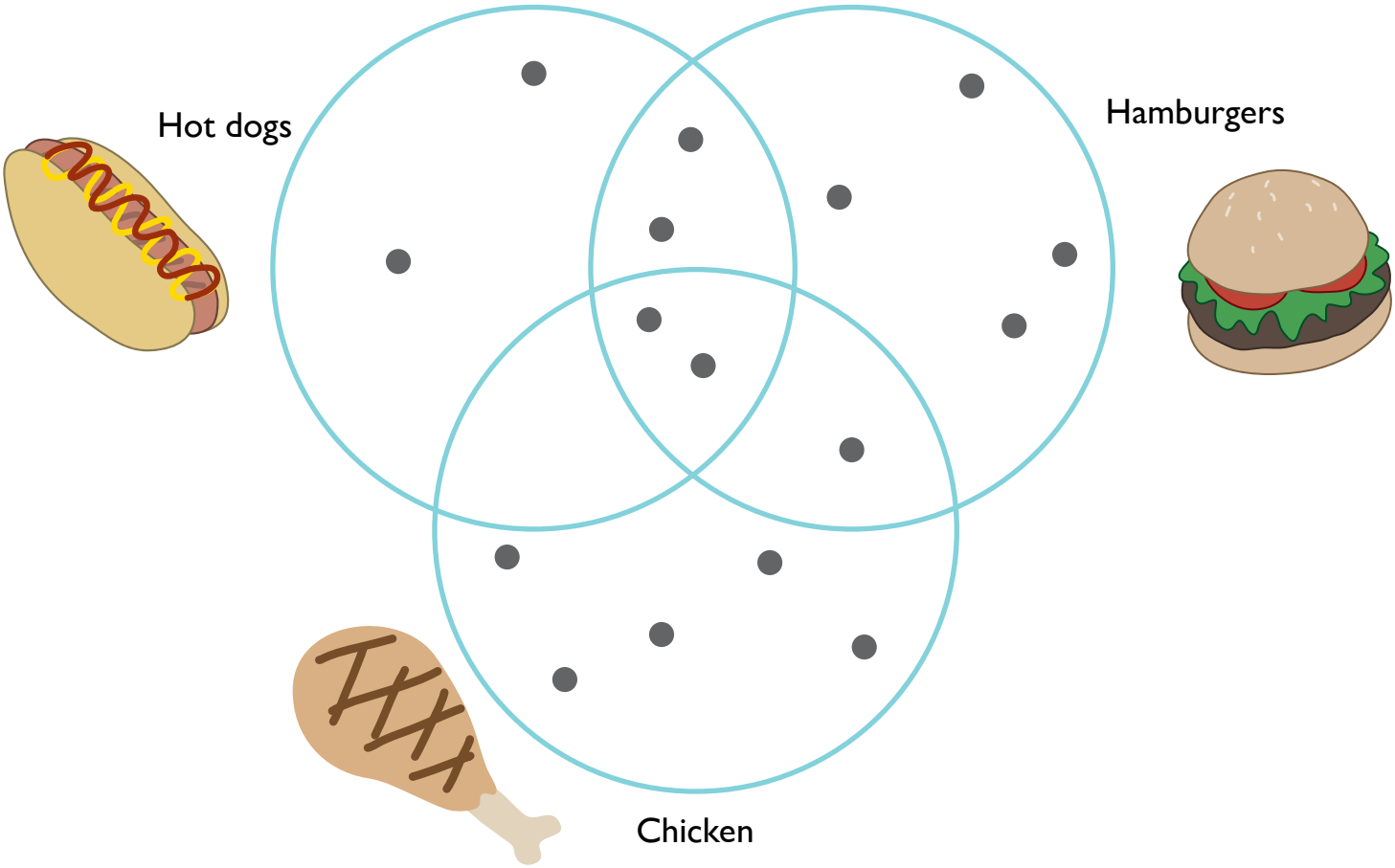

Each dot represents one person's response for their favorite barbecue food.

1. How many people said chicken is their favorite barbecue food?

2. How many people like just hamburgers?

3. How many people love hot dogs and hamburgers only?

4. How many people love chicken and hot dogs only?

5. How many people love all three foods?

education.com

Copyright © 2014 Education.com LLC All Rights Reserved
More worksheets at www.education.com/worksheets

Pool Toys

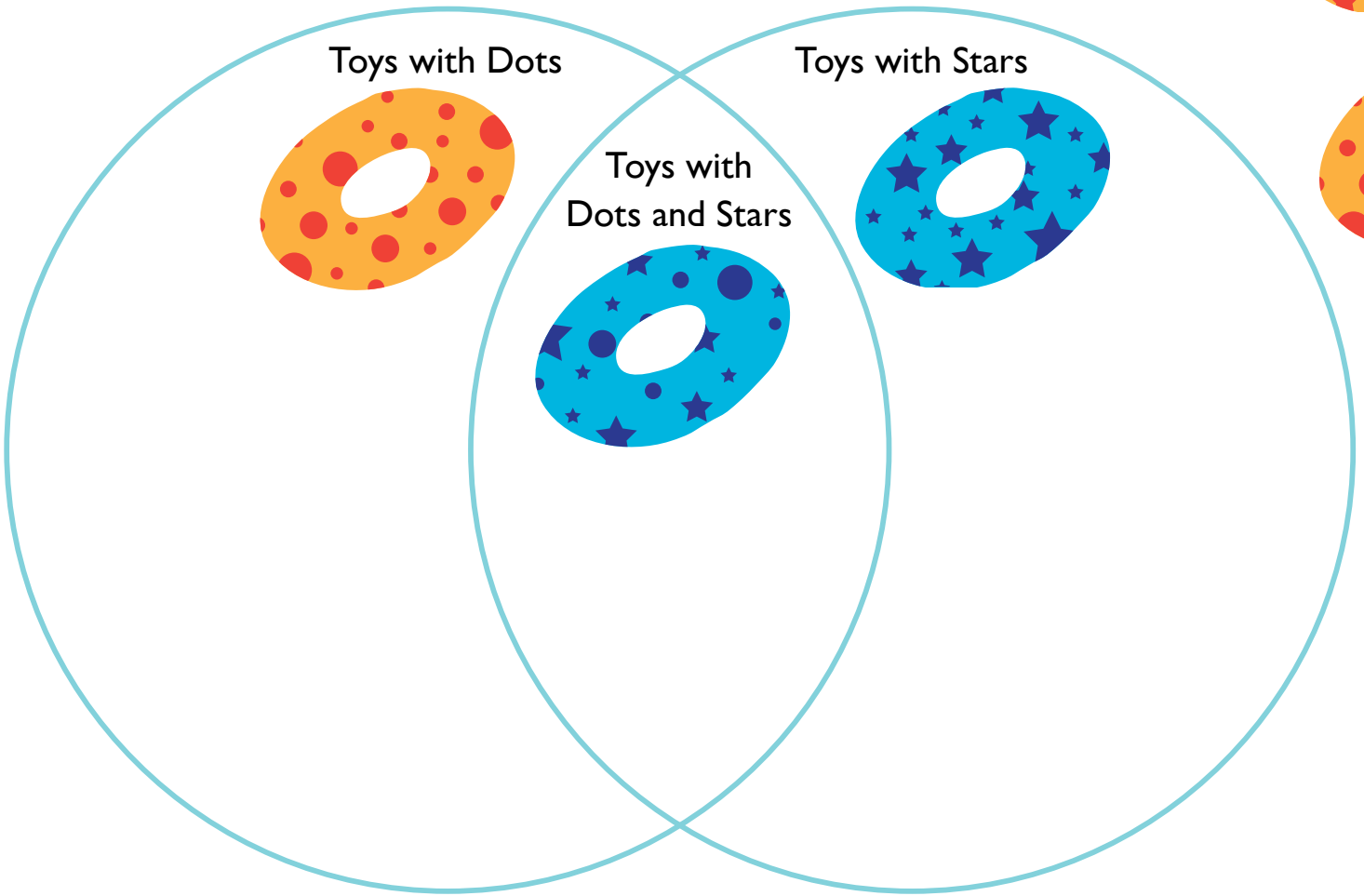

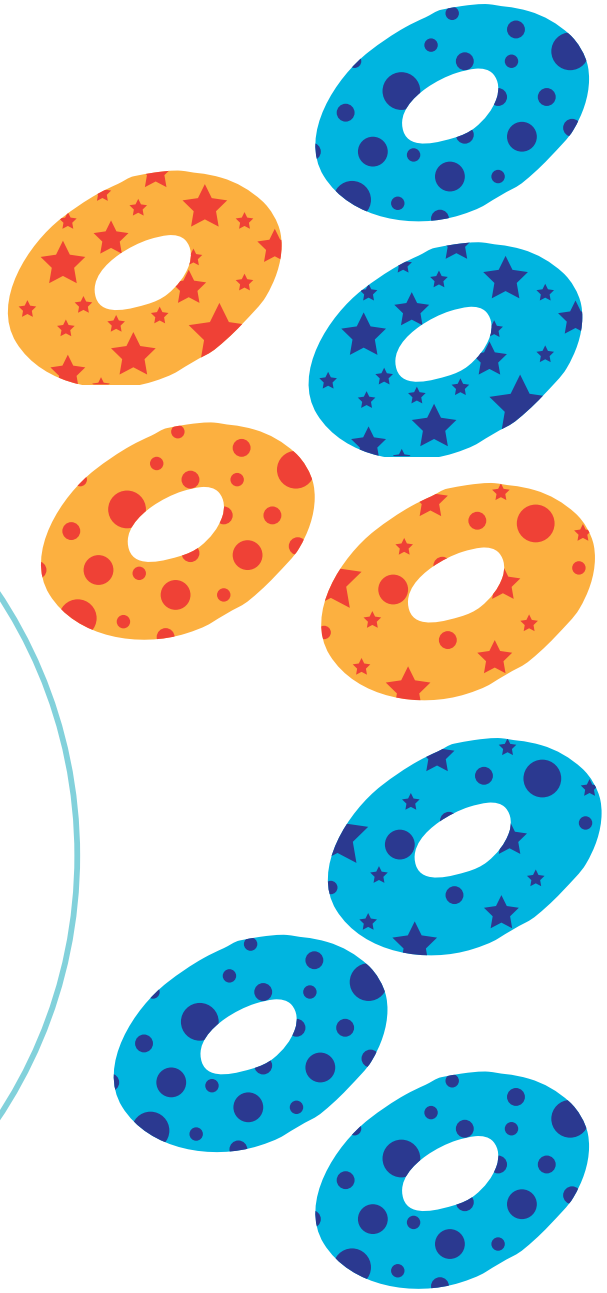

Look at the pool toys next to the Venn diagram. Cut them out and glue or tape them in the correct space in the Venn diagram. See the examples below.

education.com

Copyright © 2014 Education.com LLC All Rights Reserved
More worksheets at www.education.com/worksheets

In the Band Diagram

Each picture respresents an instrument. How many children in the band play each instrument? Color one slice for each instrument, using the colors below.

BLUE

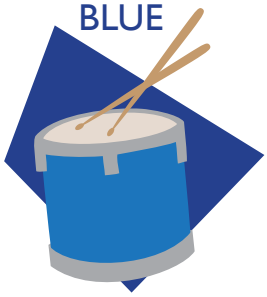

GREEN

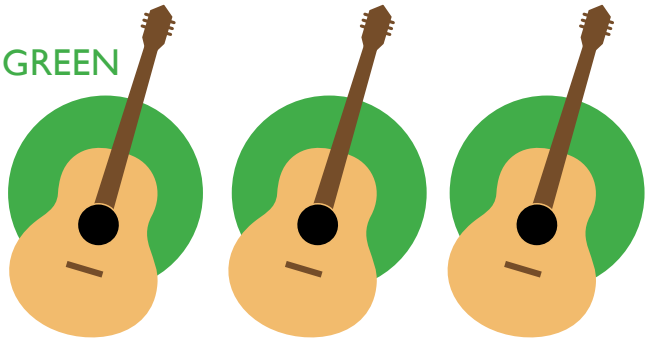

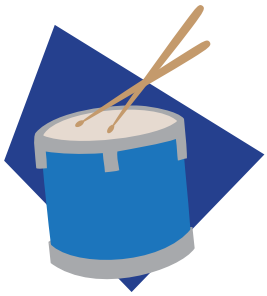

PURPLE

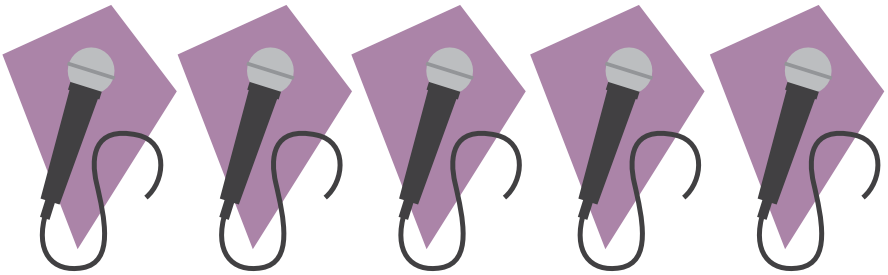

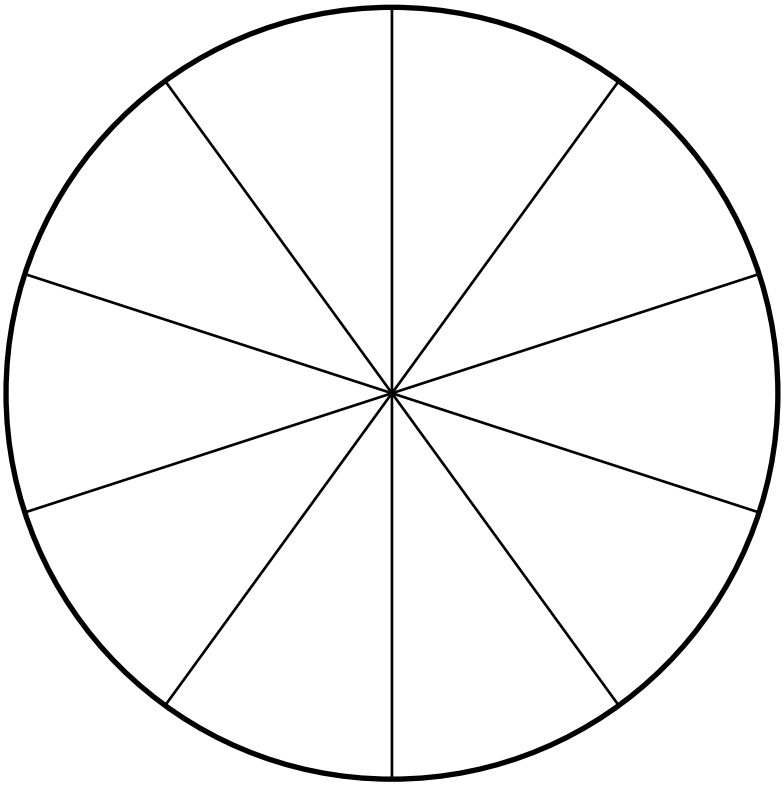

1. How many kids play guitar?

2. How many kids play drums?

3. How many more kids sing than play drums?

4. Each member plays only one instrument. How many kids are in the band?

education.com

Copyright © 2014 Education.com LLC All Rights Reserved
More worksheets at www.education.com/worksheets

A Slice of the Fair

Mike and his friends went to the fair, and they all picked out balloons.

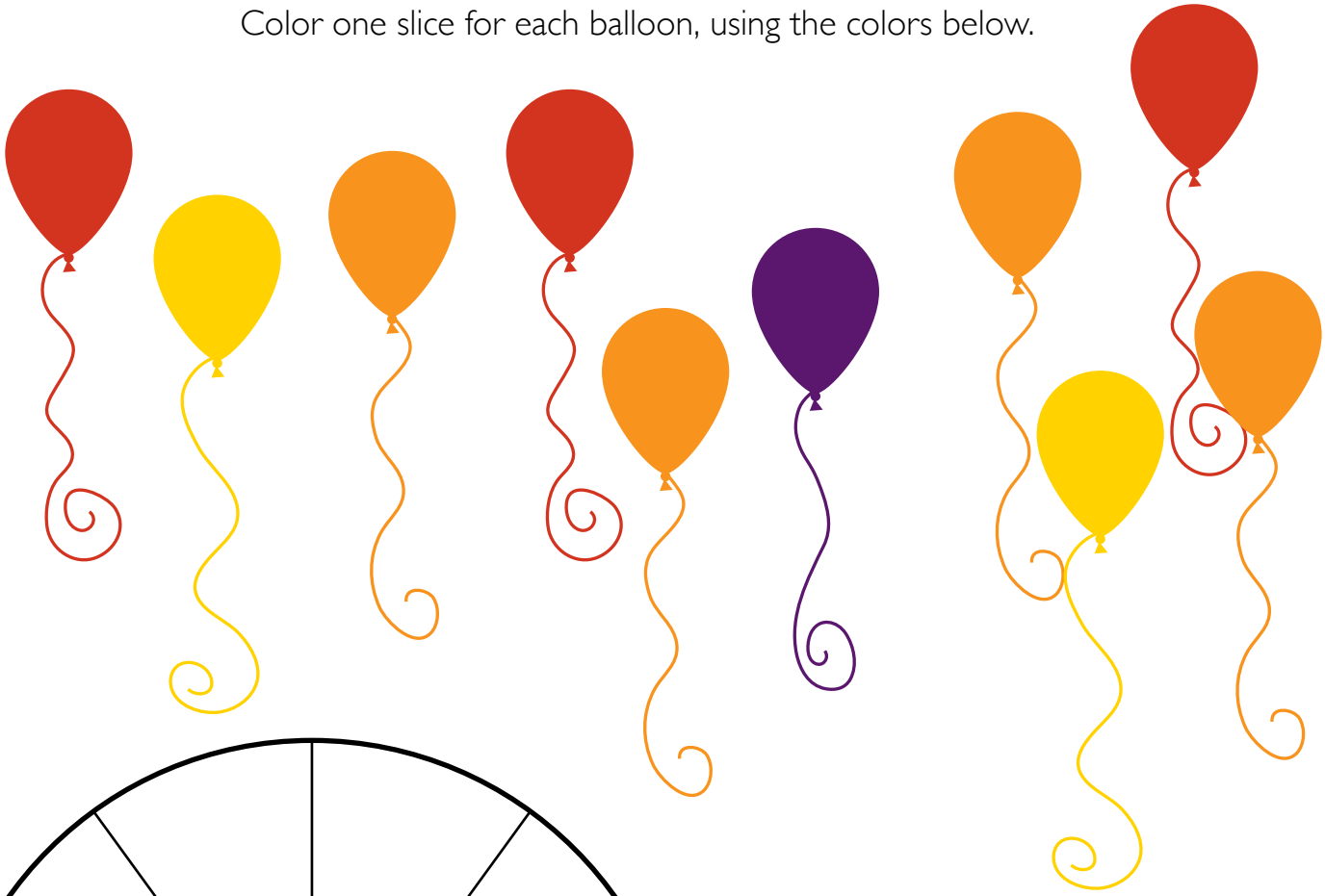

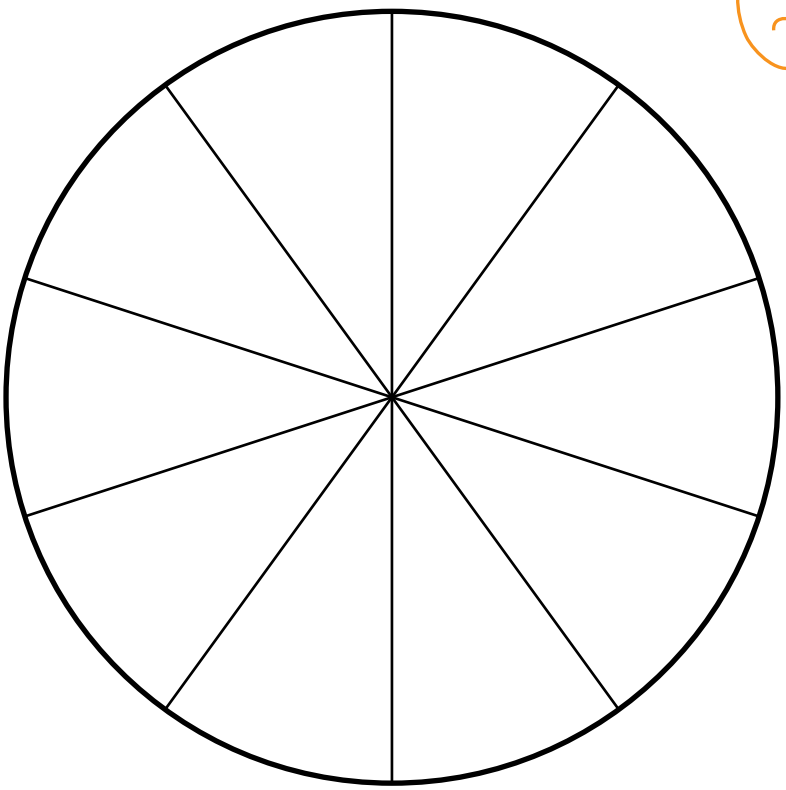

How many different colors of balloons do you see?
Color one slice for each balloon, using the colors below.

1. How many kids picked red balloons?

2. How many kids picked yellow?

3. How many more kids picked orange balloons than purple balloons?

4. How many kids got balloons?

education.com

Copyright © 2014 Education.com LLC All Rights Reserved
More worksheets at www.education.com/worksheets

Coming Up with Questions

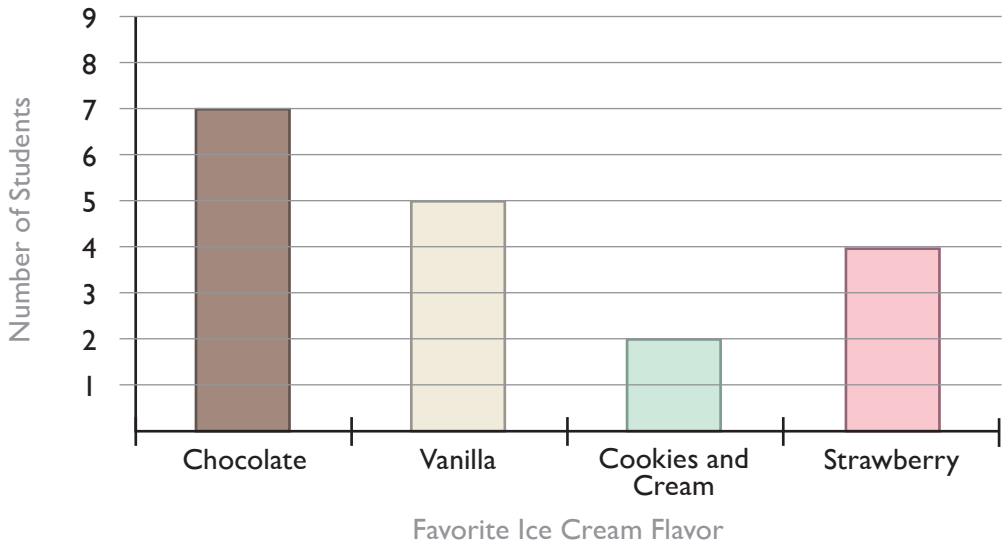

Glenn wanted to know what his friends' favorite flavors of ice cream are, so he surveyed his friends and made a graph of his findings. Look at the bar graph, and come up with three questions about the graph to ask a friend or family member. Write them in the spaces below.

Example: Which flavor of ice cream is the most popular?

education.com

Copyright © 2014 Education.com LLC All Rights Reserved
More worksheets at www.education.com/worksheets

Pictograph Questions

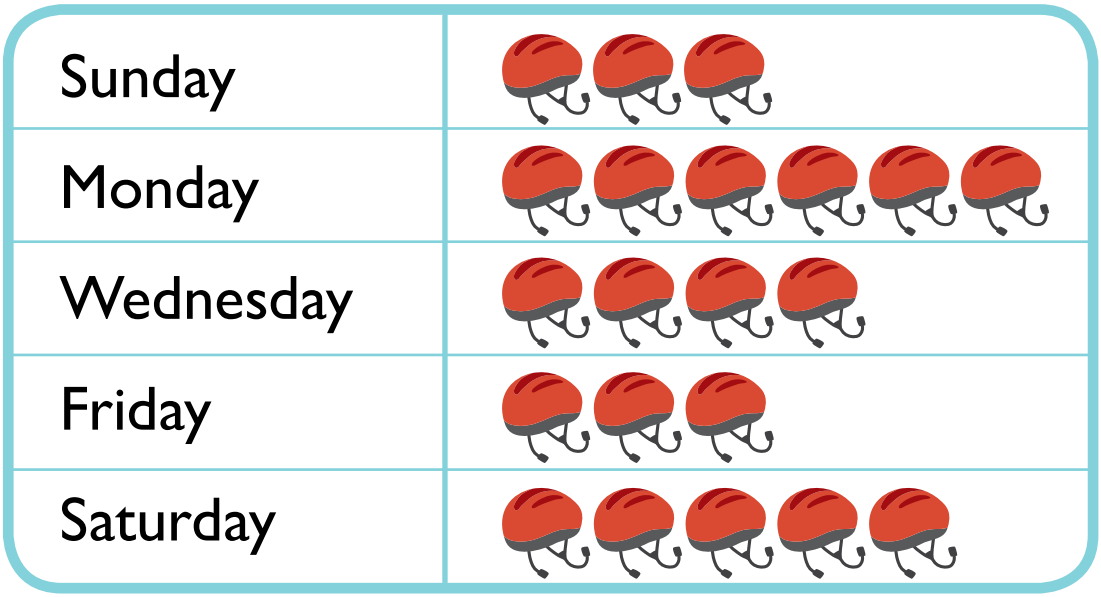

Emily likes to ride her bike, so she decided to make a graph of how much she rides her bike over the course of a week. Look at the pictograph she made, and come up with three questions about the graph to ask a friend or family member. Write them in the spaces below.

= 10 minutes of bike riding

Example: What day did Emily ride her bike the least?

_____

_____

_____

_____

_____

_____

_____

_____

education.com

Copyright © 2014 Education.com LLC All Rights Reserved
More worksheets at www.education.com/worksheets

Venn Diagram Questions

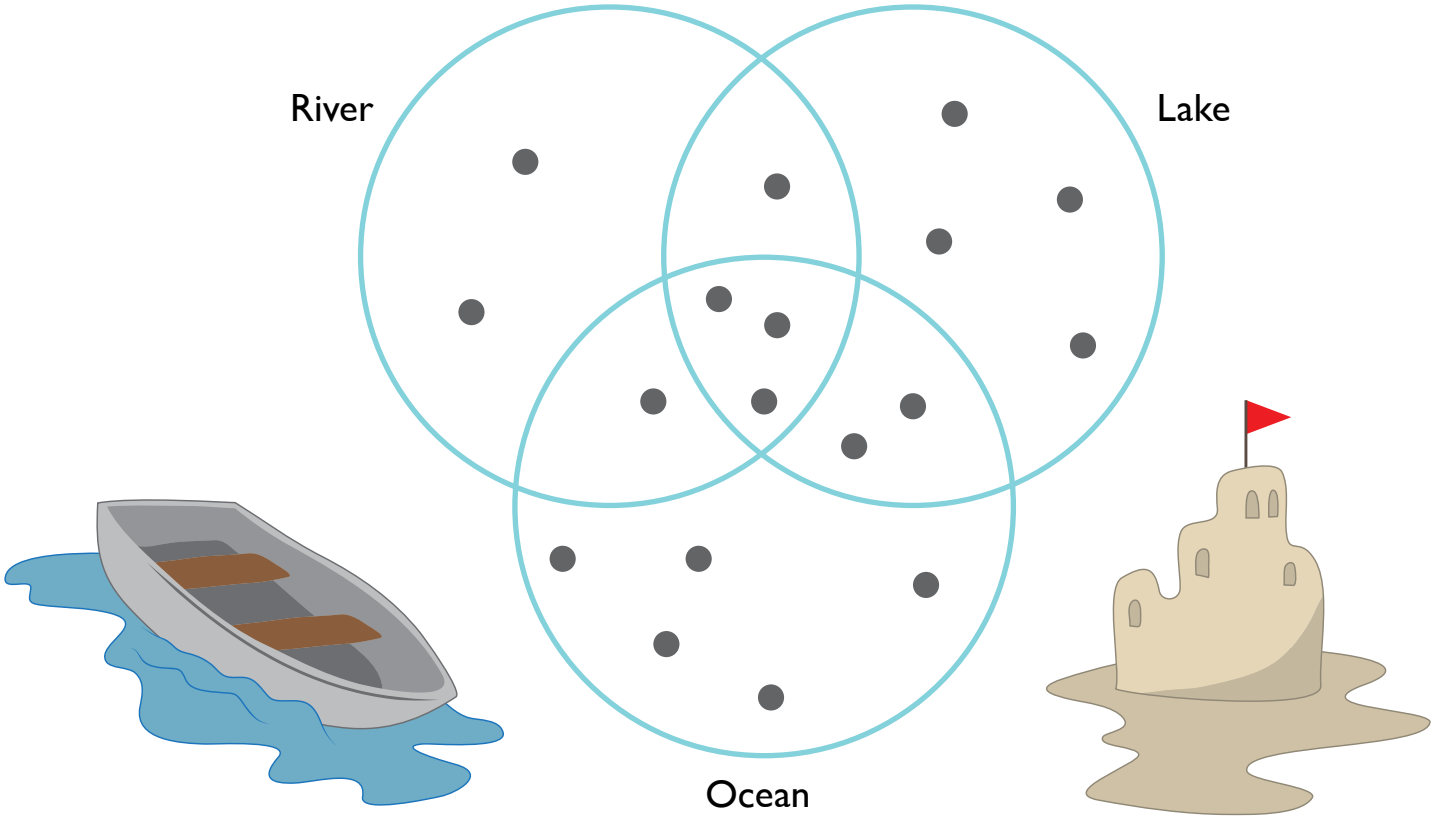

Jordan made a graph of his friends' responses about whether they like the ocean, the lake, or the river better. Look at the Venn diagram, and come up with three questions about the graph to ask a friend or family member. Write them in the spaces below.

Example: How many of Jordan's friends like only the ocean?

_____

_____

_____

_____

_____

_____

_____

education.com

Copyright © 2014 Education.com LLC All Rights Reserved
More worksheets at www.education.com/worksheets

Pie Chart Questions

Sue went to the local pool to survey what kind of pool toys are most popular. Look at the pie graph, and come up with three questions about the graph to ask a friend or family member. Write them in the spaces below.

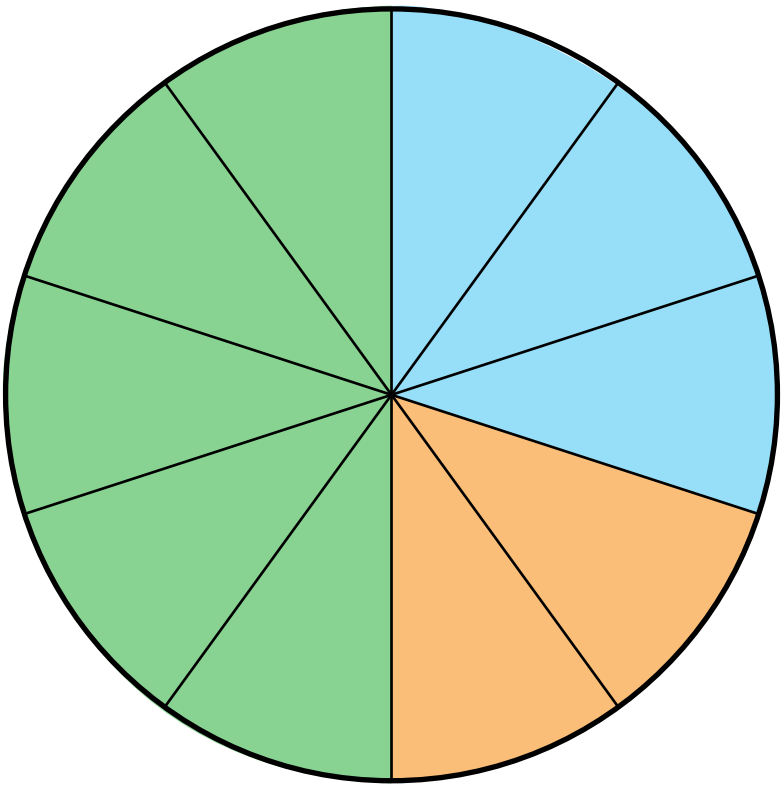

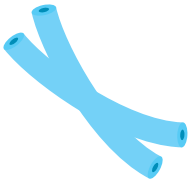

Noodle

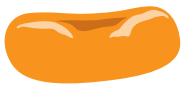

Doughnut

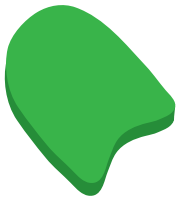

Board

Example: Which pool toy was the most common?

education.com

Copyright © 2014 Education.com LLC All Rights Reserved
More worksheets at www.education.com/worksheets

Great job!

_____

is an Education.com math superstar

education.com