Subtraction:

Facts Practice

1st GRADE

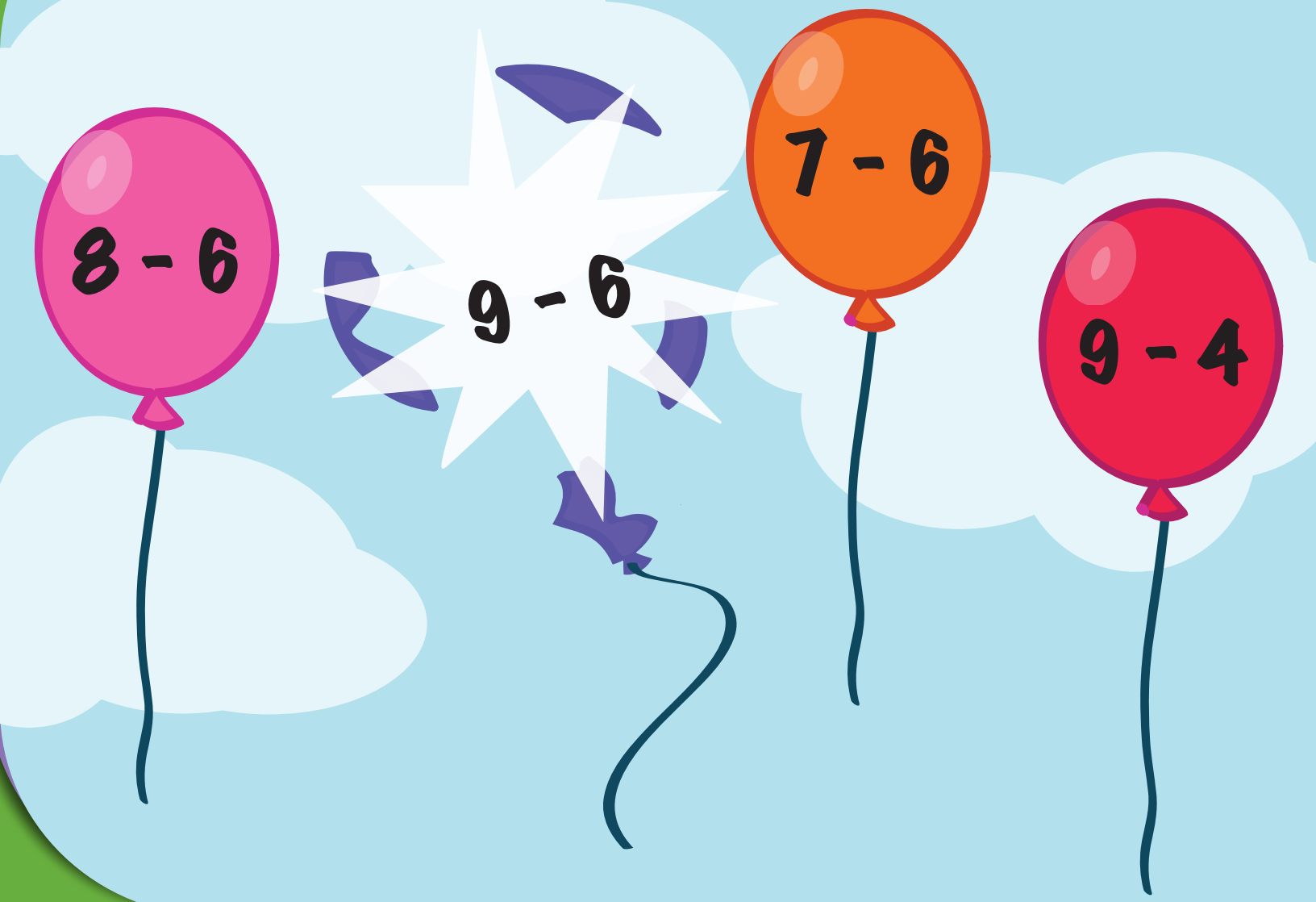

Draw an X to pop all the balloons that equal 3

education.com

Table of Contents

Subtraction: Facts Practice

Coloring Subtraction
Subtraction Surprise! #1
Find the Difference
Subtraction Surprise! #2
Fishing for Answers #1
Simple Subtraction: Two-Digit Subtraction #1
Fishing for Answers #2
Baseball Subtraction
Odd or Even? Practice Subtraction
Basketball Subtraction
Balloon Buster
Simple Subtraction: Two-Digit Subtraction #2
Problem Solving
Math-Go-Round: Subtraction

Certificate of Completion

Want more workbooks? Join Education.com Plus to save time and money.
http://www.education.com/education-plus/

Copyright © 2012 Education.com. All Rights Reserved

Coloring Subtraction

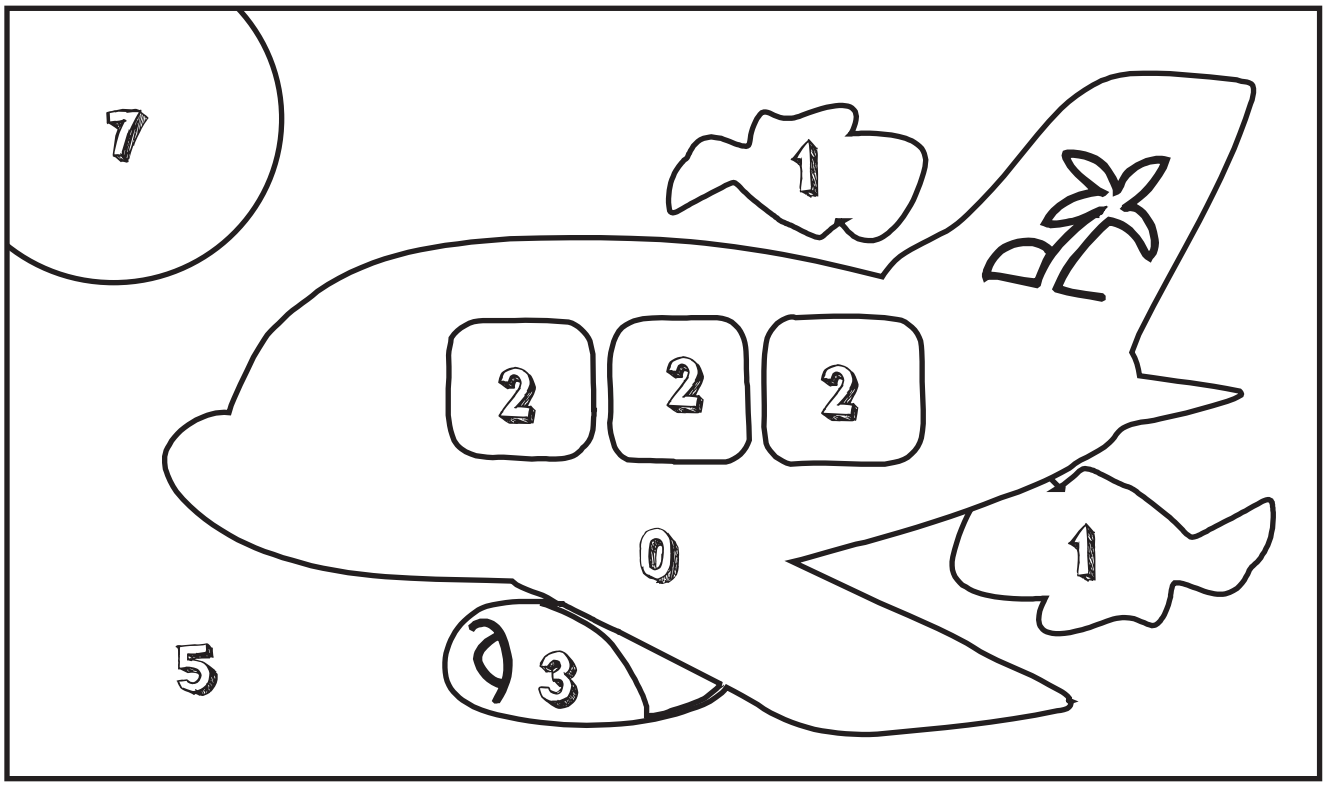

Find the answer to each problem, then use the numbers to color the picture.

8 - 1 = _____ orange

7 - 6 = _____ gray

9 - 4 = _____ blue

6 - 6 = _____ red

3 - 1 = _____ yellow

8 - 5 = _____ black

Copyright 2008-2009 Education.com

Created by : education.com
www.education.com/worksheets

Subtraction Surprise! #24

Subtract the numbers in each box. Write the answer in the blank space. Then, show the answer in tally marks. See example 1.

First Grade

Example 1. 4 – 2 = 2 ||	2. 7 – 3 =__
3. 5 – 3 =__	4. 3 – 3 =__
5. 8 – 6 =__	6. 6 – 3 =__
7. 5 – 4 =__	8. 9 – 4 =__

education.com Copyright 2009-2010 Education.com

Find the Difference

Subtract to find the answer to each problem. Then use the letters next to each equation to find out the answer to the question.

10 - 2 = ___ H	4 - 3 = ___ B	9 - 7 = ___ R	8 - 5 = ___ F	9 - 4 = ___ M
3 - 2 = ___ V	6 - 1 = ___ K	5 - 3 = ___ P	10 - 6 = ___ T	9 - 2 = ___ E
6 - 4 = ___ L	8 - 3 = ___ J	3 - 3 = ___ A	5 - 2 = ___ G	6 - 0 = ___ C

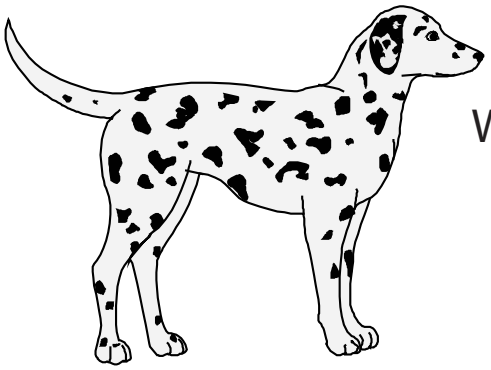

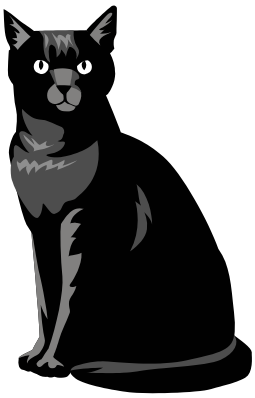

What animal always lands on its feet?

___ ___ ___ ___ ___ ___

4 8 7 6 0 4

Copyright 2008-2009 Education.com

Created by : education.com
www.education.com/worksheets

Subtraction Surprise! #7

Subtract the numbers in each box. Write the answer in the blank space. Then, show the answer in tally marks. See example 1.

First Grade

Example 1. 6 - 1 = 5 𝍸	2. 4 - 1 =__
3. 5 - 4 =__	4. 9 - 8 =__
5. 4 - 2 =__	6. 7 - 4 =__
7. 8 - 4 =__	8. 6 - 5 =__

education.com Copyright 2009-2010 Education.com

Fishing for Answers #17

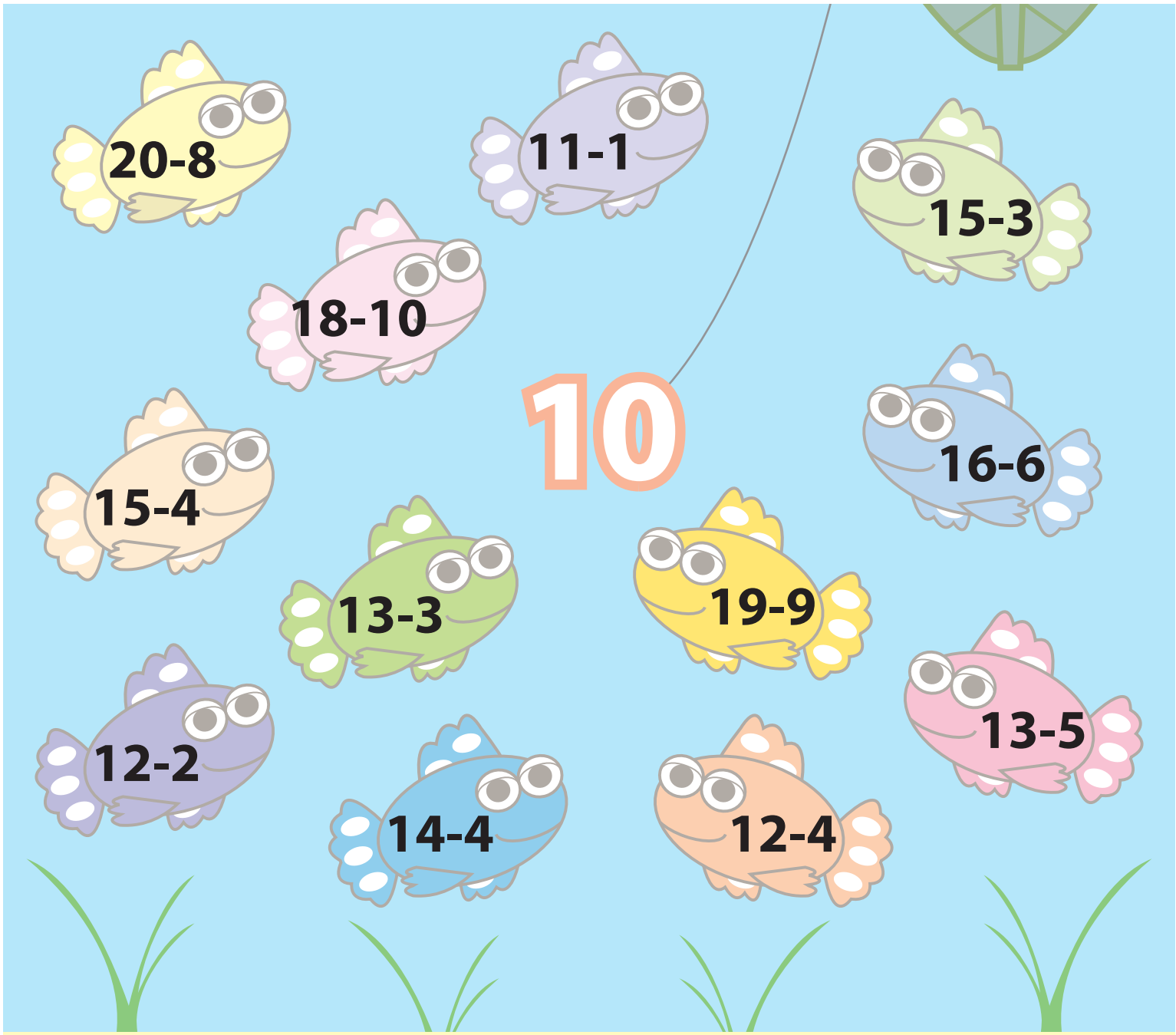

Circle the fish below that show ways of making 10.

education.com Copyright © 2011-2012 by Education.com

SIMPLE SUBTRACTION

Two-Digit Subtraction

Subtract the numbers inside the eggplant and circle the ones that match up to the number on the top.

10

12-2
14-3
16-6
16-5

15

13-2
16-1
17-5
17-2

12

13-1
18-6
13-5
16-2

14

15-2
17-7
12-5
19-5

11

14-3
12-4
19-7
11-3

13

12-2
16-3
14-7
15-5

Copyright 2010-2011 Education.com

created by: education.com
www.education.com/worksheets

Fishing for Answers #21

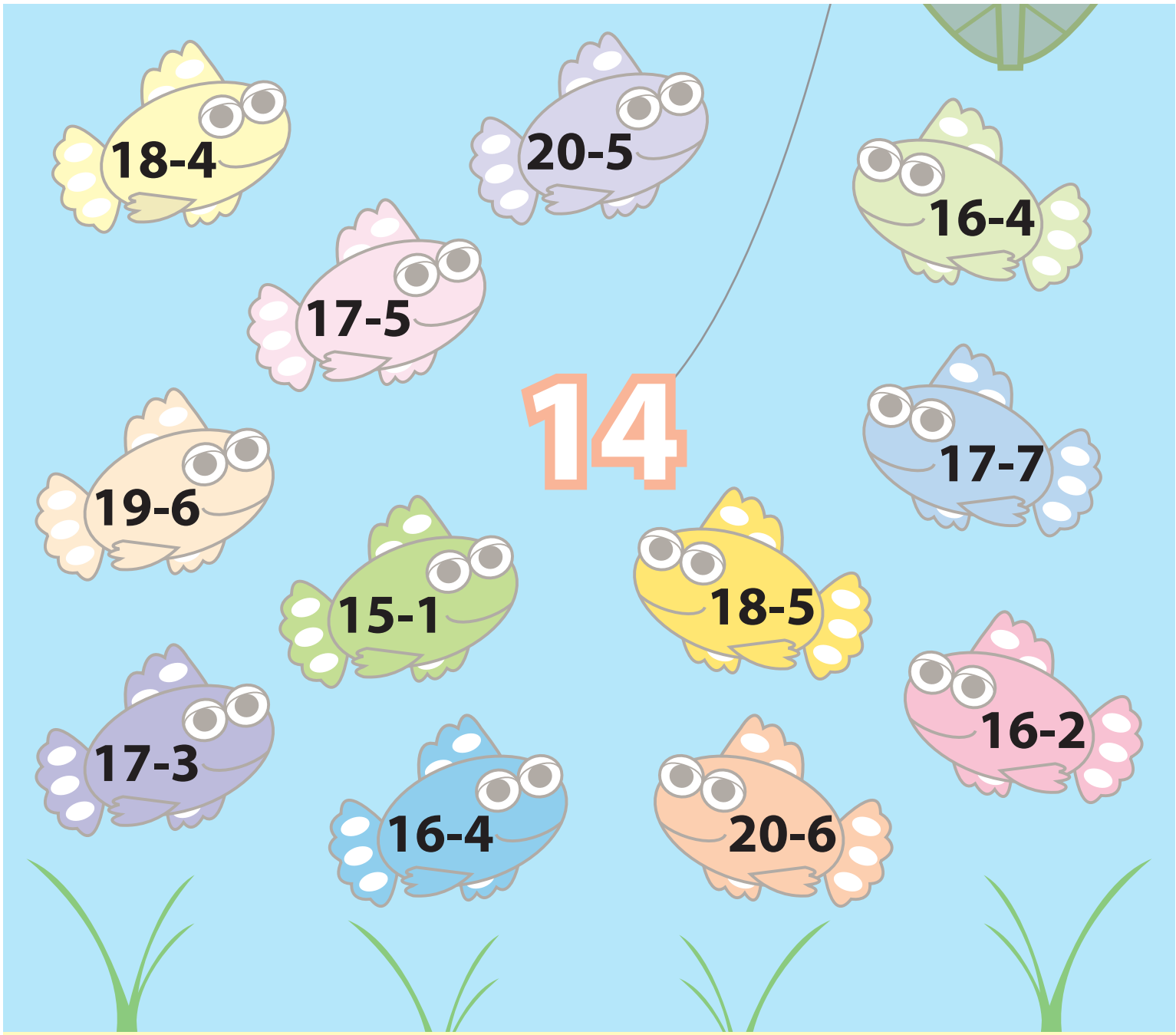

Circle the fish below that show ways of making 14.

education.com Copyright © 2011-2012 by Education.com

BASEBALL SUBTRACTION #4

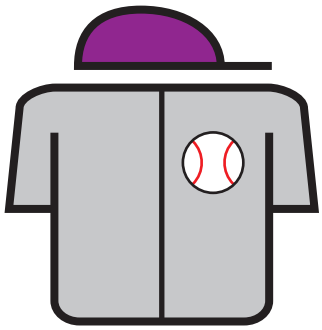

Batter up! Step up to the plate and swing for the fences. Solve the following subtraction problems and you'll be an All-Star!

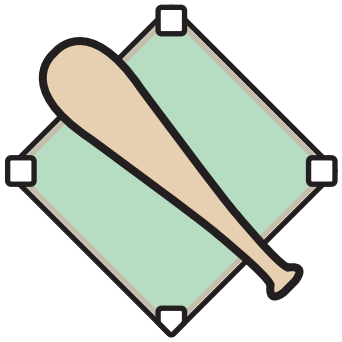

12 - 7 = ___	11 - 2 = ___	20 - 13 = ___	7 - 4 = ___
14 - 4 = ___	24 - 9 = ___	16 - 5 = ___	8 - 6 = ___
18 - 3 = ___	5 - 2 = ___	15 - 8 = ___	9 - 3 = ___

Odd or Even?: Practice Subtraction

Tell whether the numbers are odd or even. Then find the answer. Is the difference odd or even?

6 - 1 = Even - Odd = 5. 5 is an odd number.

7 - 4 = _____ = _____. _____ is an _____ number.

8 - 2 = _____ = _____. _____ is an _____ number.

9 - 7 = _____ = _____. _____ is an _____ number.

4 - 3 = _____ = _____. _____ is an _____ number.

5 - 1 = _____ = _____. _____ is an _____ number.

3 - 2 = _____ = _____. _____ is an _____ number.

10 - 4 = _____ = _____. _____ is an _____ number.

18 - 8 = _____ = _____. _____ is an _____ number.

12 - 3 = _____ = _____. _____ is an _____ number.

20 - 13 = _____ = _____. _____ is an _____ number.

25 - 7 = _____ = _____. _____ is an _____ number.

Do you notice a pattern? What happens when you subtract an even number from an odd number? Is the answer always odd?

education.com Copyright © 2009-2010 by Education.com

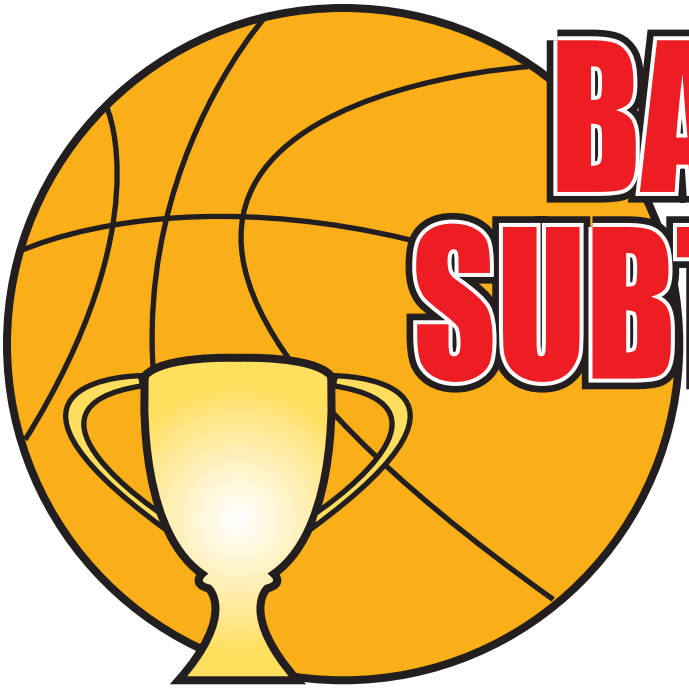

BASKETBALL SUBTRACTION #1

Ready to take the court and run a fast break to learning? Solve the following subtraction problems and you'll be an All-Star!

20 - 10 = ___

15 - 2 = ___

8 - 3 = ___

18 - 7 = ___

9 - 4 = ___

13 - 5 = ___

21 - 14 = ___

16 - 4 = ___

12 - 8 = ___

5 - 3 = ___

11 - 6 = ___

7 - 3 = ___

Copyright 2011-2012 Education.com

Created by : education.com
www.education.com/worksheets

BALLOON BUSTER #15

Draw an **X** to pop all the balloons that equal **15**.

21 – 6	8 + 5	25 – 7	10 + 4	19 – 4
2 + 12	15 – 0	3 + 8	20 – 5	7 + 8
18 – 3	6 + 6	22 – 6	4 + 11	24 – 9
7 + 7	23 – 8	5 + 10	20 – 4	2 + 14
18 – 8	14 + 1	17 – 4	9 + 6	25 – 6

education.com Copyright © 2011-2012 by Education.com

SIMPLE SUBTRACTION

Two-Digit Subtraction

Subtract the numbers inside the pumpkin and circle the ones that match up to the number on the top.

14

19-5 15-3

17-2 12-1

13

17-7 15-2

14-1 13-1

17

19-3 18-1

15-4 19-2

10

11-1 13-4

15-5 12-3

16

19-3 14-2

16-6 17-1

18

19-2 18-1

17-3 20-2

Copyright 2010-2011 Education.com

created by: education.com
www.education.com/worksheets

Problem Solving

Read each story problem and solve.

There are 3 fish in a group.
2 more fish joined them.
How many are all together now?

_____ fish

2 jellyfish are pink.
1 is purple.
How many jellyfish in all?

_____ jellyfish

There are 4 starfish.
2 hid behind the seaweed.
How many are left?

_____ starfish

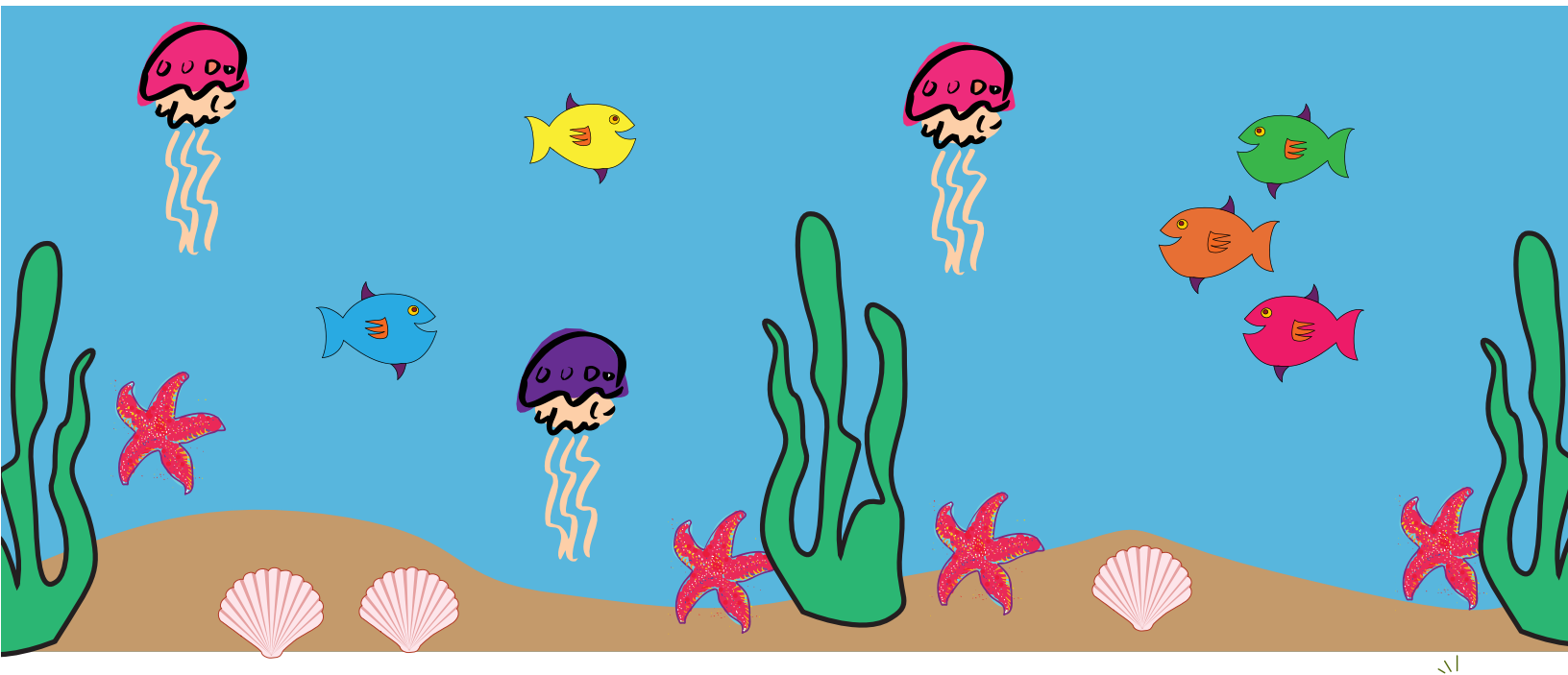

There were 8 shells.
A diver took 5 of them.
How many shells are left?

_____ shells

Created by : education.com
www.education.com/worksheets

Copyright 2008-2009 Education.com

Math-Go-Round

Subtraction | Difficulty: ★★★☆

Find a friend and practice your subtraction skills. Find two coins or game pieces and place them on the square labeled **START**. Choose one of the problems to solve and move your game piece clockwise around the board to that problem's answer.

Keep track of the number of corners you go around on each move. For each one, give yourself a point. The player with the most points at the end is the winner.

Keep score with the table below.

	Player 1	Player 2
Round 1		
Round 2		
Round 3		
Round 4		
Round 5		
Round 6		
Round 7		
Round 8		
Total	____	____

START +1 Point

	146	488	389	174
357	145 - 76	425 - 68	272 - 98	349 - 83
446	514 - 68	260 - 72	341 - 69	506 - 18
272	352 - 95	431 - 76	132 - 68	233 - 87
257	486 - 97	242 - 93	312 - 44	180 - 91
	268	355	89	69

+1 Point

+1 Point

+1 Point

Copyright 2010-2011 Education.com

Great job!

_____

is an Education.com math superstar

education.com