Navigating Numbers 1-100

1st GRADE

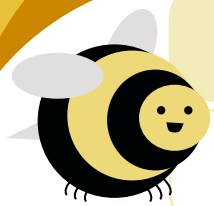

1		3	4	5			8	9	
	12		14			17	18		20
21	22			25	26		28		
		33	34		36			39	40
41		43				47	48		
51				55	56		58	59	
	62	63		65				69	70
	72		74			77	78	79	
81		83		85	86			89	
91				95		97	98		

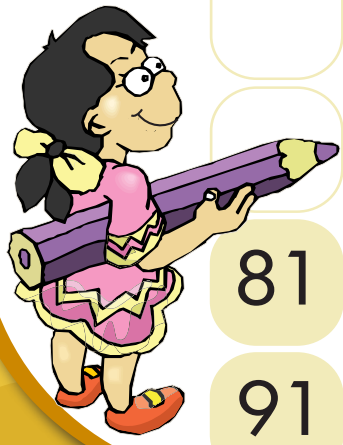

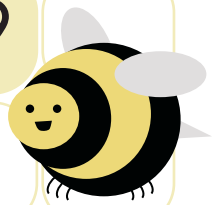

education.com

Table of Contents

Navigating Numbers 1-100

Missing Numbers
Busy Bee
Egg-tastic
Counting from 50 to 100
Before, After and Between
Count by Twos
Hippity Hop
Count by Fives
Missing Numbers: Counting by Fives
Skip Count by 10
Rounding to 10
Skip Counting Practice
Skip Counting by 2s, 5s and 10s
Counting to 150
Counting on Bananas
A Puppy and A Gone: Odd Numbers
Number Patterns
Missing Numbers: 1-100
Number Jigsaw: 1-100
Hundreds of Pieces

Certificate of Completion

Want more workbooks? Join Education.com Plus to save time and money.
http://www.education.com/education-plus/

Copyright © 2013 Education.com. All Rights Reserved

Missing Numbers

Fill in the missing numbers in the chart.

1		3	4	5	6		8	9	10
11		13	14		16	17	18		20
21	22		24	25	26		28	29	30
31	32	33	34	35	36	37	38	39	
	42		44		46	47	48	49	50
51	52	53	54	55	56	57		59	60
61		63		65		67	68	69	
71	72		74	75	76		78	79	80
	82	83	84		86	87	88	89	90
91	92		94	95		97	98		100

Copyright 2008-2009 Education.com

Created by : education.com
www.education.com/worksheets

Busy Bee

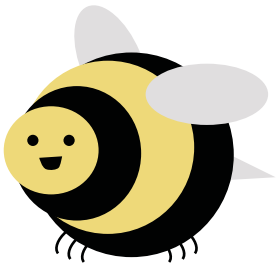

Help Benny the Bee fill in the missing numbers in his honeycomb.

1		3	4	5			8	9	
	12		14			17	18		20
21	22			25	26		28		
		33	34		36			39	40
41		43				47	48		
51				55	56		58	59	
	62	63		65				69	70
	72		74			77	78	79	
81		83		85	86			89	
91				95		97	98		

Copyright 2008-2009 Education.com

Created by : education.com
www.education.com/worksheets

Egg-tastic

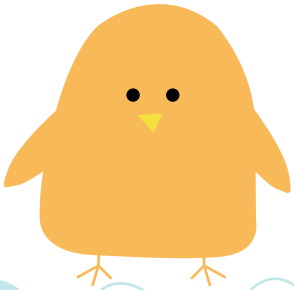

Fill in the missing numbers.

1	2			5		7	8		
			14	15		17		19	20
21		23			26		28	29	
	32	33	34		36	37			
41	42			45		47	48		50
51		53		55	56		58		
		63	64			67	68	69	70
71	72			75		77		79	80
		83	84	85	86		88	89	
91		93		95			98		

Copyright 2008-2009 Education.com

Created by : education.com
www.education.com/worksheets

Counting from 50 to 100

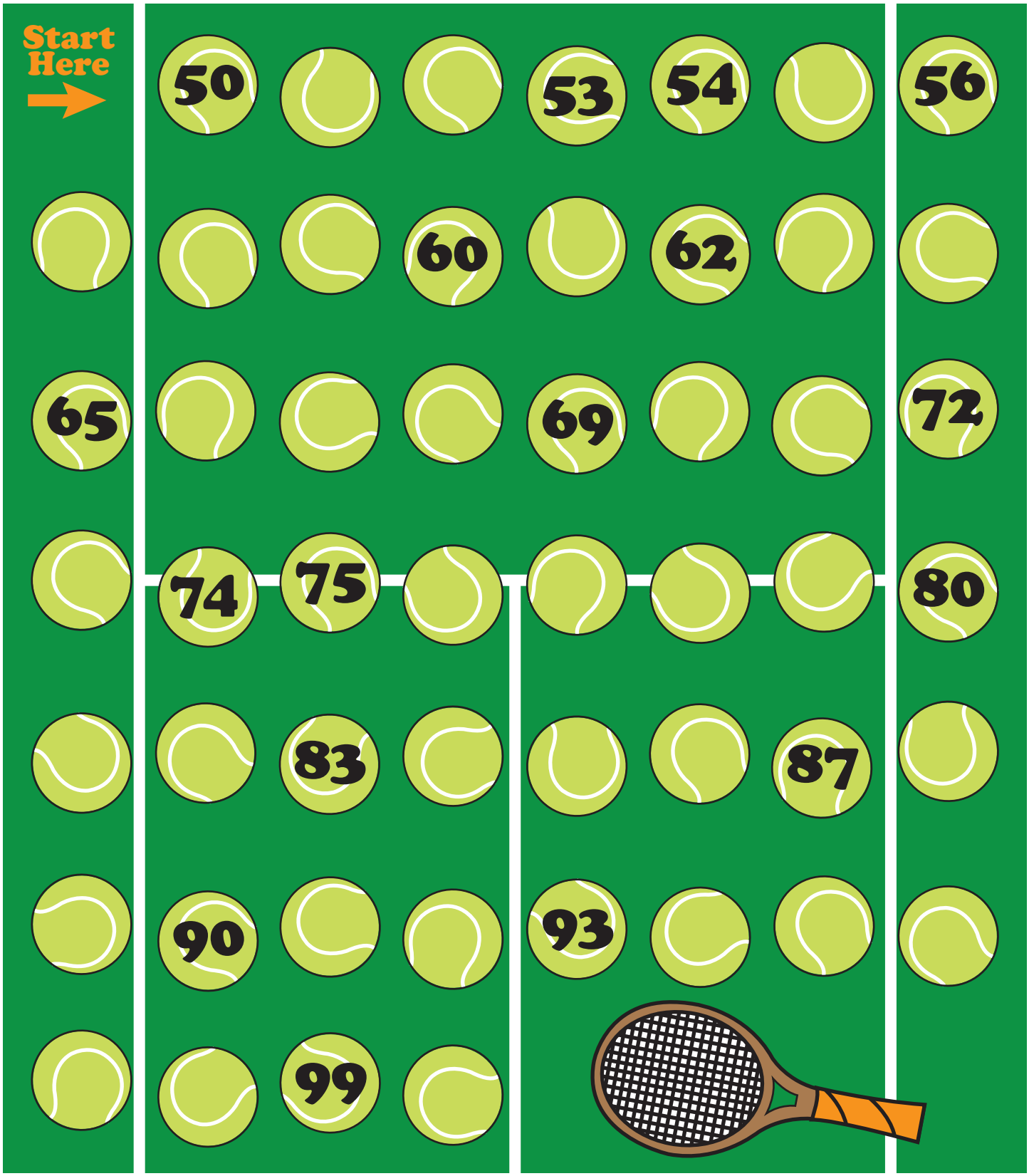

Charlie accidentally spilled his bucket of tennis balls all over the court. He's already picked up the first 50. Can you help him pick up the rest of his tennis balls by counting the balls left on the court?

Copyright © 2012-2013 by Education.com

Before, After and Between

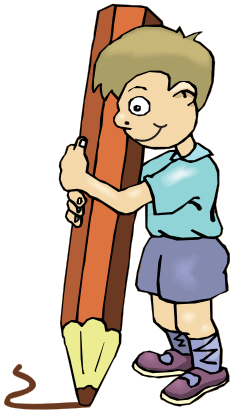

Fill in the missing numbers that come before, after or between the numbers shown.

23, ____ , 25

____ , 60, 61

38, 39, ____

19, ____ , 21

____ , 12, 13

____ , 55, ____

46, 47, ____

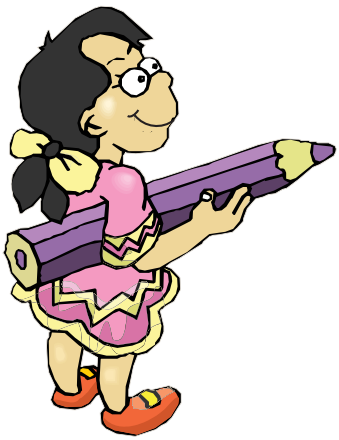

89, ____ , 91

Copyright 2008-2009 Education.com

Created by : education.com
www.education.com/worksheets

Count by Twos

Fill in the missing numbers on the bubbles.

2	4	6	____
____	____	____	16
____	____	____	____
____	____	____	32

If there were three more bubbles, what number would be on the last bubble? ____

Copyright 2008-2009 Education.com

Created by : education.com
www.education.com/worksheets

Hippity Hop

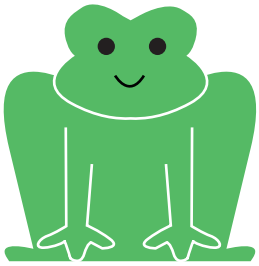

Help Freddy the Frog fill in the missing numbers on the lily pads.

1		3		5		7		9	
11		13		15		17		19	
21		23		25		27		29	
31		33		35		37		39	
41		43		45		47		49	
51		53		55		57		59	
61		63		65		67		69	
71		73		75		77		79	
81		83		85		87		89	
91		93		95		97		99	

Copyright 2008-2009 Education.com

Created by : education.com
www.education.com/worksheets

Count by Fives

Fill in the missing numbers on the shells.

5	____	____	____	25
____	____	____	45	____
____	60	____	____	____
____	____	____	____	100

If there were three more shells, what number would be on the last shell? ____

Copyright 2008-2009 Education.com

Created by : education.com
www.education.com/worksheets

Missing Numbers
Counting by 5s

Fill in the missing numbers in the chart.

1	2	3	4		6	7	8	9	
11	12	13	14		16	17	18	19	
21	22	23	24		26	27	28	29	
31	32	33	34		36	37	38	39	
41	42	43	44		46	47	48	49	
51	52	53	54		56	57	58	59	
61	62	63	64		66	67	68	69	
71	72	73	74		76	77	78	79	
81	82	83	84		86	87	88	89	
91	92	93	94		96	97	98	99	

Copyright 2008-2009 Education.com

Created by : education.com
www.education.com/worksheets

Skip Count by Ten

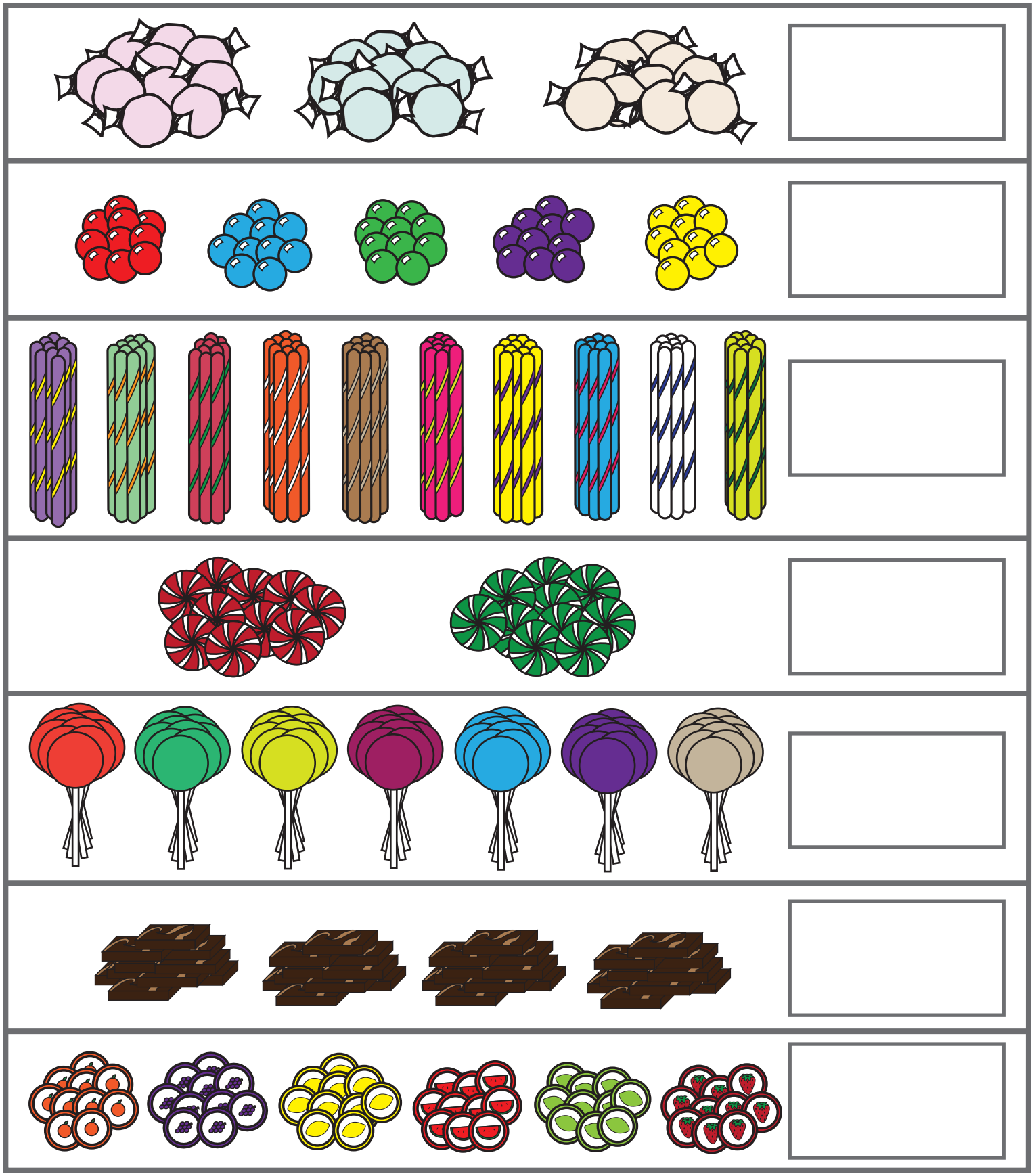

Each pile has ten candies in it. Count by tens and write the total in the box.

Created by: education.com

Copyright © 2012-2013 by Education.com

More worksheets at www.education.com/worksheets

Rounding to 10

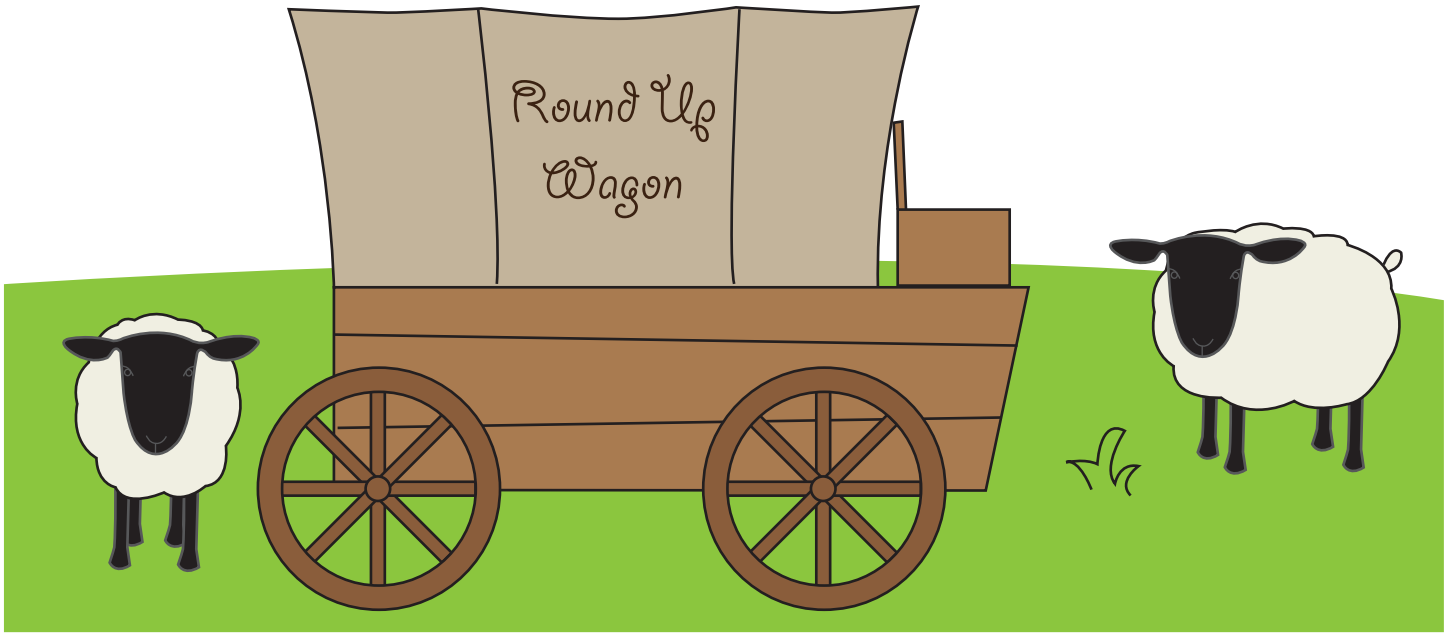

Round the numbers below to the nearest 10. The first one has been done for you.

31 = 30	56 = ____	64 = ____
17 = ____	22 = ____	89 = ____
95 = ____	73 = ____	46 = ____
29 = ____	12 = ____	38 = ____
67 = ____	83 = ____	99 = ____
43 = ____	38 = ____	55 = ____

Copyright © 2012-2013 by Education.com

SKIP COUNTING PRACTICE

Count by 2s. Write in the missing numbers:

1. 16 ◯ ◯ ◯ 22 ◯

2. ◯ ◯ 30 ◯ ◯

Count by 5s. Write in the missing numbers:

3. 25 ◯ ◯ ◯ 45

4. ◯ 55 ◯ ◯ ◯

Count by 10s. Write in the missing numbers:

5. 10 ◯ 30 ◯ ◯

6. ◯ ◯ ◯ 90 ◯

Copyright © 2012-2013 by Education.com

Skip Counting by 2s, 5s and 10s

1. Count by 2s and trace a **red** border around each box that you land on.
2. Then count by 5s and place a **blue** circle around the number in each box that you land on.
3. Finally, count by 10s and place a **green** X over the number in each box that you land on.

1	2	3	4	5	6	7	8	9	10
11	12	13	14	15	16	17	18	19	20
21	22	23	24	25	26	27	28	29	30
31	32	33	34	35	36	37	38	39	40
41	42	43	44	45	46	47	48	49	50
51	52	53	54	55	56	57	58	59	60
61	62	63	64	65	66	67	68	69	70
71	72	73	74	75	76	77	78	79	80
81	82	83	84	85	86	87	88	89	90
91	92	93	94	95	96	97	98	99	100

Challenge

1. If you keep counting on from 100, what is the next number you will trace in **red**?
2. If you keep counting on from 100, what is the next number you will circle in **blue**?
3. If you keep counting on from 100, what is the next number you will X in **green**?

Created by: education.com Copyright © 2012-2013 by Education.com More worksheets at www.education.com/worksheets

Counting to 150

Use this chart to help you count past 100! Fill in the missing numbers starting with 101.

1	2	3	4	5	6	7	8	9	10
11	12	13	14	15	16	17	18	19	20
21	22	23	24	25	26	27	28	29	30
31	32	33	34	35	36	37	38	39	40
41	42	43	44	45	46	47	48	49	50
51	52	53	54	55	56	57	58	59	60
61	62	63	64	65	66	67	68	69	70
71	72	73	74	75	76	77	78	79	80
81	82	83	84	85	86	87	88	89	90
91	92	93	94	95	96	97	98	99	100

Created by: education.com Copyright © 2012-2013 by Education.com More worksheets at www.education.com/worksheets

Counting on Bananas

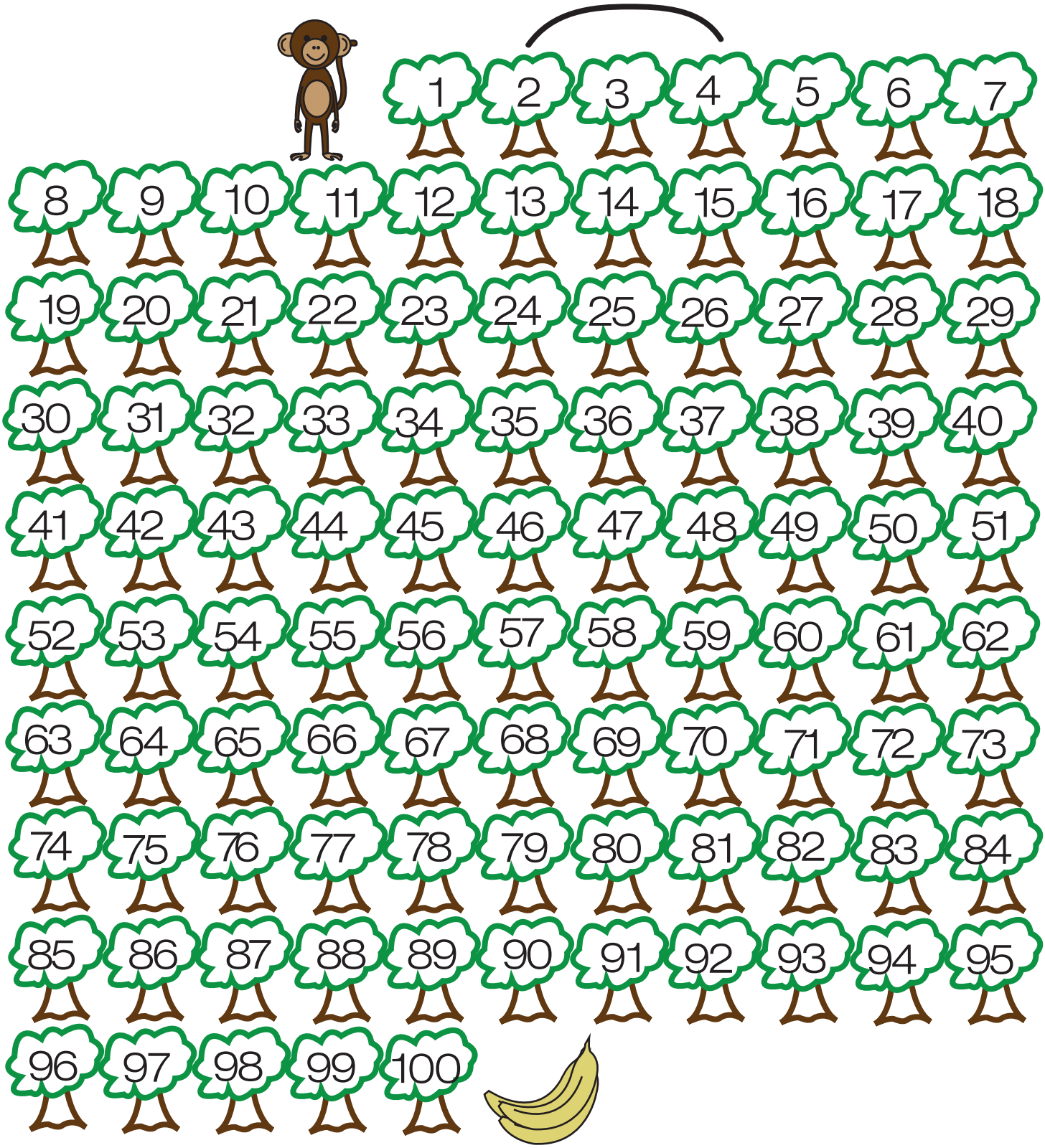

Can you help Milo the Monkey find his bunch of bananas?
Connect the even numbers (in order) to show Milo which trees to swing to!

Created by: education.com Copyright © 2013-2014 by Education.com More worksheets at www.education.com/worksheets

A Puppy and A Bone: Odd Numbers

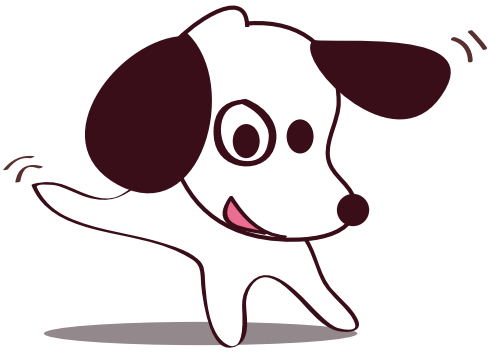

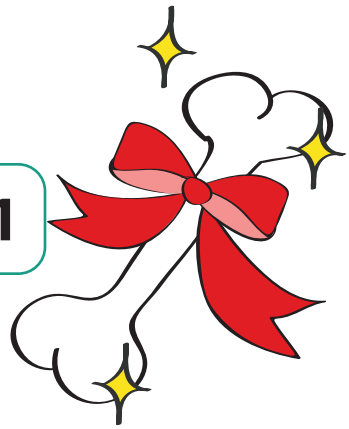

Help puppy fetch his bone by coloring the spaces with odd numbers to show the path.

24

9 3 27 11 5

15 28 44 16 52 43

12

74 19 33 17 51 95 2

66 40 25 32 84 100

26 71 57 41 63 88 54

23 99 108 142 70 2

67 49 123 83 74

48 36 20 1 111 81

education.com Copyright © 2009-2010 by Education.com

Number Patterns

1. Draw a star over the number 32. Now circle the number that is 10 more than 32. Now circle the number that is 10 less than 32. **Can you see a pattern forming? Complete this row on the hundreds chart using stars and circles.**

2. Find the number 3 and color that box red. Now skip-count by 3s all the way down the hundreds chart. Color each box you land on red as well. Can you see a pattern forming?

3. Find the number 5 and put a blue X in that box. Start counting by 5s until you get to the end of the nundreds chart. Place a blue X in each box you land on. Can you see a pattern forming?

1	2	3	4	5	6	7	8	9	10
11	12	13	14	15	16	17	18	19	20
21	22	23	24	25	26	27	28	29	30
31	32	33	34	35	36	37	38	39	40
41	42	43	44	45	46	47	48	49	50
51	52	53	54	55	56	57	58	59	60
61	62	63	64	65	66	67	68	69	70
71	72	73	74	75	76	77	78	79	80
81	82	83	84	85	86	87	88	89	90
91	92	93	94	95	96	97	98	99	100

4. Now look at your hundreds chart carefully. Do any of the patterns you made overlap? Use the empty space below to write down all of the numbers from the hundreds chart that shared more than one pattern. Don't forget to separate all of your numbers using a comma!

****Challenge: Can you write all of your answers in order from smallest to largest? Give it try!**

Created by: education.com Copyright © 2013-2014 by Education.com More worksheets at www.education.com/worksheets

Missing Numbers: 1-100

This hundreds chart is missing some numbers. Use your knowledge of number patterns to fill in the chart! You may work in any order you choose! Which pattern is easiest to fill in? You decide!

1	2	★	4	5	6	★	★	9	10
11	★	13	14	★	★	17	18	19	20
21	22	23	★	25	★	27	28	29	★
★	32	33	34	35	36	★	38	★	40
41	42	★	44	★	46	47	★	49	50
51	★	★	54	55	56	57	58	59	★
61	62	63	★	65	★	67	68	★	70
★	72	73	74	75	76	★	★	79	80
★	82	83	★	85	86	87	★	89	90
91	★	93	94	95	★	97	98	★	100

Created by: education.com Copyright © 2013-2014 by Education.com More worksheets at www.education.com/worksheets

Number Jigsaw: 1-100

Cut this hundreds chart into jigsaw pieces using the colored lines as a guide. Then mix up the pieces and try to put them back together again! Play again with a friend!

1	2	3	4	5	6	7	8	9	10
11	12	13	14	15	16	17	18	19	20
21	22	23	24	25	26	27	28	29	30
31	32	33	34	35	36	37	38	39	40
41	42	43	44	45	46	47	48	49	50
51	52	53	54	55	56	57	58	59	60
61	62	63	64	65	66	67	68	69	70
71	72	73	74	75	76	77	78	79	80
81	82	83	84	85	86	87	88	89	90
91	92	93	94	95	96	97	98	99	100

Created by: education.com Copyright © 2013-2014 by Education.com More worksheets at www.education.com/worksheets

Hundreds of Pieces!

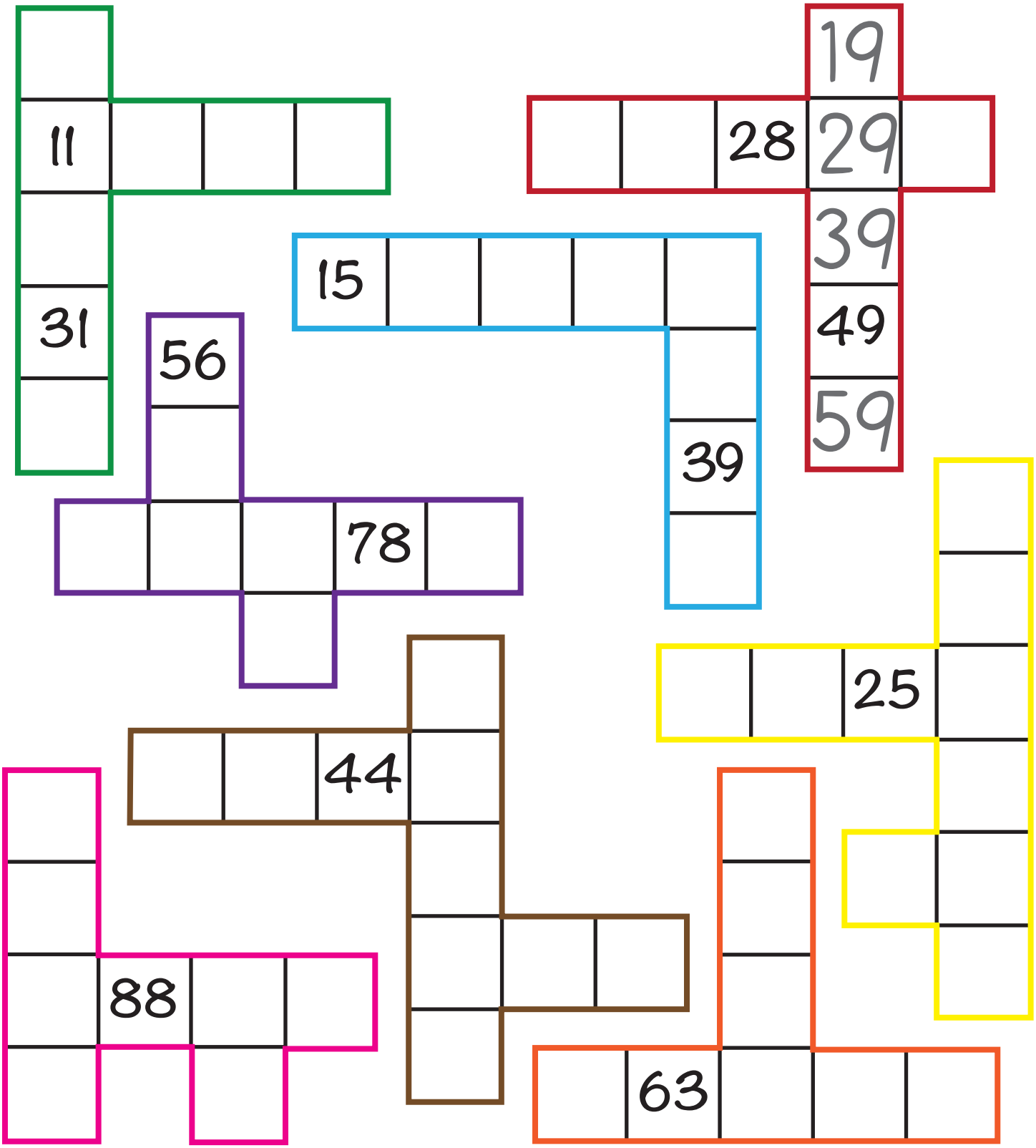

Use your knowledge of the hundreds chart to fill in the empty boxes on the puzzle pieces below!

Created by: education.com Copyright © 2013-2014 by Education.com

Great job!

_____

is an Education.com math superstar

education.com