Exploring

FRACTIONS and DECIMALS

3RD Grade

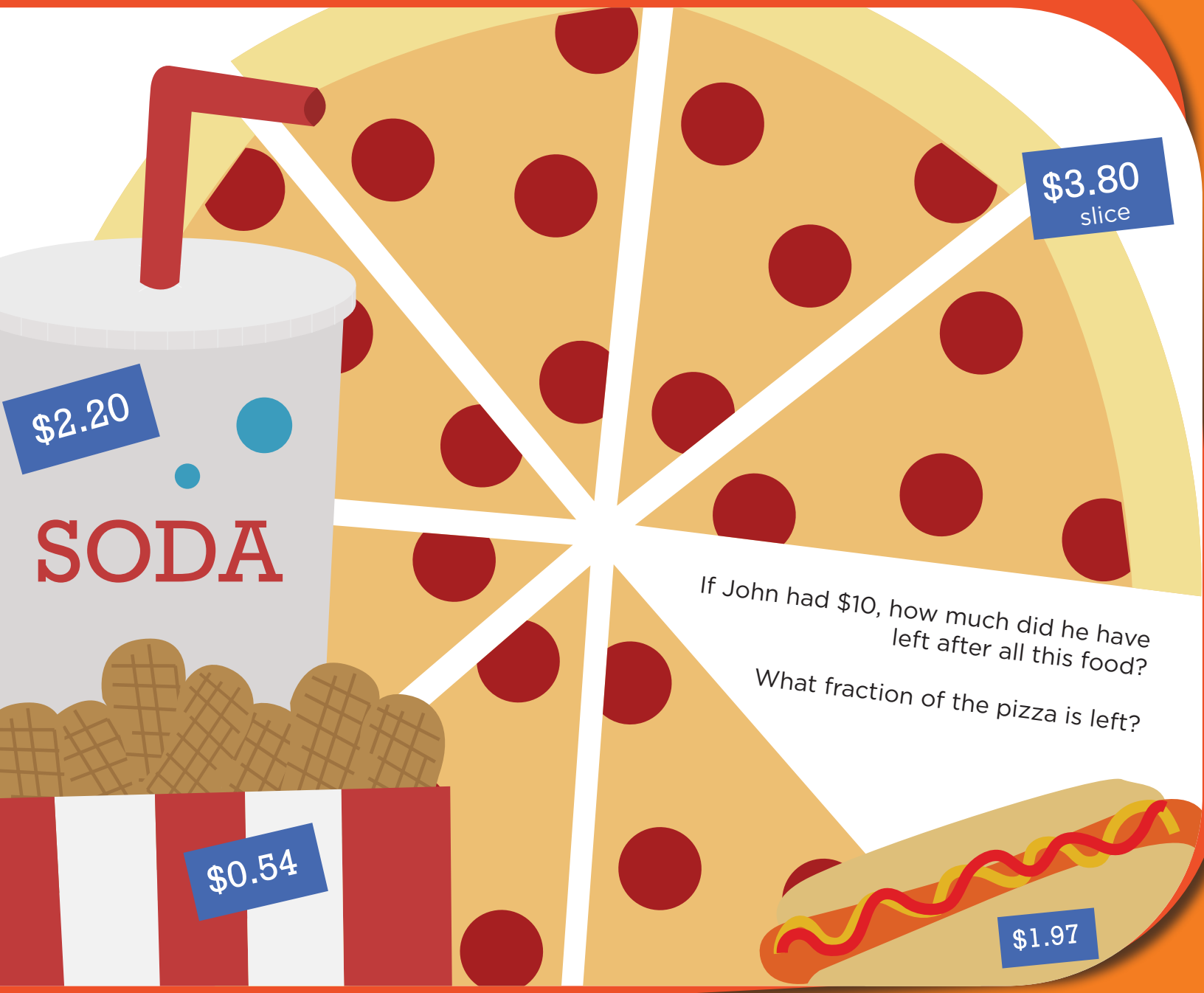

If John had $10, how much did he have left after all this food?

What fraction of the pizza is left?

education.com

Table of Contents

Exploring Fractions & Decimals

Fun Fractions *
Party Fractions *
Buttons, Buttons *
Tropical Fruit Fractions *
Equal Fractions *
They're the Same! *
Adding Fractions *
Coconut Addition *
Subtracting Fractions *
Hula Subtraction *
Fraction Action *
In the Classroom *
Who Ate More? *
My Recipes *
Gallon Man
Lock & Key *
Tenths Place *
Decimal Addition *
Decimal Subtraction *
Pet Shop *
Art Museum Gift Shop *
Ballpark Snacks *

Certificate of Completion
Answer Sheets

** Has an Answer Sheet*

Want more workbooks? Join Education.com Plus to save time and money.
http://www.education.com/education-plus/

Copyright © 2012 Education.com. All Rights Reserved

Fun Fractions

What fraction of the shape has been colored?
Write the fraction under the shape.

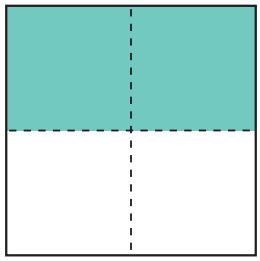

$\frac{\square}{\square}$

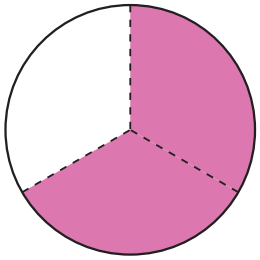

$\frac{\square}{\square}$

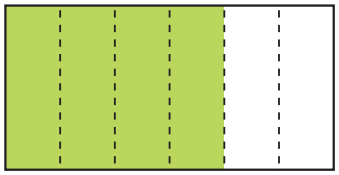

$\frac{\square}{\square}$

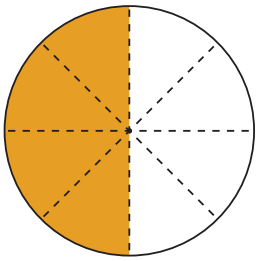

$\frac{\square}{\square}$

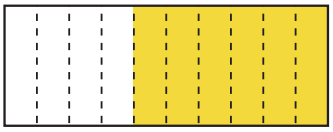

$\frac{\square}{\square}$

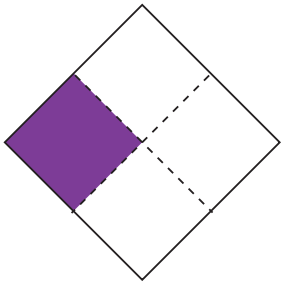

$\frac{\square}{\square}$

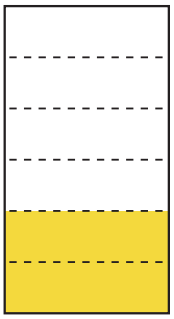

$\frac{\square}{\square}$

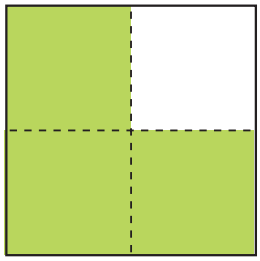

$\frac{\square}{\square}$

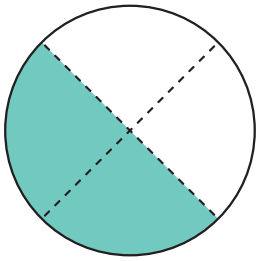

$\frac{\square}{\square}$

Copyright 2008-2009 Education.com

Created by : education.com
www.education.com/worksheets

Party Fractions

Color the shapes.

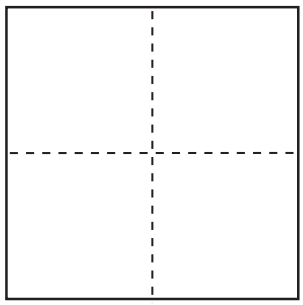

Color $\frac{3}{4}$ of this square blue.

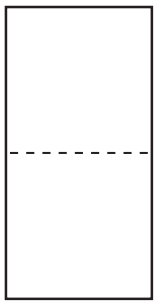

Color $\frac{1}{2}$ of this rectangle purple.

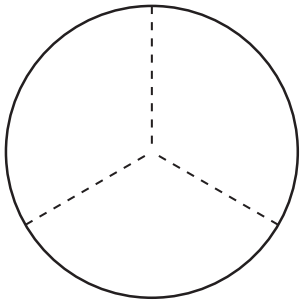

Color $\frac{2}{3}$ of this circle orange.

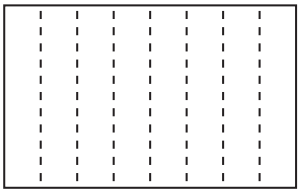

Color $\frac{2}{8}$ of this rectangle green.

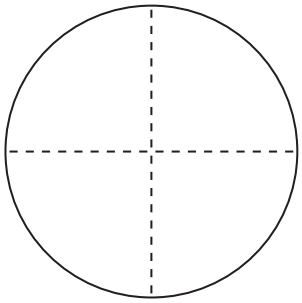

Color $\frac{2}{4}$ of this circle yellow.

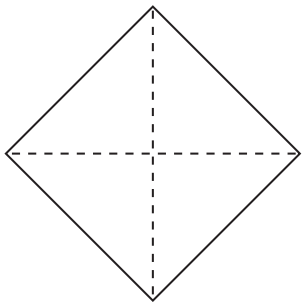

Color $\frac{1}{4}$ of this diamond pink.

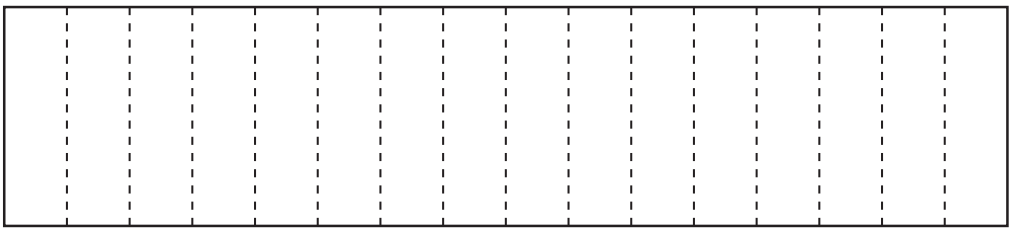

Color $\frac{1}{16}$ of this rectangle orange.

Color $\frac{4}{16}$ of this rectangle purple.

Color $\frac{2}{16}$ of this rectangle green.

Color $\frac{3}{16}$ of this rectangle blue.

Color $\frac{5}{16}$ of this rectangle pink.

What fraction of the rectange is left white? $\frac{\square}{\square}$

Copyright 2008-2009 Education.com

Created by : education.com
www.education.com/worksheets

Buttons, Buttons

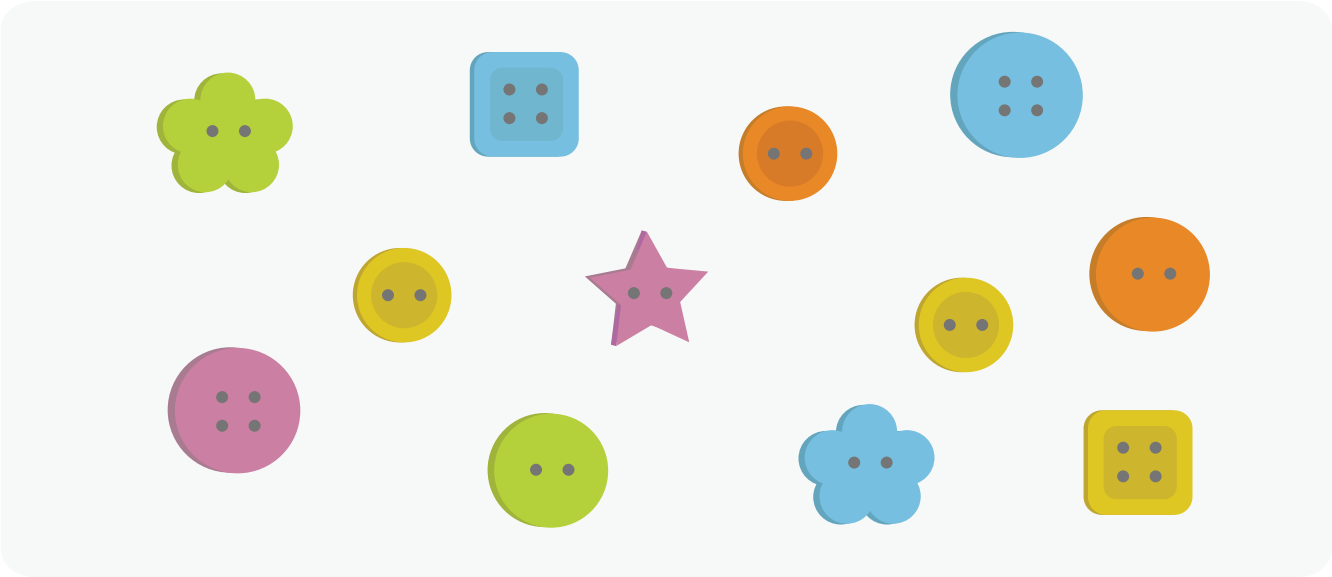

Use the picture to answer the questions.

What fraction of the buttons are blue? $\frac{\square}{\square}$

What fraction of the buttons are green? $\frac{\square}{\square}$

What fraction of the buttons are stars? $\frac{\square}{\square}$

What fraction of the buttons have 2 holes? $\frac{\square}{\square}$

What fraction of the buttons are circles? $\frac{\square}{\square}$

What fraction of the buttons have 4 holes? $\frac{\square}{\square}$

Copyright 2008-2009 Education.com

Created by : education.com
www.education.com/worksheets

Tropical Fruit Fractions

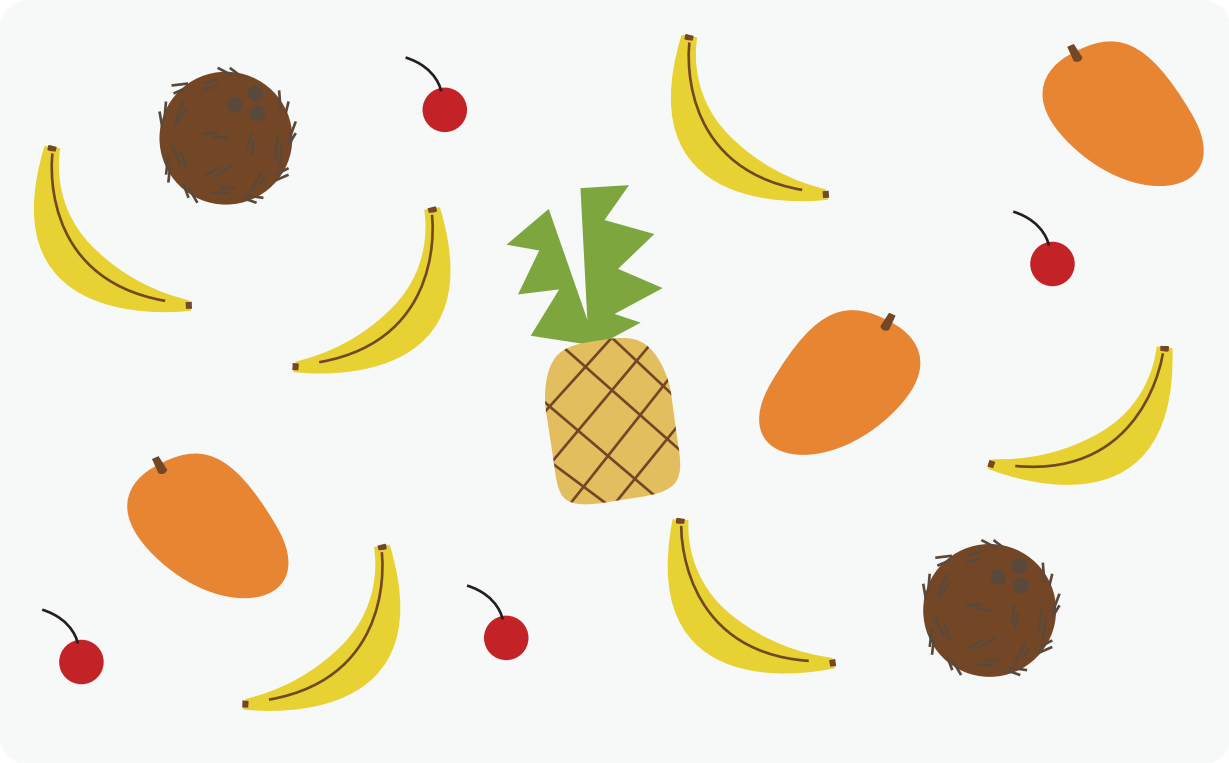

Use the picture to answer the questions.

What fraction of the fruits are cherries? $\frac{\square}{\square}$

What fraction of the fruits are coconuts? $\frac{\square}{\square}$

What fraction of the fruits are pineapples? $\frac{\square}{\square}$

What fraction of the fruits are mangoes? $\frac{\square}{\square}$

What fraction of the fruits are bananas? $\frac{\square}{\square}$

Copyright 2008-2009 Education.com

Created by : education.com
www.education.com/worksheets

Math
Fractions

Equal Fractions

Look at the shaded areas of the pictures below, then circle the ones that are equal.

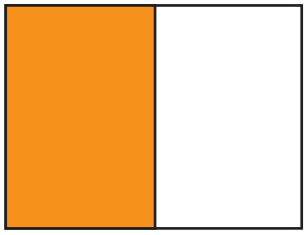

$\frac{1}{2}$

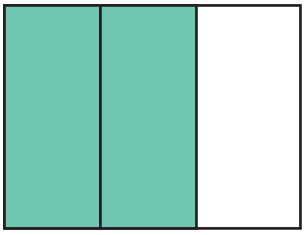

$\frac{2}{3}$

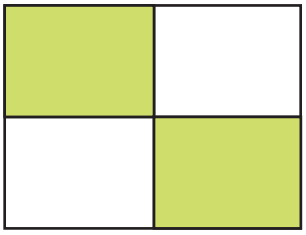

$\frac{2}{4}$

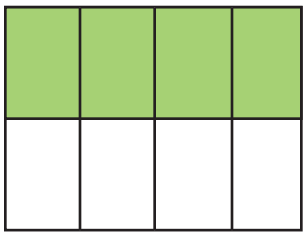

$\frac{4}{8}$

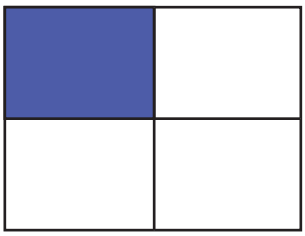

$\frac{1}{4}$

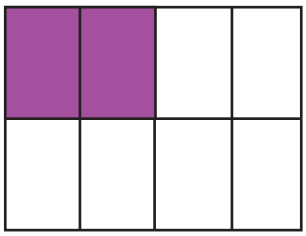

$\frac{2}{8}$

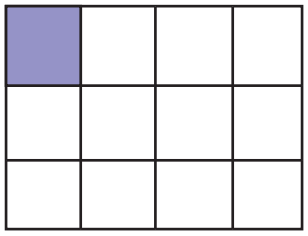

$\frac{1}{12}$

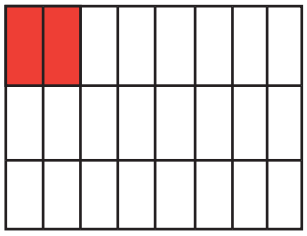

$\frac{2}{24}$

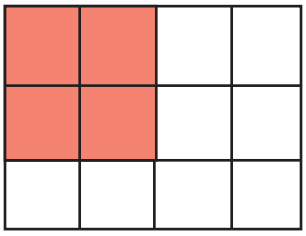

$\frac{4}{12}$

Look at the fraction on the left. Color the boxes on the right so they are each equal to the one on the left.

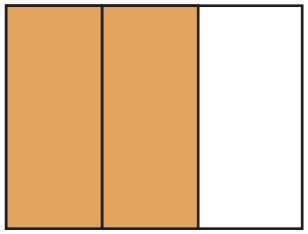

$\frac{2}{3}$

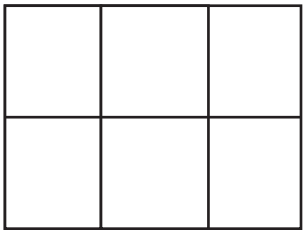

$\frac{4}{6}$

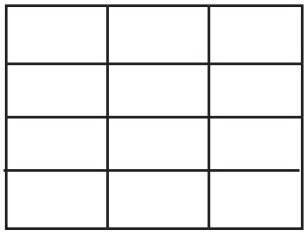

$\frac{8}{12}$

education.com Copyright © 2010-2011 by Education.com

They're the Same!

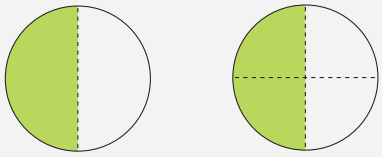

$\frac{1}{2}$ and $\frac{2}{4}$ are different fractions that equal the same. They are **equivalent fractions**.

Equivalent fractions are fractions with the same value.

Write the equivalent fraction for each figure.

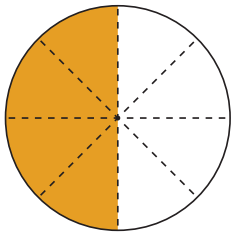

$\frac{4}{8}$

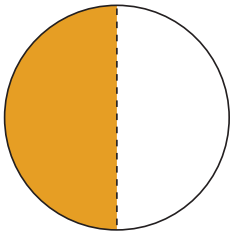

$\frac{\square}{\square}$

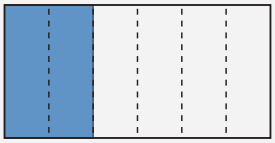

$\frac{2}{6}$

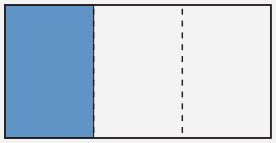

$\frac{\square}{\square}$

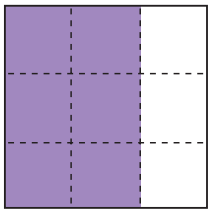

$\frac{6}{9}$

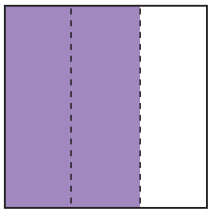

$\frac{\square}{\square}$

Created by : education.com
www.education.com/worksheets

Copyright 2008-2009 Education.com

Math
Fractions

Adding Fractions
with the same denominator

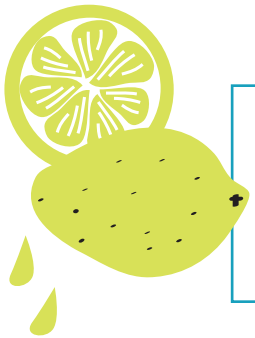

Write the sum of each fraction below. Remember: when adding fractions with the same denominator, simply add the numerators and keep the denominator the same.

$\frac{3}{5}$ (numerator: 3; denominator: 5)

$\frac{3}{5} + \frac{1}{5} = \frac{4}{5}$

$\frac{5}{5} + \frac{8}{5} = \square$

$\frac{3}{7} + \frac{1}{7} = \square$

$\frac{6}{3} + \frac{4}{3} = \square$

$\frac{7}{4} + \frac{8}{4} = \square$

$\frac{11}{9} + \frac{5}{9} = \square$

$\frac{9}{8} + \frac{9}{8} = \square$

$\frac{10}{12} + \frac{12}{12} = \square$

$\frac{17}{22} + \frac{3}{22} = \square$

$\frac{22}{50} + \frac{15}{50} + \frac{17}{50} = \square$

$\frac{35}{100} + \frac{6}{100} + \frac{79}{100} + \frac{14}{100} = \square$

education.com Copyright © 2010-2011 by Education.com

Coconut Addition

Add the fractions.

To add fractions that have the same denominator, just add the numerators. The denominator stays the same.

$\frac{1}{2}$ 1 — numerator, 2 — denominator

$\frac{1}{3} + \frac{1}{3} = \frac{\square}{\square}$	$\frac{4}{8} + \frac{3}{8} = \frac{\square}{\square}$
$\frac{2}{4} + \frac{1}{4} = \frac{\square}{\square}$	$\frac{2}{6} + \frac{2}{6} = \frac{\square}{\square}$
$\frac{7}{12} + \frac{3}{12} = \frac{\square}{\square}$	$\frac{2}{4} + \frac{1}{4} = \frac{\square}{\square}$
$\frac{2}{10} + \frac{4}{10} = \frac{\square}{\square}$	$\frac{1}{5} + \frac{3}{5} = \frac{\square}{\square}$
$\frac{3}{6} + \frac{2}{6} = \frac{\square}{\square}$	$\frac{2}{8} + \frac{1}{8} = \frac{\square}{\square}$
$\frac{3}{7} + \frac{2}{7} = \frac{\square}{\square}$	$\frac{2}{9} + \frac{3}{9} = \frac{\square}{\square}$

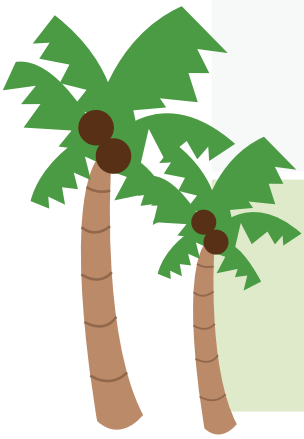

Copyright 2008-2009 Education.com

Created by : education.com
www.education.com/worksheets

Math
Fractions

Subtracting Fractions
with the same denominator

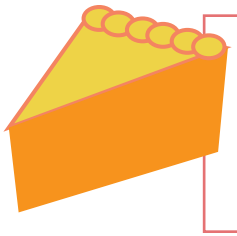

Find the difference of each fraction equation below.
Remember: when subtracting fractions with the same denominator, simply subtract the numerators and keep the denominator the same.

numerator

$\frac{4}{6}$

denominator

$\frac{4}{6} - \frac{2}{6} = \frac{2}{6}$

$\frac{7}{4} - \frac{3}{4} = \square$

$\frac{6}{8} - \frac{1}{8} = \square$

$\frac{5}{7} - \frac{4}{7} = \square$

$\frac{8}{9} - \frac{3}{9} = \square$

$\frac{2}{5} - \frac{2}{5} = \square$

$\frac{10}{6} - \frac{8}{6} = \square$

$\frac{34}{10} - \frac{13}{10} = \square$

$\frac{23}{24} - \frac{12}{24} = \square$

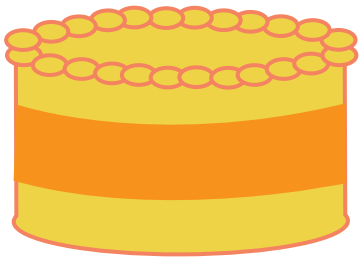

$\frac{58}{65} - \frac{14}{65} - \frac{2}{65} = \square$

$\frac{107}{120} - \frac{16}{120} - \frac{9}{120} - \frac{29}{120} = \square$

education.com Copyright © 2010-2011 by Education.com

Hula Subtraction

Subtract the fractions.

To subtract fractions that have the same denominator, subtract the numerators. The denominator stays the same.

$\frac{1}{2}$ 1 — numerator, 2 — denominator

$\frac{3}{4} - \frac{1}{4} = \frac{\square}{\square}$	$\frac{5}{6} - \frac{3}{6} = \frac{\square}{\square}$
$\frac{3}{5} - \frac{2}{5} = \frac{\square}{\square}$	$\frac{6}{8} - \frac{4}{8} = \frac{\square}{\square}$
$\frac{6}{10} - \frac{2}{10} = \frac{\square}{\square}$	$\frac{8}{12} - \frac{1}{12} = \frac{\square}{\square}$
$\frac{10}{11} - \frac{6}{11} = \frac{\square}{\square}$	$\frac{8}{10} - \frac{3}{10} = \frac{\square}{\square}$
$\frac{7}{9} - \frac{2}{9} = \frac{\square}{\square}$	$\frac{4}{7} - \frac{1}{7} = \frac{\square}{\square}$
$\frac{7}{8} - \frac{3}{8} = \frac{\square}{\square}$	$\frac{5}{6} - \frac{1}{6} = \frac{\square}{\square}$

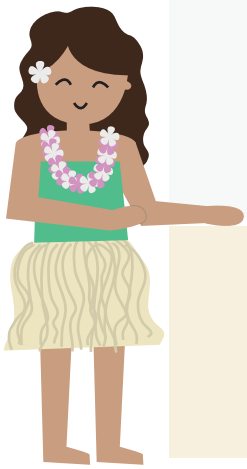

Copyright 2008-2009 Education.com

Created by : education.com
www.education.com/worksheets

Fraction Action

Answer each question.

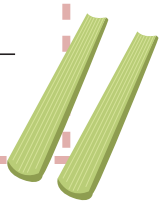

Kiki ate $\frac{1}{6}$ of the celery sticks. What fraction of the celery sticks is left for Carl to eat?

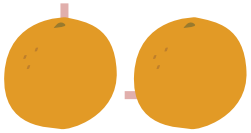

Fanny picked $\frac{2}{5}$ of the oranges from the tree. What fraction of the oranges is left for Tina to pick?

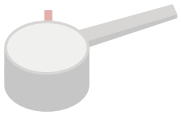

Pam poured $\frac{1}{4}$ cup of sugar into the cake mix. Her mom poured another $\frac{1}{4}$ cup. How much sugar is in the cake mix?

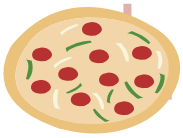

Gene ate $\frac{2}{8}$ of the pizza pie. Tommy ate $\frac{1}{8}$ of the pizza pie. What fraction of the pizza pie was eaten altogether?

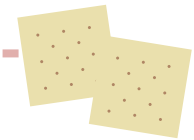

Jordan ate $\frac{3}{9}$ of the crackers. Sam ate $\frac{4}{9}$ of the crackers. What fraction of the crackers is left?

Copyright 2008-2009 Education.com

Created by : education.com
www.education.com/worksheets

Math
Fractions

In the Classroom

Answer the questions below with the correct fractions.

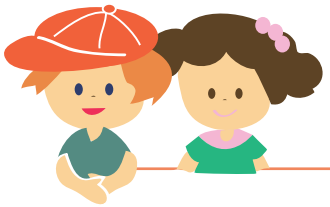

There are 36 students in my class. 22 of them are girls and 14 are boys. What fraction of students are girls?

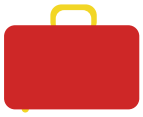

Out of 36 students, 16 bring lunch boxes to school. What fraction of students brings their own lunch?

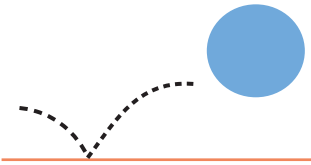

15 students out of 36 play dodgeball during recess. Write down the fraction of students who play dodgeball at recess.

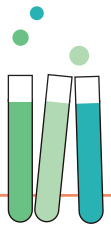

10 out of 36 students love math, 13 love science, and the rest love English. Write down the fraction of students who love science.

Challenge

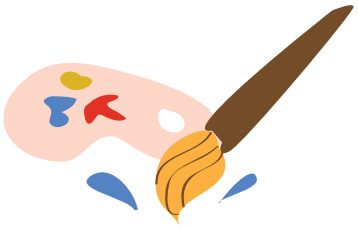

19 students out of 36 take music lessons after school. The rest of the class take art lessons. What fraction of students take art lessons?

education.com Copyright © 2010-2011 by Education.com

Math
Fractions

Who Ate More?

Find out who ate more by comparing the fractions in each question.

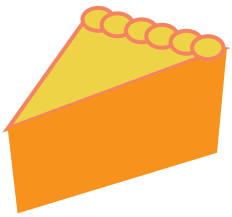

Lucy and Judy each had a pie of equal size. Lucy divided her pie into 6 equal slices and ate 2 of them. Judy divided her pie into 4 slices and ate 3 of them. Who ate more pie?

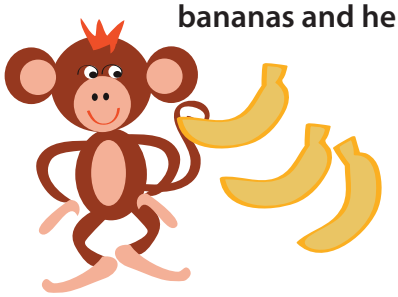

Mick the monkey had 10 bananas. He ate two-fifths of them. Mikey the monkey also had 10 bananas and he ate half of them. Which monkey ate more bananas?

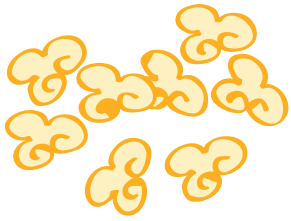

Pete bought 8 bags of popcorn and ate three-fourths of them. Sandra bought 6 bags of popcorn and ate two-thirds of them. Who ate more popcorn?

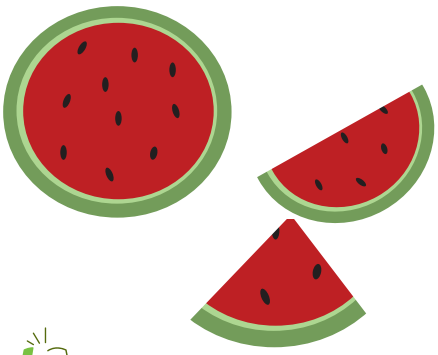

Tanya and Shawna each had one watermelon of equal size. Tanya divided hers into 12 equal slices and ate 8 of them. Shawna divided hers into 20 slices and ate 15 of them. Who ate more watermelon?

education.com Copyright © 2010-2011 by Education.com

Math
Fractions

My Recipes

Answer the fraction questions below.

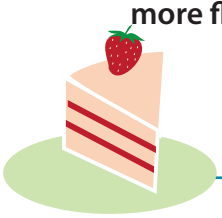

The strawberry cake recipe calls for $\frac{3}{5}$ cup of flour but I have only $\frac{1}{5}$ cup. How much more flour do I need?

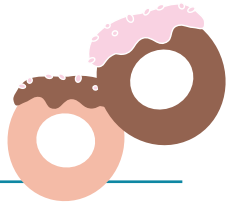

I need $\frac{3}{4}$ cup of brown sugar and $\frac{1}{4}$ cup of white sugar to make these donuts. How much sugar do I need in total?

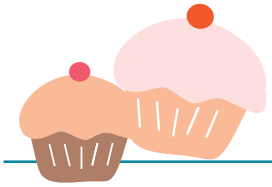

The cupcake recipe calls for $\frac{3}{3}$ cup of milk but I have $\frac{1}{3}$ cup. How much more milk do I need?

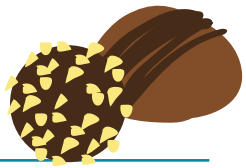

The chocolate truffle recipe calls for $1\frac{2}{3}$ cup of milk chocolate and $\frac{1}{3}$ cup of dark chocolate. How much chocolate does the recipe call for in all?

Challenge

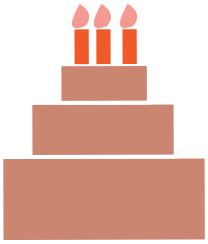

The birthday cake recipe calls for $2\frac{1}{4}$ cup of white eggs and $\frac{1}{4}$ cup of egg yolk. It makes enough cake for 10 people. If I want to make a cake for 30 people, how many eggs do I need in total?

education.com Copyright © 2010-2011 by Education.com

Gallon Man

Gallon Man needs your help! Cut out the items below and paste on a new page in the shape of his body. Don't forget his head! To thank you, Gallon Man will help you figure out how many cups there are in a gallon.

Items List

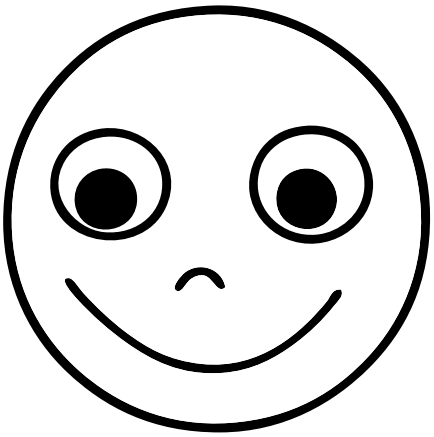

1 **gallon** of paint

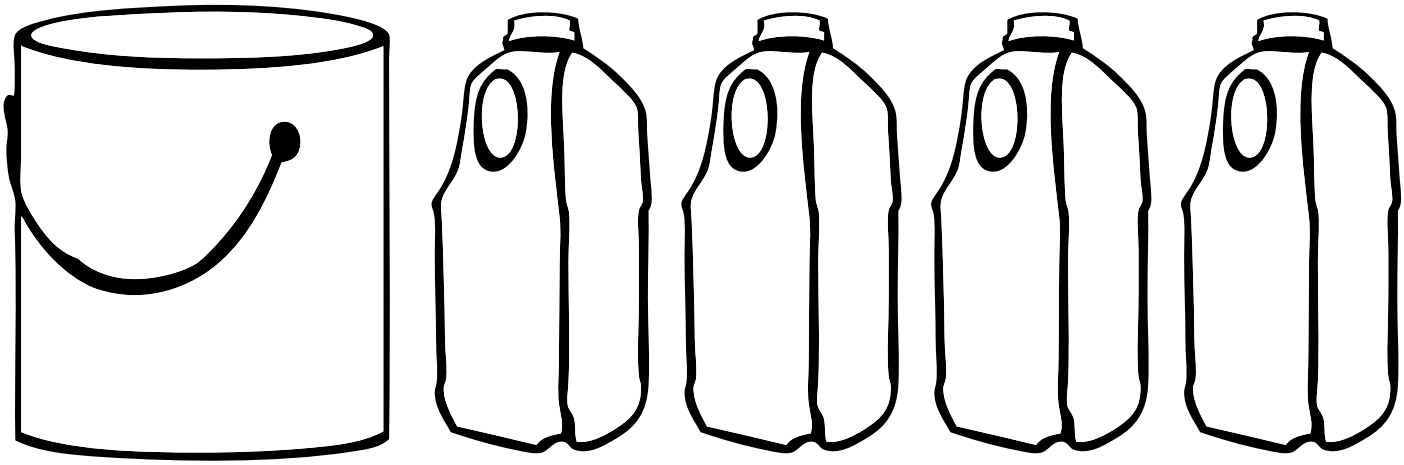

4 **quarts** of milk

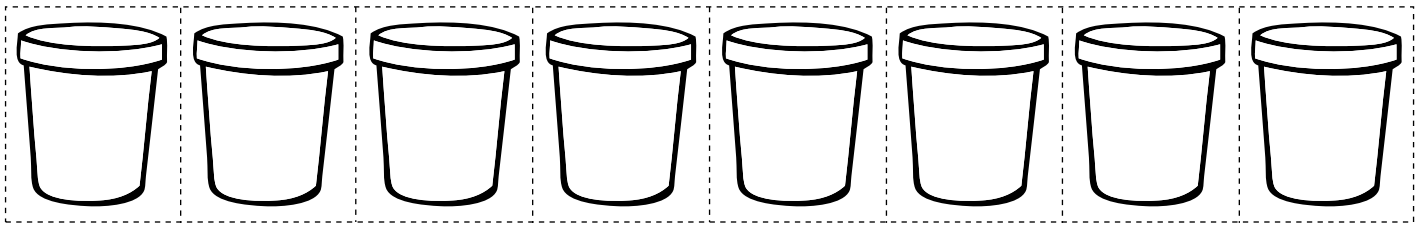

8 **pints** of ice cream

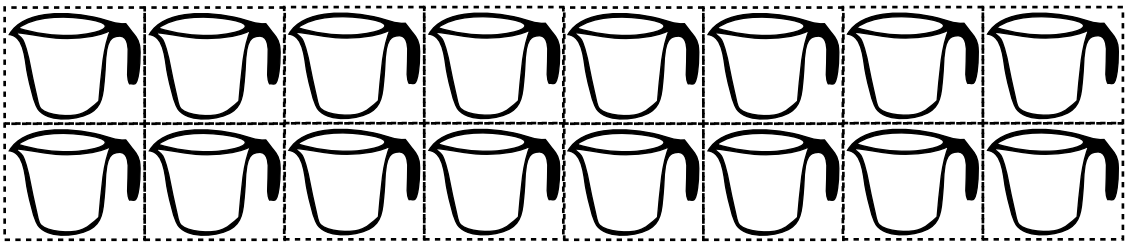

16 **cups** for measuring

Materials:
Blank paper
Scissors
Glue
Crayons

Copyright © 2011-2012 by Education.com
More worksheets at www.education.com/worksheets

created by: education.com

Lock & Key

Find the key that unlocks each lock! Connect each **fraction** in the lock with an equivalent **decimal** in the key.

$\frac{5}{10}$	0.12
$\frac{12}{100}$	0.4
$\frac{2}{10}$	0.5
$\frac{6}{10}$	0.03
$\frac{15}{100}$	0.2
$\frac{6}{100}$	0.06
$\frac{4}{10}$	0.6
$\frac{3}{100}$	0.15

Copyright 2008-2009 Education.com

Created by : education.com
www.education.com/worksheets

Tenths Place

A **decimal** is a number that contains a decimal point. Digits can be placed to the left and right of a decimal point to show numbers greater than one or less than one. The decimal point is placed to the right of the ones place.

tenths

0.7

decimal point

The first digit to the right of the decimal point is in the **tenths place**.

The decimal **0.7** is equal to **seven tenths**, or $\frac{7}{10}$.

What fraction of the shape has been colored? Write the fraction and its equivalent **decimal**.

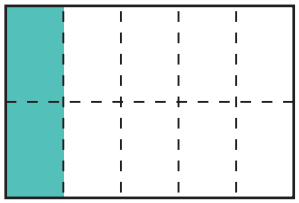

$\frac{2}{10}$ = 0.2

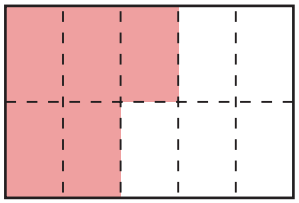

$\frac{\quad}{\quad}$ = ____

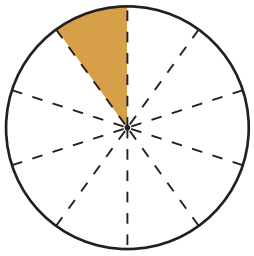

$\frac{\quad}{\quad}$ = ____

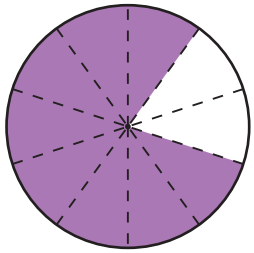

$\frac{\quad}{\quad}$ = ____

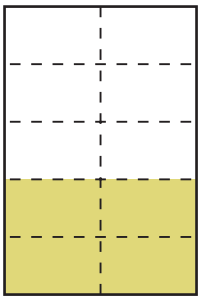

$\frac{\quad}{\quad}$ = ____

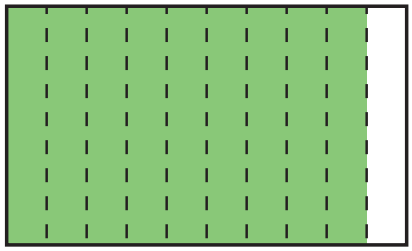

$\frac{\quad}{\quad}$ = ____

Copyright 2008-2009 Education.com

Created by : education.com
www.education.com/worksheets

Decimal Addition

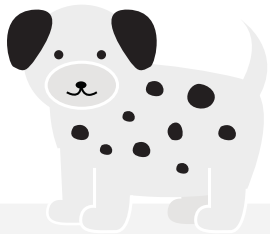

Add the **decimals**. Show your work!

To **add decimals**, make sure that the decimal points line up.
Add the numbers the same way you would in a normal equation.
Carry the decimal point directly down into your answer!

1 5.2 + 1.9 7.1	7.4 + 5.5	4.8 + 1.7
8.26 + 2.14	3.64 + 4.61	4.35 + 4.14
7.82 + 1.17	2.78 + 3.54	9.65 + 1.81
5.34 + 7.46	8.59 + 1.62	4.81 + 2.23

Copyright 2008-2009 Education.com

Created by : education.com
www.education.com/worksheets

Decimal Subtraction

Subtract the **decimals**. Show your work!

To **subtract decimals**, make sure that the decimal points line up. Subtract the numbers the same way you would in a normal equation. Carry the decimal point directly down into your answer!

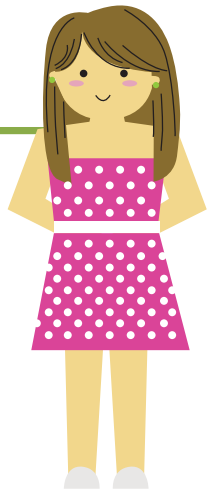

5.6 – 2.4 3.2	6.4 – 1.3	4.8 – 1.9
3.98 – 1.32	6.29 – 2.12	5.82 – 3.14
4.11 – 1.23	3.24 – 1.62	4.43 – 1.15
7.65 – 1.15	2.13 – 1.09	5.26 – 1.02

Copyright 2008-2009 Education.com

Created by : education.com
www.education.com/worksheets

Pet Shop

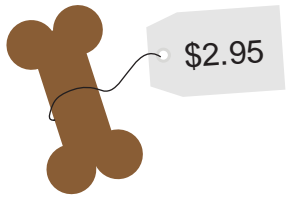

Jackie and her friends went to the pet shop to buy gifts for Patrick's new puppy, Pumpkin. Subtract to figure out how much change each person received.

Jackie paid $5.00

$$\begin{array}{r} 5.00 \\ -\ 2.95 \\ \hline 2.05 \end{array}$$

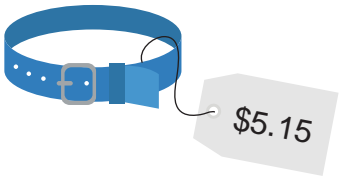

Percy paid $6.00

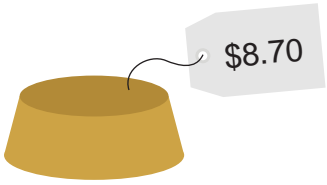

Dani paid $9.00

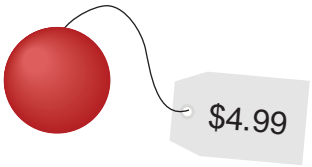

Lisa paid $10.00

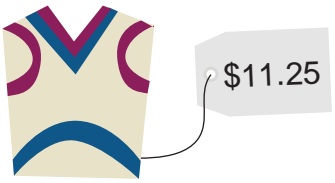

Nick paid $15.00

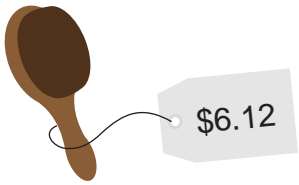

Jenna paid $7.00

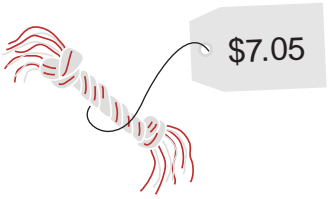

Kim paid $8.00

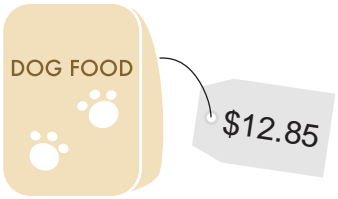

Tom paid $20.00

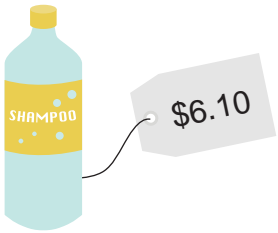

Amanda paid $7.00

Copyright 2008-2009 Education.com

Created by : education.com
www.education.com/worksheets

Art Museum Gift Shop

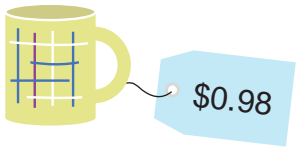

The third grade class at Parkside Elementary went on a trip to the art museum. Some of them bought items from the gift shop. Subtract to figure out how much change each person received.

Elsa paid $5.00

$$\begin{array}{r} 5.00 \\ -\ 0.98 \\ \hline 4.02 \end{array}$$

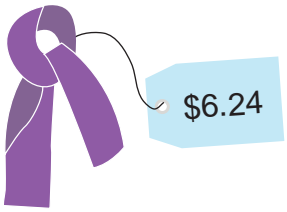

Ivan paid $10.00

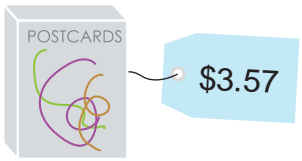

Ryan paid $5.60

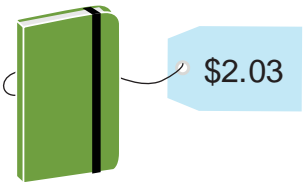

Eric paid $3.00

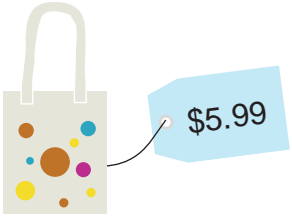

Elynn paid $10.99

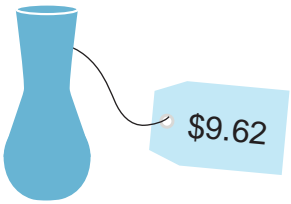

Gene paid $10.00

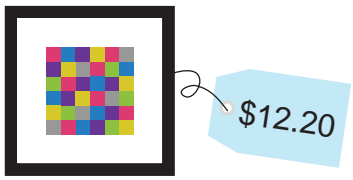

Ann paid $15.00

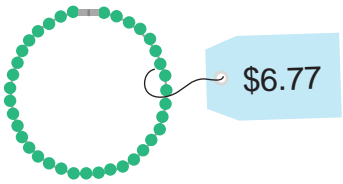

Joy paid $7.00

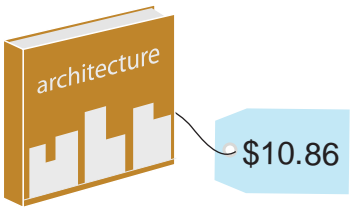

Joanne paid $11.00

Copyright 2008-2009 Education.com

Created by : education.com
www.education.com/worksheets

Ballpark Snacks

Kyle and his friends went to the ballpark on Saturday. Each of them bought snacks to eat. Subtract to figure out how much change each person received.

$1.97

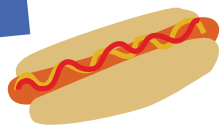

Kyle paid $2.00

$$\begin{array}{r} 2.00 \\ -\ 1.97 \\ \hline 0.03 \end{array}$$

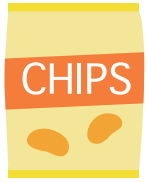

$0.65

Alex paid $5.00

$2.20

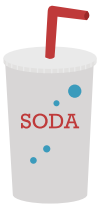

Jonny paid $3.00

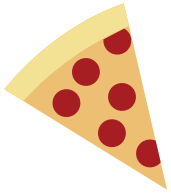

$3.80

Kira paid $10.00

$4.08

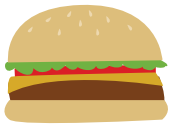

Laney paid $5.00

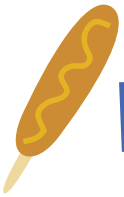

$0.88

Zach paid $1.00

$2.25

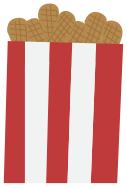

Taylor paid $3.00

$0.54

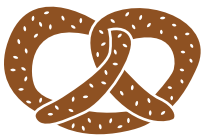

Anna paid $1.00

$1.20

Kelly paid $2.00

Copyright 2008-2009 Education.com

Created by : education.com
www.education.com/worksheets

Great job!

_____

is an Education.com math superstar

education.com

Answer Sheets

Exploring Fractions & Decimals

Fun Fractions
Party Fractions
Buttons, Buttons
Tropical Fruit Fractions
Equal Fractions
They're the Same!
Adding Fractions
Coconut Addition
Subtracting Fractions
Hula Subtraction
Fraction Action
In the Classroom
Who Ate More?
My Recipes
Lock & Key
Tenths Place
Decimal Addition
Decimal Subtraction
Pet Shop
Art Museum Gift Shop
Ballpark Snacks

Want more workbooks? Join Education.com Plus to save time and money.
http://www.education.com/education-plus/

Copyright © 2012 Education.com. All Rights Reserved

Answer Sheet

Fun Fractions

What fraction of the shape has been colored?
Write the fraction under the shape.

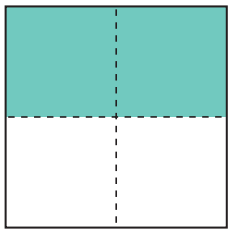

$\frac{2}{4}$

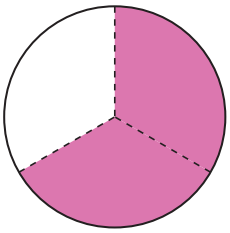

$\frac{2}{3}$

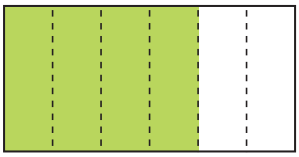

$\frac{4}{6}$

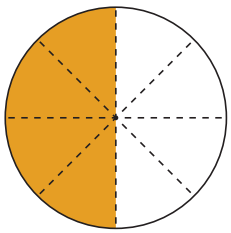

$\frac{4}{8}$

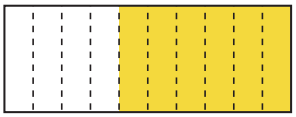

$\frac{6}{10}$

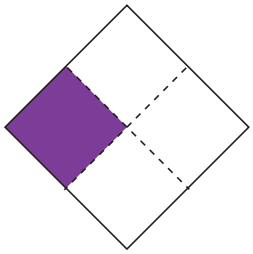

$\frac{1}{4}$

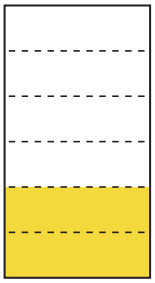

$\frac{2}{6}$

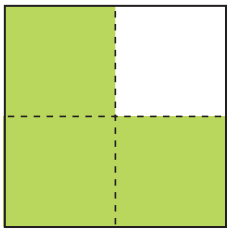

$\frac{3}{4}$

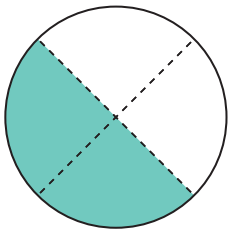

$\frac{2}{4}$

Copyright 2008-2009 Education.com

Created by : education.com
www.education.com/worksheets

Answer Sheet

Party Fractions

Color the shapes.

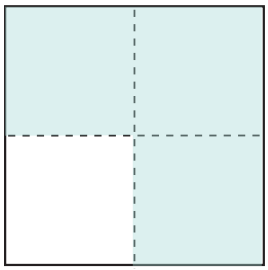

Color $\frac{3}{4}$ of this square blue.

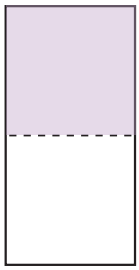

Color $\frac{1}{2}$ of this rectangle purple.

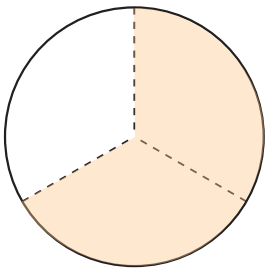

Color $\frac{2}{3}$ of this circle orange.

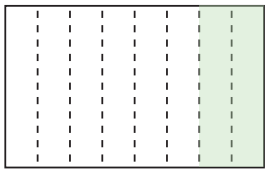

Color $\frac{2}{8}$ of this rectangle green.

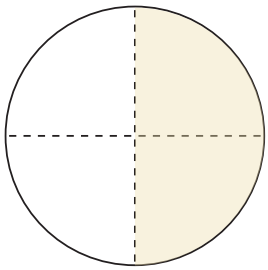

Color $\frac{2}{4}$ of this circle yellow.

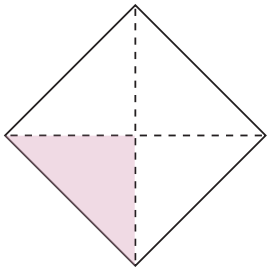

Color $\frac{1}{4}$ of this diamond pink.

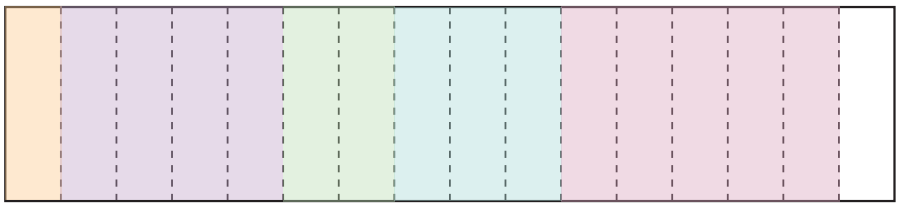

Color $\frac{1}{16}$ of this rectangle orange.

Color $\frac{4}{16}$ of this rectangle purple.

Color $\frac{2}{16}$ of this rectangle green.

Color $\frac{3}{16}$ of this rectangle blue.

Color $\frac{5}{16}$ of this rectangle pink.

What fraction of the rectange is left white? $\frac{1}{16}$

Copyright 2008-2009 Education.com

Created by : education.com
www.education.com/worksheets

Answer Sheet

Buttons, Buttons

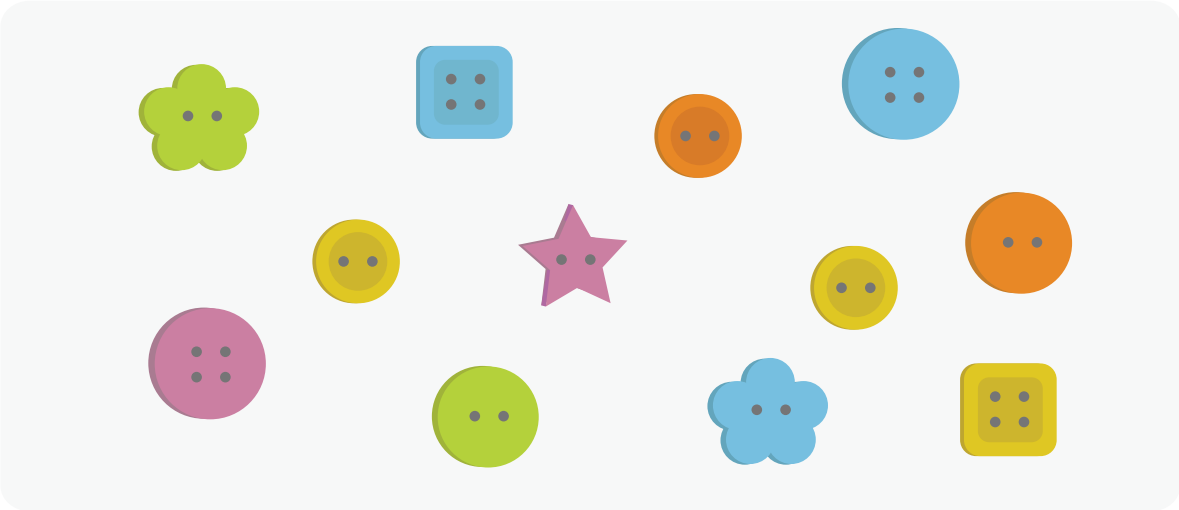

Use the picture to answer the questions.

What fraction of the buttons are blue? $\frac{3}{12}$

What fraction of the buttons are green? $\frac{2}{12}$

What fraction of the buttons are stars? $\frac{1}{12}$

What fraction of the buttons have 2 holes? $\frac{8}{12}$

What fraction of the buttons are circles? $\frac{6}{12}$

What fraction of the buttons have 4 holes? $\frac{4}{12}$

Copyright 2008-2009 Education.com

Created by : education.com
www.education.com/worksheets

Answer Sheet

Tropical Fruit Fractions

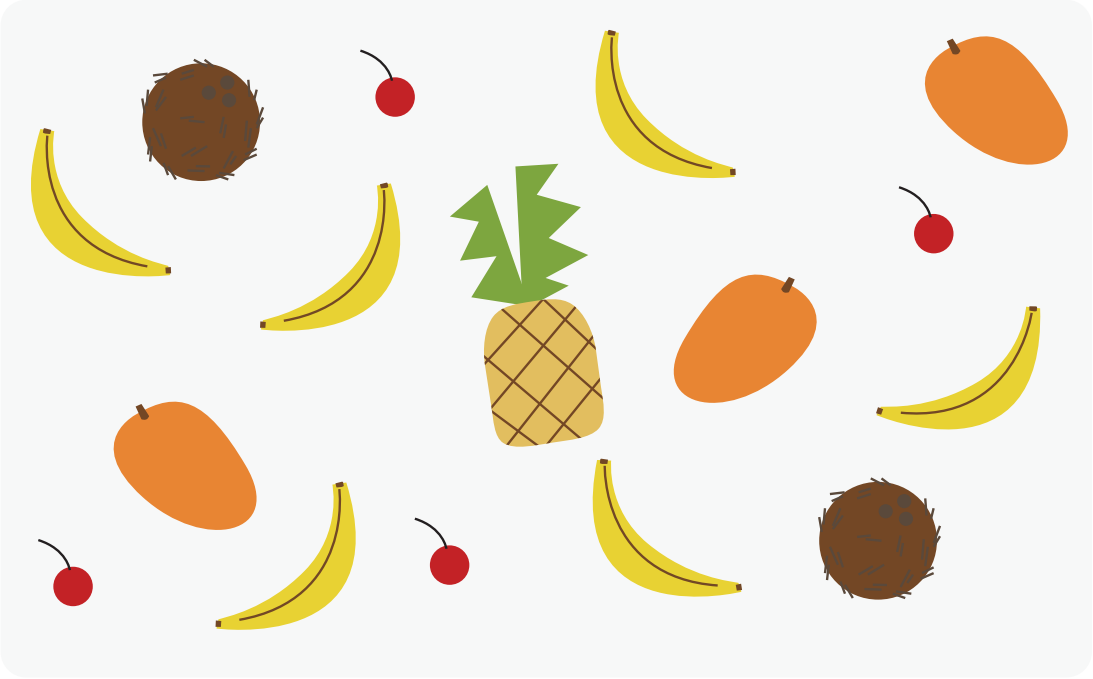

Use the picture to answer the questions.

What fraction of the fruits are cherries? $\frac{4}{16}$

What fraction of the fruits are coconuts? $\frac{2}{16}$

What fraction of the fruits are pineapples? $\frac{1}{16}$

What fraction of the fruits are mangoes? $\frac{3}{16}$

What fraction of the fruits are bananas? $\frac{6}{16}$

Copyright 2008-2009 Education.com

Created by : education.com
www.education.com/worksheets

Answer Sheet

Math
Fractions

Equal Fractions

Look at the shaded areas of the pictures below, then circle the ones that are equal.

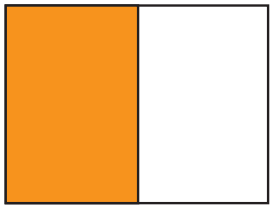

$\frac{1}{2}$

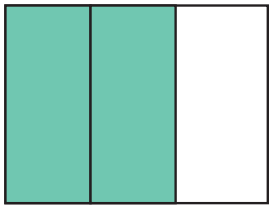

$\frac{2}{3}$

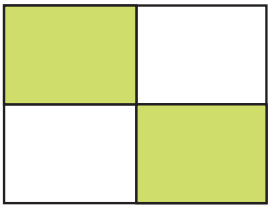

$\frac{2}{4}$

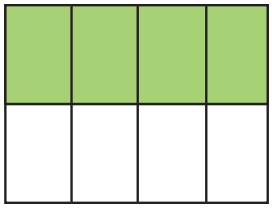

$\frac{4}{8}$

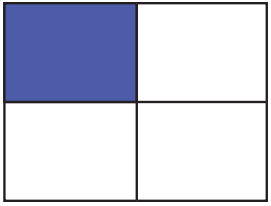

$\frac{1}{4}$

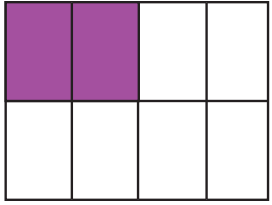

$\frac{2}{8}$

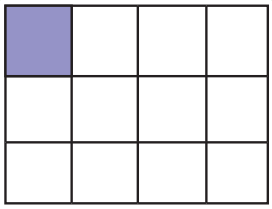

$\frac{1}{12}$

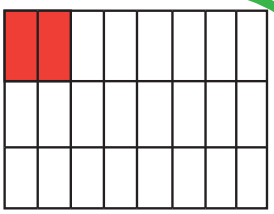

$\frac{2}{24}$

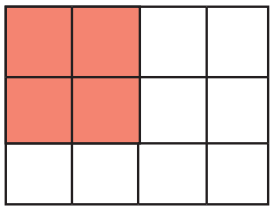

$\frac{4}{12}$

Look at the fraction on the left. Color the boxes on the right so they are each equal to the one on the left.

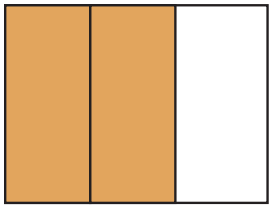

$\frac{2}{3}$

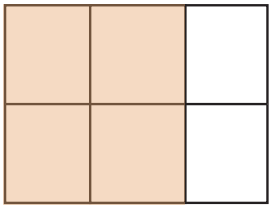

$\frac{4}{6}$

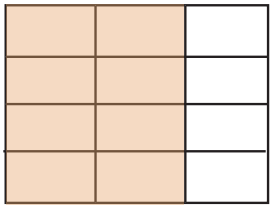

$\frac{8}{12}$

education.com Copyright © 2010-2011 by Education.com

Answer Sheet

They're the Same!

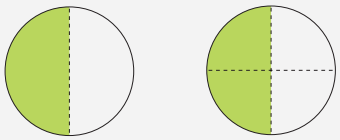

$\frac{1}{2}$ and $\frac{2}{4}$ are different fractions that equal the same. They are **equivalent fractions**.

Equivalent fractions are fractions with the same value.

Write the equivalent fraction for each figure.

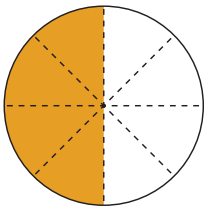

$\frac{4}{8}$

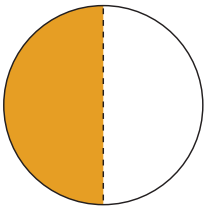

$\frac{1}{2}$

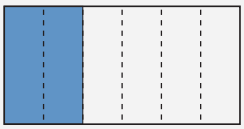

$\frac{2}{6}$

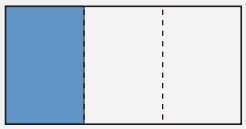

$\frac{1}{3}$

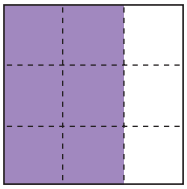

$\frac{6}{9}$

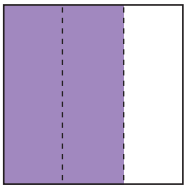

$\frac{2}{3}$

Copyright 2008-2009 Education.com

Created by : education.com
www.education.com/worksheets

Answer Sheet

Math
Fractions

Adding Fractions
with the same denominator

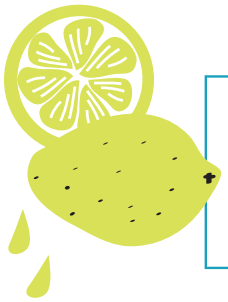

Write the sum of each fraction below. Remember: when adding fractions with the same denominator, simply add the numerators and keep the denominator the same.

$\frac{3}{5}$ (numerator: 3, denominator: 5)

$$\frac{3}{5} + \frac{1}{5} = \frac{4}{5}$$

$$\frac{5}{5} + \frac{8}{5} = \frac{13}{5}$$

$$\frac{3}{7} + \frac{1}{7} = \frac{4}{7}$$

$$\frac{6}{3} + \frac{4}{3} = \frac{10}{3}$$

$$\frac{7}{4} + \frac{8}{4} = \frac{15}{4}$$

$$\frac{11}{9} + \frac{5}{9} = \frac{16}{9}$$

$$\frac{9}{8} + \frac{9}{8} = \frac{18}{8}$$

$$\frac{10}{12} + \frac{12}{12} = \frac{22}{12}$$

$$\frac{17}{22} + \frac{3}{22} = \frac{20}{22}$$

$$\frac{22}{50} + \frac{15}{50} + \frac{17}{50} = \frac{54}{50}$$

$$\frac{35}{100} + \frac{6}{100} + \frac{79}{100} + \frac{14}{100} = \frac{134}{100}$$

education.com Copyright © 2010-2011 by Education.com

Answer Sheet

Coconut Addition

Add the fractions.

To add fractions that have the same denominator, just add the numerators. The denominator stays the same.

$\frac{1}{2}$ 1 ← numerator, 2 ← denominator

$\frac{1}{3} + \frac{1}{3} = \frac{2}{3}$	$\frac{4}{8} + \frac{3}{8} = \frac{7}{8}$
$\frac{2}{4} + \frac{1}{4} = \frac{3}{4}$	$\frac{2}{6} + \frac{2}{6} = \frac{4}{6}$
$\frac{7}{12} + \frac{3}{12} = \frac{10}{12}$	$\frac{2}{4} + \frac{1}{4} = \frac{3}{4}$
$\frac{2}{10} + \frac{4}{10} = \frac{6}{10}$	$\frac{1}{5} + \frac{3}{5} = \frac{4}{5}$
$\frac{3}{6} + \frac{2}{6} = \frac{5}{6}$	$\frac{2}{8} + \frac{1}{8} = \frac{3}{8}$
$\frac{3}{7} + \frac{2}{7} = \frac{5}{7}$	$\frac{2}{9} + \frac{3}{9} = \frac{5}{9}$

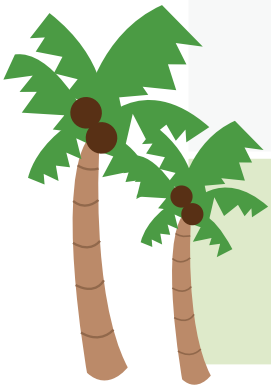

Copyright 2008-2009 Education.com

Created by : education.com
www.education.com/worksheets

Answer Sheet

Math
Fractions

Subtracting Fractions
with the same denominator

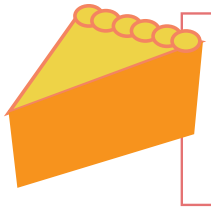

Find the difference of each fraction equation below.
Remember: when subtracting fractions with the same denominator, simply subtract the numerators and keep the denominator the same.

numerator

$\frac{4}{6}$

denominator

$\frac{4}{6} - \frac{2}{6} = \frac{2}{6}$

$\frac{7}{4} - \frac{3}{4} = \frac{4}{4}$

$\frac{6}{8} - \frac{1}{8} = \frac{5}{8}$

$\frac{5}{7} - \frac{4}{7} = \frac{1}{7}$

$\frac{8}{9} - \frac{3}{9} = \frac{5}{9}$

$\frac{2}{5} - \frac{2}{5} = \frac{0}{5}$

$\frac{10}{6} - \frac{8}{6} = \frac{2}{6}$

$\frac{34}{10} - \frac{13}{10} = \frac{21}{10}$

$\frac{23}{24} - \frac{12}{24} = \frac{11}{24}$

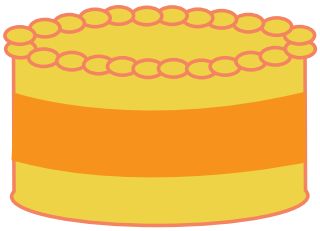

$\frac{58}{65} - \frac{14}{65} - \frac{2}{65} = \frac{42}{65}$

$\frac{107}{120} - \frac{16}{120} - \frac{9}{120} - \frac{29}{120} = \frac{53}{120}$

education.com Copyright © 2010-2011 by Education.com

Answer Sheet

Hula Subtraction

Subtract the fractions

To **subtract fractions** that have the same denominator, subtract the numerators. The denominator stays the same.

$\frac{1}{2}$ 1 ← numerator, 2 ← denominator

$\frac{3}{4} - \frac{1}{4} = \frac{2}{4}$	$\frac{5}{6} - \frac{3}{6} = \frac{2}{6}$
$\frac{3}{5} - \frac{2}{5} = \frac{1}{5}$	$\frac{6}{8} - \frac{4}{8} = \frac{2}{8}$
$\frac{6}{10} - \frac{2}{10} = \frac{4}{10}$	$\frac{8}{12} - \frac{1}{12} = \frac{7}{12}$
$\frac{10}{11} - \frac{6}{11} = \frac{4}{11}$	$\frac{8}{10} - \frac{3}{10} = \frac{5}{10}$
$\frac{7}{9} - \frac{2}{9} = \frac{5}{9}$	$\frac{4}{7} - \frac{1}{7} = \frac{3}{7}$
$\frac{7}{8} - \frac{3}{8} = \frac{4}{8}$	$\frac{5}{6} - \frac{1}{6} = \frac{4}{6}$

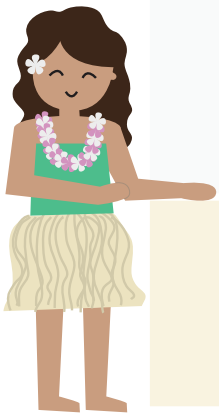

Copyright 2008-2009 Education.com

Created by : education.com
www.education.com/worksheets

Answer Sheet

Fraction Action

Answer each question.

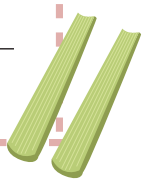

Kiki ate $\frac{1}{6}$ of the celery sticks. What fraction of the celery sticks is left for Carl to eat?

$\frac{6}{6} - \frac{1}{6} = \frac{5}{6}$

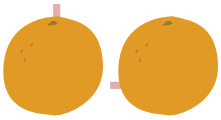

Fanny picked $\frac{2}{5}$ of the oranges from the tree. What fraction of the oranges is left for Tina to pick?

$\frac{5}{5} - \frac{2}{5} = \frac{3}{5}$

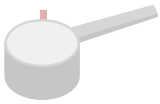

Pam poured $\frac{1}{4}$ cup of sugar into the cake mix. Her mom poured another $\frac{1}{4}$ cup. How much sugar is in the cake mix?

$\frac{1}{4} + \frac{1}{4} = \frac{2}{4}$

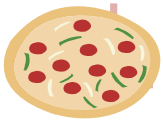

Gene ate $\frac{2}{8}$ of the pizza pie. Tommy ate $\frac{1}{8}$ of the pizza pie. What fraction of the pizza pie was eaten altogether?

$\frac{2}{8} + \frac{1}{8} = \frac{3}{8}$

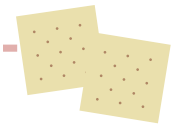

Jordan ate $\frac{3}{9}$ of the crackers. Sam ate $\frac{4}{9}$ of the crackers. What fraction of the crackers is left?

$\frac{9}{9} - \frac{3}{9} - \frac{4}{9} = \frac{2}{9}$

Copyright 2008-2009 Education.com

Created by : education.com
www.education.com/worksheets

Answer Sheet

Math
Fractions

In the Classroom

Answer the questions below with the correct fractions.

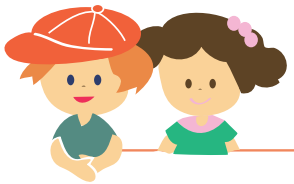

There are 36 students in my class. 22 of them are girls and 14 are boys. What fraction of students are girls?

$\frac{22}{36}$

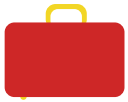

Out of 36 students, 16 bring lunch boxes to school. What fraction of students brings their own lunch?

$\frac{16}{36}$

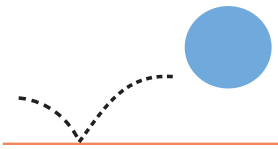

15 students out of 36 play dodgeball during recess. Write down the fraction of students who play dodgeball at recess.

$\frac{15}{36}$

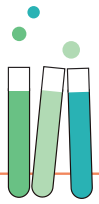

10 out of 36 students love math, 13 love science, and the rest love English. Write down the fraction of students who love science.

$\frac{13}{36}$

Challenge

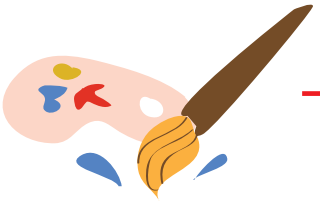

19 students out of 36 take music lessons after school. The rest of the class take art lessons. What fraction of students take art lessons?

$\frac{17}{36}$

education.com Copyright © 2010-2011 by Education.com

Answer Sheet

Math
Fractions

Who Ate More?

Find out who ate more by comparing the fractions in each question.

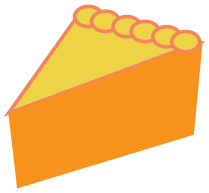

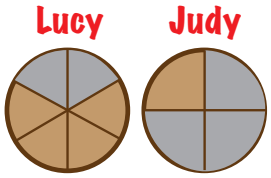

Lucy and Judy each had a pie of equal size. Lucy divided her pie into 6 equal slices and ate 2 of them. Judy divided her pie into 4 slices and ate 3 of them. Who ate more pie?

There is more of Lucy's pie left than Judy's pie, therefore, Judy ate more pie.

Mick the monkey had 10 bananas. He ate two-fifths of them. Mikey the monkey also had 10 bananas and he ate half of them. Which monkey ate more bananas?

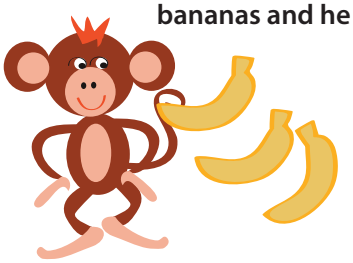

Mick ate 4 bananas, and Mikey ate 5 bananas. Therefore, Mikey ate more bananas.

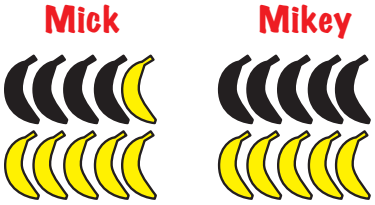

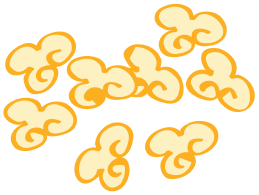

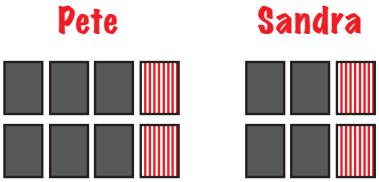

Pete bought 8 bags of popcorn and ate three-fourths of them. Sandra bought 6 bags of popcorn and ate two-thirds of them. Who ate more popcorn?

Sandra ate 4 bags of popcorn, and Pete ate 6. Therefore, Pete ate more popcorn.

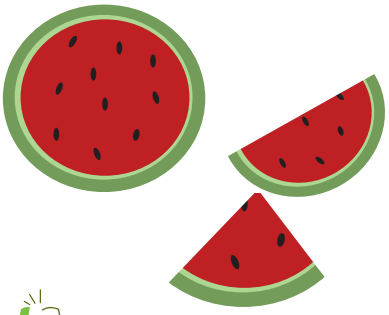

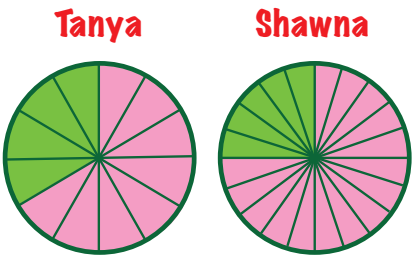

Tanya and Shawna each had one watermelon of equal size. Tanya divided hers into 12 equal slices and ate 8 of them. Shawna divided hers into 20 slices and ate 15 of them. Who ate more watermelon?

There is more of Tanya's watermelon left, therefore, Shawna ate more watermelon.

education.com Copyright © 2010-2011 by Education.com

Answer Sheet

Math
Fractions

My Recipes

Answer the fraction questions below.

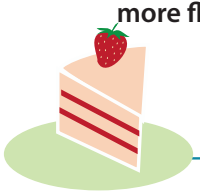

The strawberry cake recipe calls for $\frac{3}{5}$ cup of flour but I have only $\frac{1}{5}$ cup. How much more flour do I need?

$\frac{3}{5} - \frac{1}{5} = \frac{2}{5}$ I need $\frac{2}{5}$ cups more flour.

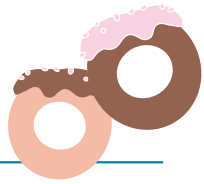

I need $\frac{3}{4}$ cup of brown sugar and $\frac{1}{4}$ cup of white sugar to make these donuts. How much sugar do I need in total?

$\frac{3}{4} + \frac{1}{4} = \frac{4}{4} = 1$ I need 1 cup of sugar in total.

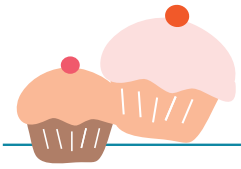

The cupcake recipe calls for $\frac{3}{3}$ cup of milk but I have $\frac{1}{3}$ cup. How much more milk do I need?

$\frac{3}{3} - \frac{1}{3} = \frac{2}{3}$ I need $\frac{2}{3}$ cups more milk.

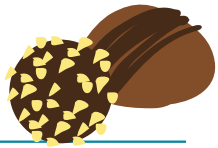

The chocolate truffle recipe calls for $1\frac{2}{3}$ cup of milk chocolate and $\frac{1}{3}$ cup of dark chocolate. How much chocolate does the recipe call for in all?

$1\frac{2}{3} + \frac{1}{3} = 1\frac{3}{3} = 2$ I need 2 cups of chocolate total.

Challenge

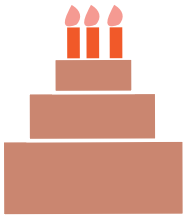

The birthday cake recipe calls for $2\frac{1}{4}$ cup of white eggs and $\frac{1}{4}$ cup of egg yolk. It makes enough cake for 10 people. If I want to make a cake for 30 people, how many eggs do I need in total?

$2\frac{1}{4} + \frac{1}{4} = 2\frac{2}{4}$ Total eggs for 10 people

$2\frac{2}{4} + 2\frac{2}{4} + 2\frac{2}{4} = 6\frac{6}{4} = 7\frac{2}{4}$ Total eggs for 30 people

education.com Copyright © 2010-2011 by Education.com

Answer Sheet

Lock & Key

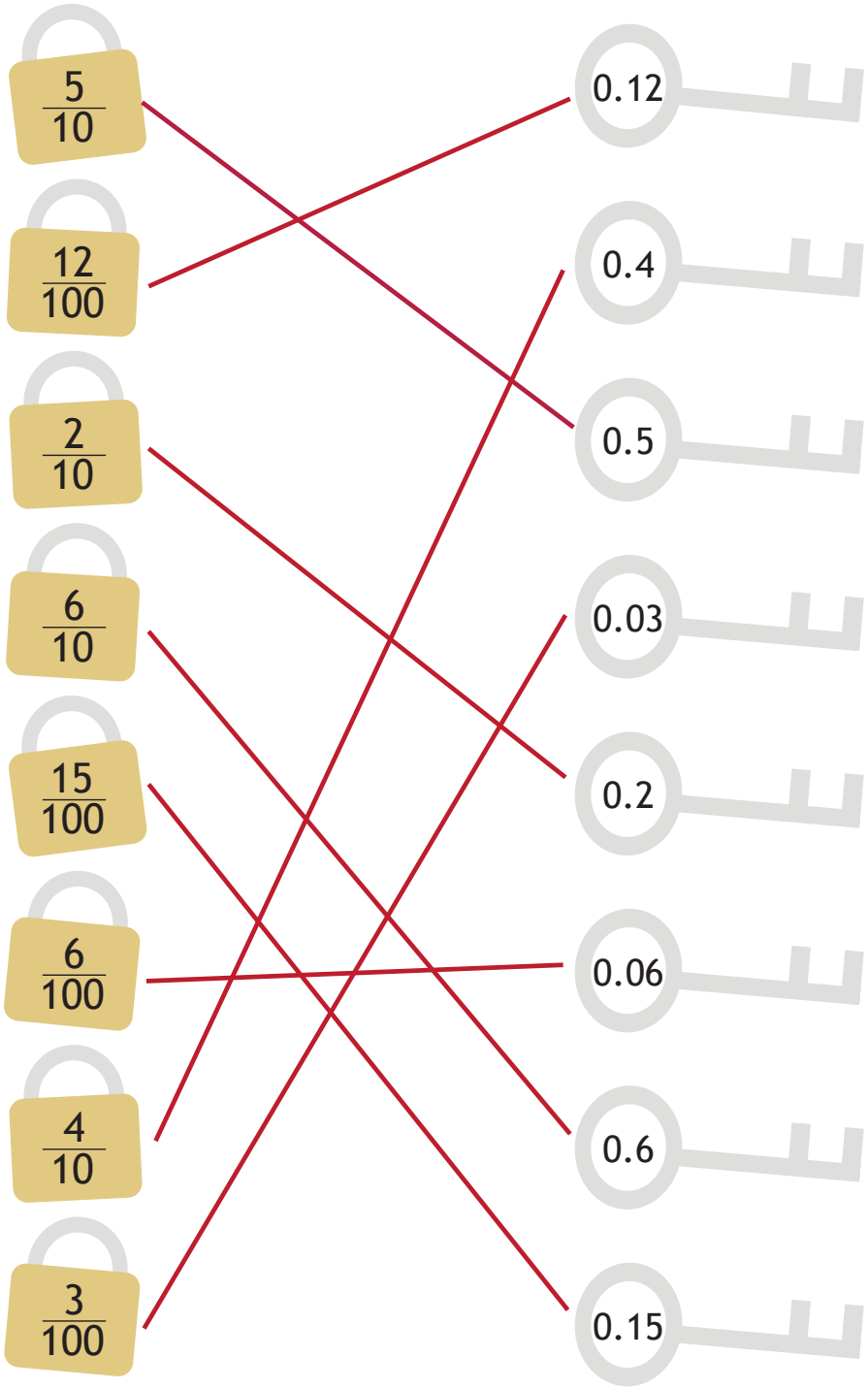

Find the key that unlocks each lock! Connect each **fraction** in the lock with an equivalent **decimal** in the key.

Copyright 2008-2009 Education.com

Created by : education.com
www.education.com/worksheets

Answer Sheet

Tenths Place

A **decimal** is a number that contains a decimal point. Digits can be placed to the left and right of a decimal point to show numbers greater than one or less than one. The decimal point is placed to the right of the ones place.

tenths
↓
0.7
↑
decimal point

The first digit to the right of the decimal point is in the **tenths place**.

The decimal **0.7** is equal to **seven tenths**, or $\frac{7}{10}$.

What fraction of the shape has been colored? Write the fraction and its equivalent **decimal**.

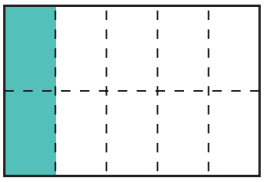

$\frac{2}{10} = 0.2$

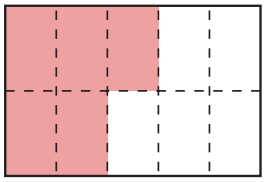

$\frac{5}{10} = 0.5$

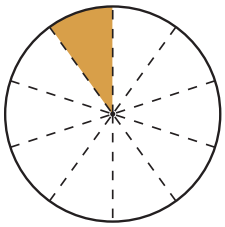

$\frac{1}{10} = 0.1$

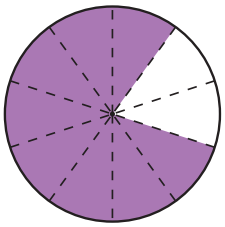

$\frac{8}{10} = 0.8$

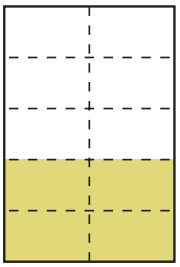

$\frac{4}{10} = 0.4$

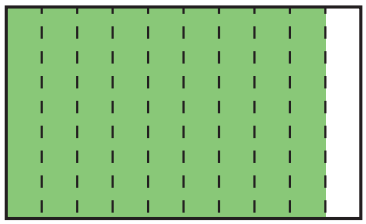

$\frac{9}{10} = 0.9$

Copyright 2008-2009 Education.com

Created by : education.com
www.education.com/worksheets

Answer Sheet

Decimal Addition

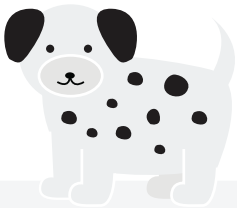

Add the **decimals** Show your work!

To **add decimals**, make sure that the decimal points line up.
Add the numbers the same way you would in a normal equation.
Carry the decimal point directly down into your answer!

1 5.2 + 1.9 7.1	7.4 + 5.5 12.9	1 4.8 + 1.7 6.5
1 8.26 + 2.14 10.40	1 3.64 + 4.61 8.25	4.35 + 4.14 8.49
7.82 + 1.17 8.99	1 1 2.78 + 3.54 6.42	1 9.65 + 1.81 11.46
1 5.34 + 7.46 12.80	1 1 8.59 + 1.62 10.21	1 4.81 + 2.23 7.04

Copyright 2008-2009 Education.com

Created by : education.com
www.education.com/worksheets

Answer Sheet

Decimal Subtraction

Subtract the **decimals**. Show your work!

To **subtract decimals**, make sure that the decimal points line up. Subtract the numbers the same way you would in a normal equation. Carry the decimal point directly down into your answer!

5.6 – 2.4 3.2	6.4 – 1.3 **5.1**	3 1 ~~4~~.8 – 1.9 **2.9**
3.98 – 1.32 **2.66**	6.29 – 2.12 **4.17**	7 1 5.~~8~~2 – 3.14 **2.68**
3 101 ~~4~~.~~1~~1 – 1.23 **2.88**	2 12 ~~3~~.~~2~~4 – 1.62 **1.62**	3 1 4.~~4~~3 – 1.15 **3.28**
7.65 – 1.15 **6.50**	0 1 2.~~1~~3 – 1.09 **1.04**	5.26 – 1.02 **4.24**

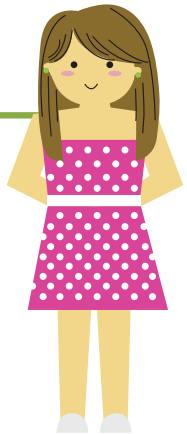

Copyright 2008-2009 Education.com

Created by : education.com
www.education.com/worksheets

Answer Sheet

Pet Shop

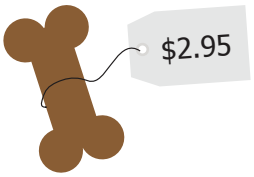

Jackie and her friends went to the pet shop to buy gifts for Patrick's new puppy, Pumpkin. Subtract to figure out how much change each person received.

Jackie paid $5.00
− 2.95
2.05

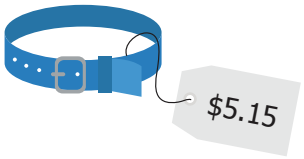

Percy paid $~~6~~.~~0~~0 (5 91)
− 5.15
$0.85

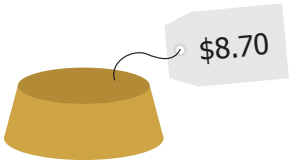

Dani paid $~~9~~.00 (8 1)
− 8.70
$0.30

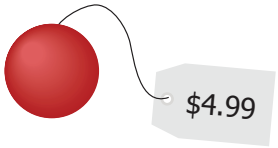

Lisa paid $~~1~~0.~~0~~0 (0 9 91)
− 4.99
$5.01

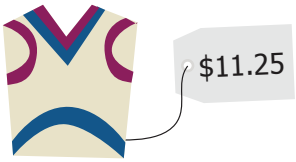

Nick paid $1~~5~~.~~0~~0 (4 91)
− 11.25
$3.75

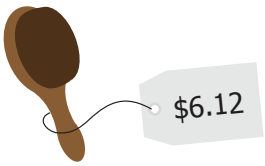

Jenna paid $~~7~~.~~0~~0 (6 91)
− 6.12
$0.88

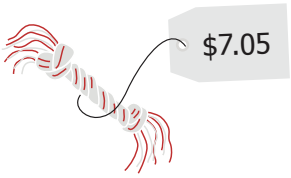

Kim paid $~~8~~.~~0~~0 (7 91)
− 7.05
$0.95

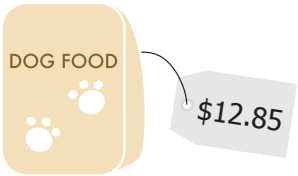

Tom paid $~~2~~0.~~0~~0 (1 9 91)
− 12.85
$7.15

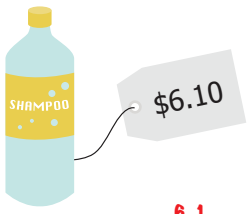

Amanda paid $~~7~~.00 (6 1)
− 6.10
$0.90

Copyright 2008-2009 Education.com

Created by : education.com
www.education.com/worksheets

Answer Sheet

Art Museum Gift Shop

The third grade class at Parkside Elementary went on a trip to the art museum. Some of them bought items from the gift shop. Subtract to figure out how much change each person received.

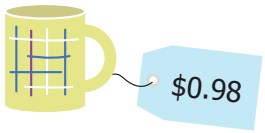

Elsa paid $5.00
− 0.98
4.02

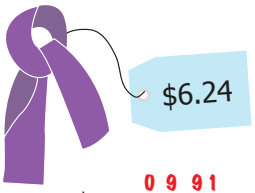

Ivan paid $~~1~~0.~~0~~0
− 6.24
$3.76

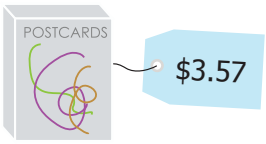

Ryan paid $5.~~6~~0
− 3.57
$2.03

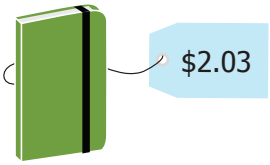

Eric paid $~~3~~.~~0~~0
− 2.03
$0.97

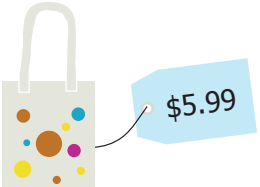

Elynn paid $~~1~~0.99
− 5.99
$5.00

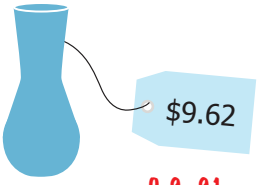

Gene paid $~~1~~0.~~0~~0
− 9.62
$0.38

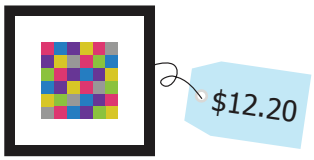

Ann paid $1~~5~~.00
− 12.20
$2.80

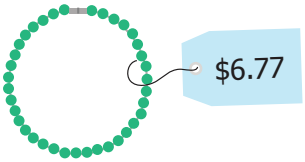

Joy paid $~~7~~.~~0~~0
− 6.77
$0.23

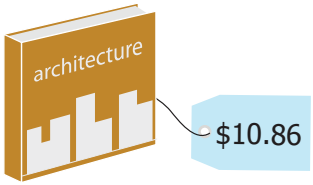

Joanne paid $1~~1~~.~~0~~0
− 10.86
$0.14

Copyright 2008-2009 Education.com

Created by : education.com
www.education.com/worksheets

Answer Sheet

Ballpark Snacks

Kyle and his friends went to the ballpark on Saturday. Each of them bought snacks to eat. Subtract to figure out how much change each person received.

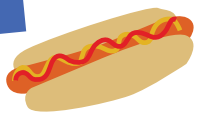

$1.97

Kyle paid $2.00
− 1.97
0.03

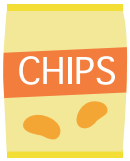

$0.65

Alex paid $5.00 (4 9 1)
− 0.65
$4.35

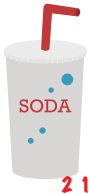

$2.20

Jonny paid $3.00 (2 1)
− 2.20
$0.80

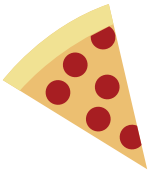

$3.80

Kira paid $10.00 (0 9 1)
− 3.80
$6.20

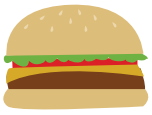

$4.08

Laney paid $5.00 (4 9 1)
− 4.08
$0.92

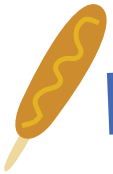

$0.88

Zach paid $1.00 (0 9 1)
− 0.88
$0.12

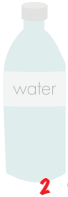

$2.25

Taylor paid $3.00 (2 9 1)
− 2.25
$0.75

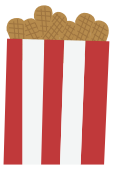

$0.54

Anna paid $1.00 (0 9 1)
− 0.54
$0.46

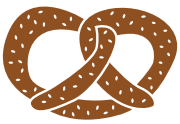

$1.20

Kelly paid $2.00 (1 1)
− 1.20
$0.80

Copyright 2008-2009 Education.com

Created by : education.com
www.education.com/worksheets