Division Detective

5th Grade

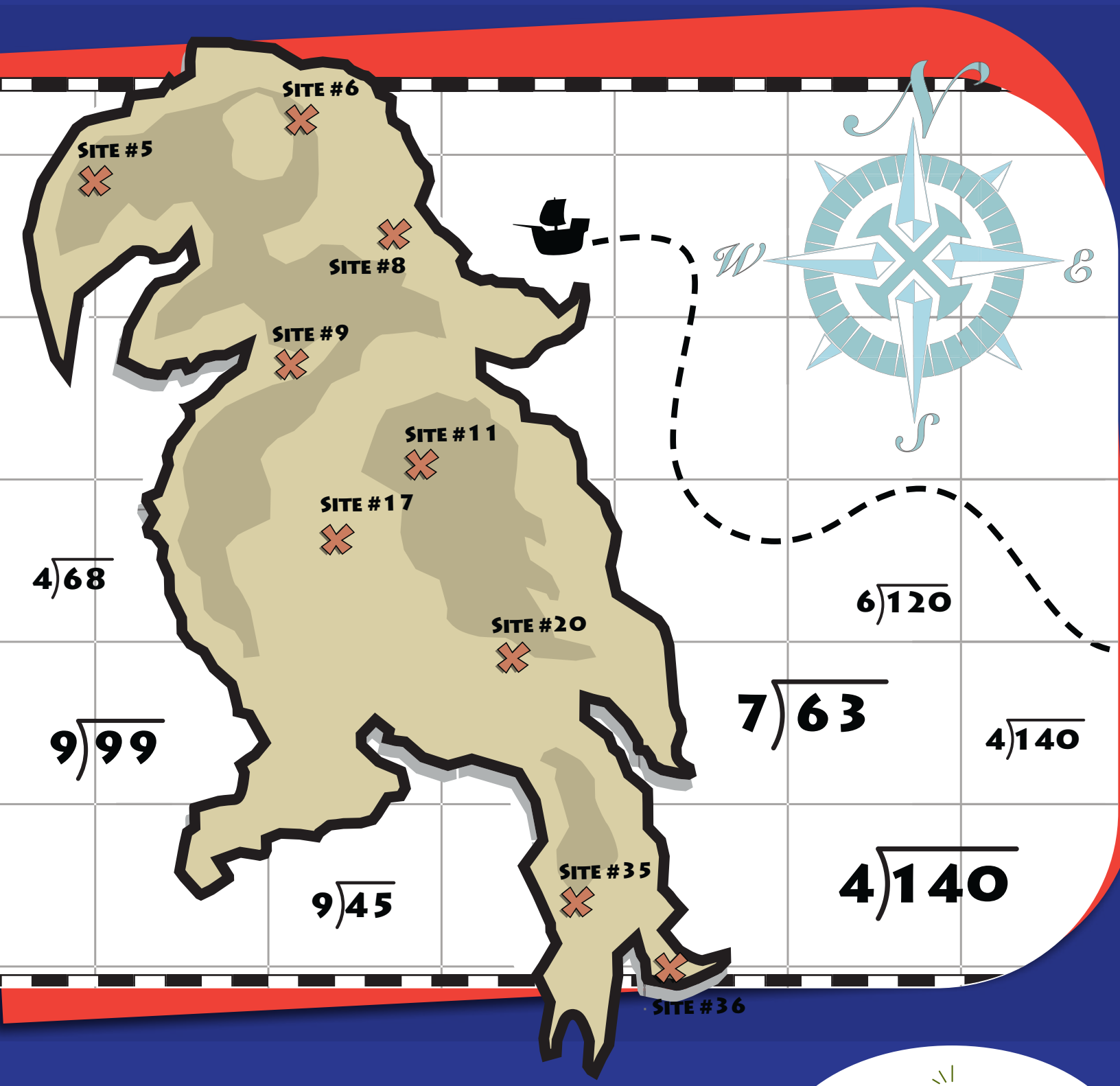

education.com

Table of Contents

Division Detective

Divide & Dig: Feather Cap Island *
Divide & Dig: Cannonball Island *
Divide & Dig: Black Beak Island *
Divide & Dig: The Island of Riches *
Divide & Dig: Lookout Island *
Divide & Dig: Sunken Anchor Island *
Divide & Dig: Jagged Diamond Island *
Divide & Dig: The Forbidden Island *
Divide & Dig: Enchantment Island *
Division Detective: West Coast USA *
Division Detective: East Coast USA *
Division Detective: Central USA *
Dividing Decimals Math Riddle *

Certificate of Completion
Answer Sheets

** Has an Answer Sheet*

Want more workbooks? Join Education.com Plus to save time and money.
http://www.education.com/education-plus/

Copyright © 2012 Education.com. All Rights Reserved

Divide & Dig #1

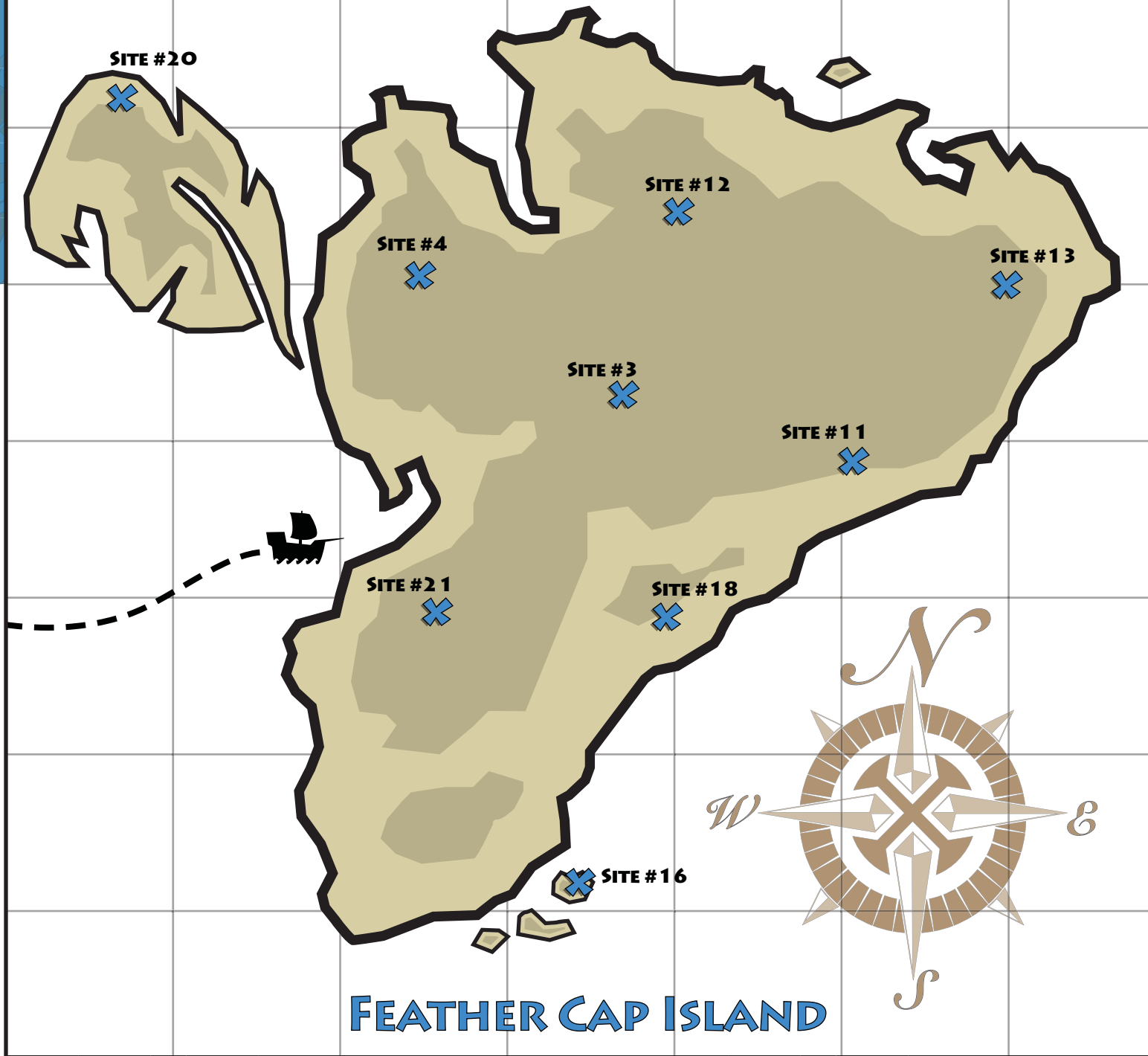

Treasure Hunt on Feather Cap Island

You and your pirate crew have arrived on an island that is known to have buried treasure. Someone is trying to fool you by placing decoy sites on the treasure map. To find the real site, solve the division problems. Then, cross out the sites with the numbers that correspond to each answer. The last site left contains the hidden treasure!

$6\overline{)120}$ $6\overline{)24}$

$10\overline{)120}$ $7\overline{)147}$

$5\overline{)55}$ $4\overline{)64}$

$9\overline{)117}$ $5\overline{)15}$

Copyright © 2009-2010 by Education.com

More worksheets at www.education.com/worksheets

Divide & Dig #2

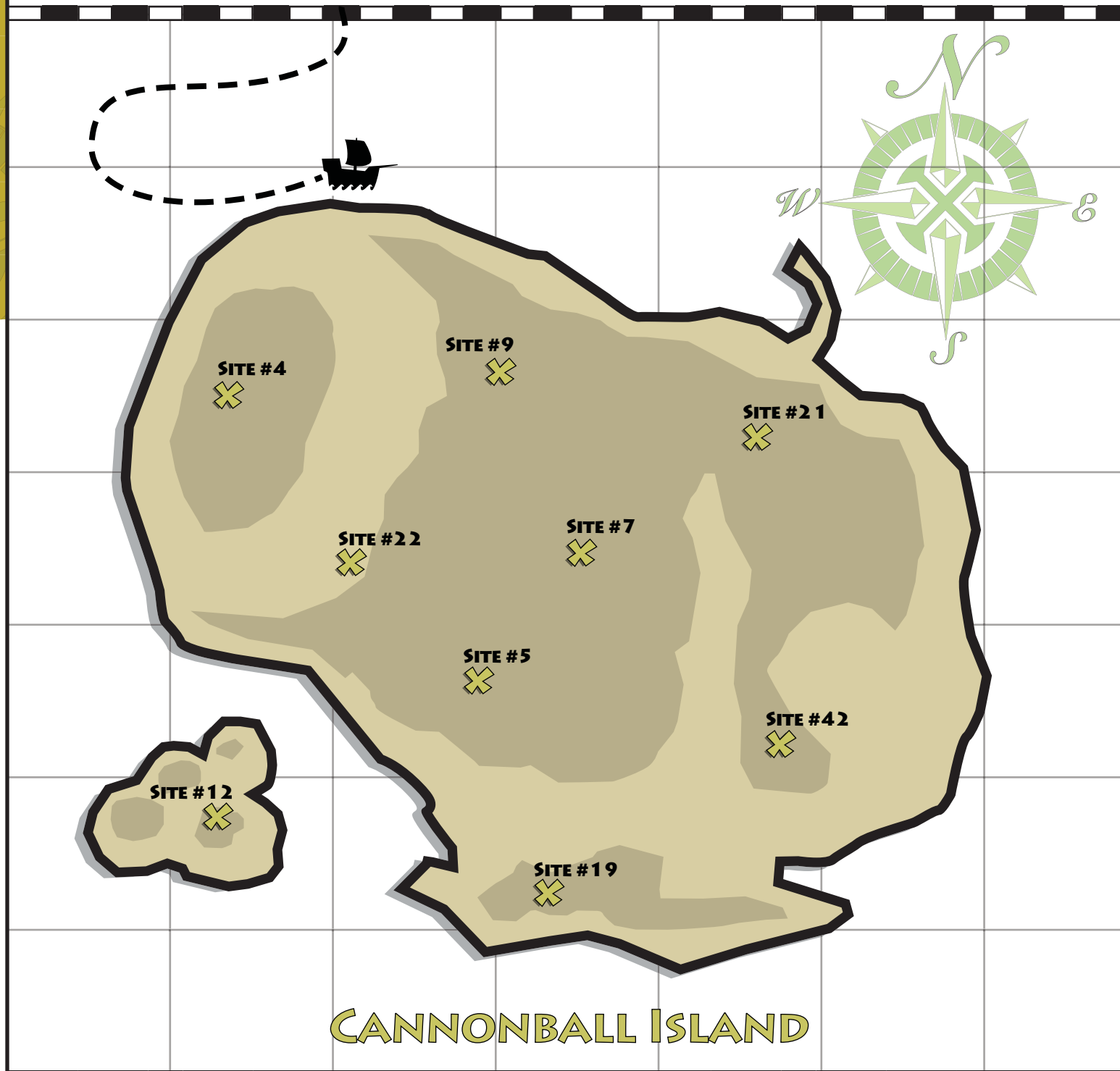

Treasure Hunt on Cannonball Island

You and your pirate crew have arrived on an island that is known to have buried treasure. Someone is trying to fool you by placing decoy sites on the treasure map. To find the real site, solve the division problems. Then, cross out the sites with the numbers that correspond to each answer. The last site left contains the hidden treasure!

$7\overline{)133}$ $2\overline{)84}$

$12\overline{)144}$ $2\overline{)44}$

$9\overline{)45}$ $2\overline{)42}$

$3\overline{)21}$ $4\overline{)16}$

education.com Copyright © 2009-2010 by Education.com

More worksheets at www.education.com/worksheets

Divide & Dig #3

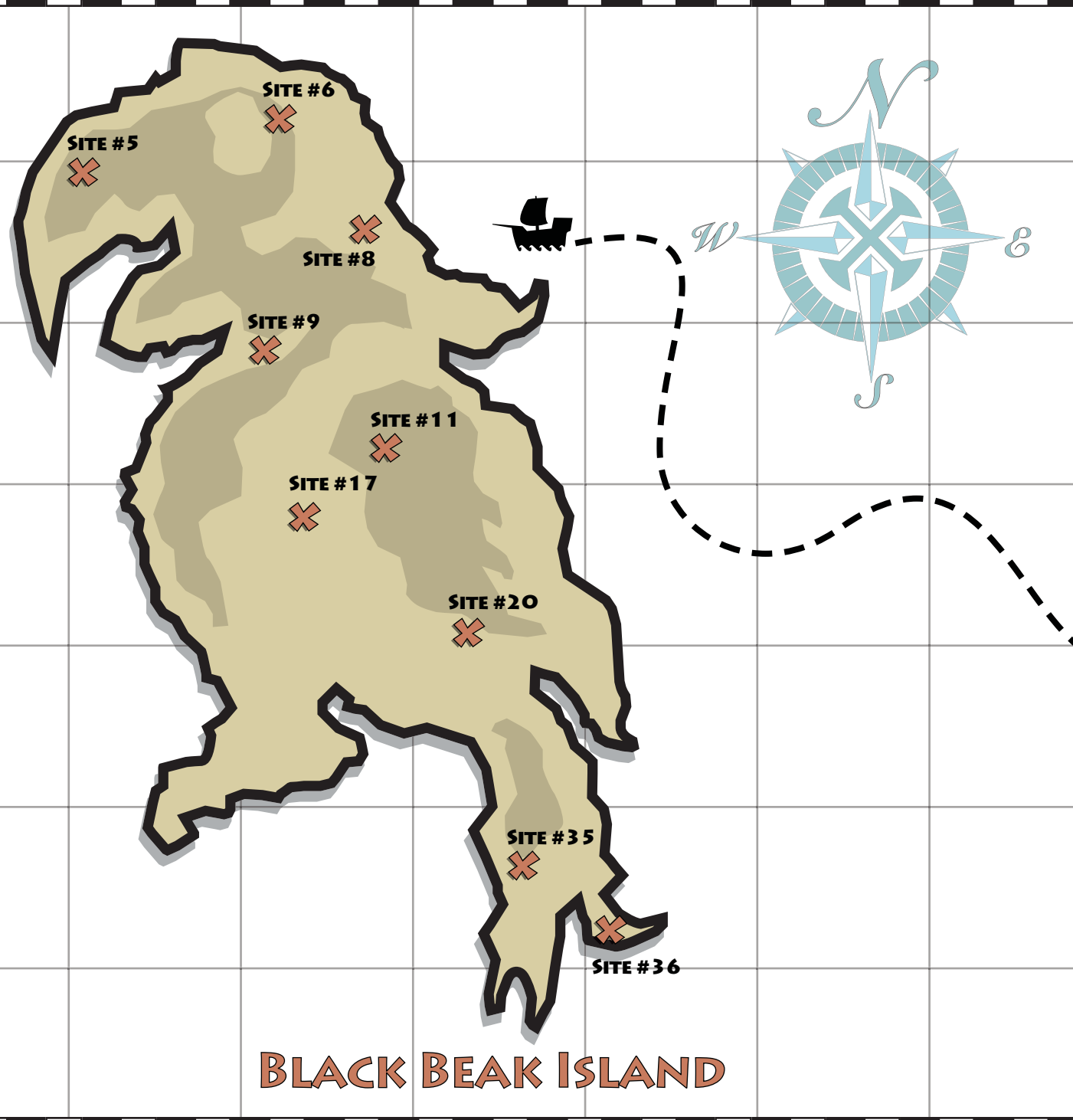

Treasure Hunt on Black Beak Island

You and your pirate crew have arrived on an island that is known to have buried treasure. Someone is trying to fool you by placing decoy sites on the treasure map. To find the real site, solve the division problems. Then, cross out the sites with the numbers that correspond to each answer. The last site left contains the hidden treasure!

$4\overline{)140}$

$2\overline{)72}$

$6\overline{)120}$

$7\overline{)63}$

$9\overline{)45}$

$9\overline{)99}$

$4\overline{)68}$

$10\overline{)80}$

education.com Copyright © 2009-2010 by Education.com

More worksheets at www.education.com/worksheets

Divide & Dig #4

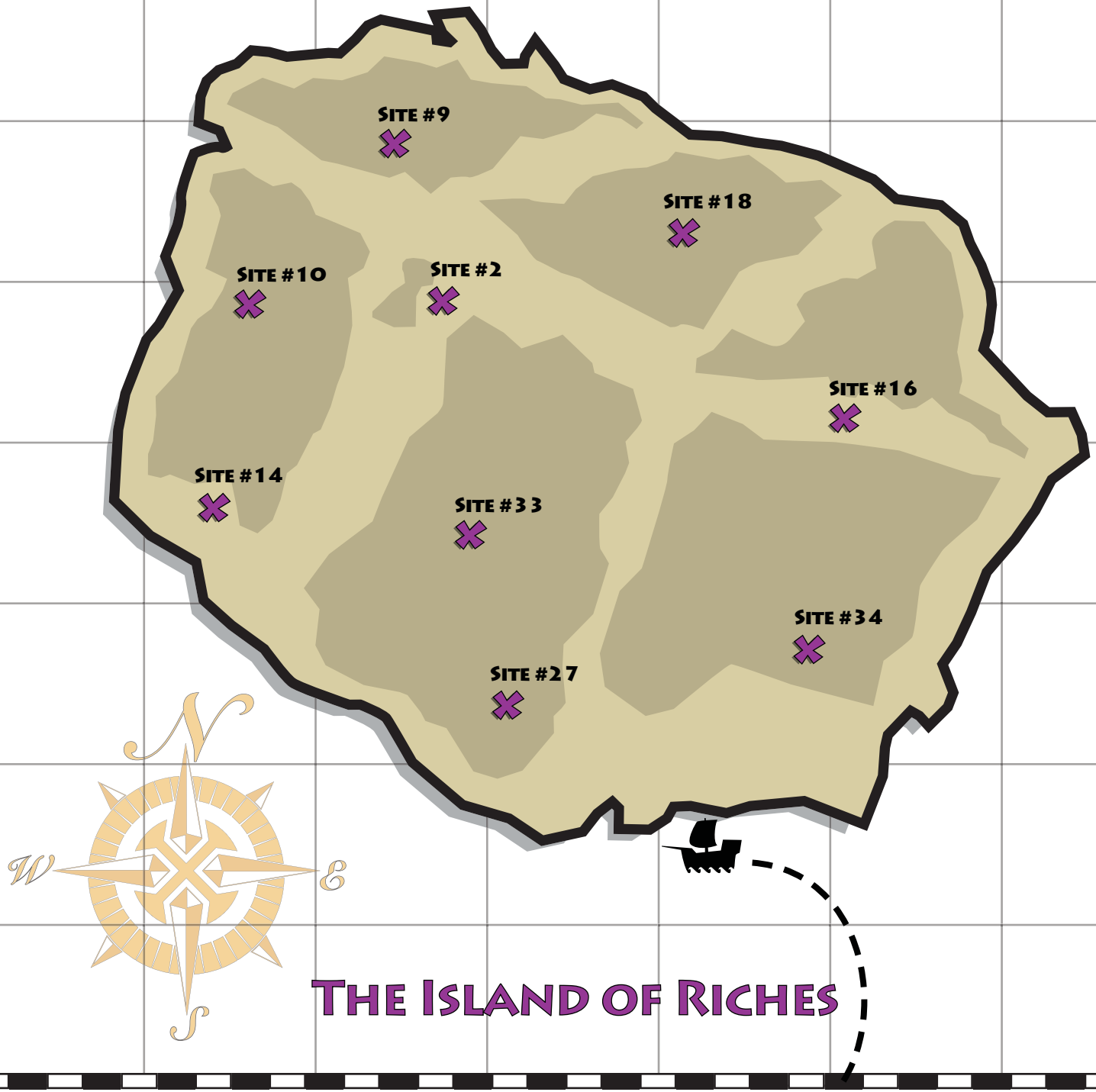

Treasure Hunt on The Island of Riches

You and your pirate crew have arrived on an island that is known to have buried treasure. Someone is trying to fool you by placing decoy sites on the treasure map. To find the real site, solve the division problems. Then, cross out the sites with the numbers that correspond to each answer. The last site left contains the hidden treasure!

$4\overline{)108}$ $4\overline{)56}$

$6\overline{)108}$ $7\overline{)63}$

$2\overline{)68}$ $6\overline{)12}$

$6\overline{)96}$ $9\overline{)90}$

Copyright © 2009-2010 by Education.com

More worksheets at www.education.com/worksheets

Divide & Dig #5

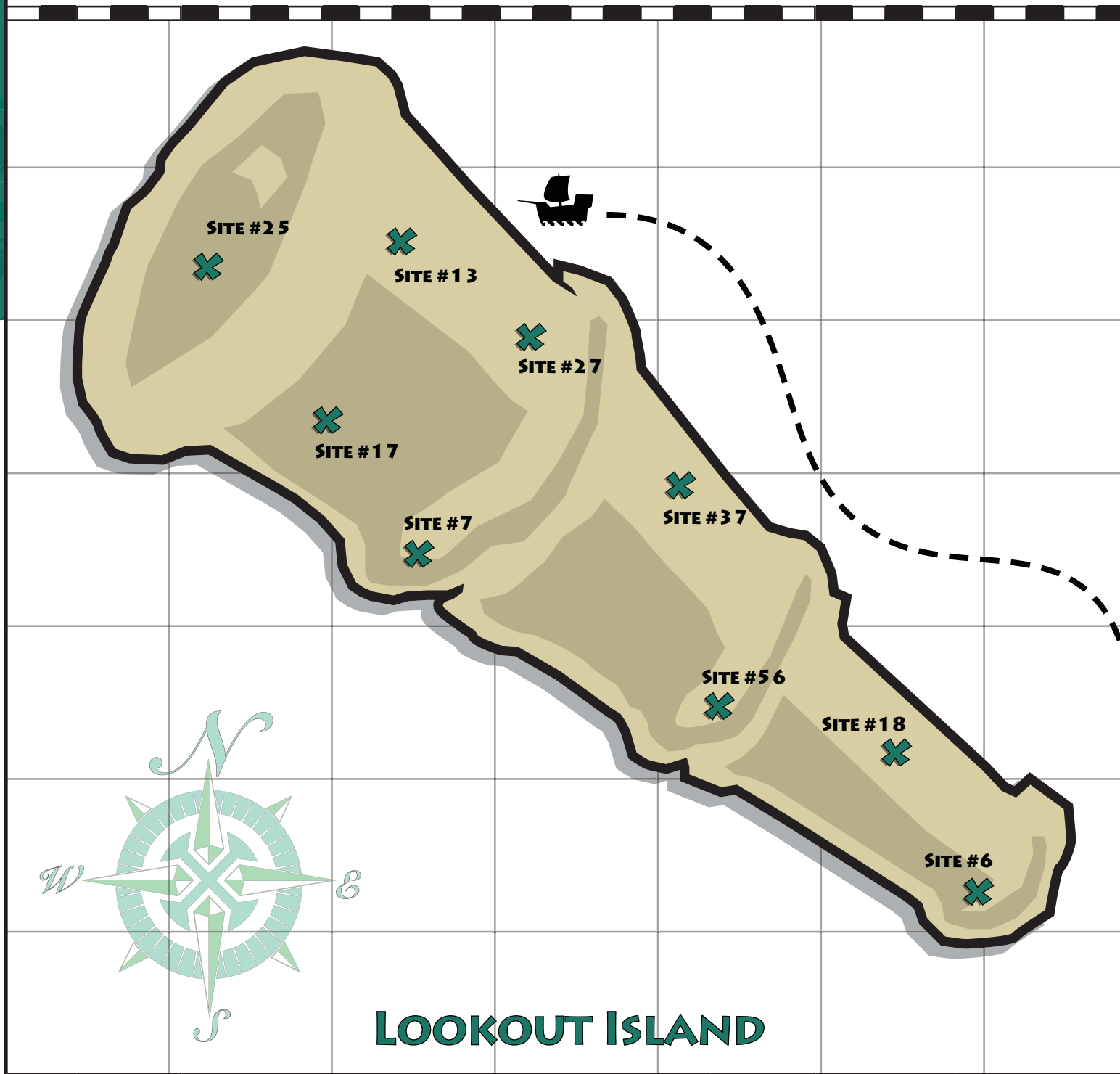

Treasure Hunt on Lookout Island

You and your pirate crew have arrived on an island that is known to have buried treasure. Someone is trying to fool you by placing decoy sites on the treasure map. To find the real site, solve the division problems. Then, cross out the sites with the numbers that correspond to each answer. The last site left contains the hidden treasure!

$5\overline{)125}$ $2\overline{)112}$

$2\overline{)54}$ $2\overline{)74}$

$5\overline{)85}$ $8\overline{)144}$

$5\overline{)30}$ $6\overline{)78}$

Copyright © 2009-2010 by Education.com

More worksheets at www.education.com/worksheets

Divide & Dig #6

Treasure Hunt on Sunken Anchor Island

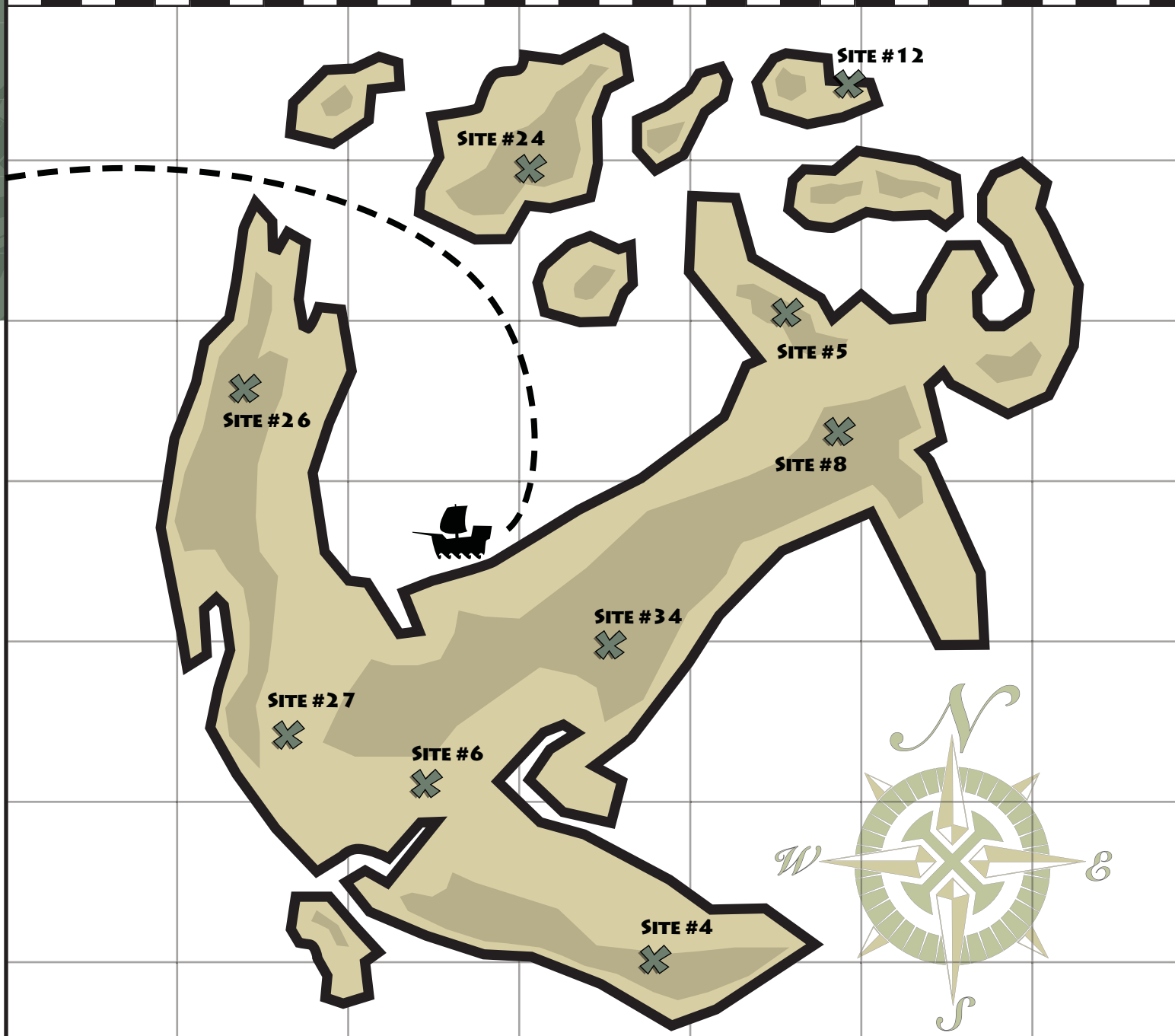

You and your pirate crew have arrived on an island that is known to have buried treasure. Someone is trying to fool you by placing decoy sites on the treasure map. To find the real site, solve the division problems. Then, cross out the sites with the numbers that correspond to each answer. The last site left contains the hidden treasure!

$9\overline{)108}$ $5\overline{)130}$

$11\overline{)55}$ $7\overline{)56}$

$8\overline{)48}$ $2\overline{)48}$

$3\overline{)81}$ $12\overline{)48}$

education.com Copyright © 2009-2010 by Education.com

More worksheets at www.education.com/worksheets

Divide & Dig #7

Treasure Hunt on Jagged Diamond Island

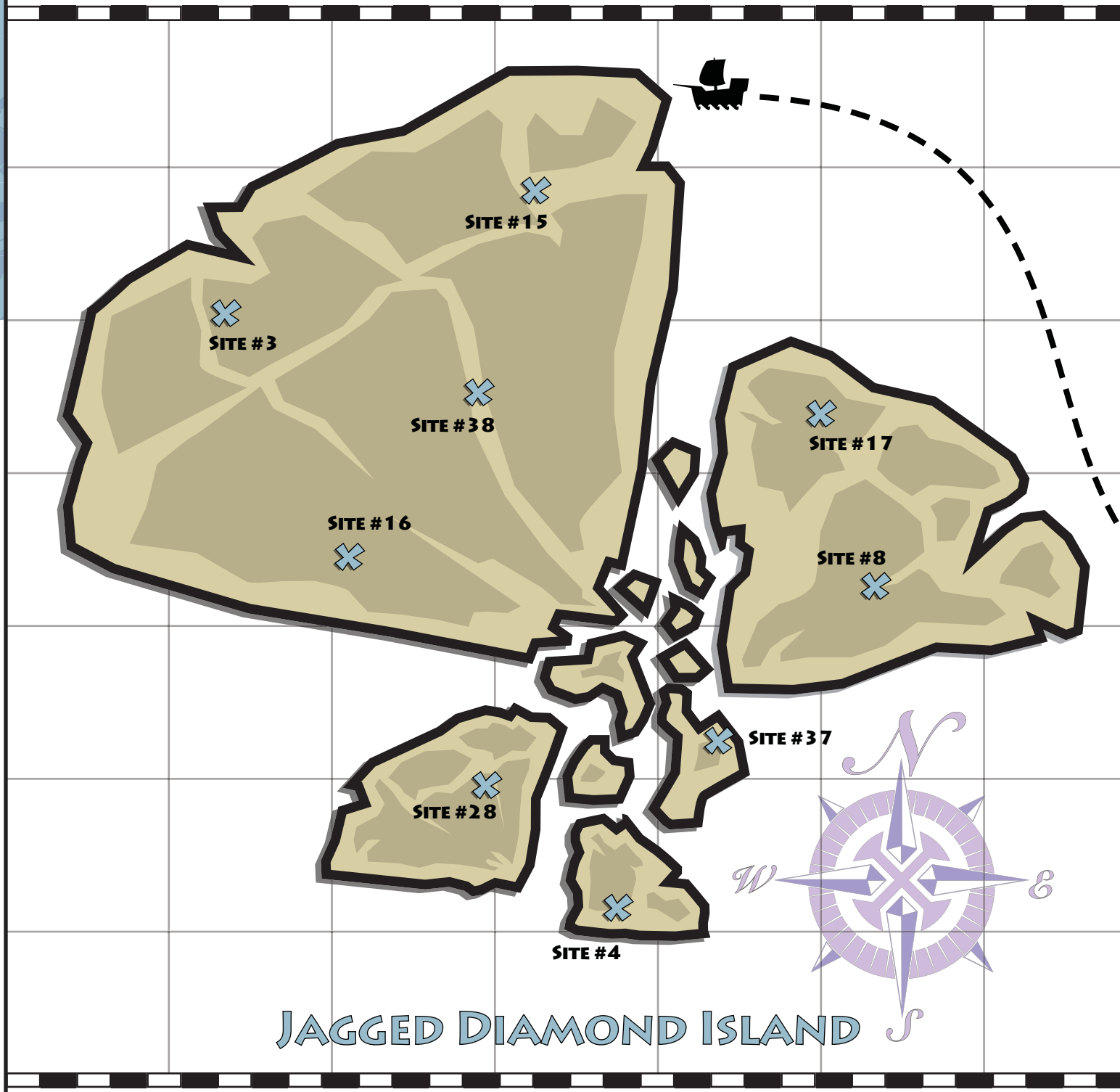

You and your pirate crew have arrived on an island that is known to have buried treasure. Someone is trying to fool you by placing decoy sites on the treasure map. To find the real site, solve the division problems. Then, cross out the sites with the numbers that correspond to each answer. The last site left contains the hidden treasure!

$3\overline{)48}$ $4\overline{)60}$

$6\overline{)102}$ $5\overline{)20}$

$2\overline{)74}$ $4\overline{)32}$

$3\overline{)114}$ $11\overline{)33}$

education.com Copyright © 2009-2010 by Education.com

More worksheets at www.education.com/worksheets

Divide & Dig #8

Treasure Hunt on The Forbidden Island

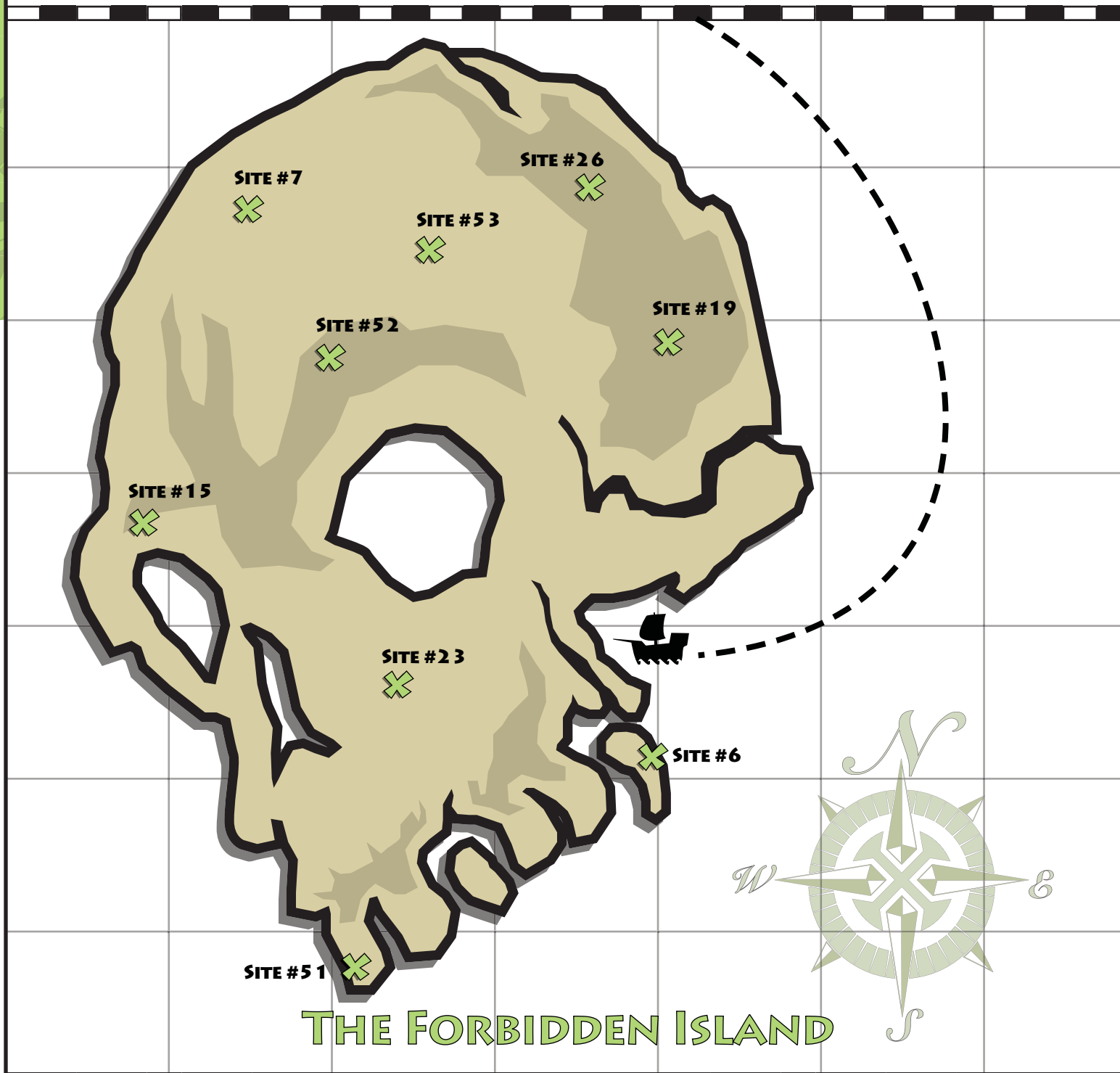

You and your pirate crew have arrived on an island that is known to have buried treasure. Someone is trying to fool you by placing decoy sites on the treasure map. To find the real site, solve the division problems. Then, cross out the sites with the numbers that correspond to each answer. The last site left contains the hidden treasure!

$2\overline{)52}$ $2\overline{)14}$

$2\overline{)106}$ $3\overline{)57}$

$6\overline{)36}$ $2\overline{)102}$

$6\overline{)138}$ $7\overline{)105}$

Copyright © 2009-2010 by Education.com

More worksheets at www.education.com/worksheets

Divide & Dig #9

Treasure Hunt on Enchantment Island

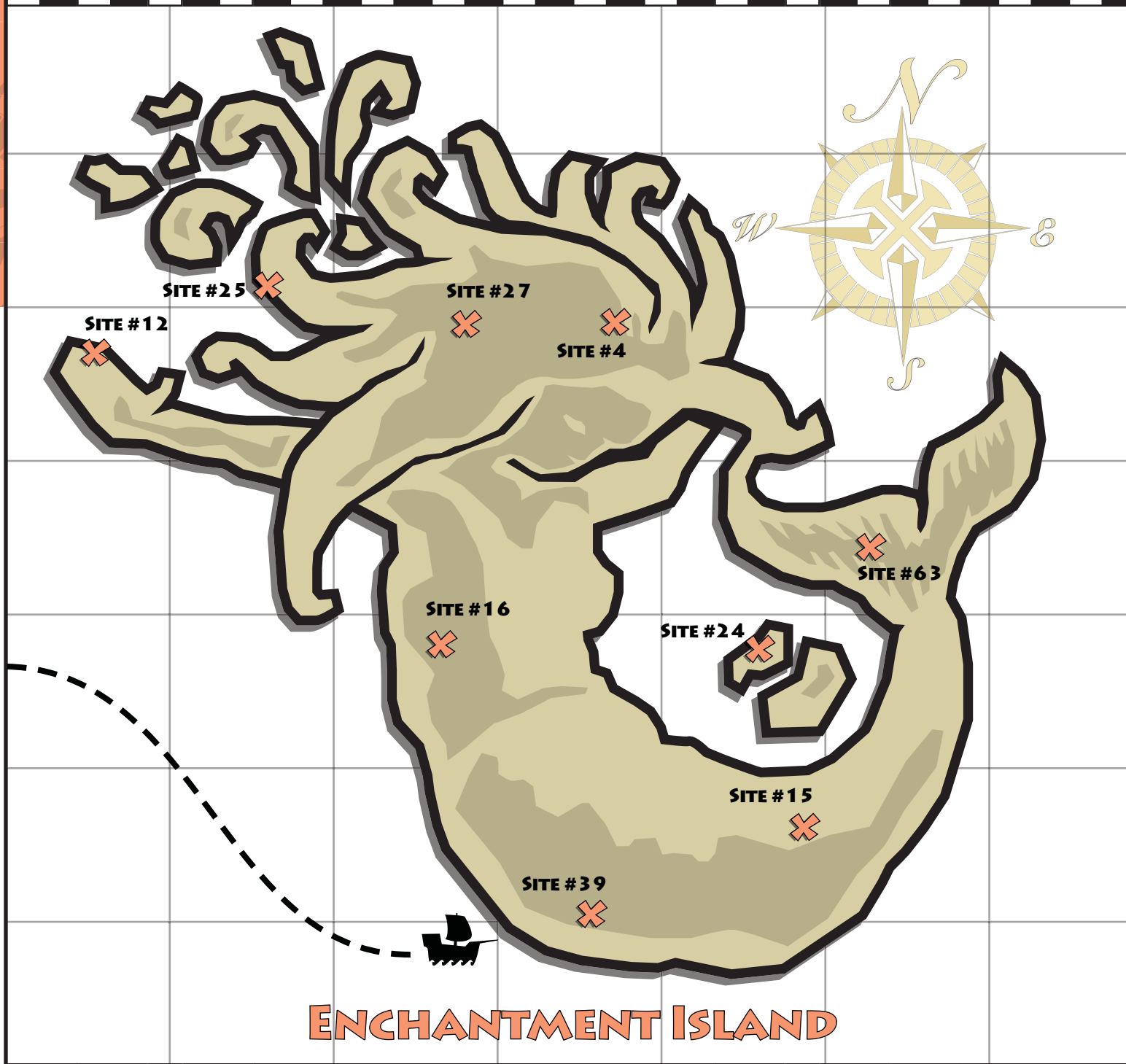

You and your pirate crew have arrived on an island that is known to have buried treasure. Someone is trying to fool you by placing decoy sites on the treasure map. To find the real site, solve the division problems. Then, cross out the sites with the numbers that correspond to each answer. The last site left contains the hidden treasure!

$7\overline{)28}$ $2\overline{)54}$

$2\overline{)126}$ $5\overline{)120}$

$6\overline{)90}$ $2\overline{)78}$

$2\overline{)24}$ $5\overline{)80}$

Copyright © 2009-2010 by Education.com

More worksheets at www.education.com/worksheets

Zoey Chase is on the Case!

Division Detail: West Coast USA

5th Grade

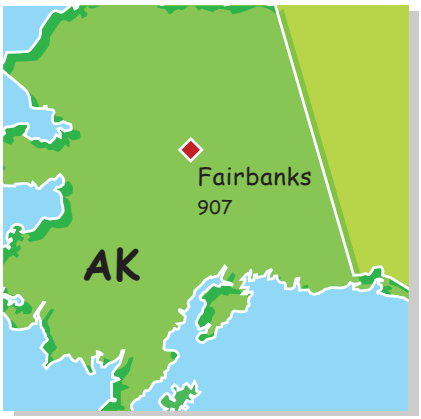

Detective Zoey Chase is searching for Sebastian the Scoundrel throughout the Western United States after he escaped from jail in Santa Barbara, California. Help Zoey follow Sebastian by solving the following division problems and drawing a line to each city and area code where he stops in the order the problems are given.

1. $5\overline{)3{,}095}$ = 619

-30
09
- 5
45
-45
0

San Diego

2. $3\overline{)1{,}530}$

3. $12\overline{)6{,}036}$

4. $9\overline{)4{,}581}$

5. $7\overline{)5{,}425}$

6. $8\overline{)7{,}424}$

7. $3\overline{)2{,}424}$

8. $11\overline{)2{,}288}$

9. $6\overline{)5{,}442}$

10. $8\overline{)5{,}656}$

11. $3\overline{)1{,}560}$

12.

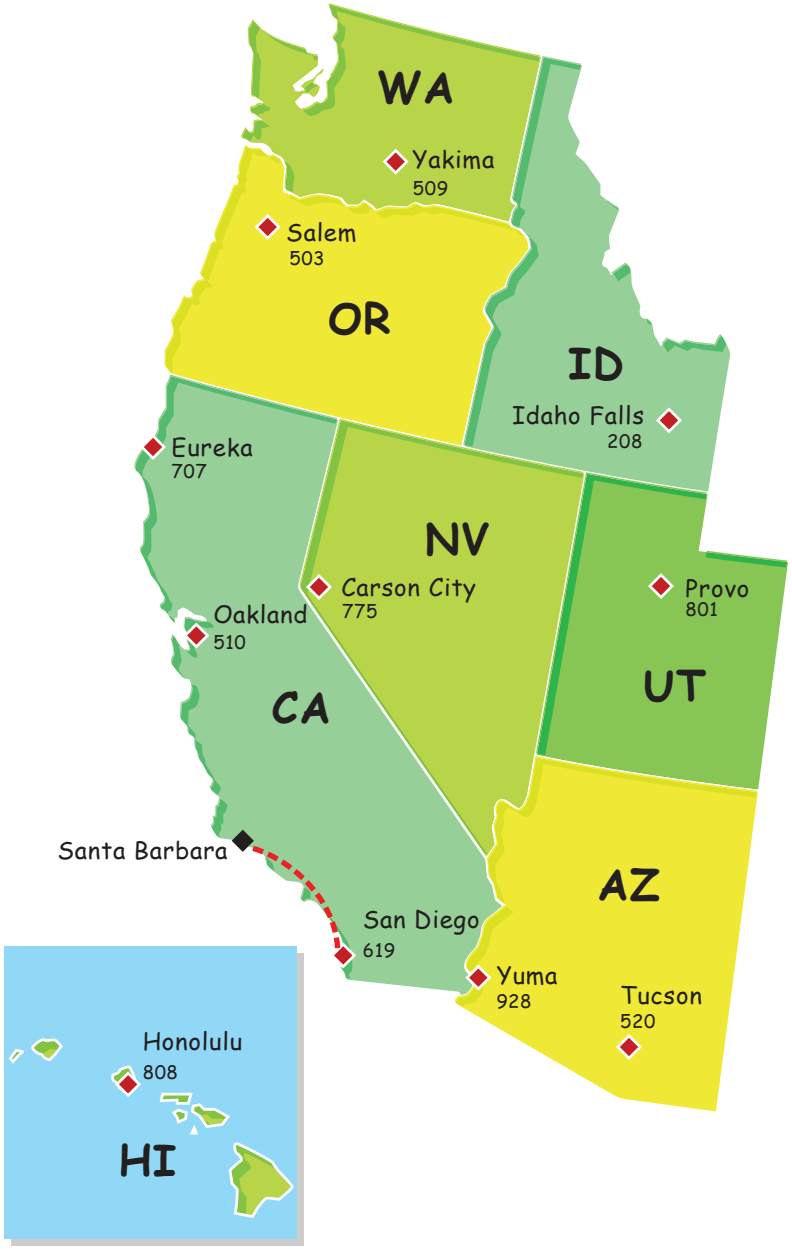

$4\overline{)3{,}204}$

Copyright 2008-2009 Education.com

created by: education.com
www.education.com/worksheets

Zoey Chase is on the Case!

Division Detail: East Coast USA

5th Grade

Detective Zoey Chase is searching for Jailbreak Jimmy throughout the Eastern United States after he escaped from jail in Albany, New York. Help Zoey follow Jimmy by solving the following division problems and drawing a line to each city and area code where he stops in the order the problems are given.

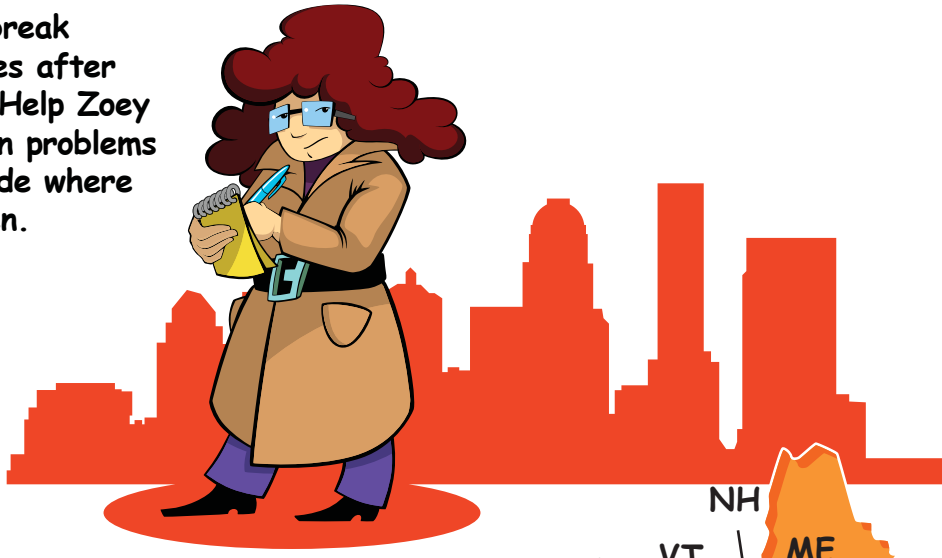

1. $8\overline{)1{,}656}$ = 207
   -16
   056
   - 56
   0
   Portland

2. $12\overline{)7{,}404}$

3. $7\overline{)1{,}764}$

4. $3\overline{)2{,}550}$

5. $6\overline{)3{,}012}$

6. $5\overline{)3{,}515}$

7. $2\overline{)502}$

8. $4\overline{)2{,}868}$

9. $9\overline{)5{,}526}$

10. $6\overline{)4{,}812}$

11. $13\overline{)3{,}926}$

12. $2\overline{)1{,}686}$

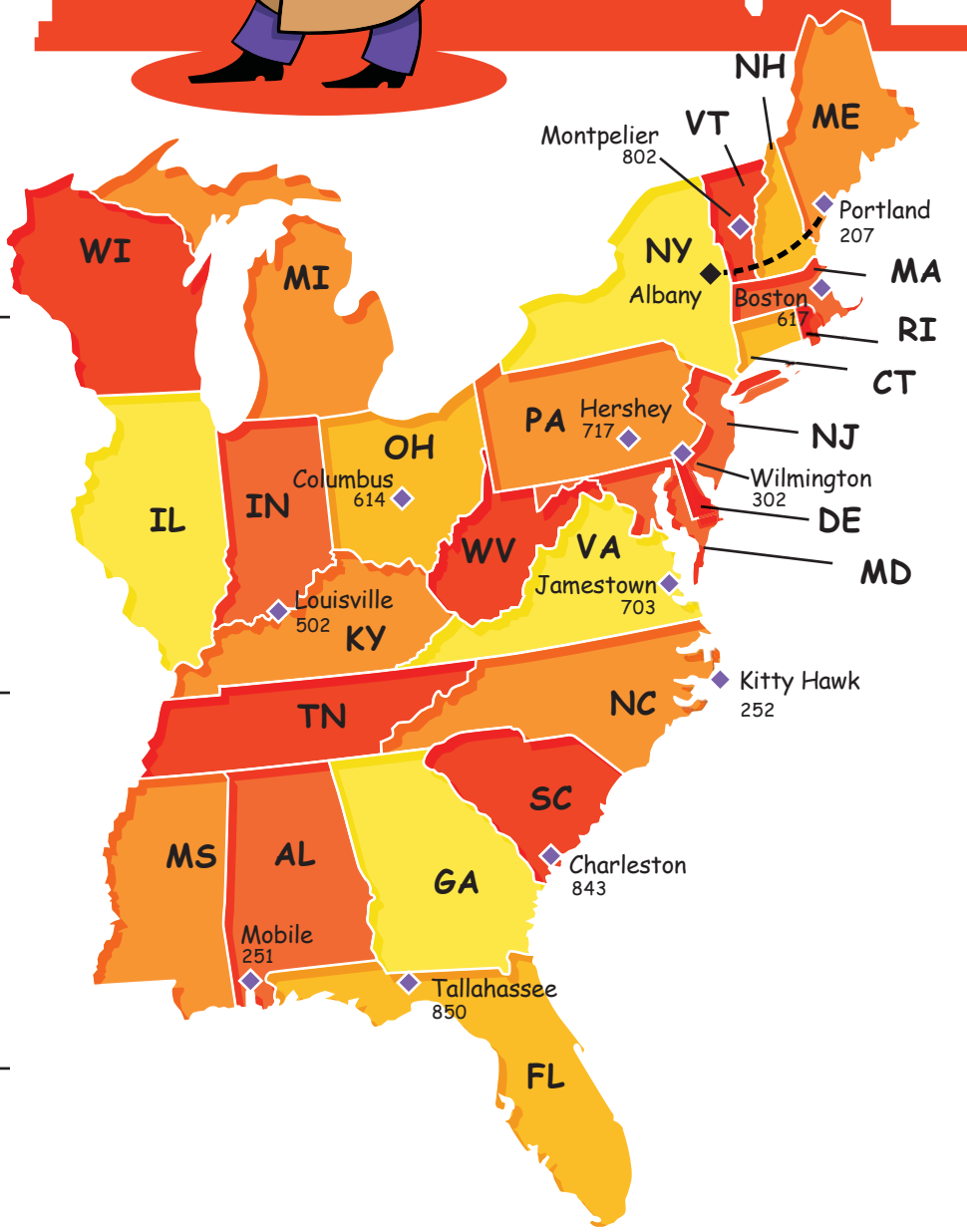

Copyright 2008-2009 Education.com

created by: education.com
www.education.com/worksheets

Zoey Chase is on the Case!

Area Code Agent: Central USA

5th Grade

Detective Zoey Chase is searching for Olga the Outlaw throughout the Central United States after she escaped from jail in Vail, Colorado. Help Zoey follow Olga by solving the following division problems and drawing a line to each city and area code where she stops in the order the problems are given.

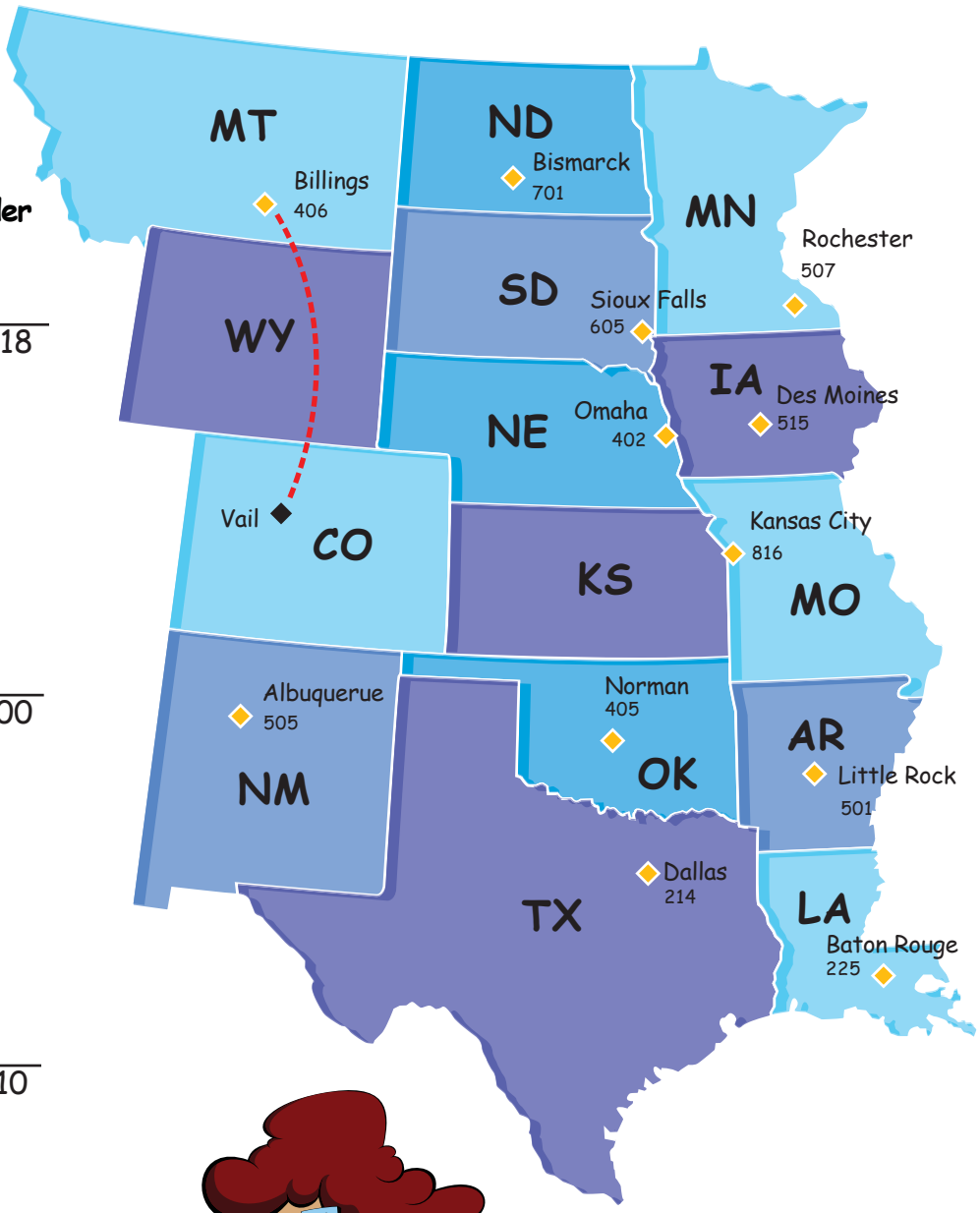

1. $6\overline{)2{,}436}$ = 406
   -24
   036
   - 36
   0
   Billings

2. $4\overline{)2{,}028}$

3. $9\overline{)3{,}618}$

4. $5\overline{)2{,}575}$

5. $3\overline{)642}$

6. $8\overline{)1{,}800}$

7. $6\overline{)3{,}030}$

8. $11\overline{)4{,}455}$

9. $2\overline{)1{,}210}$

10. $9\overline{)6{,}309}$

11. $7\overline{)3{,}507}$

12. $4\overline{)3{,}264}$

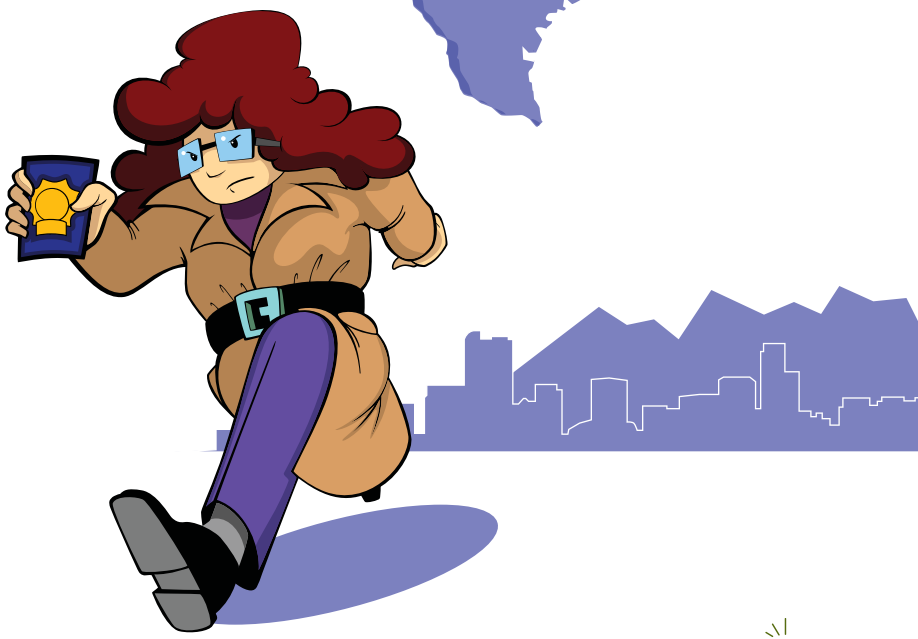

created by: education.com
www.education.com/worksheets

Copyright 2008-2009 Education.com

Solve the Riddle!

Dividing Decimals

Solve the division problems below to find what number goes with each word. Then enter each word in the space below to find out the riddle!

1. 4.3 ÷ 2.3 = **HAS**
2. 9.81 ÷ 4.1 = **YOU**
3. 1.56 ÷ 7.6 = **THAT**
4. 29.2 ÷ 5.9 = **A**
5. 71.5 ÷ 62.1 = **CATCH**
6. 49.3 ÷ 28.4 = **HOW**
7. 3.62 ÷ 8.8 = **BUT**
8. 73.8 ÷ 0.4 = **HAIR**
9. 0.75 ÷ 0.50 = **WHAT**
10. 3.46 ÷ 88.60 = **WOULD**
11. 68.2 ÷ 45.0 = **THE**
12. 793.1 ÷ 000.3 = **THROW**
13. 882.1 ÷ 50.12 = **PAPER**
14. 41.8 ÷ 41.4 = **NOT**
15. 99.9 ÷ 100.1 = **AND**
16. 2.20 ÷ 50 = **NEVER**
17. 0.58 ÷ 4.64 = **CAN**
18. 48 ÷ .02 = **COLD**

							?
1.5	**.125**	**2.39268**	**1.151368**	**0.41136**	**1.0096618**	**2,643.6**	

4.9491525	**2,400**

education.com

Copyright © 2011-2012 by Education.com

More worksheets at www.education.com/worksheets

Great job!

_____

is an Education.com math superstar

education.com

Answer Sheets

Division Detective

Divide & Dig: Feather Cap Island
Divide & Dig: Cannonball Island
Divide & Dig: Black Beak Island
Divide & Dig: The Island of Riches
Divide & Dig: Lookout Island
Divide & Dig: Sunken Anchor Island
Divide & Dig: Jagged Diamond Island
Divide & Dig: The Forbidden Island
Divide & Dig: Enchantment Island
Division Detective: West Coast USA
Division Detective: East Coast USA
Division Detective: Central USA
Dividing Decimals Math Riddle

Want more workbooks? Join Education.com Plus to save time and money.
http://www.education.com/education-plus/

Copyright © 2012 Education.com. All Rights Reserved

Answer Sheet

Divide & Dig #1

Treasure Hunt on
Feather Cap Island

You and your pirate crew have arrived on an island that is known to have buried treasure. Someone is trying to fool you by placing decoy sites on the treasure map. To find the real site, solve the division problems. Then, cross out the sites with the numbers that correspond to each answer. The last site left contains the hidden treasure!

```
     20
6)120
 -12
   00
```

```
     4
6)24
 -24
  0
```

```
     12
10)120
  -10
    20
   -20
     0
```

```
     21
7)147
 -14
   07
   -7
    0
```

```
     11
5)55
 -5
  05
  -5
   0
```

```
     16
4)64
 -4
  24
 -24
   0
```

```
     13
9)117
 -9
   27
  -27
    0
```

```
     3
5)15
 -15
   0
```

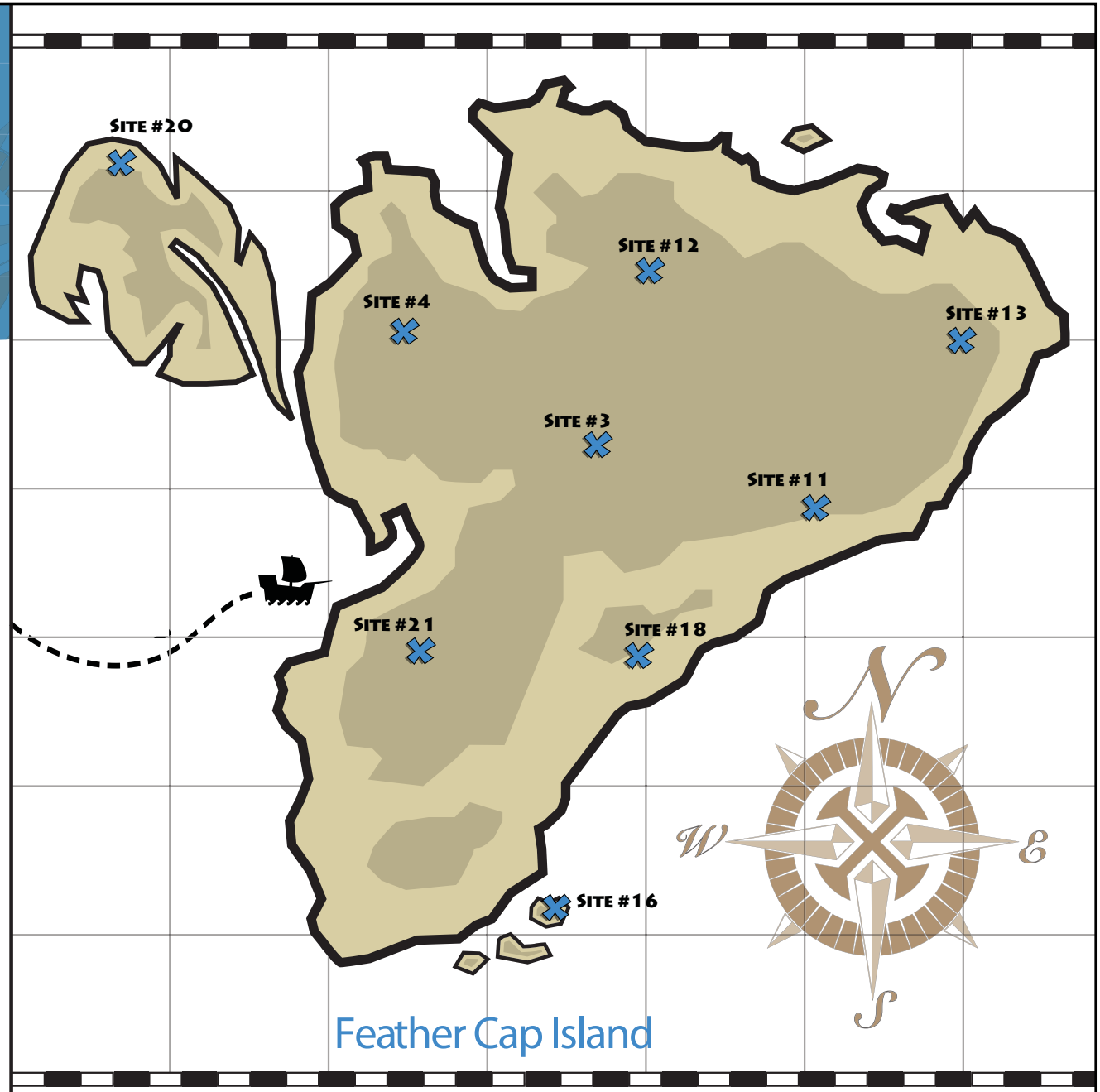

education.com Copyright © 2009-2010 by Education.com

More worksheets at www.education.com/worksheets

Answer Sheet

Divide & Dig #2

Treasure Hunt on Cannonball Island

You and your pirate crew have arrived on an island that is known to have buried treasure. Someone is trying to fool you by placing decoy sites on the treasure map. To find the real site, solve the division problems. Then, cross out the sites with the numbers that correspond to each answer. The last site left contains the hidden treasure!

$$\begin{array}{r} 19 \\ 7\overline{)133} \\ -7 \\ \hline 63 \\ -63 \\ \hline 0 \end{array}$$

$$\begin{array}{r} 42 \\ 2\overline{)84} \\ -8 \\ \hline 04 \\ -4 \\ \hline 0 \end{array}$$

$$\begin{array}{r} 12 \\ 12\overline{)144} \\ -12 \\ \hline 24 \\ -24 \\ \hline 0 \end{array}$$

$$\begin{array}{r} 22 \\ 2\overline{)44} \\ -4 \\ \hline 04 \\ -4 \\ \hline 0 \end{array}$$

$$\begin{array}{r} 5 \\ 9\overline{)45} \\ -45 \\ \hline 0 \end{array}$$

$$\begin{array}{r} 21 \\ 2\overline{)42} \\ -4 \\ \hline 02 \\ -2 \\ \hline 0 \end{array}$$

$$\begin{array}{r} 7 \\ 3\overline{)21} \\ -21 \\ \hline 0 \end{array}$$

$$\begin{array}{r} 4 \\ 4\overline{)16} \\ -16 \\ \hline 0 \end{array}$$

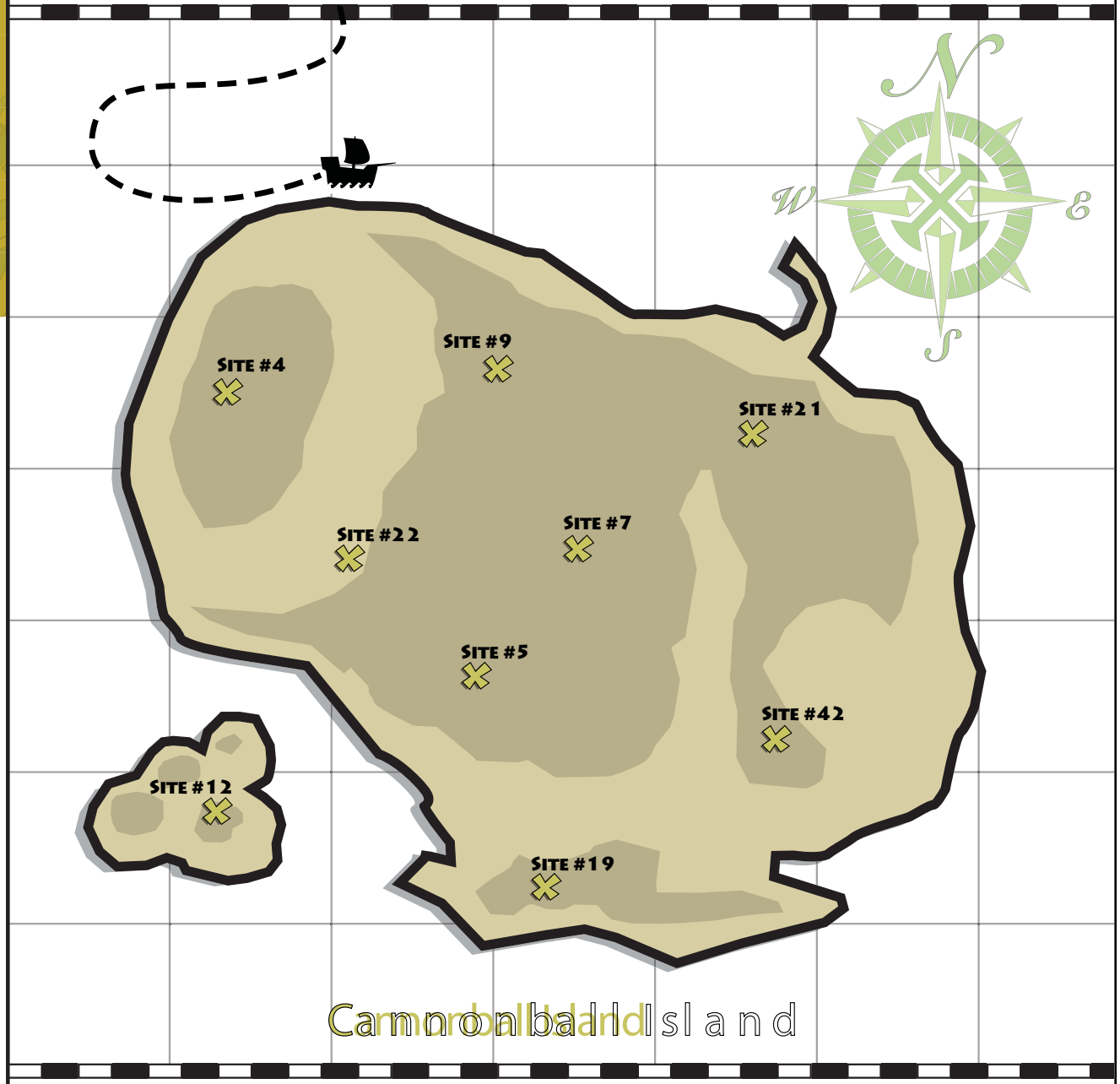

education.com Copyright © 2009-2010 by Education.com

More worksheets at www.education.com/worksheets

Answer Sheet

Divide & Dig #3

Treasure Hunt on
Black Beak Island

You and your pirate crew have arrived on an island that is known to have buried treasure. Someone is trying to fool you by placing decoy sites on the treasure map. To find the real site, solve the division problems. Then, cross out the sites with the numbers that correspond to each answer. The last site left contains the hidden treasure!

```
     35
4)140
 -12
   20
  -20
    0
```

```
     36
2)
 -6
  12
 -12
   0
```

```
     20
6)120
 -12
   00
```

```
      9
7)63
 -63
   0
```

```
      5
9)45
 -45
   0
```

```
     11
9)99
 -9
  09
  -9
   0
```

```
     17
4)68
 -4
  28
 -28
   0
```

```
      8
10)80
  -80
    0
```

ANSWER SHEET

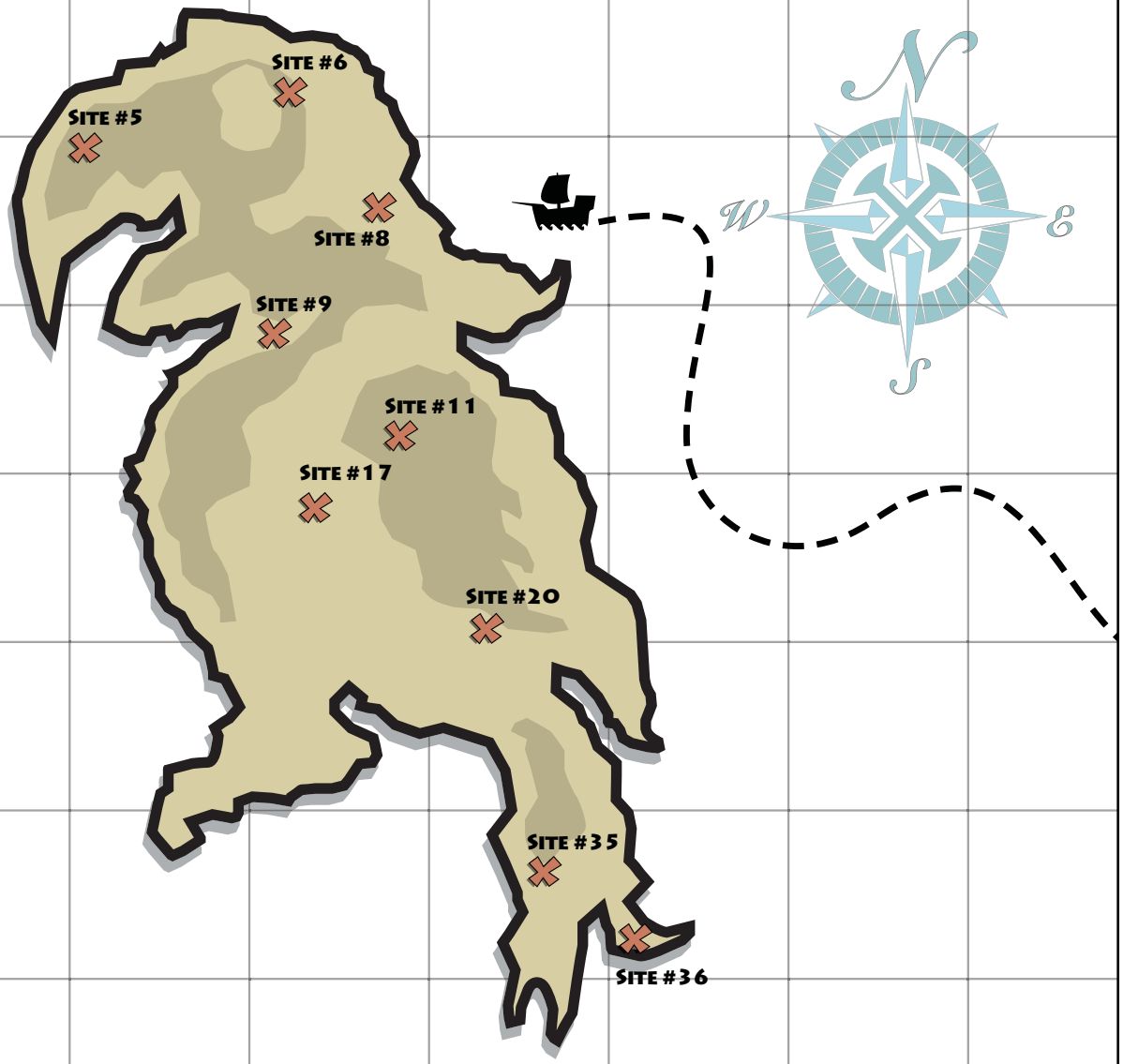

education.com Copyright © 2009-2010 by Education.com

More worksheets at www.education.com/worksheets

Answer Sheet

Divide & Dig #4

Treasure Hunt on
The Island of Riches

You and your pirate crew have arrived on an island that is known to have buried treasure. Someone is trying to fool you by placing decoy sites on the treasure map. To find the real site, solve the division problems. Then, cross out the sites with the numbers that correspond to each answer. The last site left contains the hidden treasure!

```
    27
4)108
 - 8
   28
 - 28
    0
```

```
    14
4)56
 -4
  16
 -16
   0
```

```
    18
6)108
 - 6
   48
 - 48
    0
```

```
    9
7)63
 -63
   0
```

```
    34
2)68
 -6
  08
  -8
   0
```

```
    2
6)12
 -12
   0
```

```
    16
6)96
 -6
  36
 -36
   0
```

```
    10
9)90
 -9
  00
```

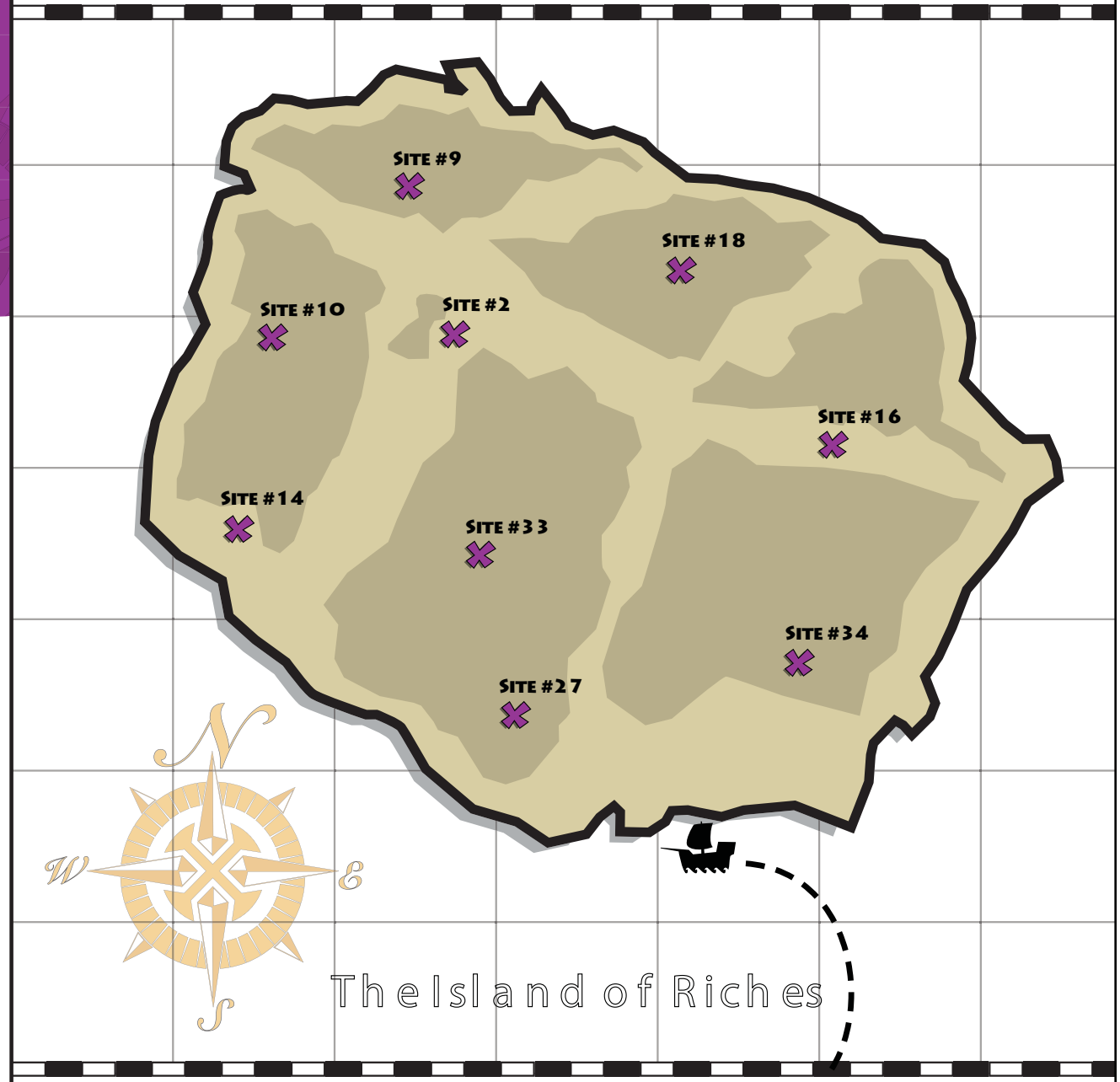

education.com Copyright © 2009-2010 by Education.com

More worksheets at www.education.com/worksheets

Answer Sheet

Divide & Dig #5

Treasure Hunt on Lookout Island

You and your pirate crew have arrived on an island that is known to have buried treasure. Someone is trying to fool you by placing decoy sites on the treasure map. To find the real site, solve the division problems. Then, cross out the sites with the numbers that correspond to each answer. The last site left contains the hidden treasure!

```
    25
5)125
 -10
   25
  -25
    0
```

```
    56
2)112
 -10
   12
  -12
    0
```

```
    27
2)54
 -4
  14
 -14
   0
```

```
    37
2)74
 -6
  14
 -14
   0
```

```
    17
5)85
 -5
  35
 -35
   0
```

```
    18
8)144
 -8
  64
 -64
   0
```

```
     6
5)30
 -30
   0
```

```
    13
6)78
 -6
  18
 -18
   0
```

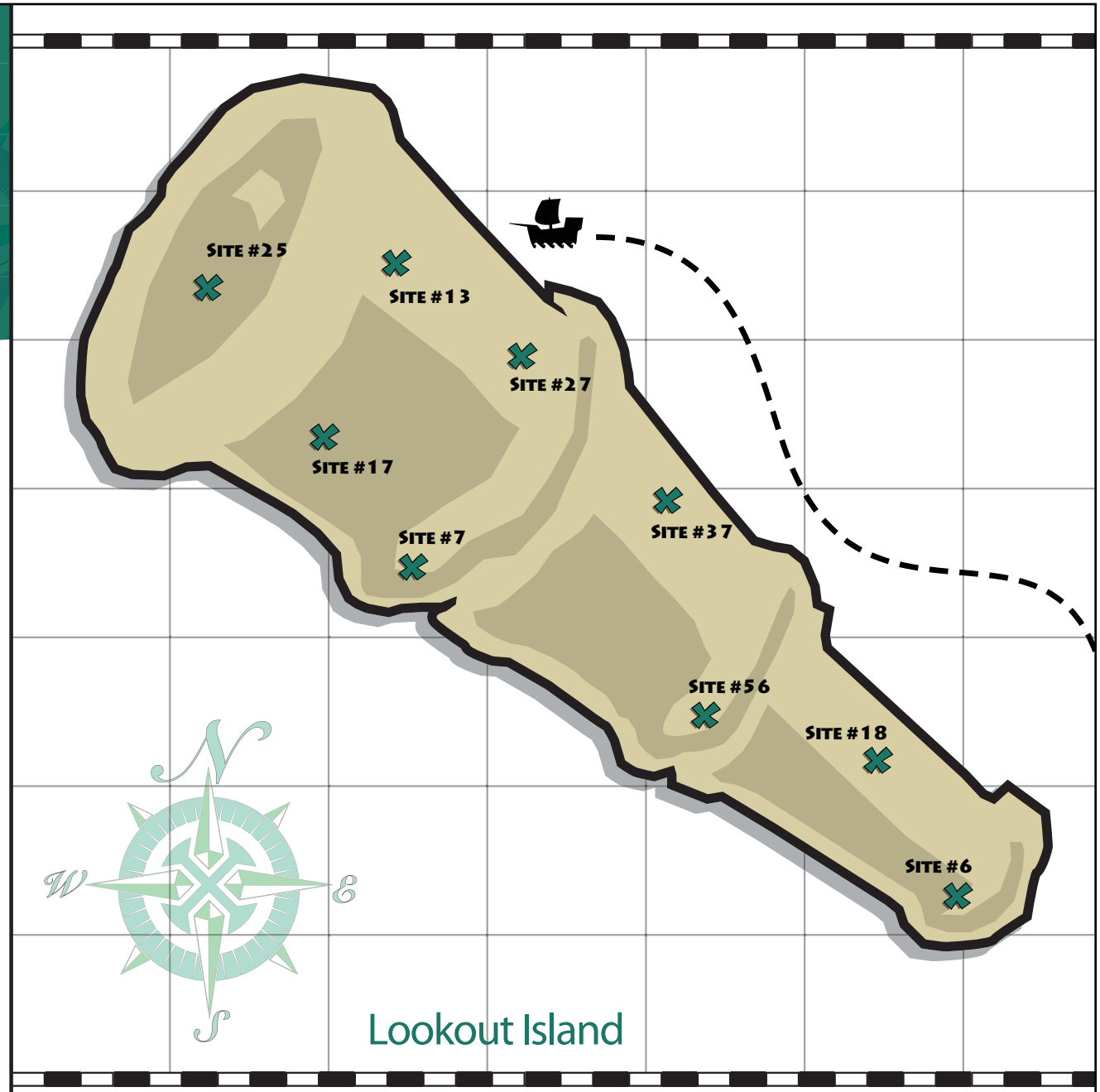

education.com Copyright © 2009-2010 by Education.com

More worksheets at www.education.com/worksheets

Answer Sheet

Divide & Dig #6

Treasure Hunt on
Sunken Anchor Island

You and your pirate crew have arrived on an island that is known to have buried treasure. Someone is trying to fool you by placing decoy sites on the treasure map. To find the real site, solve the division problems. Then, cross out the sites with the numbers that correspond to each answer. The last site left contains the hidden treasure!

```
     12
9)108
  -9
   18
  -18
    0
```

```
     26
5)130
  -10
   30
  -30
    0
```

```
      5
11)55
  -55
    0
```

```
      8
7)56
  -56
    0
```

```
      6
8)48
  -48
    0
```

```
     24
2)48
  -4
   08
   -8
    0
```

```
     27
3)81
  -6
   21
  -21
    0
```

```
      4
12)48
  -48
    0
```

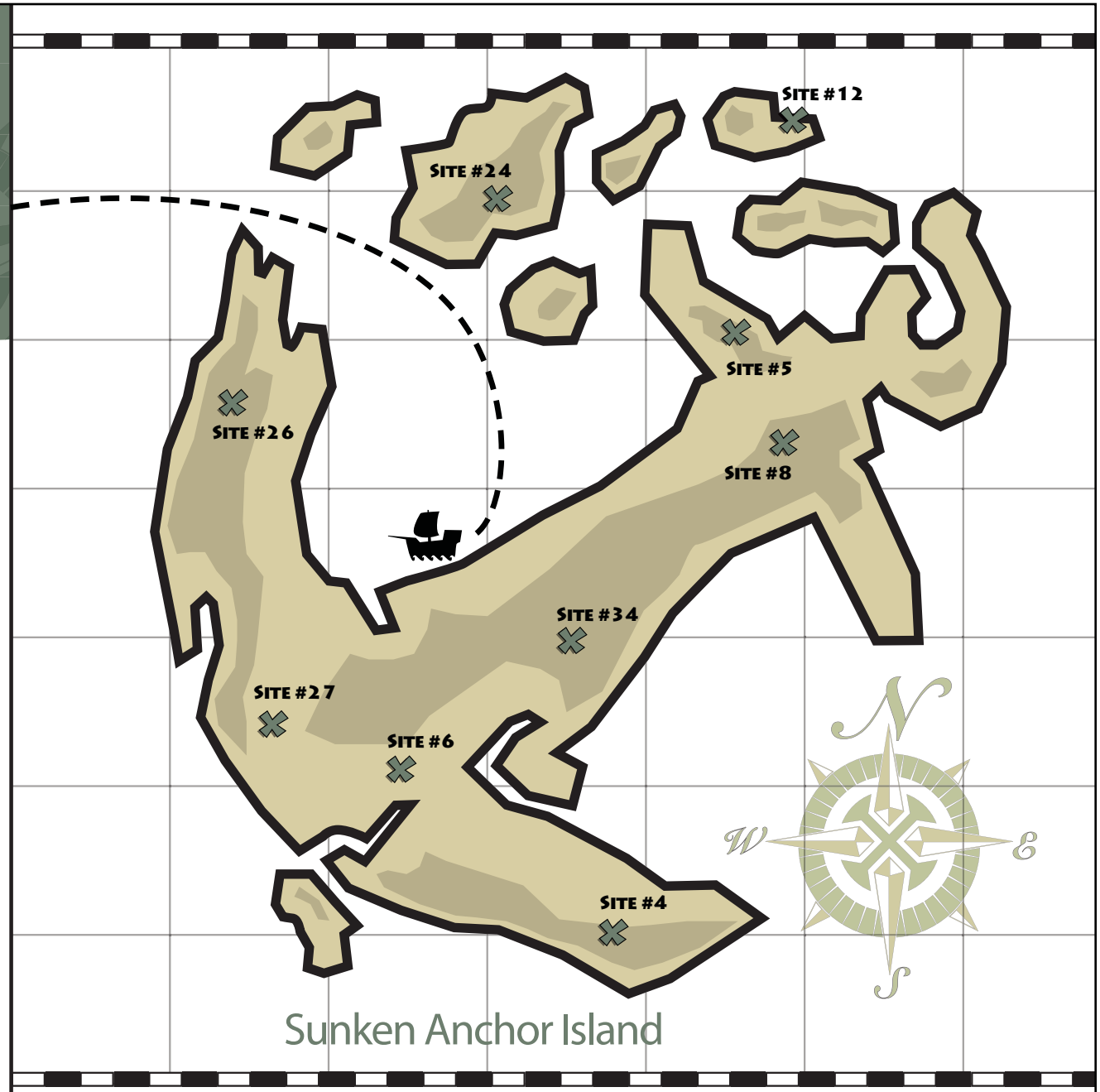

education.com Copyright © 2009-2010 by Education.com

More worksheets at www.education.com/worksheets

Answer Sheet

Divide & Dig #7

Treasure Hunt on
Jagged Diamond Island

You and your pirate crew have arrived on an island that is known to have buried treasure. Someone is trying to fool you by placing decoy sites on the treasure map. To find the real site, solve the division problems. Then, cross out the sites with the numbers that correspond to each answer. The last site left contains the hidden treasure!

```
   16
3)48
 -3
  18
 -18
   0
```

```
   15
4)60
 -4
  20
 -20
   0
```

```
   17
6)102
 -6
  42
 -42
   0
```

```
   4
5)20
 -20
   0
```

```
   37
2)74
 -6
  14
 -14
   0
```

```
   8
4)32
 -32
   0
```

```
   38
3)114
 -9
  24
 -24
   0
```

```
   3
11)33
 -33
   0
```

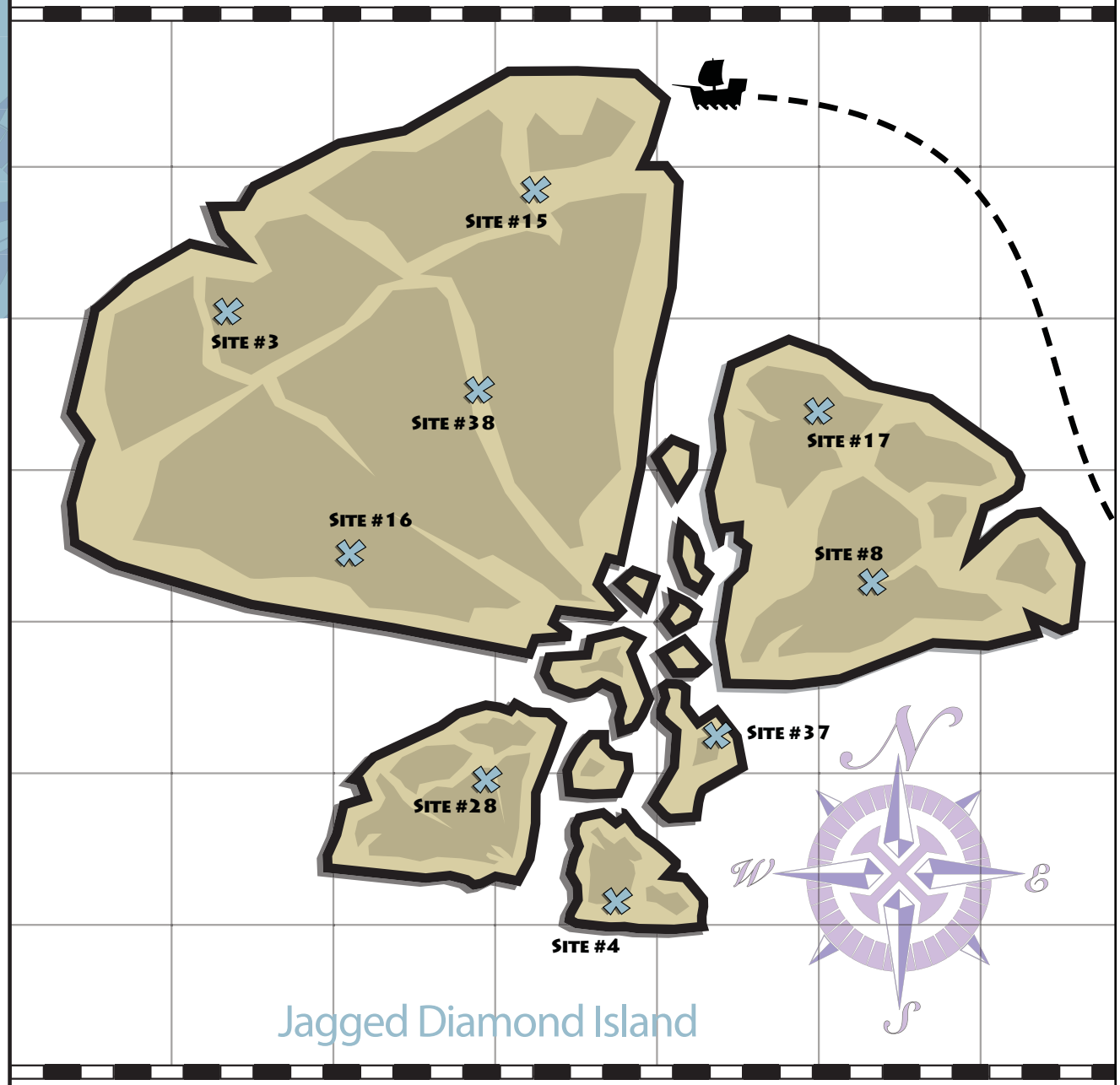

education.com Copyright © 2009-2010 by Education.com

More worksheets at www.education.com/worksheets

Answer Sheet

Divide & Dig #8

Treasure Hunt on
The Forbidden Island

You and your pirate crew have arrived on an island that is known to have buried treasure. Someone is trying to fool you by placing decoy sites on the treasure map. To find the real site, solve the division problems. Then, cross out the sites with the numbers that correspond to each answer. The last site left contains the hidden treasure!

```
     26
2)52
 -4
   12
  -12
    0
```

```
     7
2)14
 -14
   0
```

```
     53
2)106
  -10
    06
   -6
     0
```

```
     19
3)57
 -3
   27
  -27
    0
```

```
     6
6)36
 -36
   0
```

```
     51
2)102
 -10
   02
   -2
    0
```

```
     23
6)138
 -12
   18
  -18
    0
```

```
     15
7)105
 -7
   35
  -35
    0
```

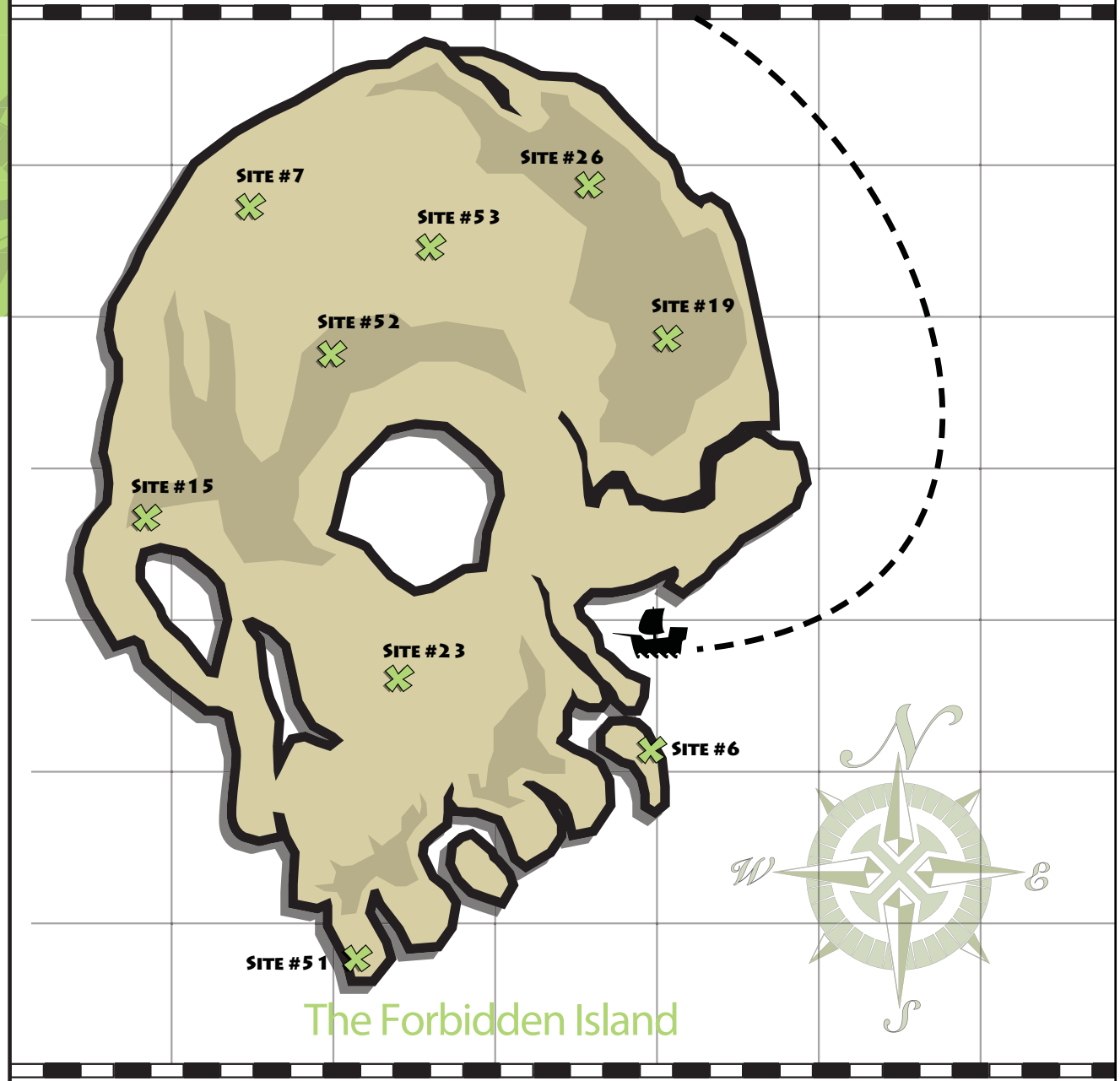

education.com Copyright © 2009-2010 by Education.com

Grade 5

More worksheets at www.education.com/worksheets

Answer Sheet

Divide & Dig #9

Treasure Hunt on Enchantment Island

You and your pirate crew have arrived on an island that is known to have buried treasure. Someone is trying to fool you by placing decoy sites on the treasure map. To find the real site, solve the division problems. Then, cross out the sites with the numbers that correspond to each answer. The last site left contains the hidden treasure!

$7\overline{)28}$ = 4
- 28
0

$2\overline{)54}$ = 27
- 4
14
- 14
0

$2\overline{)126}$ = 63
- 12
06
- 6
0

$5\overline{)120}$ = 24
- 10
20
- 20
0

$6\overline{)90}$ = 15
- 6
30
- 30
0

$2\overline{)78}$ = 39
- 6
18
- 18
0

$2\overline{)24}$ = 12
- 2
04
- 4
0

$5\overline{)80}$ = 16
- 5
30
- 30
0

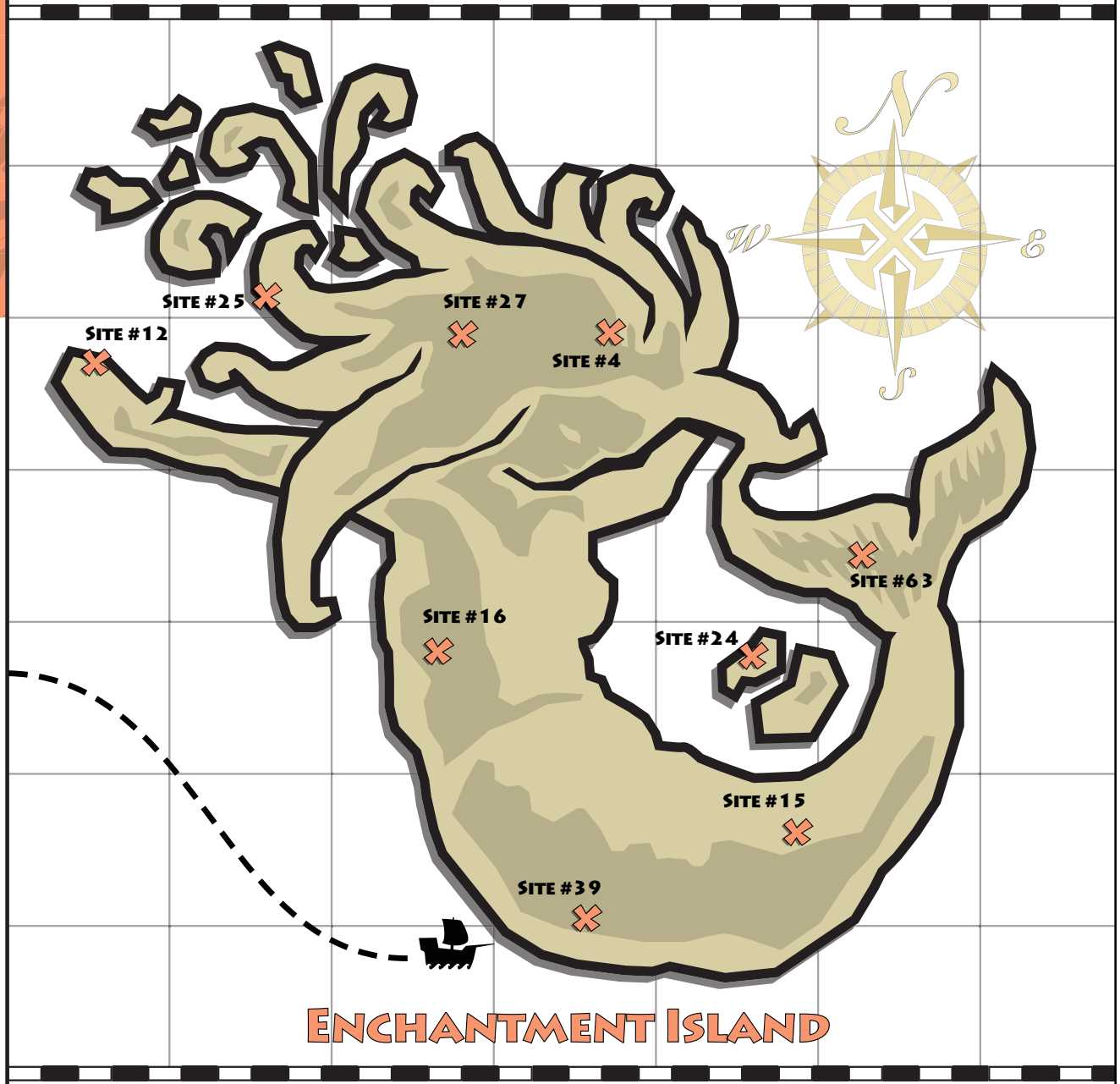

education.com Copyright © 2009-2010 by Education.com

More worksheets at www.education.com/worksheets

Answer Sheet

Zoey Chase is on the Case!

Division Detail: West Coast USA

5th Grade

ANSWER SHEET

Detective Zoey Chase is searching for Sebastian the Scoundrel throughout the Western United States after he escaped from jail in Santa Barbara, California. Help Zoey follow Sebastian by solving the following division problems and drawing a line to each city and area code where he stops in the order the problems are given.

1.

```
     619
5 ) 3095
   -30
    09
  -  5
     45
   - 45
      0
```

San Diego

2.

```
     510
3 ) 1530
   -15
    03
  -  3
     00
   -  0
      0
```

Oakland

3.

```
     503
12 ) 6036
    -60
     03
   -  0
     36
   - 36
      0
```

Salem

4.

```
     509
9 ) 4581
   -45
    08
  -  0
     81
   - 81
      0
```

Yakima

5.

```
     775
7 ) 5425
   -49
    52
  - 49
     35
   - 35
      0
```

Carson City

6.

```
     928
8 ) 7424
   -72
    22
  - 16
     64
   - 64
      0
```

Yuma

7.

```
     808
3 ) 2424
   -24
    02
  -  0
     24
   - 24
      0
```

Honolulu

8.

```
     208
11 ) 2288
    -22
     08
   -  0
     88
   - 88
      0
```

Idaho Falls

9.

```
     907
6 ) 5442
   -54
    04
  -  0
     42
   - 42
      0
```

Fairbanks

10.

```
     707
8 ) 5656
   -56
    05
  -  0
     56
   - 56
      0
```

Eureka

11.

```
     520
3 ) 1560
   -15
    06
  -  6
     00
   -  0
      0
```

Tucson

12.

```
     801
4 ) 3204
   -32
    00
  -  0
     04
   -  4
      0
```

Provo

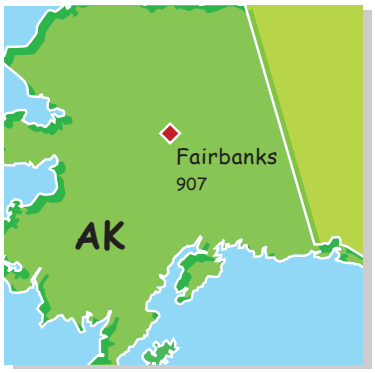

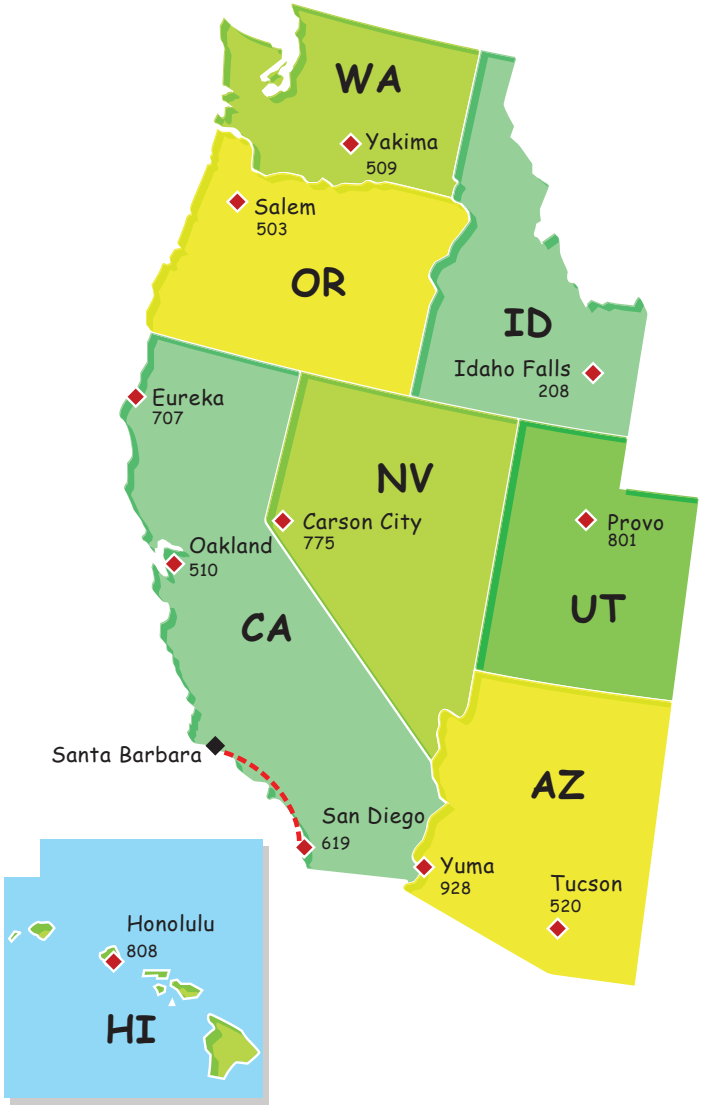

Copyright 2008-2009 Education.com

created by: education.com
www.education.com/worksheets

Answer Sheet

Zoey Chase is on the Case!

Division Detail: East Coast USA

5th Grade

ANSWER SHEET

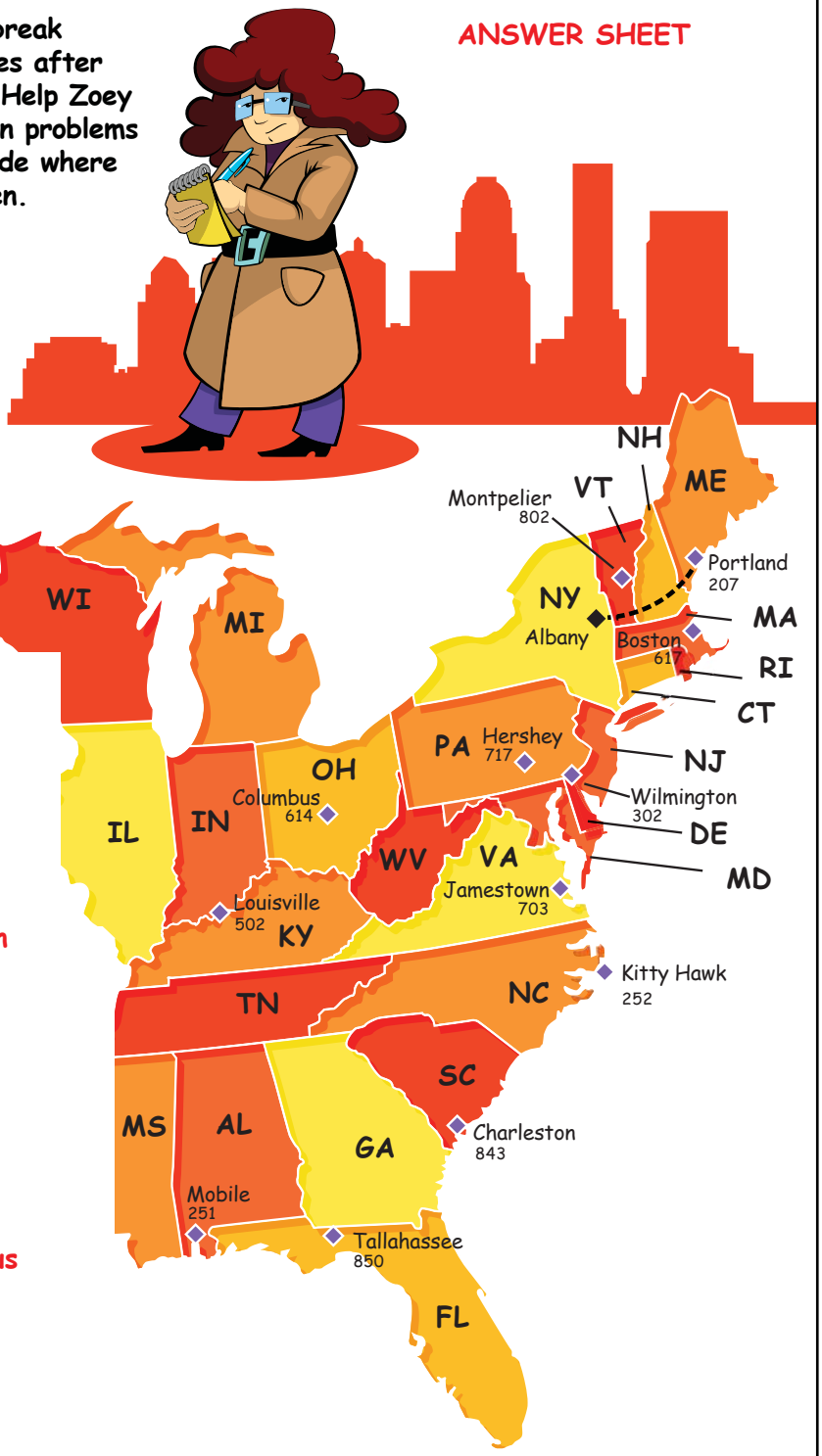

Detective Zoey Chase is searching for Jailbreak Jimmy throughout the Eastern United States after he escaped from jail in Albany, New York. Help Zoey follow Jimmy by solving the following division problems and drawing a line to each city and area code where he stops in the order the problems are given.

1. $1656 \div 8 = 207$

$1656 - 16$, $05 - 0$, $56 - 56$, 0

Portland

2. $7404 \div 12 = 617$

$7404 - 72$, $20 - 12$, $84 - 84$, 0

Boston

3. $1764 \div 7 = 252$

$1764 - 14$, $36 - 35$, $14 - 14$, 0

Kitty Hawk

4. $2550 \div 3 = 850$

$2550 - 24$, $15 - 15$, $00 - 0$, 0

Tallahassee

5. $3012 \div 6 = 502$

$3012 - 30$, $01 - 0$, $12 - 12$, 0

Louisville

6. $3515 \div 5 = 703$

$3515 - 35$, $01 - 0$, $15 - 15$, 0

Jamestown

7. $502 \div 2 = 251$

$502 - 4$, $10 - 10$, $02 - 2$, 0

Mobile

8. $2868 \div 4 = 717$

$2868 - 28$, $06 - 4$, $28 - 28$, 0

Hershey

9. $5526 \div 9 = 614$

$5526 - 54$, $12 - 9$, $36 - 36$, 0

Columbus

10. $4812 \div 6 = 802$

$4812 - 48$, $01 - 0$, $12 - 12$, 0

Montpelier

11. $3926 \div 13 = 302$

$3926 - 39$, $02 - 0$, $26 - 26$, 0

Wilmington

12. $1686 \div 2 = 843$

$1686 - 16$, $08 - 8$, $06 - 6$, 0

Charleston

Copyright 2008-2009 Education.com

created by: education.com
www.education.com/worksheets

Answer Sheet

Zoey Chase is on the Case!

Area Code Agent: Central USA

5th Grade

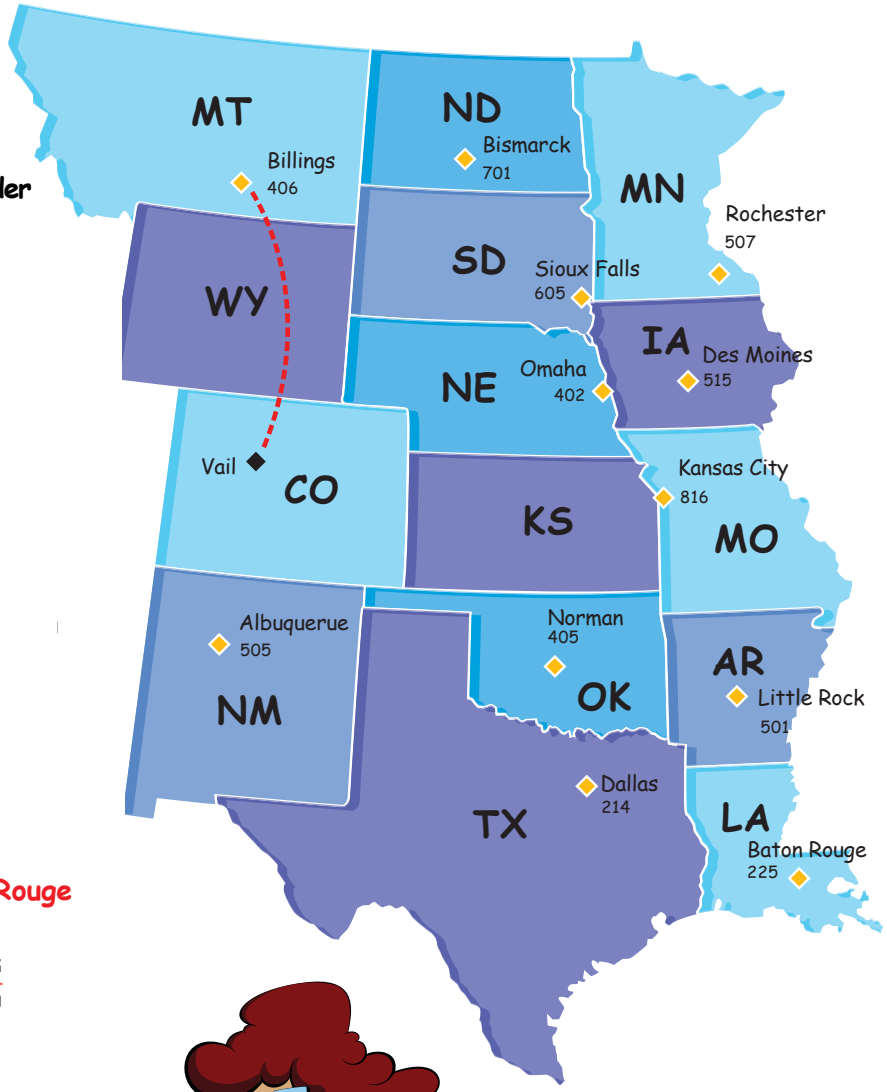

Detective Zoey Chase is searching for Olga the Outlaw throughout the Central United States after she escaped from jail in Vail, Colorado. Help Zoey follow Olga by solving the following division problems and drawing a line to each city and area code where she stops in the order the problems are given.

$406 \div 6 = 406$
$2436 - 24 = 03$, $03 - 0 = 03$, $36 - 36 = 0$

Billings

$507 \div 4 = 507$
$2028 - 20 = 02$, $02 - 0 = 02$, $28 - 28 = 0$

Rochester

$402 \div 9 = 402$
$3618 - 36 = 01$, $01 - 0 = 01$, $18 - 18 = 0$

Omaha

4. $515 \div 5 = 515$
$2575 - 25 = 07$, $07 - 5 = 25$, $25 - 25 = 0$

Des Moines

5. $214 \div 3 = 214$
$642 - 6 = 04$, $04 - 3 = 12$, $12 - 12 = 0$

Dallas

6. $225 \div 8 = 225$
$1800 - 16 = 20$, $20 - 16 = 40$, $40 - 40 = 0$

Baton Rouge

7. $505 \div 6 = 505$
$3030 - 30 = 03$, $03 - 0 = 30$, $30 - 30 = 0$

Albuquerue

8. $405 \div 11 = 405$
$4455 - 44 = 05$, $05 - 0 = 55$, $55 - 55 = 0$

Norman

9. $605 \div 2 = 605$
$1210 - 12 = 01$, $01 - 0 = 10$, $10 - 10 = 0$

Sioux Falls

10. $701 \div 9 = 701$
$6309 - 63 = 00$, $00 - 0 = 09$, $09 - 9 = 0$

Bismarck

11. $501 \div 7 = 501$
$3507 - 35 = 00$, $00 - 0 = 07$, $07 - 7 = 0$

Little Rock

12. $816 \div 4 = 816$
$3264 - 32 = 06$, $06 - 4 = 24$, $24 - 24 = 0$

Kansas City

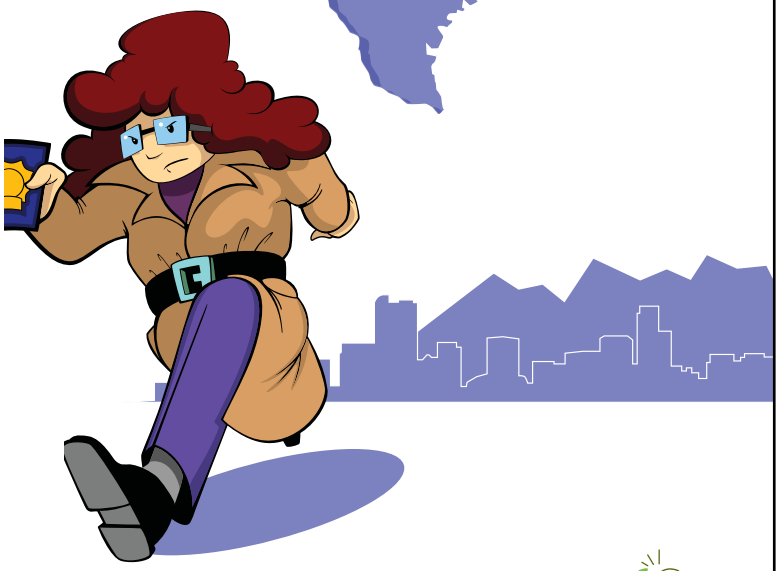

Copyright 2008-2009 Education.com

created by: education.com
www.education.com/worksheets

Answer Sheet

Solve the Riddle!

Dividing Decimals

Solve the division problems below to find what number goes with each word. Then enter each word in the space below to find out the riddle!

1. 4.3 ÷ 2.3 = **HAS**
2. 9.81 ÷ 4.1 = **YOU**
3. 1.56 ÷ 7.6 = **THAT**
4. 29.2 ÷ 5.9 = **A**
5. 71.5 ÷ 62.1 = **CATCH**
6. 49.3 ÷ 28.4 = **HOW**
7. 3.62 ÷ 8.8 = **BUT**
8. 73.8 ÷ 0.4 = **HAIR**
9. 0.75 ÷ 0.50 = **WHAT**
10. 3.46 ÷ 88.60 = **WOULD**
11. 68.2 ÷ 45.0 = **THE**
12. 793.1 ÷ 000.3 = **THROW**
13. 882.1 ÷ 50.12 = **PAPER**
14. 41.8 ÷ 41.4 = **NOT**
15. 99.9 ÷ 100.1 = **AND**
16. 2.20 ÷ 50 = **NEVER**
17. 0.58 ÷ 4.64 = **CAN**
18. 48 ÷ .02 = **COLD**

WHAT	CAN	YOU	CATCH	BUT	NOT	THROW?
1.5	.125	2.39268	1.151368	0.41136	1.0096618	2,643.6

A	COLD
4.9491525	2,400

education.com

Copyright © 2011-2012 by Education.com

More worksheets at www.education.com/worksheets