DIVIDE
and Conquer

3rd Grade

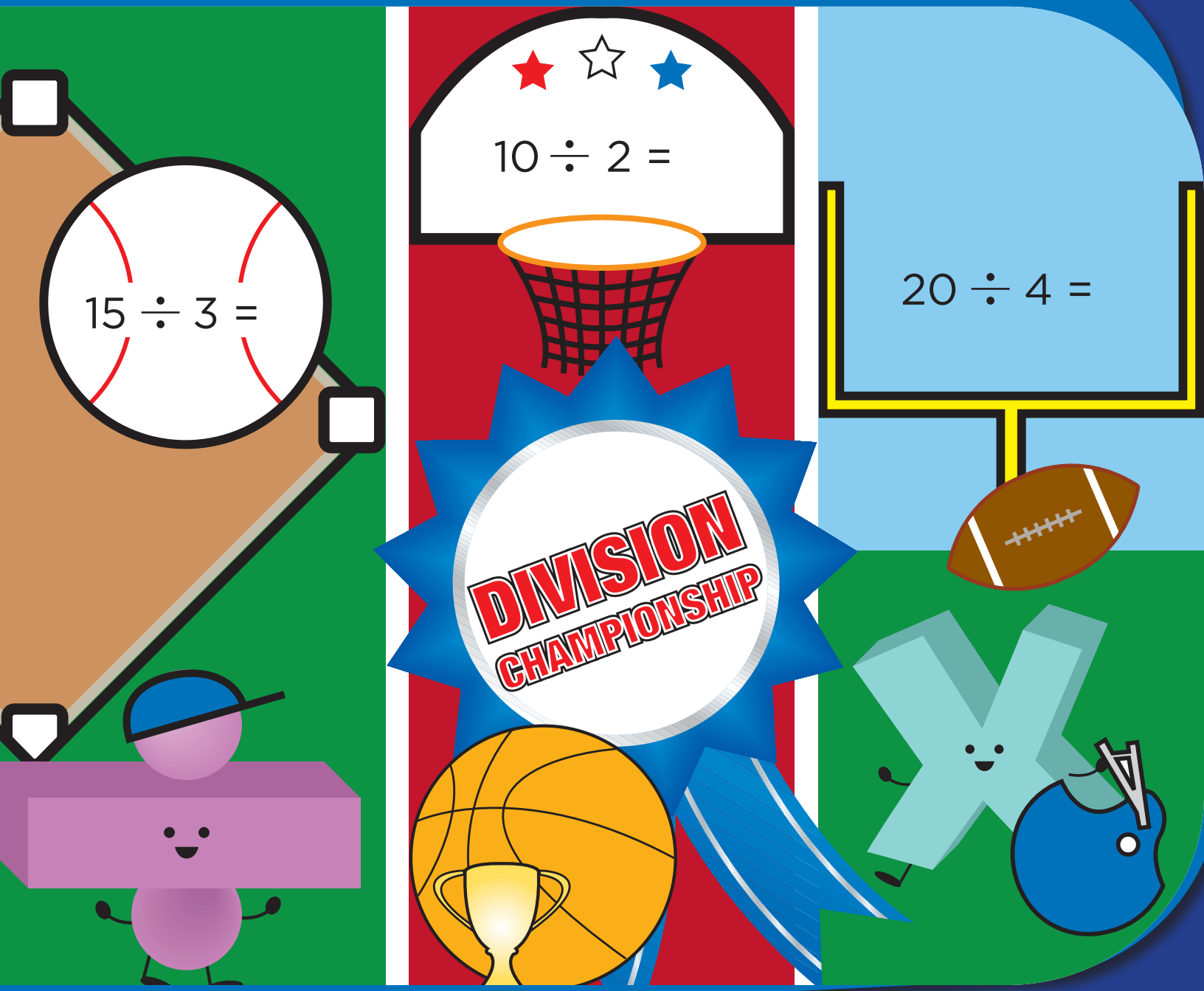

education.com

Table of Contents

Divide and Conquer

Finding the Quotient! *
Baseball Division #1 *
Baseball Division #2 *
Baseball Division #3 *
Baseball Division #4 *
Baseball Division #5 *
Basketball Division #1 *
Basketball Division #2 *
Basketball Division #3 *
Basketball Division #4 *
Basketball Division #5 *
Football Division #1 *
Football Division #2 *
Football Division #3 *
Football Division #4 *
Football Division #5 *
Donut Division *
Snail Division *
Mushroom Math *
Picnicking Signs *
Beach Math *
Let's Be Fair *
Divide 'Em Up *
Math-Go-Round #1
Math-Go-Round #2
Math-Go-Round #3
Math-Go-Round #4

Certificate of Completion
Answer Sheets

** Has an Answer Sheet*

Want more workbooks? Join Education.com Plus to save time and money.
http://www.education.com/education-plus/

Copyright © 2012 Education.com. All Rights Reserved

Finding the Quotient!

Divide to find the **quotient**.

Division is the process of finding how many times one number will fit into another number. Division is the opposite, or inverse, operation of multiplication.

$$12 \div 2 = 6$$

dividend divisor quotient

$$\begin{array}{r} 6 \\ 2\overline{)12} \end{array}$$

quotient, dividend, divisor

The number you are dividing is the dividend.
The number you are dividing by is the divisor.
The answer to a division problem is the quotient.

$16 \div 2 =$ 8 $\quad 2\overline{)16}$ (8)

HINT:
Use your multiplication facts to help you find the answer.
$2 \times$? $= 16$
The answer is 8.

$12 \div 4 =$ ____ $\quad 4\overline{)12}$

$15 \div 3 =$ ____ $\quad 3\overline{)15}$

$9 \div 3 =$ ____ $\quad 3\overline{)9}$

$10 \div 5 =$ ____ $\quad 5\overline{)10}$

Copyright 2008-2009 Education.com

Created by : education.com
www.education.com/worksheets

BASEBALL DIVISION #1

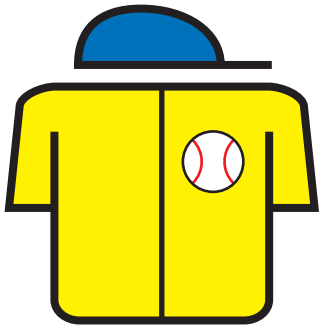

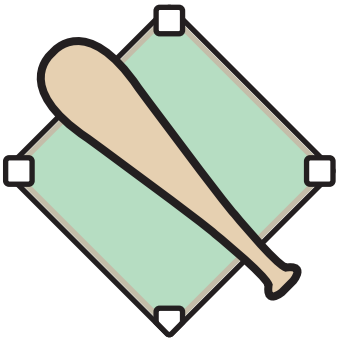

Batter up! Step up to the plate and swing for the fences. Solve the following division problems and you'll be an All-Star!

40 ÷ 8 = ___	21 ÷ 7 = ___	18 ÷ 3 = ___	27 ÷ 3 = ___
8 ÷ 4 = ___	44 ÷ 11 = ___	72 ÷ 9 = ___	12 ÷ 6 = ___
10 ÷ 2 = ___	9 ÷ 3 = ___	28 ÷ 7 = ___	8 ÷ 2 = ___

BASEBALL DIVISION #2

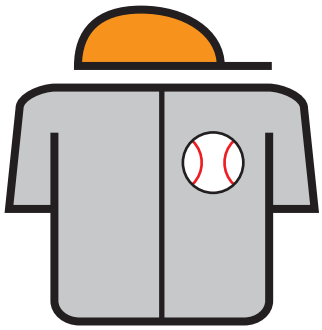

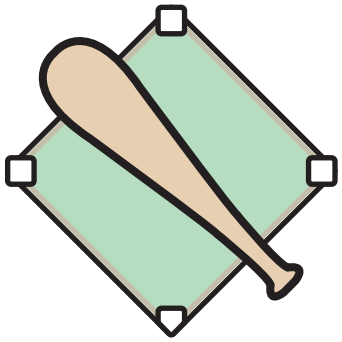

Batter up! Step up to the plate and swing for the fences. Solve the following division problems and you'll be an All-Star!

10 ÷ 1 = ___

25 ÷ 5 = ___

48 ÷ 8 = ___

21 ÷ 3 = ___

6 ÷ 3 = ___

36 ÷ 3 = ___

9 ÷ 1 = ___

30 ÷ 5 = ___

12 ÷ 3 = ___

20 ÷ 2 = ___

36 ÷ 9 = ___

9 ÷ 3 = ___

BASEBALL DIVISION #3

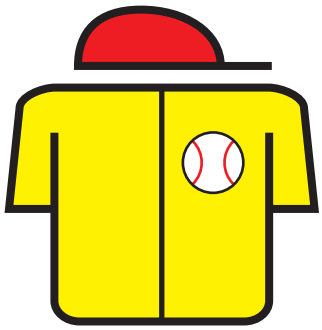

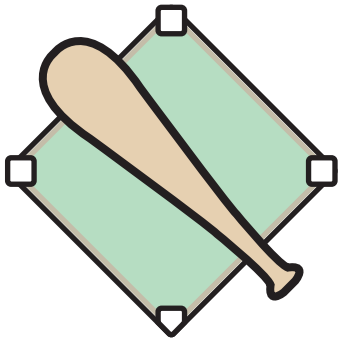

Batter up! Step up to the plate and swing for the fences. Solve the following division problems and you'll be an All-Star!

42 ÷ 7 = ___

20 ÷ 4 = ___

18 ÷ 6 = ___

16 ÷ 4 = ___

36 ÷ 6 = ___

24 ÷ 2 = ___

6 ÷ 2 = ___

10 ÷ 5 = ___

24 ÷ 8 = ___

8 ÷ 4 = ___

45 ÷ 9 = ___

7 ÷ 1 = ___

BASEBALL DIVISION #4

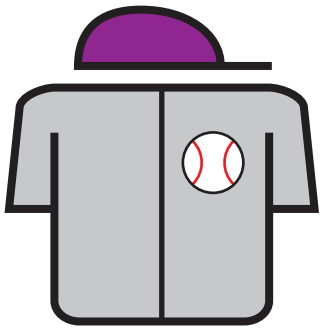

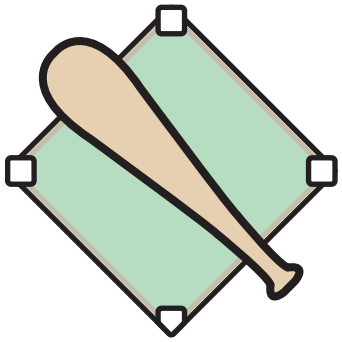

Batter up! Step up to the plate and swing for the fences. Solve the following division problems and you'll be an All-Star!

10 ÷ 1 = ___

14 ÷ 7 = ___

18 ÷ 9 = ___

20 ÷ 5 = ___

56 ÷ 8 = ___

16 ÷ 4 = ___

28 ÷ 7 = ___

9 ÷ 9 = ___

12 ÷ 4 = ___

4 ÷ 2 = ___

10 ÷ 5 = ___

30 ÷ 5 = ___

BASEBALL DIVISION #5

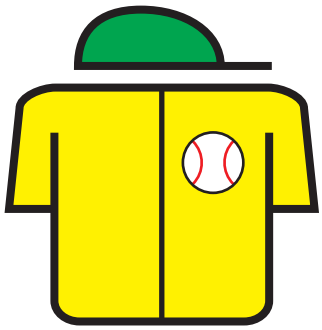

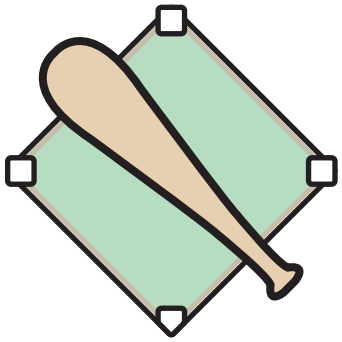

Batter up! Step up to the plate and swing for the fences. Solve the following division problems and you'll be an All-Star!

18 ÷ 9 = ___

30 ÷ 3 = ___

16 ÷ 8 = ___

14 ÷ 2 = ___

49 ÷ 7 = ___

15 ÷ 3 = ___

6 ÷ 2 = ___

12 ÷ 3 = ___

6 ÷ 1 = ___

54 ÷ 6 = ___

12 ÷ 6 = ___

28 ÷ 4 = ___

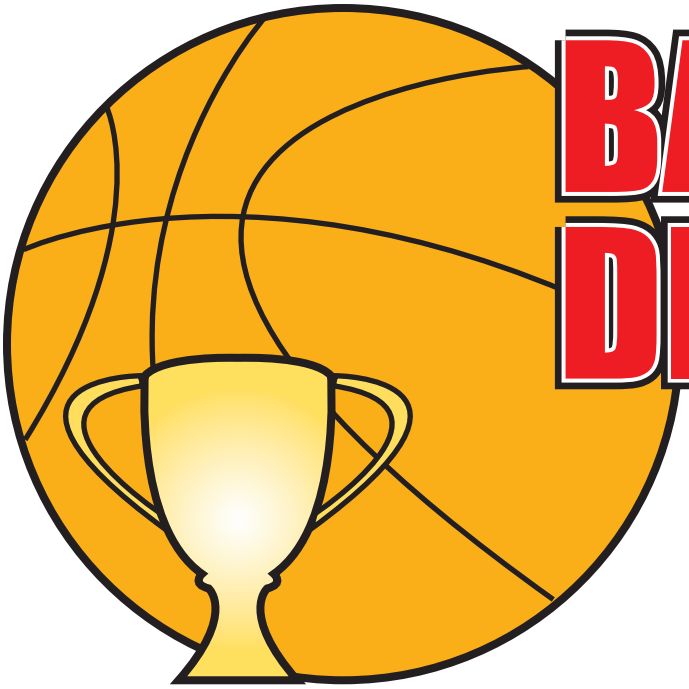

BASKETBALL DIVISION #1

Ready to take the court and run a fast break to learning? Solve the following division problems and you'll be an All-Star!

8 ÷ 8 = ___

20 ÷ 2 = ___

48 ÷ 6 = ___

12 ÷ 6 = ___

15 ÷ 3 = ___

21 ÷ 7 = ___

18 ÷ 3 = ___

14 ÷ 2 = ___

10 ÷ 2 = ___

6 ÷ 1 = ___

20 ÷ 4 = ___

40 ÷ 5 = ___

Copyright 2011-2012 Education.com

Created by : education.com
www.education.com/worksheets

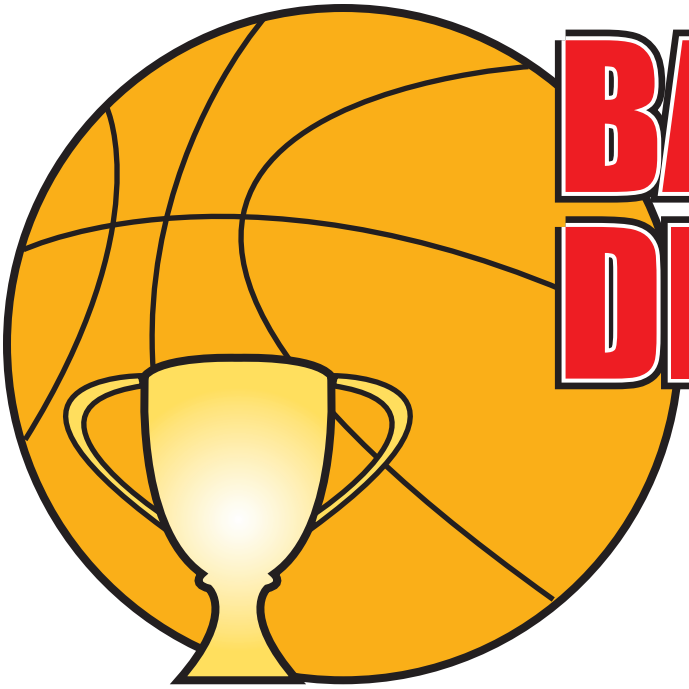

BASKETBALL DIVISION #2

Ready to take the court and run a fast break to learning? Solve the following division problems and you'll be an All-Star!

6 ÷ 3 = ___

10 ÷ 1 = ___

35 ÷ 7 = ___

12 ÷ 6 = ___

27 ÷ 3 = ___

25 ÷ 5 = ___

14 ÷ 7 = ___

21 ÷ 3 = ___

12 ÷ 3 = ___

3 ÷ 1 = ___

48 ÷ 8 = ___

9 ÷ 3 = ___

Copyright 2011-2012 Education.com

Created by : education.com
www.education.com/worksheets

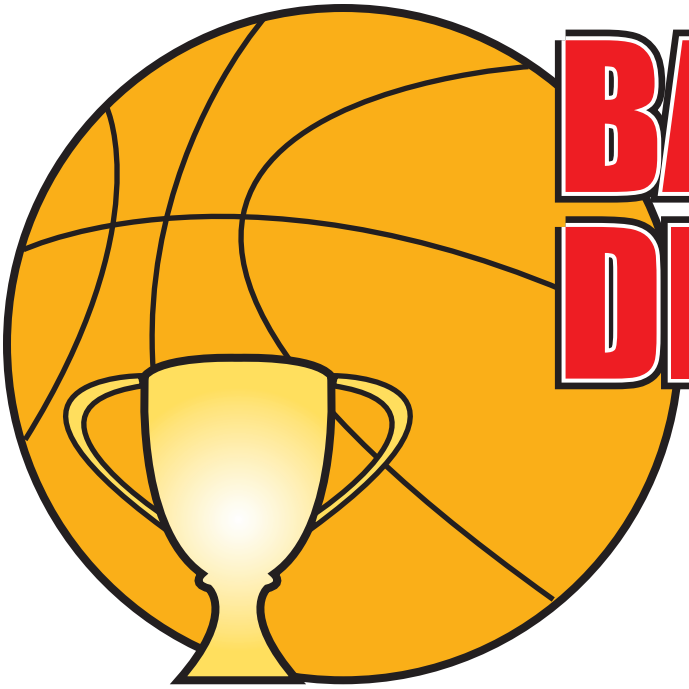

BASKETBALL DIVISION #3

Ready to take the court and run a fast break to learning? Solve the following division problems and you'll be an All-Star!

9 ÷ 3 = ___

16 ÷ 8 = ___

36 ÷ 6 = ___

10 ÷ 2 = ___

36 ÷ 9 = ___

20 ÷ 4 = ___

18 ÷ 6 = ___

42 ÷ 7 = ___

24 ÷ 8 = ___

8 ÷ 4 = ___

40 ÷ 4 = ___

7 ÷ 1 = ___

Copyright 2011-2012 Education.com

Created by : education.com
www.education.com/worksheets

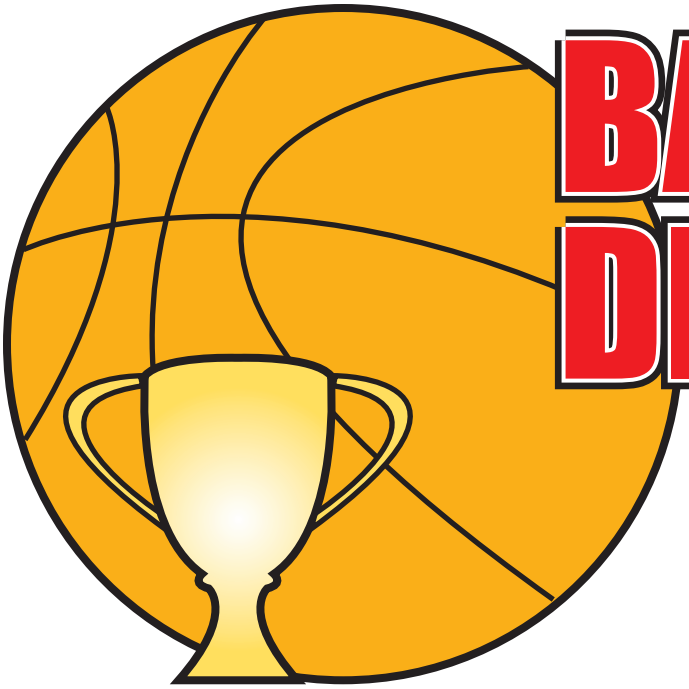

BASKETBALL DIVISION #4

Ready to take the court and run a fast break to learning? Solve the following division problems and you'll be an All-Star!

6 ÷ 3 = ___

16 ÷ 4 = ___

30 ÷ 3 = ___

12 ÷ 6 = ___

22 ÷ 2 = ___

14 ÷ 7 = ___

49 ÷ 7 = ___

35 ÷ 7 = ___

12 ÷ 4 = ___

4 ÷ 2 = ___

10 ÷ 5 = ___

8 ÷ 2 = ___

Copyright 2011-2012 Education.com

Created by : education.com
www.education.com/worksheets

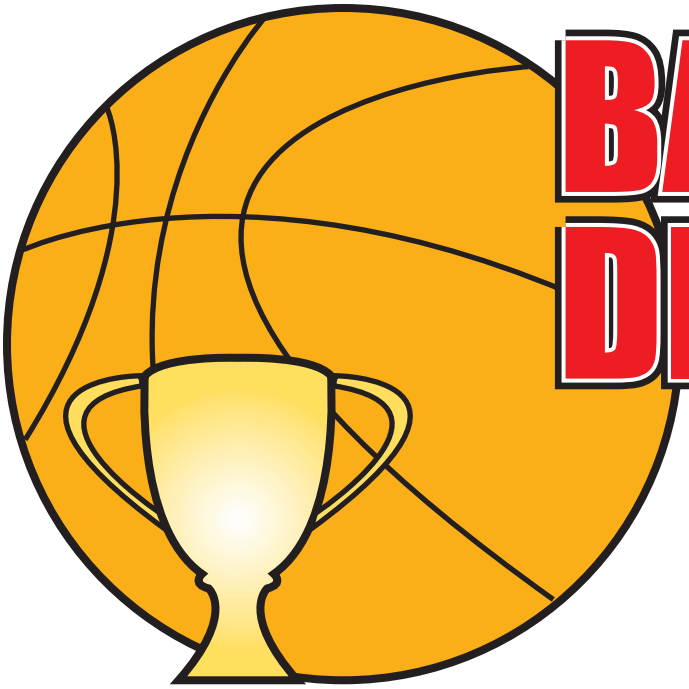

BASKETBALL DIVISION #5

Ready to take the court and run a fast break to learning? Solve the following division problems and you'll be an All-Star!

10 ÷ 1 = ___

15 ÷ 3 = ___

6 ÷ 2 = ___

32 ÷ 8 = ___

18 ÷ 9 = ___

24 ÷ 4 = ___

16 ÷ 8 = ___

14 ÷ 2 = ___

33 ÷ 3 = ___

8 ÷ 2 = ___

12 ÷ 6 = ___

45 ÷ 5 = ___

Copyright 2011-2012 Education.com

Created by : education.com
www.education.com/worksheets

FOOTBALL DIVISION #1

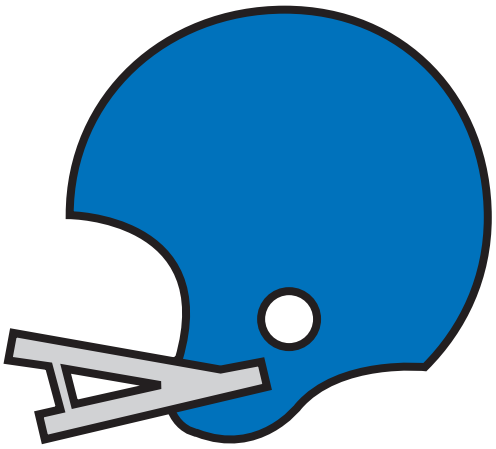

Kick off! Time to take the field and score a touchdown for the home team. Solve the following division problems and you'll be an All-Pro!

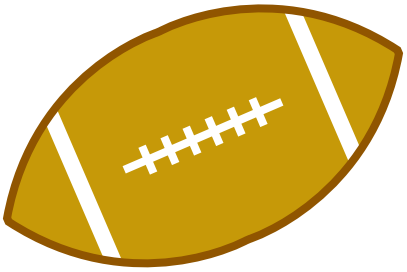

10 ÷ 2 = ___

9 ÷ 3 = ___

20 ÷ 4 = ___

8 ÷ 2 = ___

15 ÷ 3 = ___

21 ÷ 7 = ___

18 ÷ 3 = ___

14 ÷ 2 = ___

8 ÷ 4 = ___

16 ÷ 4 = ___

6 ÷ 2 = ___

12 ÷ 6 = ___

FOOTBALL DIVISION #2

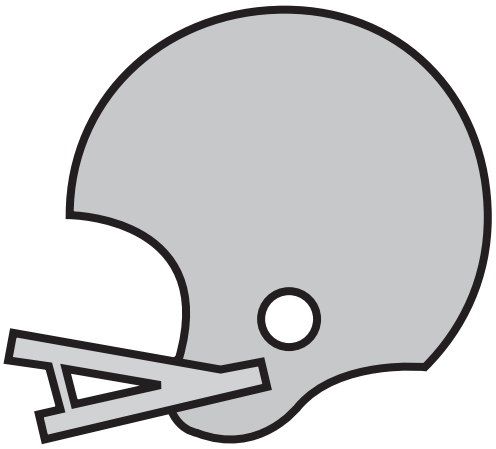

Kick off! Time to take the field and score a touchdown for the home team. Solve the following division problems and you'll be an All-Pro!

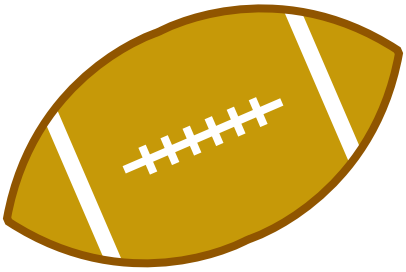

12 ÷ 3 = ___	5 ÷ 1 = ___	15 ÷ 5 = ___	9 ÷ 3 = ___
16 ÷ 4 = ___	25 ÷ 5 = ___	14 ÷ 7 = ___	21 ÷ 3 = ___
6 ÷ 3 = ___	10 ÷ 2 = ___	8 ÷ 2 = ___	12 ÷ 6 = ___

Copyright 2011-2012 Education.com

Created by : education.com
www.education.com/worksheets

FOOTBALL DIVISION #3

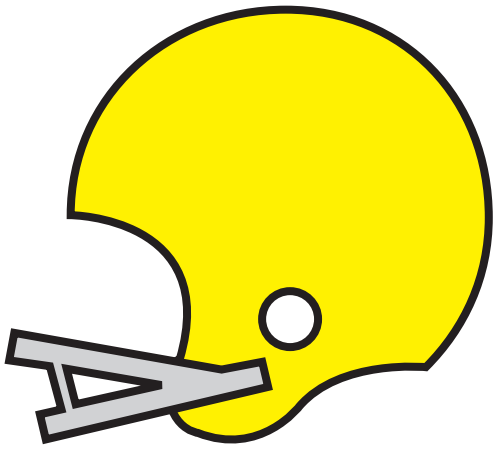

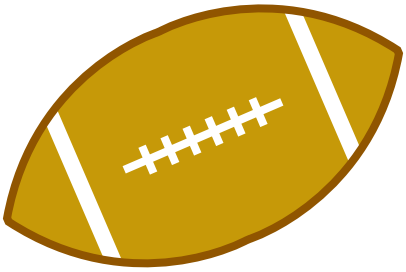

Kick off! Time to take the field and score a touchdown for the home team. Solve the following division problems and you'll be an All-Pro!

24 ÷ 8 = ___

8 ÷ 4 = ___

12 ÷ 4 = ___

7 ÷ 1 = ___

15 ÷ 3 = ___

20 ÷ 4 = ___

18 ÷ 6 = ___

16 ÷ 4 = ___

9 ÷ 3 = ___

16 ÷ 8 = ___

6 ÷ 2 = ___

10 ÷ 5 = ___

Copyright 2011-2012 Education.com

Created by : education.com
www.education.com/worksheets

FOOTBALL DIVISION #4

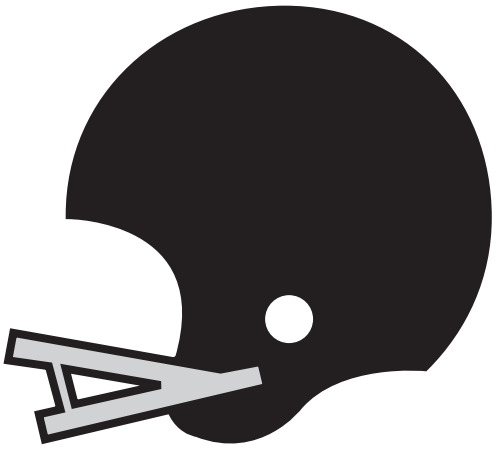

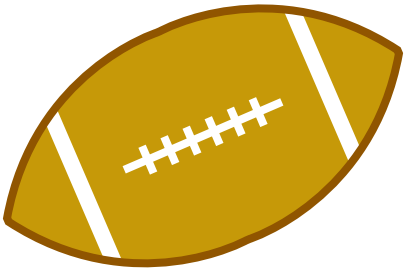

Kick off! Time to take the field and score a touchdown for the home team. Solve the following division problems and you'll be an All-Pro!

12 ÷ 4 = ___

4 ÷ 2 = ___

10 ÷ 5 = ___

8 ÷ 2 = ___

22 ÷ 2 = ___

14 ÷ 7 = ___

18 ÷ 9 = ___

20 ÷ 5 = ___

6 ÷ 3 = ___

16 ÷ 4 = ___

4 ÷ 1 = ___

12 ÷ 6 = ___

FOOTBALL DIVISION #5

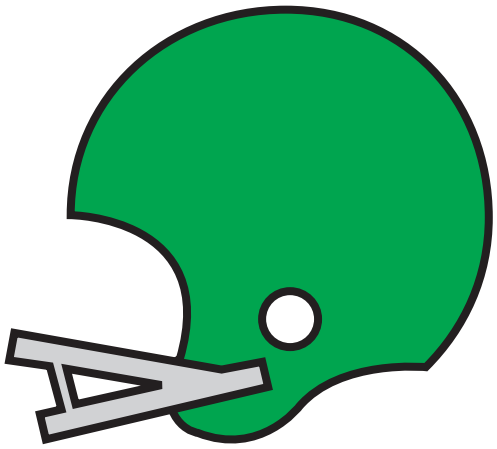

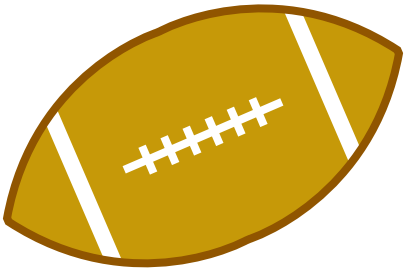

Kick off! Time to take the field and score a touchdown for the home team. Solve the following division problems and you'll be an All-Pro!

10 ÷ 5 = ___	8 ÷ 2 = ___	12 ÷ 6 = ___	4 ÷ 2 = ___
18 ÷ 9 = ___	24 ÷ 4 = ___	16 ÷ 8 = ___	14 ÷ 2 = ___
9 ÷ 3 = ___	15 ÷ 3 = ___	6 ÷ 2 = ___	12 ÷ 3 = ___

Copyright 2011-2012 Education.com

Created by : education.com
www.education.com/worksheets

Donut Division!

Find the **quotient**.

$4\overline{)16}$	$2\overline{)18}$	$9\overline{)27}$	$6\overline{)54}$
$8\overline{)8}$	$3\overline{)21}$	$4\overline{)20}$	$8\overline{)64}$
$2\overline{)10}$	$3\overline{)12}$	$6\overline{)48}$	$7\overline{)28}$
$7\overline{)49}$	$8\overline{)56}$	$6\overline{)24}$	$5\overline{)25}$
$3\overline{)18}$	$9\overline{)63}$	$7\overline{)70}$	$11\overline{)66}$

Copyright 2008-2009 Education.com

Created by : education.com
www.education.com/worksheets

Snail Division

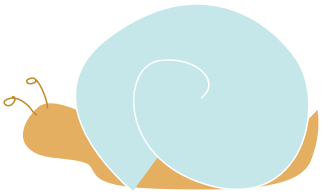

Find the **quotient**.

$3\overline{)9}$	$5\overline{)15}$	$4\overline{)4}$	$2\overline{)14}$
$5\overline{)40}$	$2\overline{)22}$	$3\overline{)18}$	$9\overline{)36}$
$3\overline{)24}$	$7\overline{)21}$	$2\overline{)8}$	$8\overline{)32}$
$4\overline{)16}$	$6\overline{)36}$	$3\overline{)30}$	$4\overline{)12}$
$2\overline{)10}$	$3\overline{)27}$	$1\overline{)5}$	$6\overline{)24}$

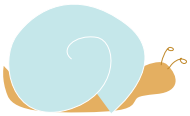

Copyright 2008-2009 Education.com

Created by : education.com
www.education.com/worksheets

Mushroom Math

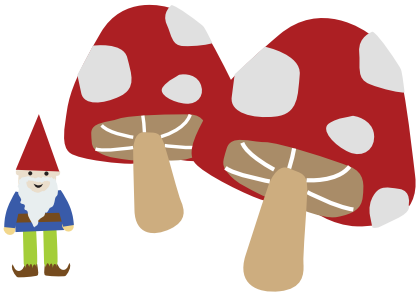

Multiply or divide.

$2\overline{)14}$	5×4	$7\overline{)42}$	6×8
$8\overline{)72}$	9×4	7×3	$3\overline{)15}$
$7\overline{)21}$	2×8	$6\overline{)24}$	6×6
7×5	$8\overline{)64}$	10×2	$3\overline{)18}$
62×4	$11\overline{)44}$	$10\overline{)50}$	33×5

Copyright 2008-2009 Education.com

Created by : education.com
www.education.com/worksheets

Picnicking Signs

The multiplication and division signs are having a picnic. While they're gone, it's up to you to fill in the missing **multiplication** or **division sign** in each equation.

8 ☐ 2 = 16	7 ☐ 9 = 63	40 ☐ 8 = 5
3 ☐ 7 = 21	64 ☐ 8 = 8	56 ☐ 7 = 8
24 ☐ 4 = 6	36 ☐ 4 = 9	30 ☐ 5 = 6
4 ☐ 4 = 16	4 ☐ 5 = 20	6 ☐ 3 = 18
54 ☐ 6 = 9	21 ☐ 7 = 3	5 ☐ 6 = 30
12 ☐ 3 = 4	2 ☐ 9 = 18	49 ☐ 7 = 7
9 ☐ 3 = 27	8 ☐ 4 = 32	2 ☐ 6 = 12

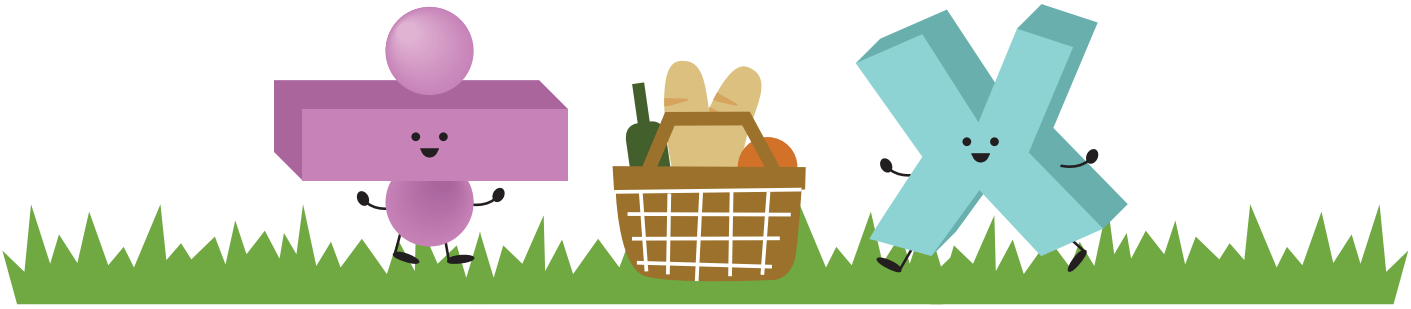

Copyright 2008-2009 Education.com

Created by : education.com
www.education.com/worksheets

Beach Math

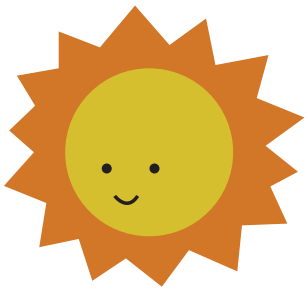

Multiply or divide.

8×3	$4\overline{)24}$	6×7	$9\overline{)45}$
$3\overline{)27}$	9×6	3×4	$5\overline{)25}$
$9\overline{)81}$	$3\overline{)12}$	$7\overline{)28}$	7×8
2×7	5×5	8×8	$8\overline{)32}$
	45×4	66×2	$7\overline{)49}$

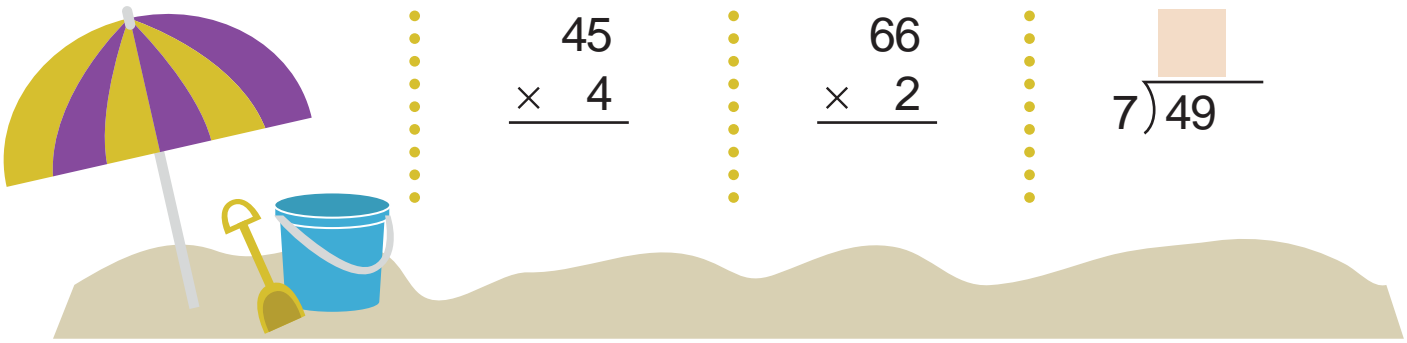

Copyright 2008-2009 Education.com

Created by : education.com
www.education.com/worksheets

Let's Be Fair

Read each word problem and find the **quotient**.

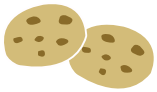

James has 15 cookies.
He wants to divide them and give an equal number to his 3 friends.
How many cookies should he give each friend?

15 ÷ 3 = 5

_____ cookies

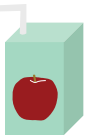

Kenny has 14 juice boxes.
He wants to divide them and give an equal number to his 7 friends.
How many juice boxes should he give each friend?

_____ ÷ _____ = _____

_____ juice boxes

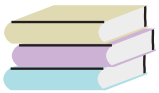

Samantha has 28 books.
She wants to divide them and make 4 equal stacks to lend to her friends. How many books should she put in each stack?

_____ ÷ _____ = _____

_____ books

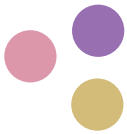

Chris has 8 bouncy balls.
He wants to divide them and give an equal number to his 8 friends.
How many bouncy balls should he give each friend?

_____ ÷ _____ = _____

_____ bouncy balls

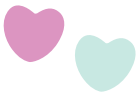

Mary is throwing a party.
She has 20 soap hearts and wants to divide them equally into 5 party favor bags. How many soap hearts should she put in each bag?

_____ ÷ _____ = _____

_____ soap hearts

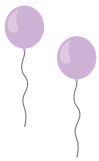

Ada is bringing balloons to the class party. She has 30 balloons and wants to divide them equally among the 10 students in her class. How many balloons should each student get?

_____ ÷ _____ = _____

_____ balloons

Copyright 2008-2009 Education.com

Created by : education.com
www.education.com/worksheets

Divide 'Em Up

Solve each **division word problem**. Show your work!

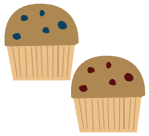

Ms. Bran brought 4 evenly divided boxes of muffins to class. There are 36 muffins altogether. How many muffins are in each box?

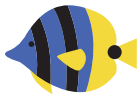

Pookie's Pet Store has 24 tropical fish. They keep 3 fish in each tank. How many fish tanks are there?

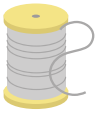

Sally divided her 48 spools of thread evenly into 6 boxes. How many spools of thread did she put in each box?

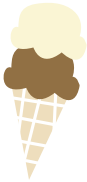

Ivan scooped 16 scoops of ice cream evenly onto 8 cones. How many scoops of ice cream are on each cone?

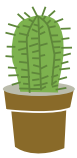

Chris has 28 cactus plants. He keeps his cactus plants in even rows of 7. How many cactus plants are in each row?

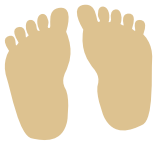

There are 50 toes in the swimming pool. Each person has 10 toes. How many people are in the pool?

Copyright 2008-2009 Education.com

Created by : education.com
www.education.com/worksheets

Math-Go-Round

Division | Difficulty: ★☆☆☆

Find a friend and practice your division skills. Find two coins or game pieces and place them on the square labeled **START**. Choose one of the problems to solve and move your game piece clockwise around the board to that problem's answer.

Keep track of the number of corners you go around on each move. For each one, give yourself a point. The player with the most points at the end is the winner.

Keep score with the table below.

	Player 1	Player 2
Round 1		
Round 2		
Round 3		
Round 4		
Round 5		
Round 6		
Round 7		
Round 8		
Total	____	____

START +1 Point	33	23	13	11	+1 Point
24	$2\overline{)46}$	$3\overline{)93}$	$5\overline{)55}$	$2\overline{)28}$	14
31	$4\overline{)48}$	$3\overline{)63}$	$5\overline{)50}$	$3\overline{)39}$	12
41	$2\overline{)48}$	$4\overline{)88}$	$3\overline{)99}$	$2\overline{)82}$	22
20	$3\overline{)96}$	$4\overline{)80}$	$2\overline{)84}$	$2\overline{)68}$	34
+1 Point	21	42	10	32	+1 Point

Copyright 2010-2011 Education.com

Math-Go-Round

Division | Difficulty: ★★☆☆

Find a friend and practice your division skills. Find two coins or game pieces and place them on the square labeled **START**. Choose one of the problems to solve and move your game piece clockwise around the board to that problem's answer.

Keep track of the number of corners you go around on each move. For each one, give yourself a point. The player with the most points at the end is the winner.

Keep score with the table below.

	Player 1	Player 2
Round 1		
Round 2		
Round 3		
Round 4		
Round 5		
Round 6		
Round 7		
Round 8		
Total	____	____

START +1 Point	13	16	14	9	+1 Point
37	$4\overline{)96}$	$5\overline{)65}$	$3\overline{)45}$	$4\overline{)68}$	18
24	$6\overline{)48}$	$5\overline{)70}$	$2\overline{)74}$	$2\overline{)56}$	19
8	$8\overline{)80}$	$4\overline{)72}$	$7\overline{)84}$	$6\overline{)96}$	15
12	$9\overline{)81}$	$2\overline{)58}$	$5\overline{)95}$	$3\overline{)78}$	10
+1 Point	29	17	26	28	+1 Point

Copyright 2010-2011 Education.com

Math-Go-Round

Division | Difficulty: ★★★☆

Find a friend and practice your division skills. Find two coins or game pieces and place them on the square labeled **START**. Choose one of the problems to solve and move your game piece clockwise around the board to that problem's answer.

Keep track of the number of corners you go around on each move. For each one, give yourself a point. The player with the most points at the end is the winner.

Keep score with the table below.

	Player 1	Player 2
Round 1		
Round 2		
Round 3		
Round 4		
Round 5		
Round 6		
Round 7		
Round 8		
Total	____	____

START +1 Point

	37	62	61	73
19	$5\overline{)180}$	$6\overline{)270}$	$9\overline{)171}$	$2\overline{)164}$
36	$3\overline{)186}$	$7\overline{)511}$	$8\overline{)144}$	$7\overline{)245}$
38	$9\overline{)432}$	$6\overline{)222}$	$8\overline{)216}$	$9\overline{)522}$
45	$3\overline{)114}$	$4\overline{)284}$	$7\overline{)364}$	$6\overline{)366}$
	27	52	35	48

+1 Point

+1 Point

+1 Point

Copyright 2010-2011 Education.com

Math-Go-Round

Division | Difficulty: ★★★★

Find a friend and practice your division skills. Find two coins or game pieces and place them on the square labeled **START**. Choose one of the problems to solve and move your game piece clockwise around the board to that problem's answer.

Keep track of the number of corners you go around on each move. For each one, give yourself a point. The player with the most points at the end is the winner.

Keep score with the table below.

	Player 1	Player 2
Round 1		
Round 2		
Round 3		
Round 4		
Round 5		
Round 6		
Round 7		
Round 8		
Total	____	____

START

+1 Point

26 R23

35 R3

35 R17

12 R12

+1 Point

53 R11

14)621

21)527

27)962

19)308

16 R14

80 R7

12)967

11)152

34)455

16)270

44 R5

16 R4

25)673

26)324

14)458

15)806

24 R1

32 R10

13)638

32)863

23)553

11)388

13 R9

+1 Point

25 R2

26 R31

48 R1

13 R13

+1 Point

Copyright 2010-2011 Education.com

Great job!

_____

is an Education.com math superstar

education.com

Answer Sheets

Divide and Conquer

Finding the Quotient!
Baseball Division #1
Baseball Division #2
Baseball Division #3
Baseball Division #4
Baseball Division #5
Basketball Division #1
Basketball Division #2
Basketball Division #3
Basketball Division #4
Basketball Division #5
Football Division #1
Football Division #2
Football Division #3
Football Division #4
Football Division #5
Donut Division
Snail Division
Mushroom Math
Picnicking Signs
Beach Math
Let's Be Fair
Divide 'Em Up

Want more workbooks? Join Education.com Plus to save time and money.
http://www.education.com/education-plus/

Copyright © 2012 Education.com. All Rights Reserved

Answer Sheet

Finding the Quotient!

Divide to find the **quotient**.

Division is the process of finding how many times one number will fit into another number. Division is the opposite, or inverse, operation of multiplication.

$12 \div 2 = 6$

dividend divisor quotient

$$\begin{array}{r} 6 \\ 2\overline{)12} \end{array}$$

quotient

divisor → 2) 12 ← dividend

The number you are dividing is the dividend.
The number you are dividing by is the divisor.
The answer to a division problem is the quotient.

$16 \div 2 = 8$ $\quad \begin{array}{r} 8 \\ 2\overline{)16} \end{array}$

HINT:
Use your multiplication facts to help you find the answer.
$2 \times ? = 16$
The answer is 8.

$12 \div 4 = 3$ $\quad \begin{array}{r} 3 \\ 4\overline{)12} \end{array}$

$15 \div 3 = 5$ $\quad \begin{array}{r} 5 \\ 3\overline{)15} \end{array}$

$9 \div 3 = 3$ $\quad \begin{array}{r} 3 \\ 3\overline{)9} \end{array}$

$10 \div 5 = 2$ $\quad \begin{array}{r} 2 \\ 5\overline{)10} \end{array}$

Copyright 2008-2009 Education.com

Created by : education.com
www.education.com/worksheets

Answer Sheet

BASEBALL DIVISION #1

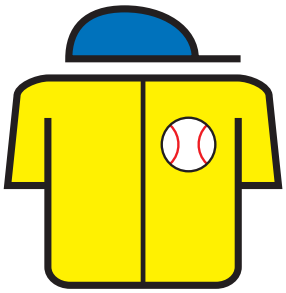

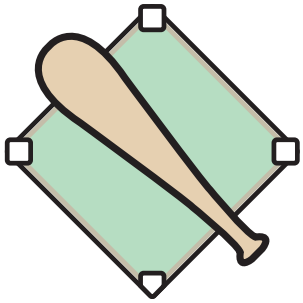

Batter up! Step up to the plate and swing for the fences. Solve the following division problems and you'll be an All-Star!

40 ÷ 8 = 5	21 ÷ 7 = 3	18 ÷ 3 = 6	27 ÷ 3 = 9
8 ÷ 4 = 2	44 ÷ 11 = 4	72 ÷ 9 = 8	12 ÷ 6 = 2
10 ÷ 2 = 5	9 ÷ 3 = 3	28 ÷ 7 = 4	8 ÷ 2 = 4

Answer Sheet

BASEBALL DIVISION #2

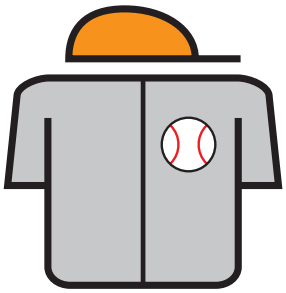

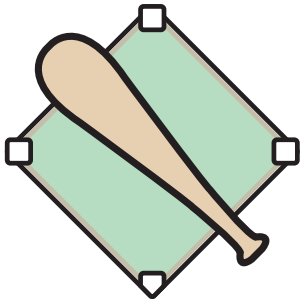

Batter up! Step up to the plate and swing for the fences. Solve the following division problems and you'll be an All-Star!

10 ÷ 1 = 10	25 ÷ 5 = 5	48 ÷ 8 = 6	21 ÷ 3 = 7
6 ÷ 3 = 2	36 ÷ 3 = 12	9 ÷ 1 = 9	30 ÷ 5 = 6
12 ÷ 3 = 4	20 ÷ 2 = 10	36 ÷ 9 = 4	9 ÷ 3 = 3

Answer Sheet

BASEBALL DIVISION #3

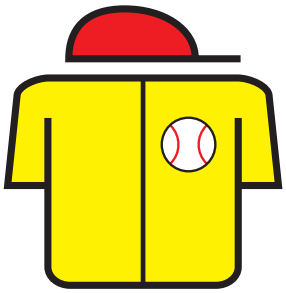

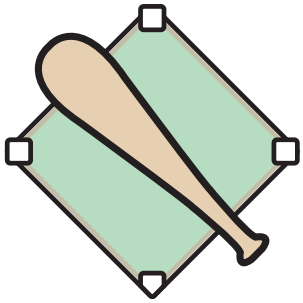

Batter up! Step up to the plate and swing for the fences. Solve the following division problems and you'll be an All-Star!

42 ÷ 7 = 6	20 ÷ 4 = 5	18 ÷ 6 = 3	16 ÷ 4 = 4
36 ÷ 6 = 6	24 ÷ 2 = 12	6 ÷ 2 = 3	10 ÷ 5 = 2
24 ÷ 8 = 3	8 ÷ 4 = 2	45 ÷ 9 = 5	7 ÷ 1 = 7

Answer Sheet

BASEBALL DIVISION #4

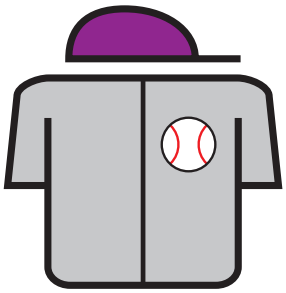

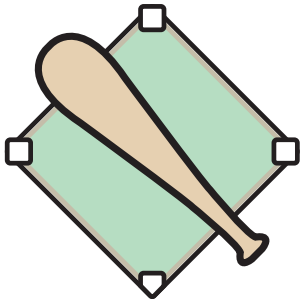

Batter up! Step up to the plate and swing for the fences. Solve the following division problems and you'll be an All-Star!

10 ÷ 1 = 11	14 ÷ 7 = 2	18 ÷ 9 = 2	20 ÷ 5 = 4
56 ÷ 8 = 7	16 ÷ 4 = 4	28 ÷ 7 = 4	9 ÷ 9 = 1
12 ÷ 4 = 3	4 ÷ 2 = 2	10 ÷ 5 = 2	30 ÷ 5 = 6

Answer Sheet

BASEBALL DIVISION #5

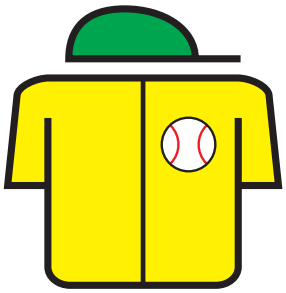

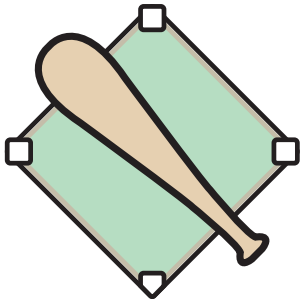

Batter up! Step up to the plate and swing for the fences. Solve the following division problems and you'll be an All-Star!

18 ÷ 9 = 2	30 ÷ 3 = 10	16 ÷ 8 = 2	14 ÷ 2 = 7
49 ÷ 7 = 7	15 ÷ 3 = 5	6 ÷ 2 = 3	12 ÷ 3 = 4
6 ÷ 1 = 6	54 ÷ 6 = 9	12 ÷ 6 = 2	28 ÷ 4 = 7

Answer Sheet

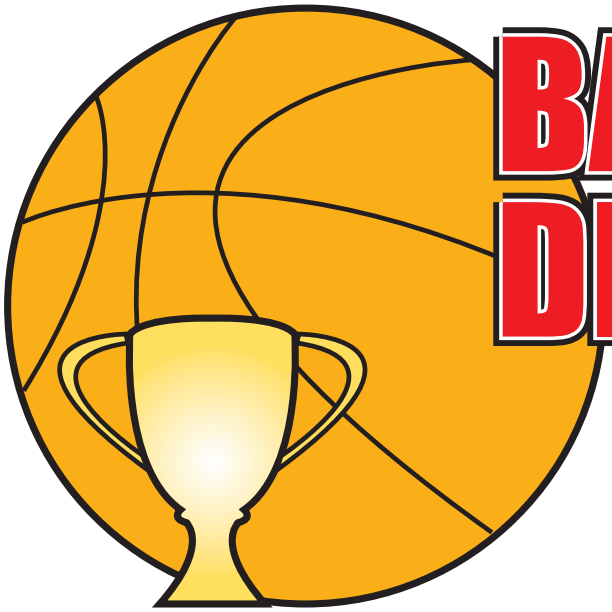

BASKETBALL DIVISION #1

Ready to take the court and run a fast break to learning? Solve the following division problems and you'll be an All-Star!

8 ÷ 8 = 1	20 ÷ 2 = 10	48 ÷ 6 = 8	12 ÷ 6 = 2
15 ÷ 3 = 5	21 ÷ 7 = 3	18 ÷ 3 = 6	14 ÷ 2 = 7
10 ÷ 2 = 5	6 ÷ 1 = 6	20 ÷ 4 = 5	40 ÷ 5 = 8

Copyright 2011-2012 Education.com

Created by : education.com
www.education.com/worksheets

Answer Sheet

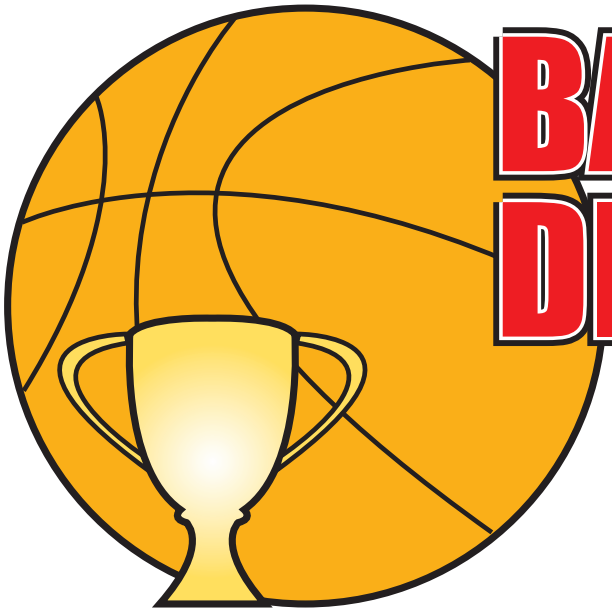

BASKETBALL DIVISION #2

Ready to take the court and run a fast break to learning? Solve the following division problems and you'll be an All-Star!

6 ÷ 3 = 2

10 ÷ 1 = 10

35 ÷ 7 = 5

12 ÷ 6 = 2

27 ÷ 3 = 9

25 ÷ 5 = 5

14 ÷ 7 = 2

21 ÷ 3 = 7

12 ÷ 3 = 4

3 ÷ 1 = 3

48 ÷ 8 = 6

9 ÷ 3 = 3

Copyright 2011-2012 Education.com

Created by : education.com
www.education.com/worksheets

Answer Sheet

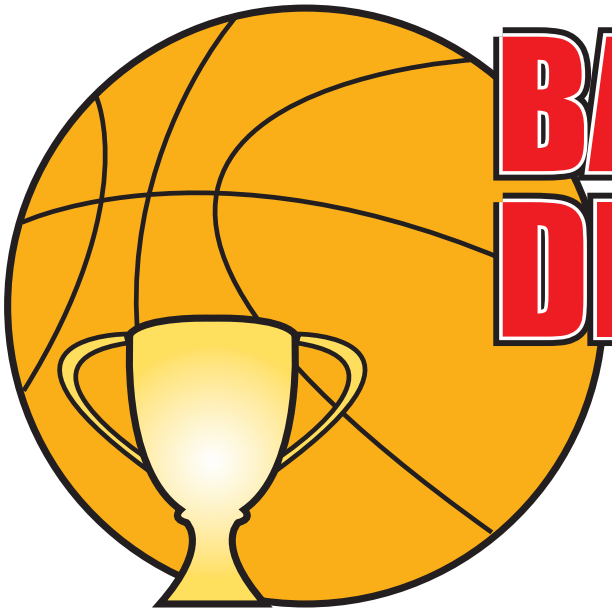

BASKETBALL DIVISION #3

Ready to take the court and run a fast break to learning? Solve the following division problems and you'll be an All-Star!

9 ÷ 3 = 3

16 ÷ 8 = 2

36 ÷ 6 = 6

10 ÷ 2 = 5

36 ÷ 9 = 4

20 ÷ 4 = 5

18 ÷ 6 = 2

42 ÷ 7 = 6

24 ÷ 8 = 3

8 ÷ 4 = 2

40 ÷ 4 = 10

7 ÷ 1 = 7

Copyright 2011-2012 Education.com

Created by : education.com
www.education.com/worksheets

Answer Sheet

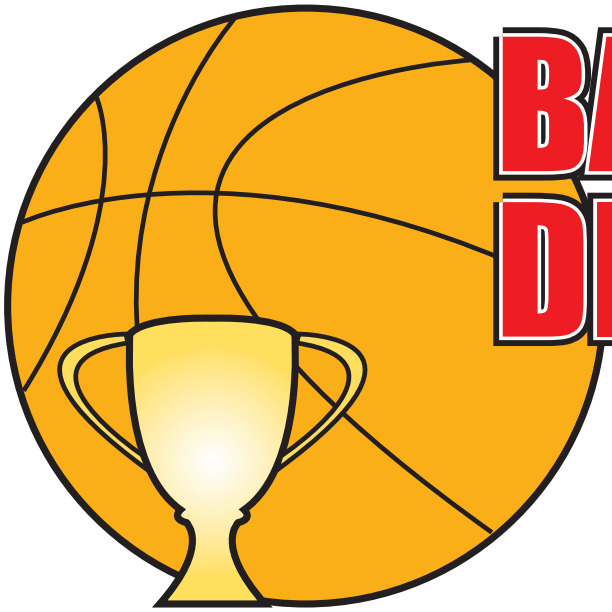

BASKETBALL DIVISION #4

Ready to take the court and run a fast break to learning? Solve the following division problems and you'll be an All-Star!

6 ÷ 3 = 2	16 ÷ 4 = 4	30 ÷ 3 = 10	12 ÷ 6 = 2
22 ÷ 2 = 11	14 ÷ 7 = 2	49 ÷ 7 = 7	35 ÷ 7 = 5
12 ÷ 4 = 3	4 ÷ 2 = 2	10 ÷ 5 = 2	8 ÷ 2 = 4

Copyright 2011-2012 Education.com

Created by : education.com
www.education.com/worksheets

Answer Sheet

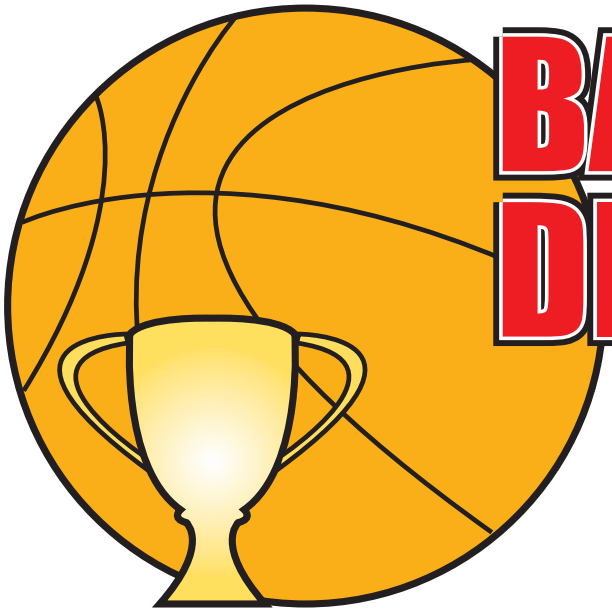

BASKETBALL DIVISION #5

Ready to take the court and run a fast break to learning? Solve the following division problems and you'll be an All-Star!

10 ÷ 1 = 10

15 ÷ 3 = 5

6 ÷ 2 = 3

32 ÷ 8 = 4

18 ÷ 9 = 2

24 ÷ 4 = 6

16 ÷ 8 = 2

14 ÷ 2 = 7

33 ÷ 3 = 11

8 ÷ 2 = 4

12 ÷ 6 = 2

45 ÷ 5 = 9

Copyright 2011-2012 Education.com

Created by : education.com
www.education.com/worksheets

Answer Sheet

FOOTBALL DIVISION #1

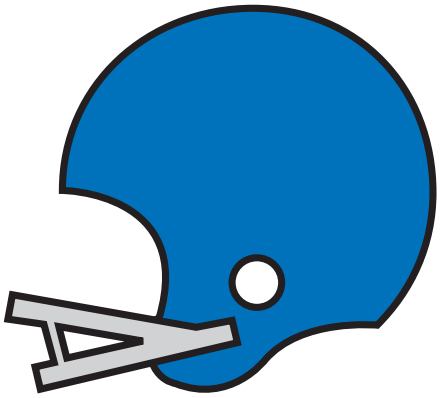

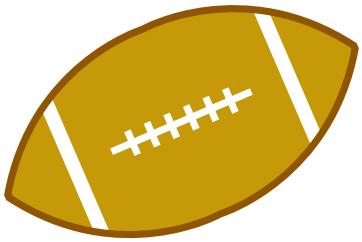

Kick off! Time to take the field and score a touchdown for the home team. Solve the following division problems and you'll be an All-Pro!

10 ÷ 2 = 5	9 ÷ 3 = 3	20 ÷ 4 = 5	8 ÷ 2 = 4
15 ÷ 3 = 5	21 ÷ 7 = 3	18 ÷ 3 = 6	14 ÷ 2 = 7
8 ÷ 4 = 2	16 ÷ 4 = 4	6 ÷ 2 = 3	12 ÷ 6 = 3

Answer Sheet

FOOTBALL DIVISION #2

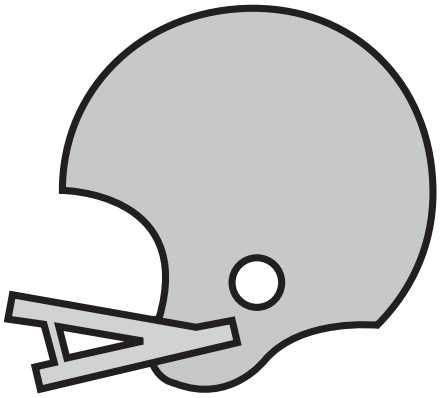

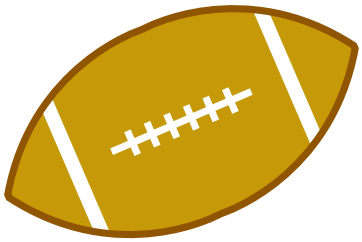

Kick off! Time to take the field and score a touchdown for the home team. Solve the following division problems and you'll be an All-Pro!

12 ÷ 3 = 4	5 ÷ 1 = 5	15 ÷ 5 = 3	9 ÷ 3 = 3
16 ÷ 4 = 4	25 ÷ 5 = 5	14 ÷ 7 = 2	21 ÷ 3 = 7
6 ÷ 3 = 3	10 ÷ 2 = 5	8 ÷ 2 = 4	12 ÷ 6 = 2

Copyright 2011-2012 Education.com

Created by : education.com
www.education.com/worksheets

Answer Sheet

FOOTBALL DIVISION #3

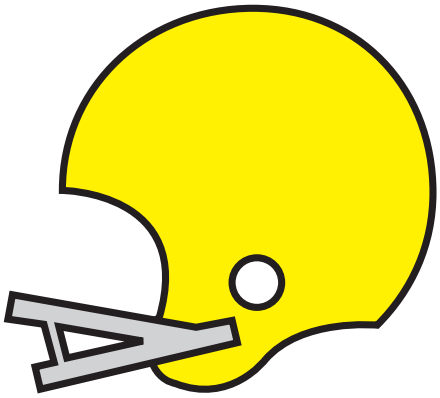

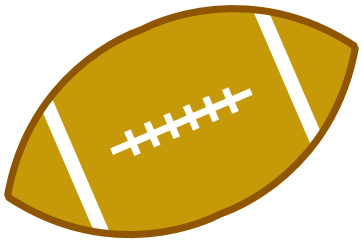

Kick off! Time to take the field and score a touchdown for the home team. Solve the following division problems and you'll be an All-Pro!

24 ÷ 8 = 3	8 ÷ 4 = 2	12 ÷ 4 = 3	7 ÷ 1 = 7
15 ÷ 3 = 5	20 ÷ 4 = 5	18 ÷ 6 = 2	16 ÷ 4 = 4
9 ÷ 3 = 3	16 ÷ 8 = 2	6 ÷ 2 = 3	10 ÷ 5 = 2

Copyright 2011-2012 Education.com

Created by : education.com
www.education.com/worksheets

Answer Sheet

FOOTBALL DIVISION #4

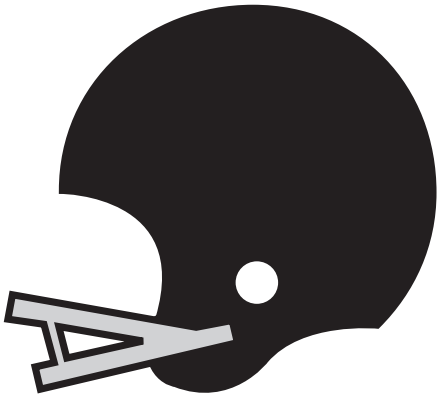

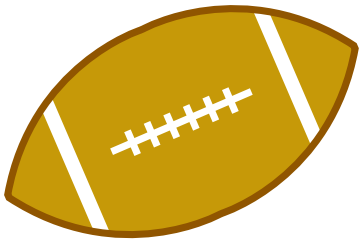

Kick off! Time to take the field and score a touchdown for the home team. Solve the following division problems and you'll be an All-Pro!

12 ÷ 4 = 3	4 ÷ 2 = 2	10 ÷ 5 = 2	8 ÷ 2 = 4
22 ÷ 2 = 11	14 ÷ 7 = 2	18 ÷ 9 = 2	20 ÷ 5 = 4
6 ÷ 3 = 2	16 ÷ 4 = 4	4 ÷ 1 = 4	12 ÷ 6 = 2

Answer Sheet

FOOTBALL DIVISION #5

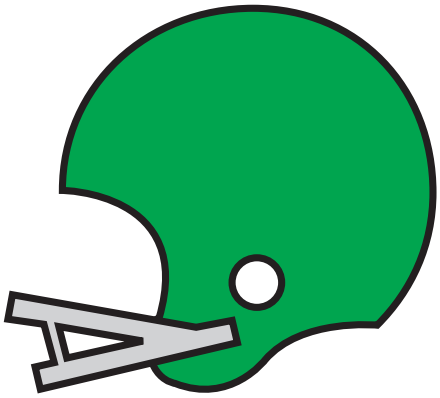

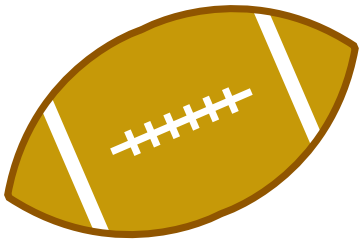

Kick off! Time to take the field and score a touchdown for the home team. Solve the following division problems and you'll be an All-Pro!

10 ÷ 5 = 2	8 ÷ 2 = 4	12 ÷ 6 = 2	4 ÷ 2 = 2
18 ÷ 9 = 2	24 ÷ 4 = 6	16 ÷ 8 = 2	14 ÷ 2 = 7
9 ÷ 3 = 3	15 ÷ 3 = 5	6 ÷ 2 = 3	12 ÷ 3 = 4

Copyright 2011-2012 Education.com

Created by : education.com
www.education.com/worksheets

Answer Sheet

Donut Division!

Find the **quotient**.

4) 16 = **4**	2) 18 = **9**	9) 27 = **3**	6) 54 = **9**
8) 8 = **1**	3) 21 = **7**	4) 20 = **5**	8) 64 = **8**
2) 10 = **5**	3) 12 = **4**	6) 48 = **8**	7) 28 = **4**
7) 49 = **7**	8) 56 = **7**	6) 24 = **4**	5) 25 = **5**
3) 18 = **6**	9) 63 = **7**	7) 70 = **10**	11) 66 = **6**

Copyright 2008-2009 Education.com

Created by : education.com
www.education.com/worksheets

Answer Sheet

Snail Division

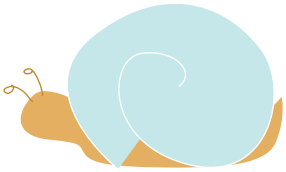

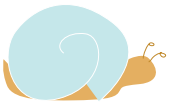

Find the **quotient**.

3) 9 = **3**	5) 15 = **3**	4) 4 = **1**	2) 14 = **7**
5) 40 = **8**	2) 22 = **1**	3) 18 = **6**	9) 36 = **4**
3) 24 = **8**	7) 21 = **3**	2) 8 = **4**	8) 32 = **4**
4) 16 = **4**	6) 36 = **6**	3) 30 = **1**	4) 12 = **3**
2) 10 = **5**	3) 27 = **9**	1) 5 = **5**	6) 24 = **4**

Copyright 2008-2009 Education.com

Created by : education.com
www.education.com/worksheets

Answer Sheet

Mushroom Math

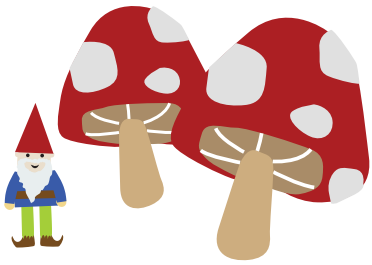

Multiply or divide.

7 2)14	5 × 4 20	6 7)42	6 × 8 48
9 8)72	9 × 4 36	7 × 3 21	5 3)15
3 7)21	2 × 8 16	4 6)24	6 × 6 36
7 × 5 35	8 8)64	10 × 2 20	6 3)18
62 × 4 248	4 11)44	5 10)50	33 × 5 165

Copyright 2008-2009 Education.com

Created by : education.com
www.education.com/worksheets

Answer Sheet

Picnicking Signs

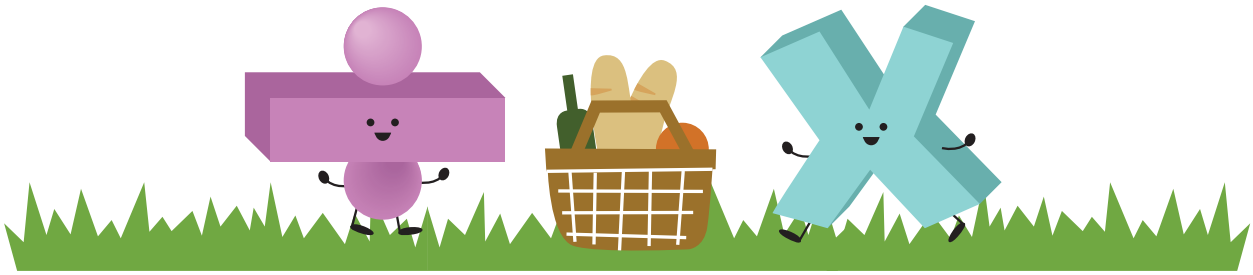

The multiplication and division signs are having a picnic. While they're gone, it's up to you to fill in the missing **multiplication** or **division sign** in each equation.

8 × 2 = 16	7 × 9 = 63	40 ÷ 8 = 5
3 × 7 = 21	64 ÷ 8 = 8	56 ÷ 7 = 8
24 ÷ 4 = 6	36 ÷ 4 = 9	30 ÷ 5 = 6
4 × 4 = 16	4 × 5 = 20	6 × 3 = 18
54 ÷ 6 = 9	21 ÷ 7 = 3	5 × 6 = 30
12 ÷ 3 = 4	2 × 9 = 18	49 ÷ 7 = 7
9 × 3 = 27	8 × 4 = 32	2 × 6 = 12

Copyright 2008-2009 Education.com

Created by : education.com
www.education.com/worksheets

Answer Sheet

Beach Math

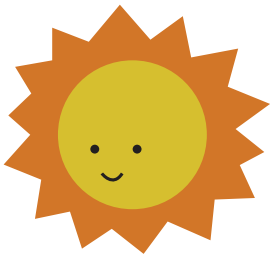

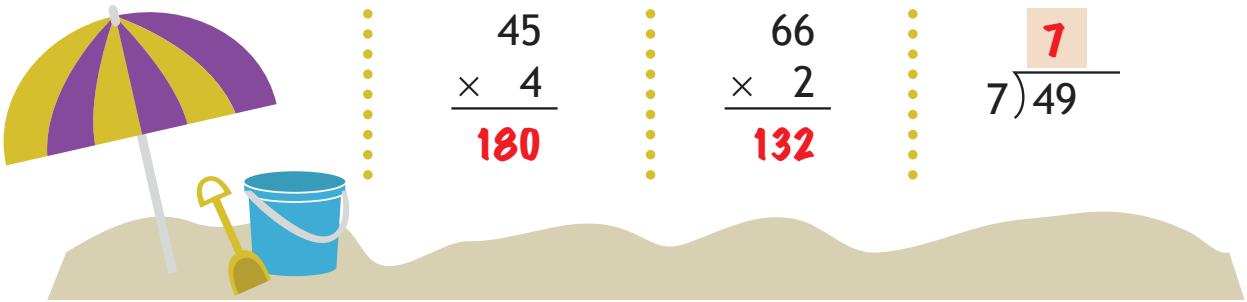

Multiply or divide.

$8 \times 3 = 24$	$4\overline{)24} = 6$	$6 \times 7 = 42$	$9\overline{)45} = 5$
$3\overline{)27} = 9$	$9 \times 6 = 54$	$3 \times 4 = 12$	$5\overline{)25} = 5$
$9\overline{)81} = 9$	$3\overline{)12} = 4$	$7\overline{)28} = 4$	$7 \times 8 = 56$
$2 \times 7 = 14$	$5 \times 5 = 25$	$8 \times 8 = 64$	$8\overline{)32} = 4$
	$45 \times 4 = 180$	$66 \times 2 = 132$	$7\overline{)49} = 7$

Copyright 2008-2009 Education.com

Created by : education.com
www.education.com/worksheets

Answer Sheet

Let's Be Fair

Read each word problem and find the **quotient**.

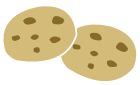

James has 15 cookies.
He wants to divide them and give an equal number to his 3 friends.
How many cookies should he give each friend?

15 ÷ 3 = 5

5 cookies

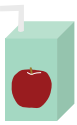

Kenny has 14 juice boxes.
He wants to divide them and give an equal number to his 7 friends.
How many juice boxes should he give each friend?

14 ÷ 7 = 2

2 juice boxes

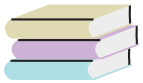

Samantha has 28 books.
She wants to divide them and make 4 equal stacks to lend to her friends. How many books should she put in each stack?

28 ÷ 4 = 7

7 books

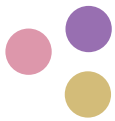

Chris has 8 bouncy balls.
He wants to divide them and give an equal number to his 8 friends.
How many bouncy balls should he give each friend?

8 ÷ 8 = 1

1 bouncy balls

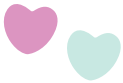

Mary is throwing a party.
She has 20 soap hearts and wants to divide them equally into 5 party favor bags. How many soap hearts should she put in each bag?

20 ÷ 5 = 4

4 soap hearts

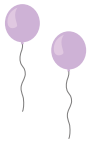

Ada is bringing balloons to the class party. She has 30 balloons and wants to divide them equally among the 10 students in her class. How many balloons should each student get?

30 ÷ 10 = 3

3 balloons

Copyright 2008-2009 Education.com

Created by : education.com
www.education.com/worksheets

Answer Sheet

Divide 'Em Up

Solve each **division word problem**. Show your work!

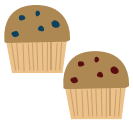

Ms. Bran brought 4 evenly divided boxes of muffins to class. There are 36 muffins altogether. How many muffins are in each box?

36÷4=9
There are 9 muffins in each box.

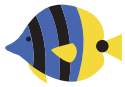

Pookie's Pet Store has 24 tropical fish. They keep 3 fish in each tank. How many fish tanks are there?

24÷3=8
There are 8 tropical fish in each tank.

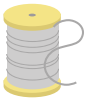

Sally divided her 48 spools of thread evenly into 6 boxes. How many spools of thread did she put in each box?

48÷6=8
There are 8 spools in each box.

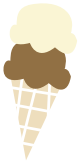

Ivan scooped 16 scoops of ice cream evenly onto 8 cones. How many scoops of ice cream are on each cone?

16÷8=2
There are 2 scoops on each cone.

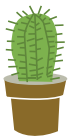

Chris has 28 cactus plants. He keeps his cactus plants in even rows of 7. How many cactus plants are in each row?

28÷7=4
There are 4 cactus plants in each row.

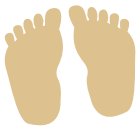

There are 50 toes in the swimming pool. Each person has 10 toes. How many people are in the pool?

50÷10=5
There are 5 people in the pool.

Copyright 2008-2009 Education.com

Created by : education.com
www.education.com/worksheets