TIME 2 TELL TIME 1

Can you match the time shown?

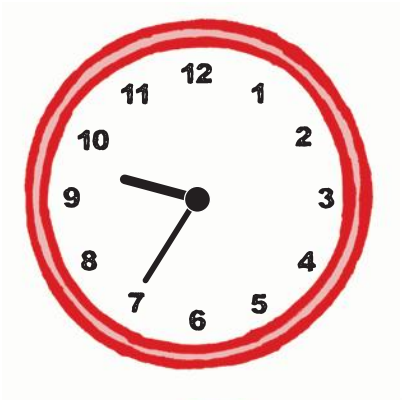

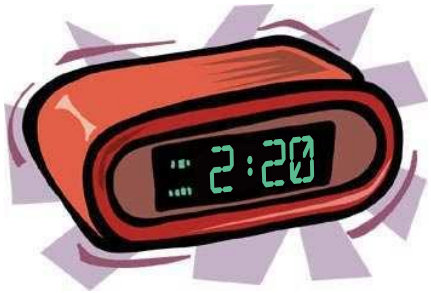

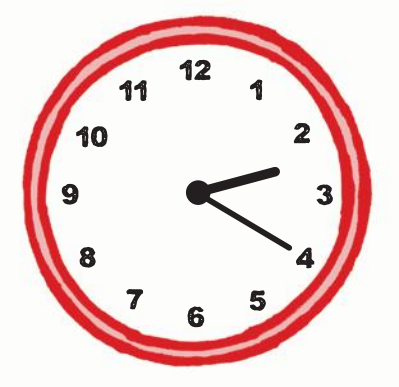

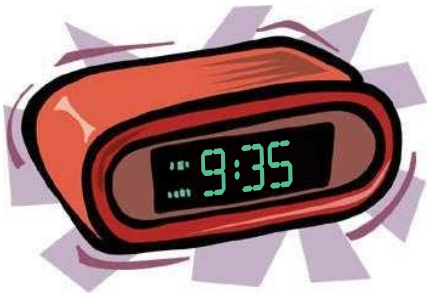

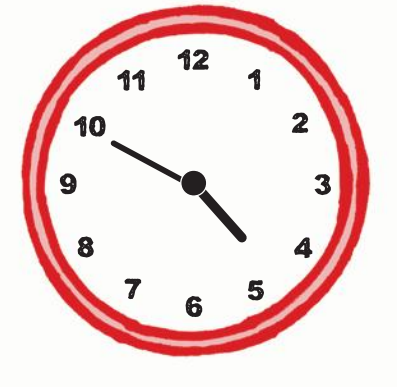

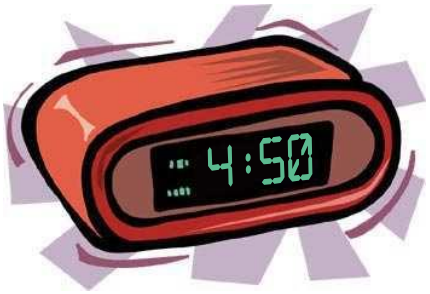

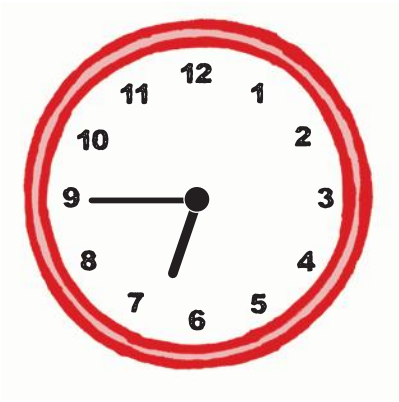

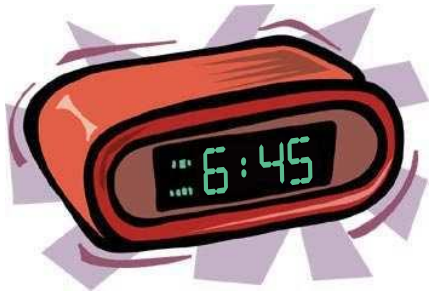

Draw a line to connect the 2 clocks that show the same time

education.com Copyright © 2009-2010 by Education.com

TIME 2 TELL TIME 2

Can you tell what time it is?

Write down the time you see on each clock.

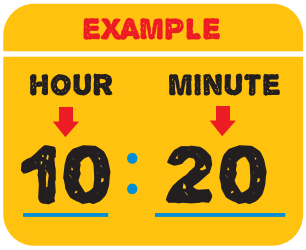

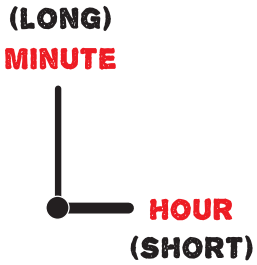

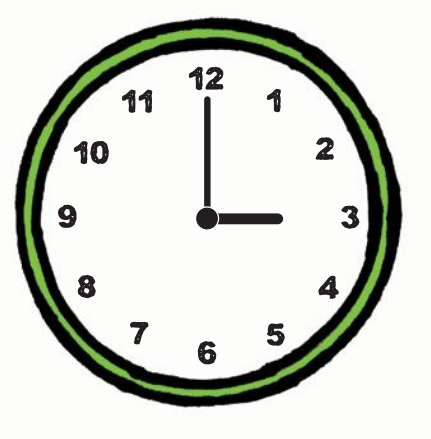

___ : ___

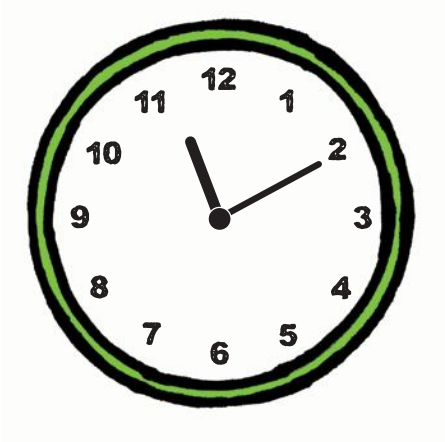

___ : ___

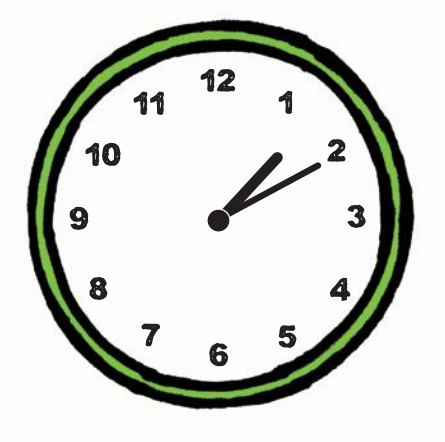

___ : ___

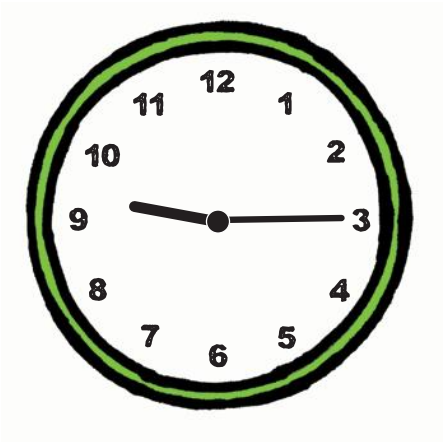

___ : ___

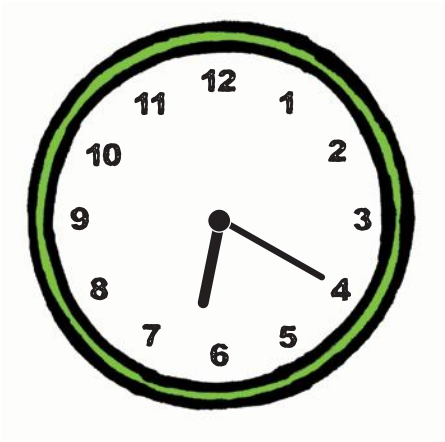

___ : ___

education.com Copyright © 2009-2010 by Education.com

TIME 2 TELL TIME

Can you tell what time it is?

Circle the correct time shown on each clock

3

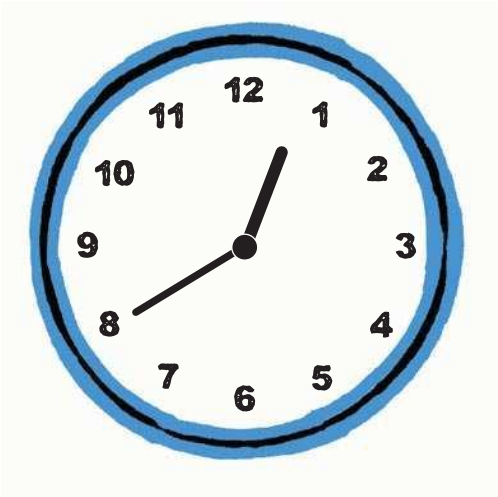

12:50 8:00

11:25 12:40

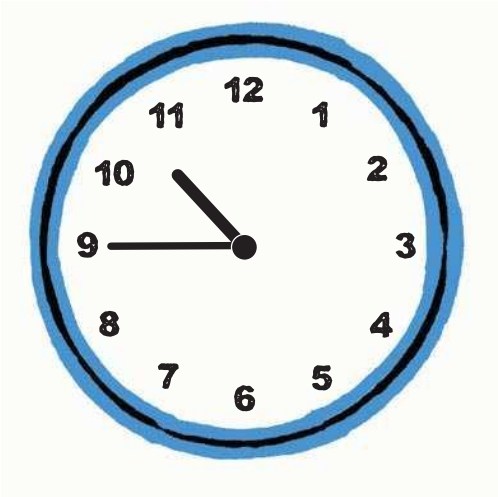

6:15 10:45

11:45 2:35

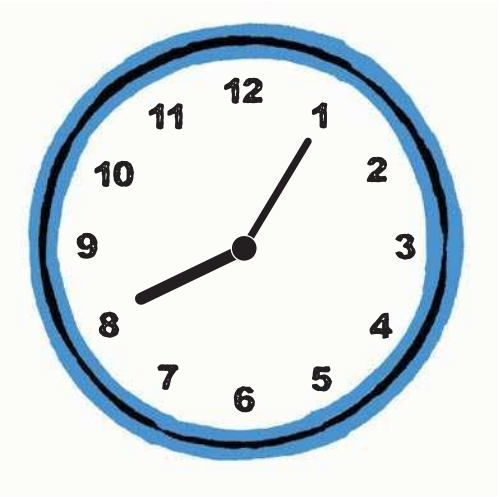

8:10 3:30

8:05 1:05

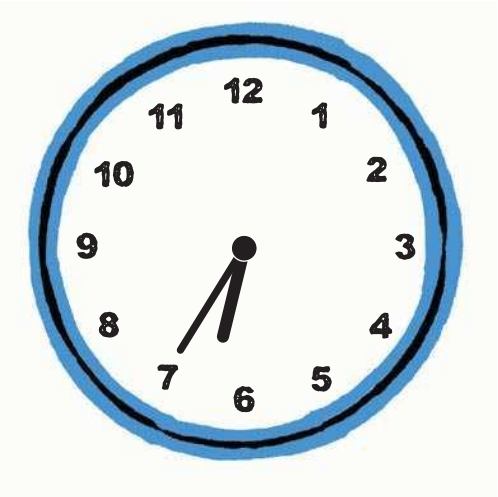

9:15 8:35

6:35 7:20

education.com Copyright © 2009-2010 by Education.com

TIME 2 TELL TIME 4

Can you match the time shown?

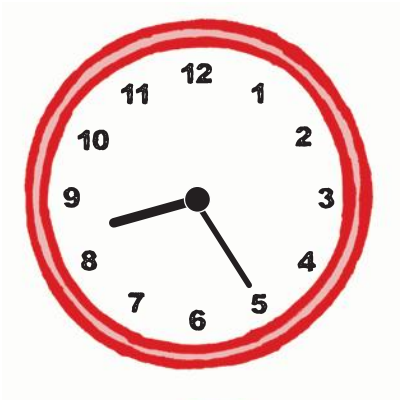

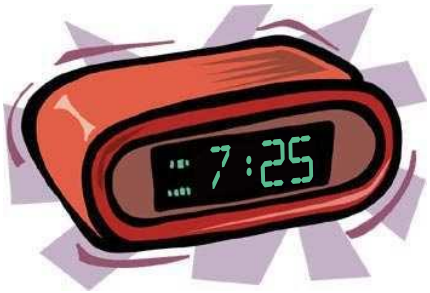

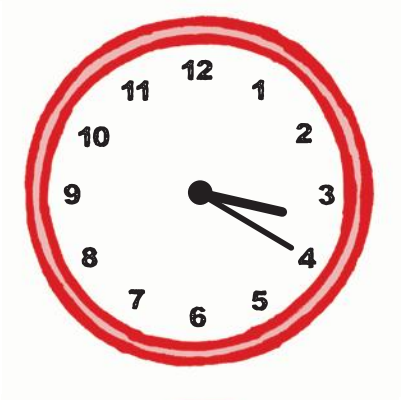

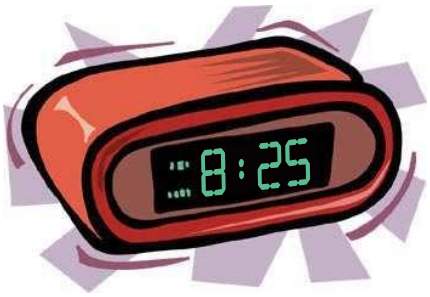

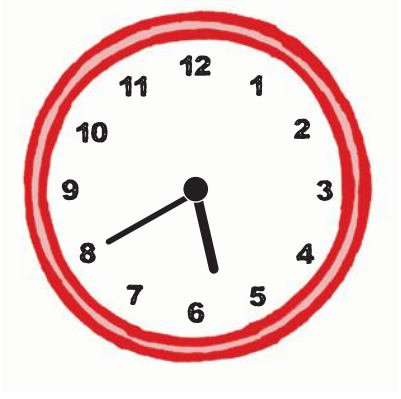

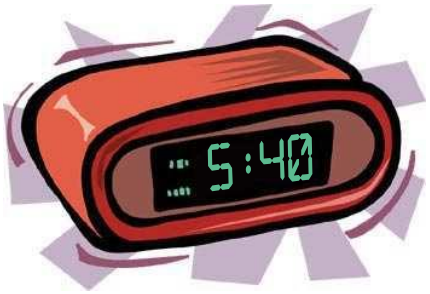

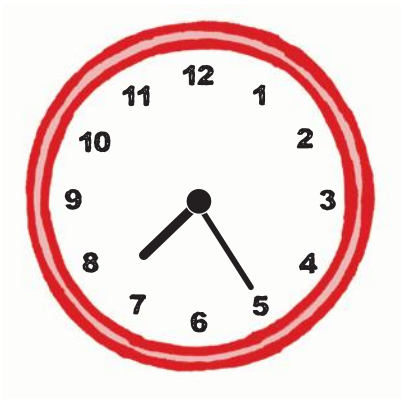

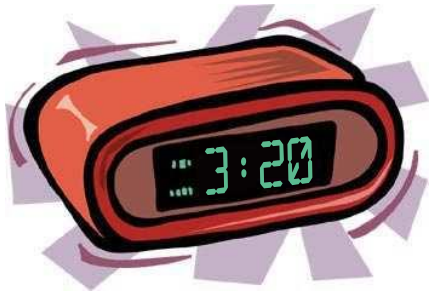

Draw a line to connect the 2 clocks that show the same time

education.com Copyright © 2009-2010 by Education.com

TIME 2 TELL TIME 5

Can you tell what time it is?

Write down the time you see on each clock.

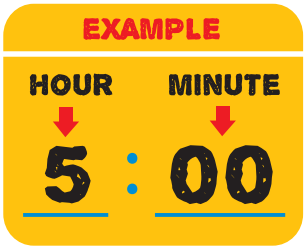

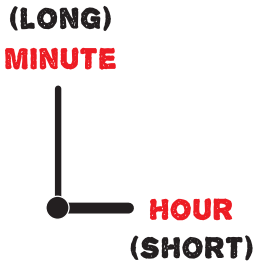

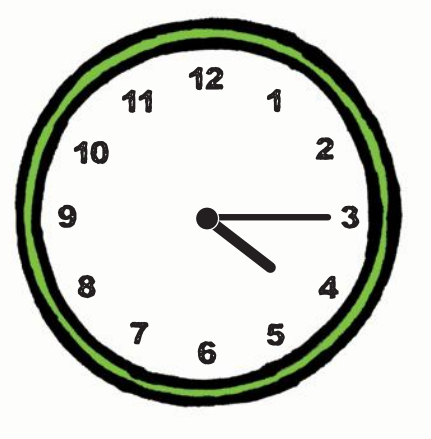

___ : ___

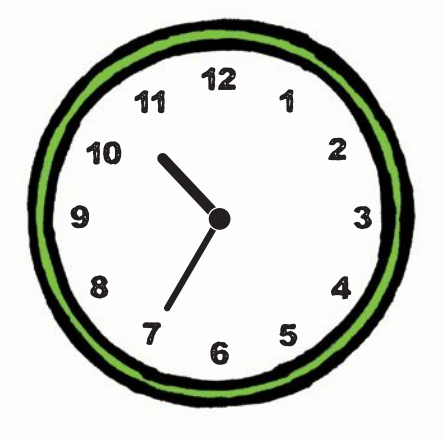

___ : ___

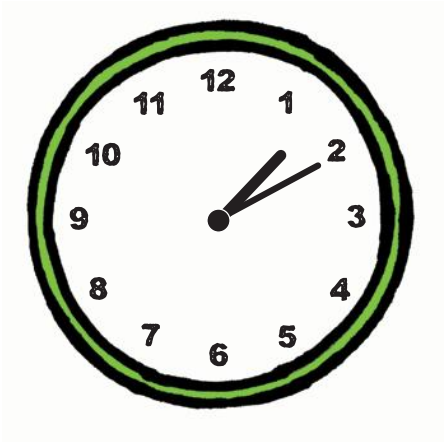

___ : ___

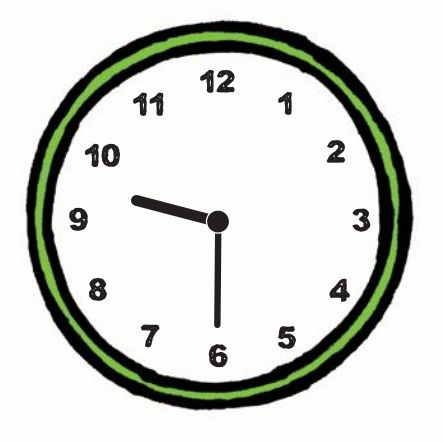

___ : ___

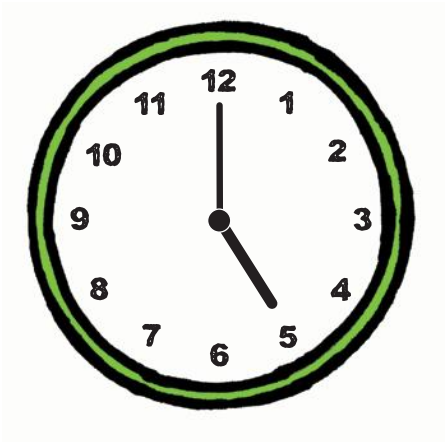

___ : ___

education.com Copyright © 2009-2010 by Education.com

Great job!

_____

is an Education.com math superstar

education.com