Tell the Time! 2

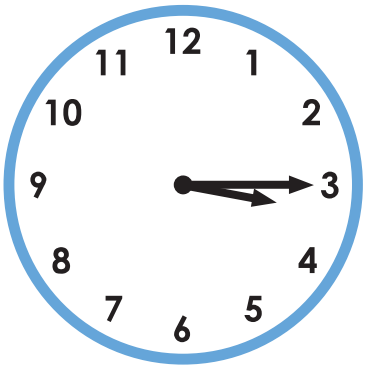

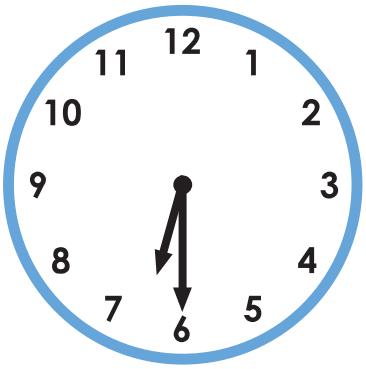

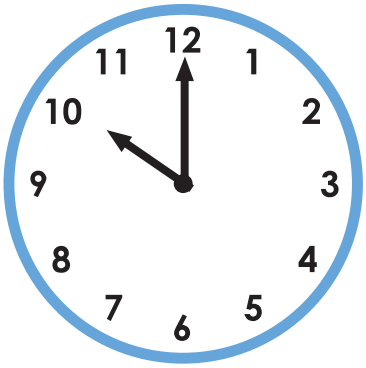

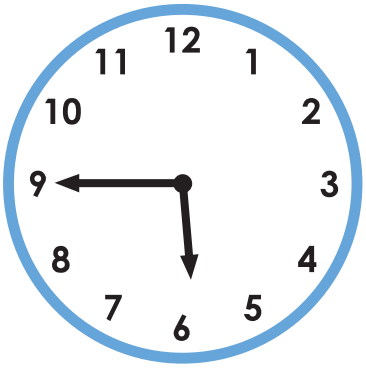

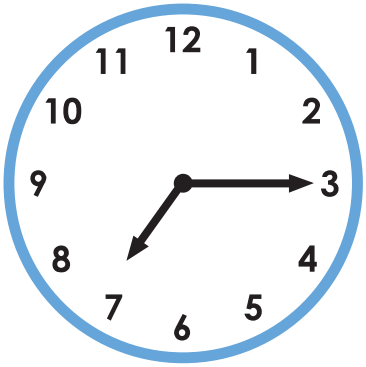

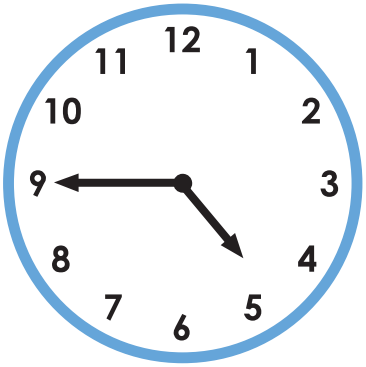

Write the time underneath each clock.

Copyright 2008-2009 Education.com

Created by : education.com
www.education.com/worksheets

Math Time

Quarter Till vs. Quarter Past

Quarter till means there are 15 minutes left until the next hour.
Quarter past means it is 15 minutes past the hour.

Look at the times below and write if the time is a quarter till or a quarter past the hour.

10:15

9:45

12:45

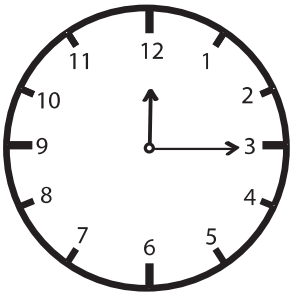

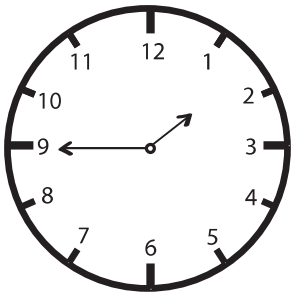

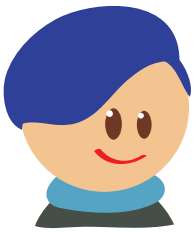

Read the conversation below and answer the question.

Michael: What time is it now?
Lucy: It's a quarter to eleven.
Michael: Oh great! I still have time.
Lucy: When does the show start?
Michael: At a quarter past eleven.

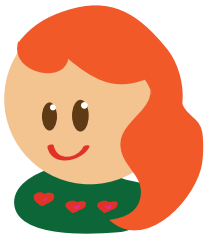

What time is the show? Write the time in digital form.

education.com Copyright © 2010-2011 by Education.com

Math Time

Draw the Time

Read the sentences and draw hands on the clocks to match the time.

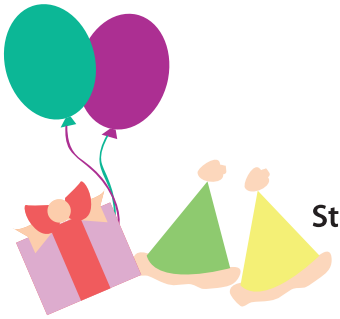

Steve's birthday party will start at half past three.

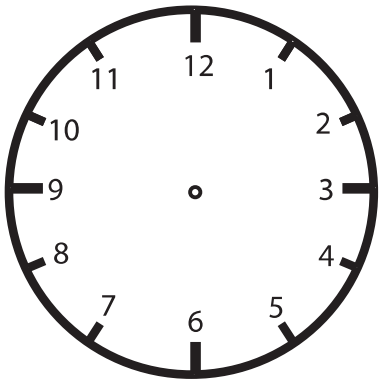

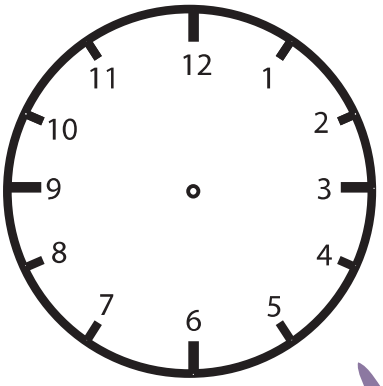

It's a quarter past ten already!
You should go to bed.

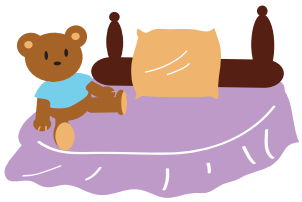

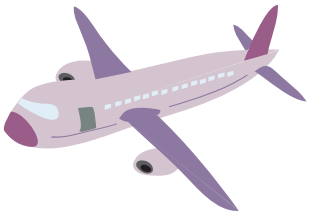

The plane will arrive at quarter to noon.

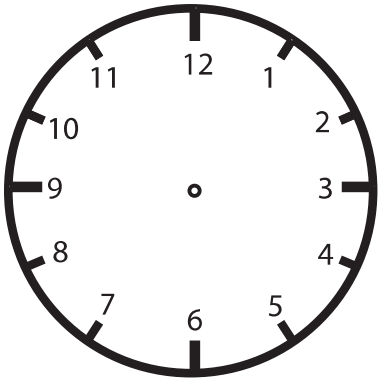

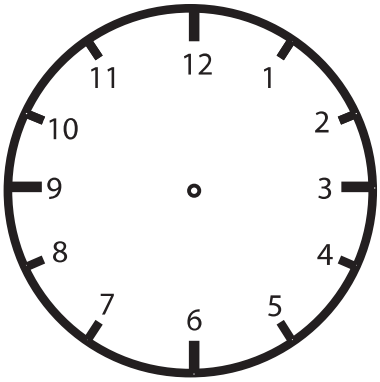

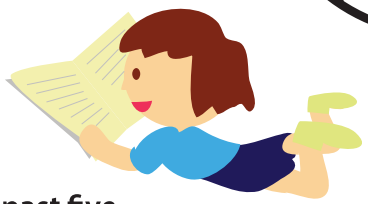

Lucy finished reading at half past five.

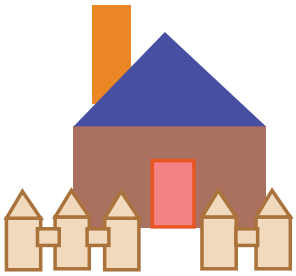

Ashley left her house at quarter to three.

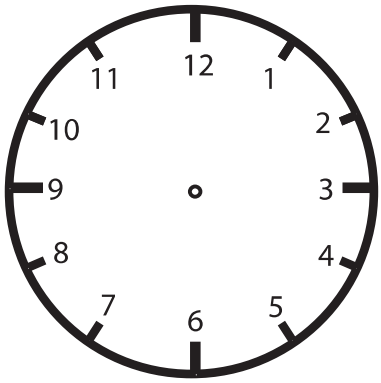

education.com Copyright © 2010-2011 by Education.com

A Trip Downtown

Draw hands on each clock to show the correct time for each activity.

1.

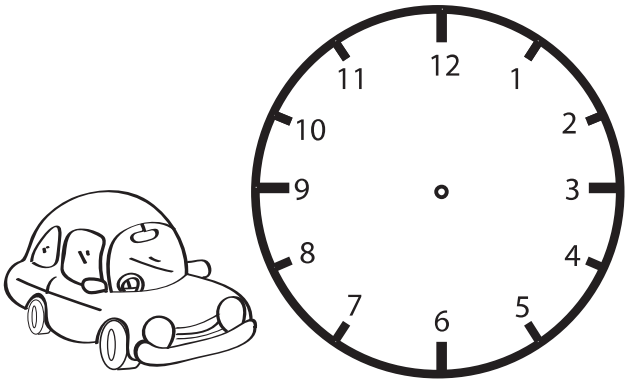

Leave the house at 9:30 am.

2.

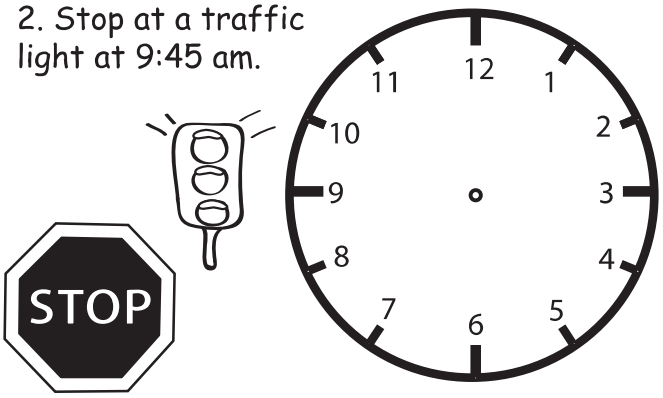

Stop at a traffic light at 9:45 am.

3.

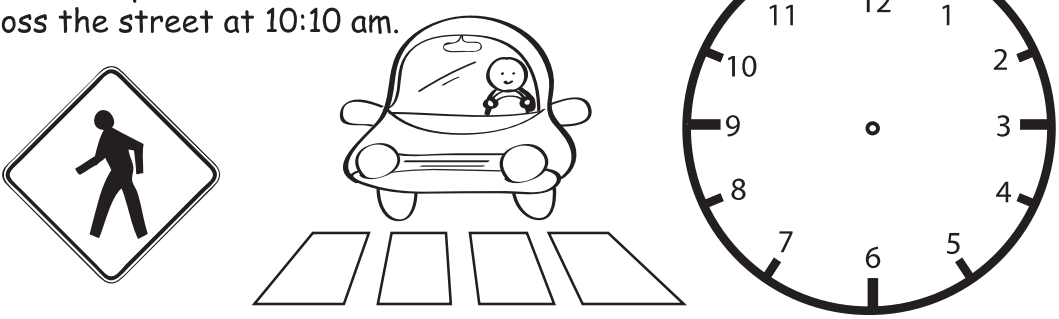

Wait for a pedestrian to cross the street at 10:10 am.

4.

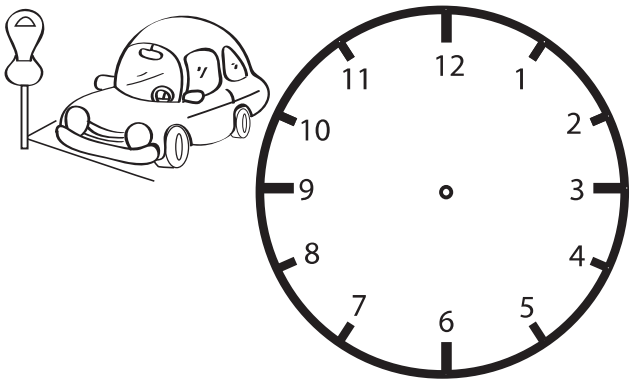

Arrive downtown at 10:25 am.

5.

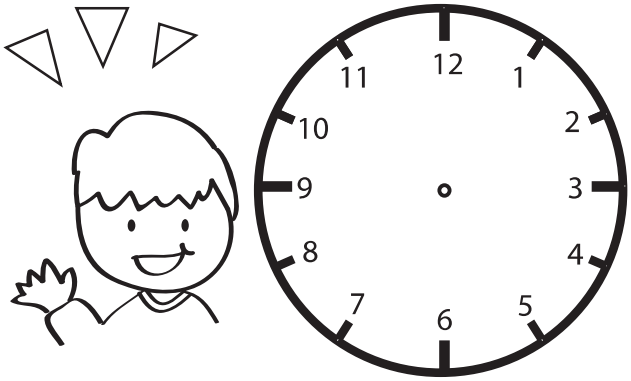

Meet your friend at 11:05 am.

Challenge! How long did your trip downtown take?

_____

education.com Copyright © 2009-2010 by Education.com

A Trip to the Zoo

Draw the hands of each clock to show the correct time for each activity.

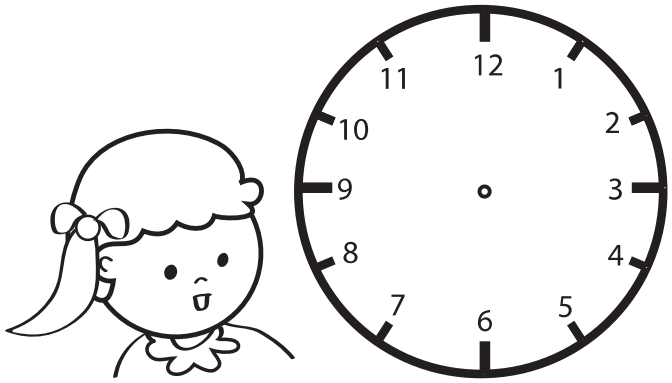

1. Arrive at the zoo at 11.35 am.

2.

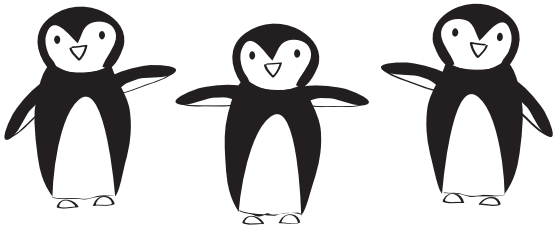

Watch the penguin show at 11:50 am.

3.

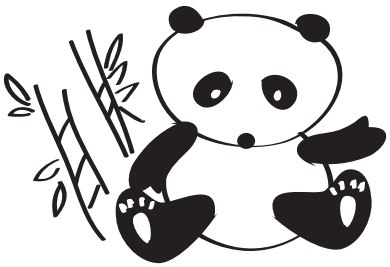

Visit the panda kingdom at 1.20 pm.

4.

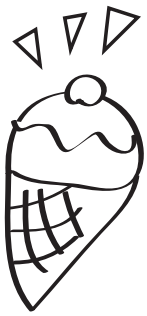

Have an ice cream at 3.45 pm.

5.

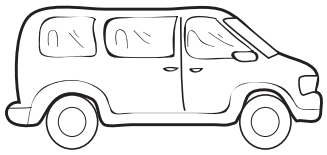

Leave the zoo at 4.10 pm.

Challenge!

How much time did you spend in total at the zoo? _____

education.com Copyright © 2009-2010 by Education.com

Math
Time

Elapsed Time: Easy

Read the analog clocks and write the time in digital form. Then answer the questions.

Start

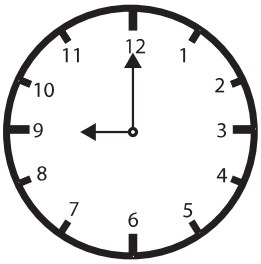

Finish

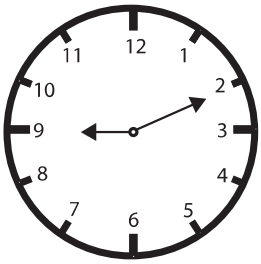

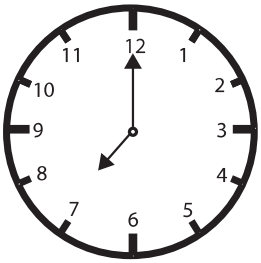

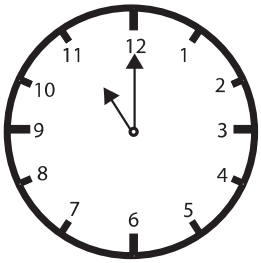

How many minutes have passed?

How many hours have passed?

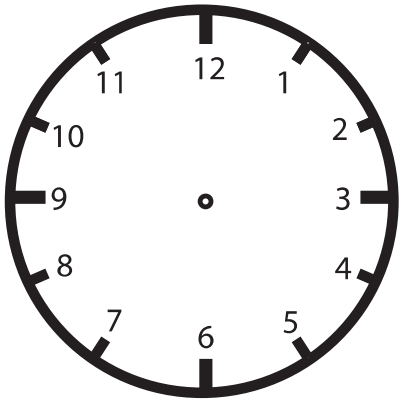

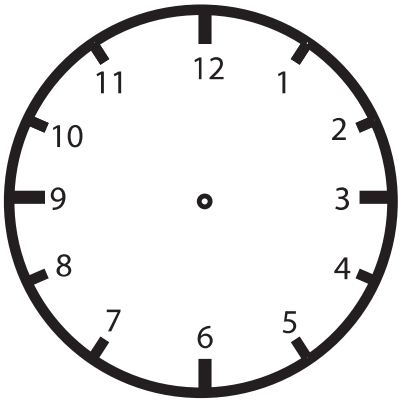

Draw hands on the clocks to match the sentence: Judy went to the fair at 8:00pm and came home at 10:03pm.

How many hours and minutes have passed?

education.com Copyright © 2010-2011 by Education.com