Time & Money

Math

1st GRADE

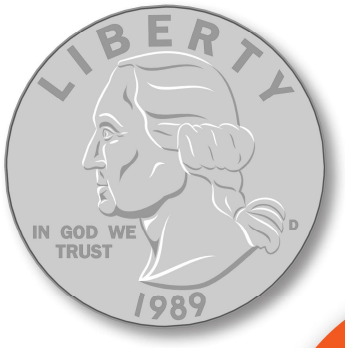

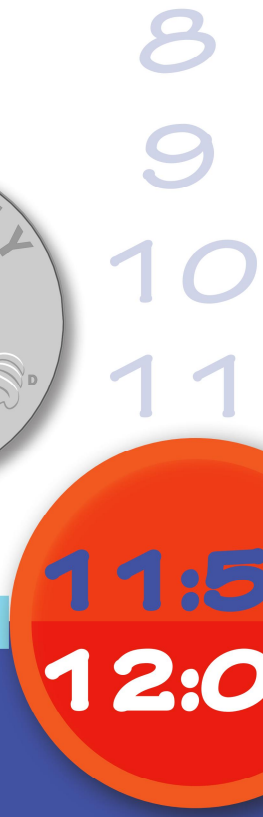

a.m.
p.m.

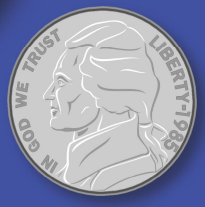

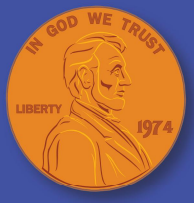

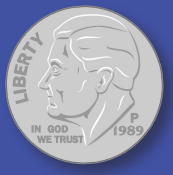

education.com

Table of Contents

Time and Money Math

Match the Clock #1
Showtime!
Tick-tock
Match the Clock #2
Draw the Correct Time #1
Draw the Correct Time #2
Draw the Correct Time #3
Digital Watch
A.M. or P.M.
The Penny
The Dime
The Nickel
The Quarter
Pennies and Cents
Dimes and Cents
Quarters and Cents
Counting Money #1
Counting Money #2
Shopping with Quarters
Money in the Bank #1
Money in the Bank #2
Money in the Bank #3
Fruit Stand
Farmers Market

Certificate of Completion

Want more workbooks? Join Education.com Plus to save time and money.
http://www.education.com/education-plus/

Copyright © 2012 Education.com. All Rights Reserved

Match the Clock

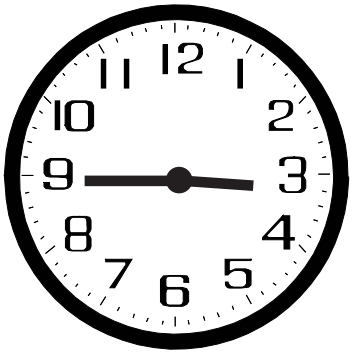

Draw a line to connect the matching times.

11:30

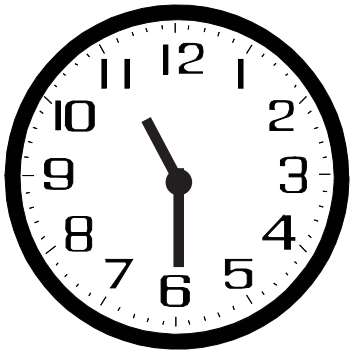

5:15

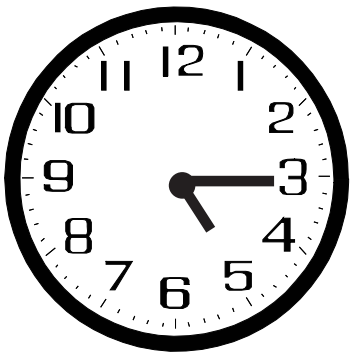

9:15

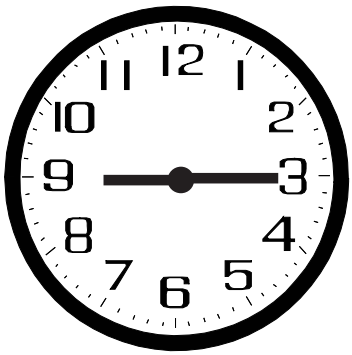

3:45

Copyright 2008-2009 Education.com

Created by : education.com
www.education.com/worksheets

Showtime!

Draw in the hands of the clock to show the time written below it.

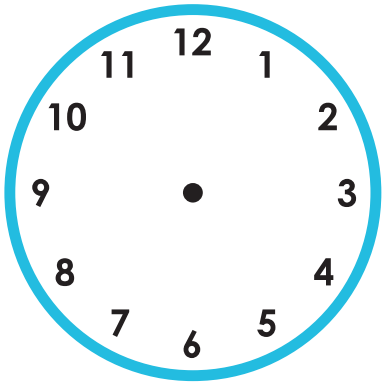

3:00

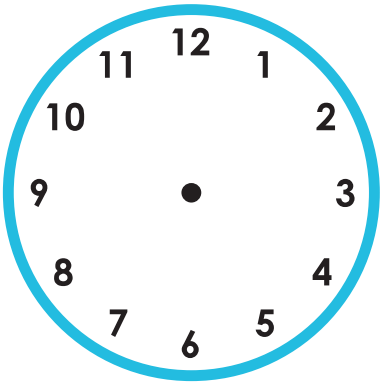

7:00

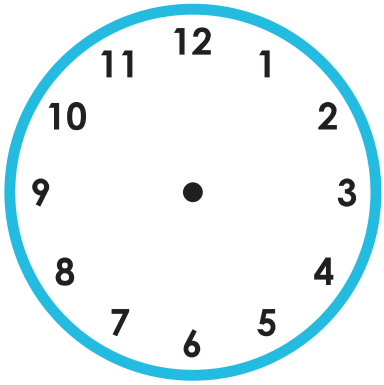

10:00

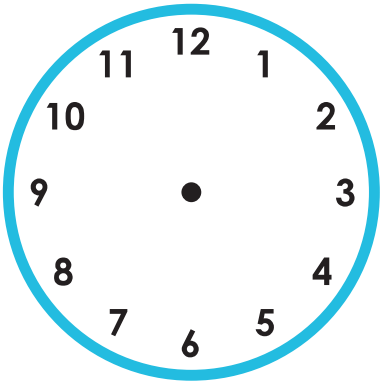

5:00

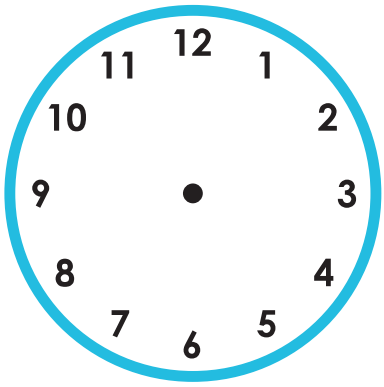

8:00

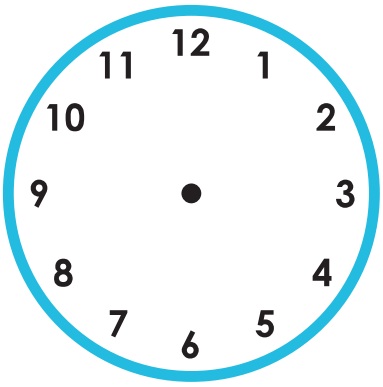

2:00

Copyright 2008-2009 Education.com

Created by : education.com
www.education.com/worksheets

Tick-tock

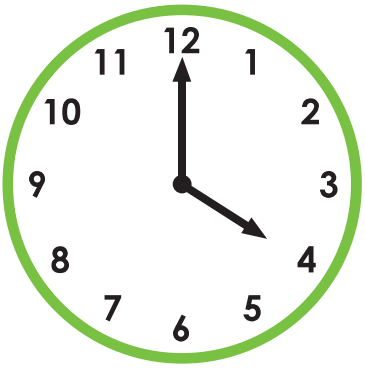

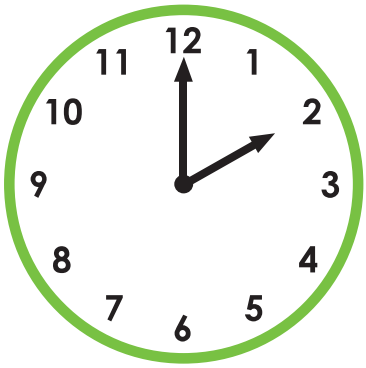

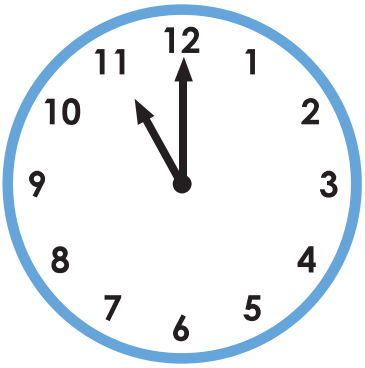

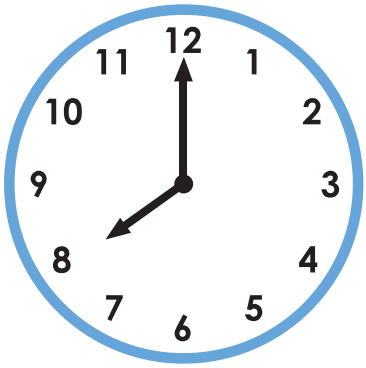

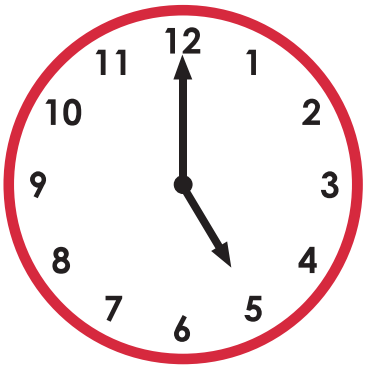

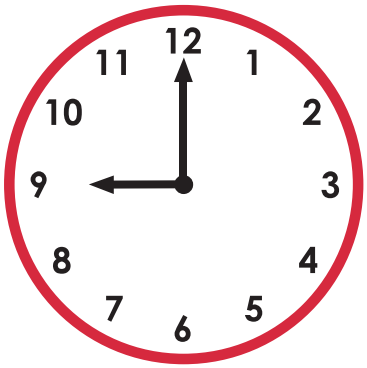

Below each clock, write the time the clock shows.

Copyright 2008-2009 Education.com

Created by : education.com
www.education.com/worksheets

Match the Clock

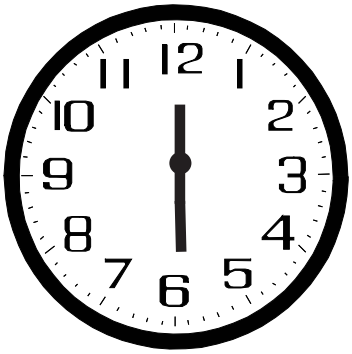

Draw a line to connect the matching times.

4:15

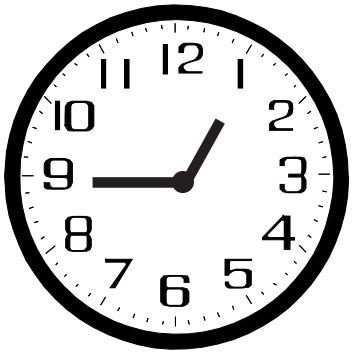

12:30

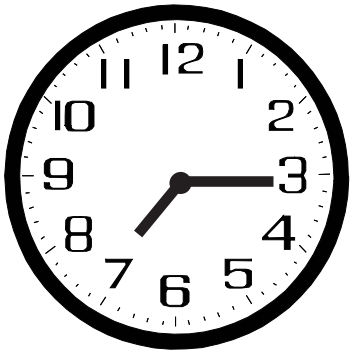

7:15

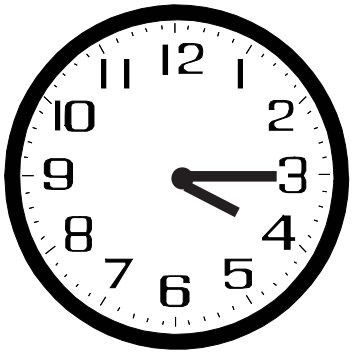

1:45

Copyright 2008-2009 Education.com

Created by : education.com
www.education.com/worksheets

Draw the Correct Time

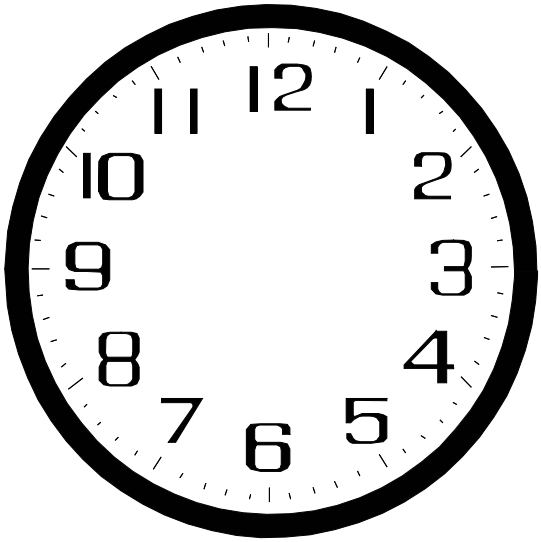

Draw the hands on each clock to express the time shown below it.

8:45

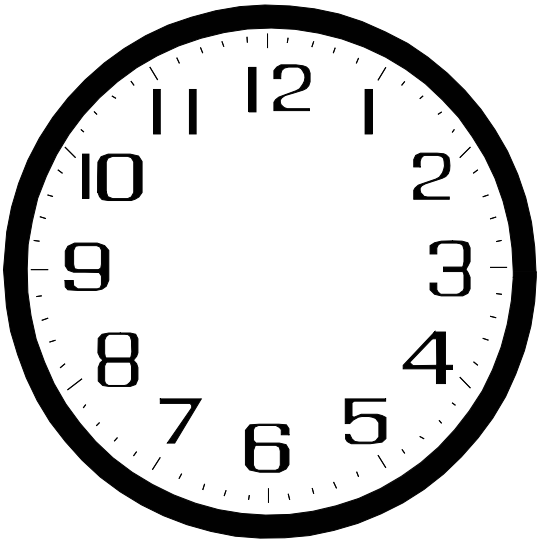

6:30

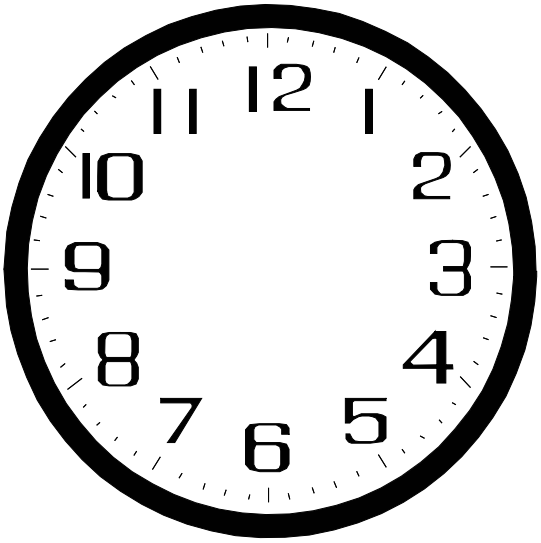

3:15

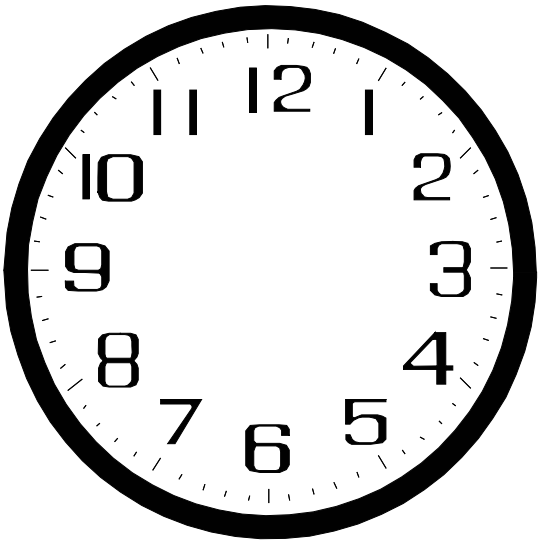

1:45

Copyright 2008-2009 Education.com

Created by : education.com
www.education.com/worksheets

Draw the Correct Time

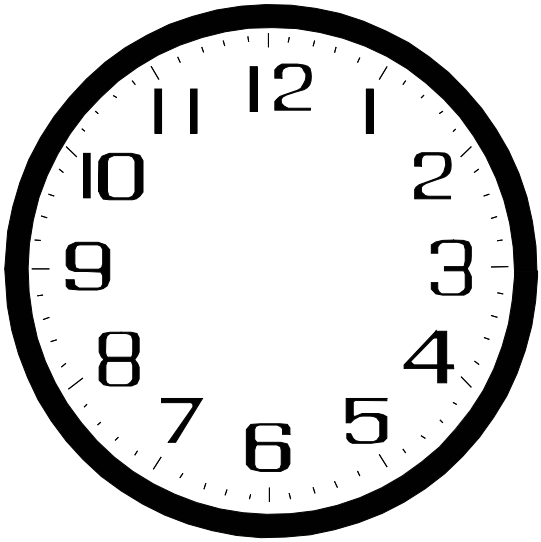

Draw the hands on each clock to express the time shown below it.

12:15

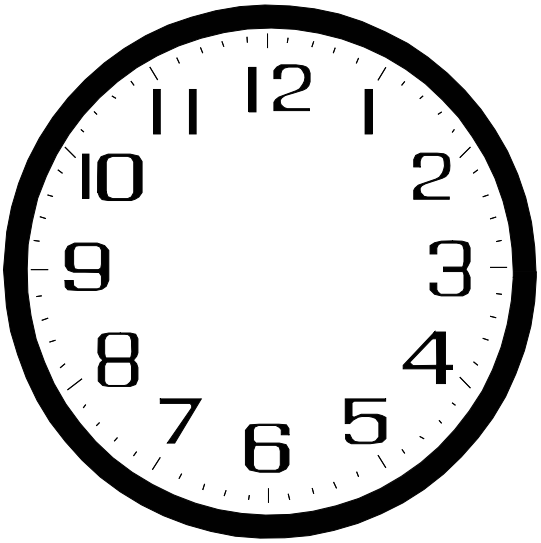

2:45

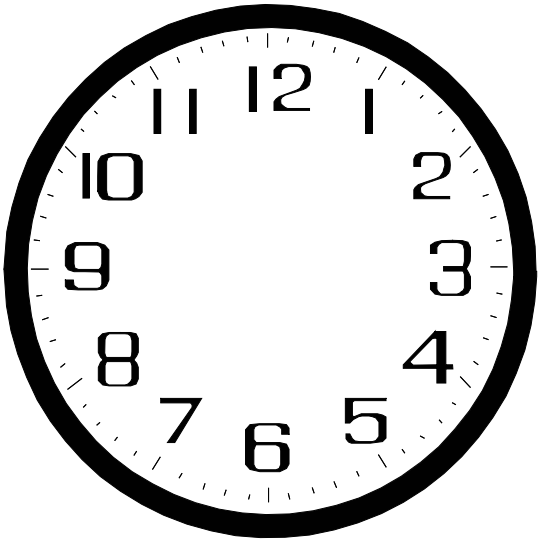

5:30

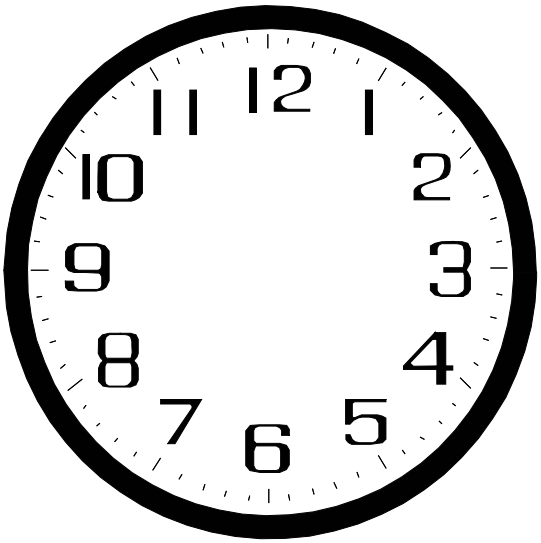

11:45

Copyright 2008-2009 Education.com

Created by : education.com
www.education.com/worksheets

Draw the Correct Time

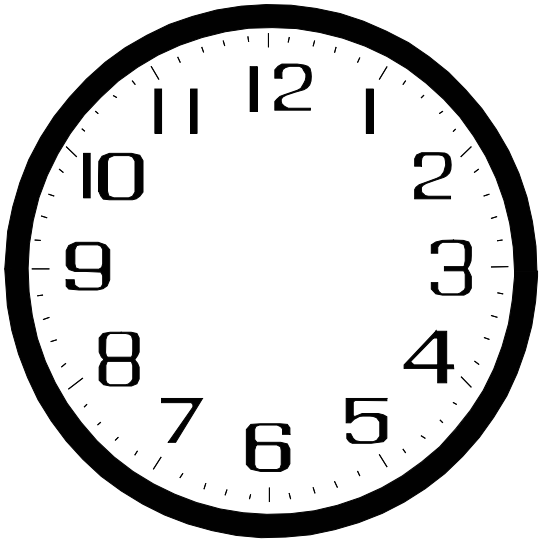

Draw the hands on each clock to express the time shown below it.

10:30

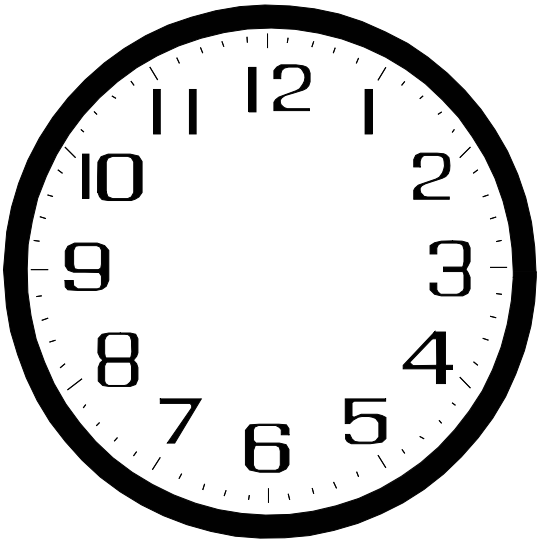

7:45

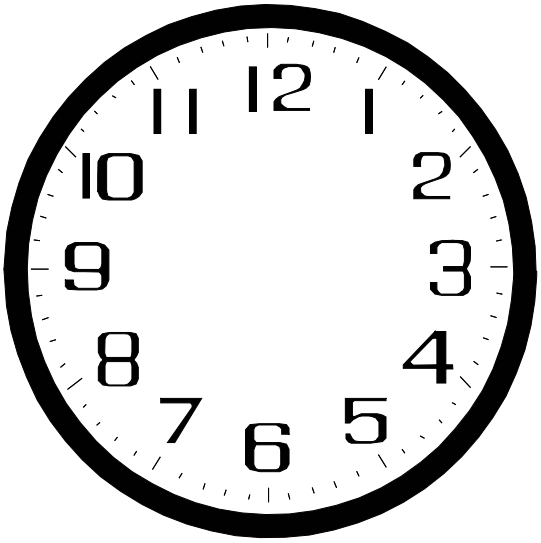

9:15

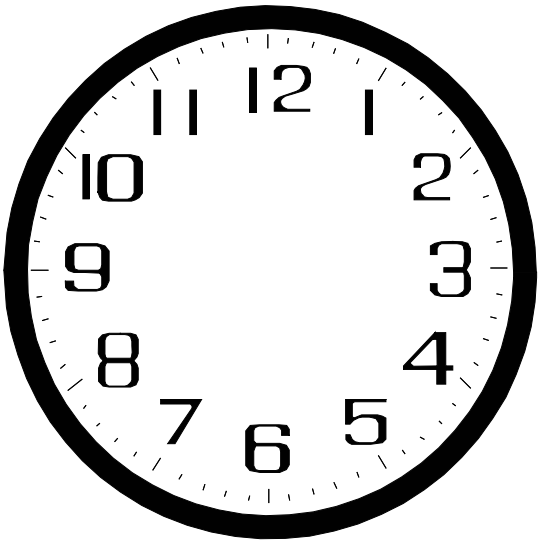

4:00

Copyright 2008-2009 Education.com

Created by : education.com
www.education.com/worksheets

1st Grade

Math

Time

Digital Watch

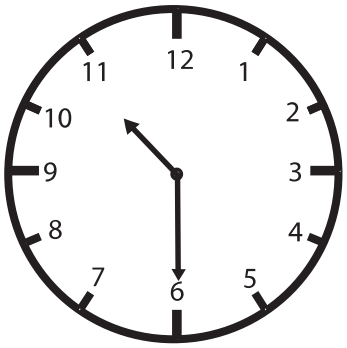

Read the time on the analog watch and write it in digital form.
See the example below.

10 : 30

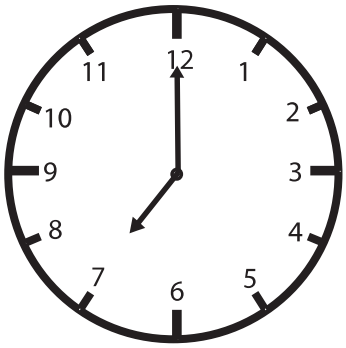

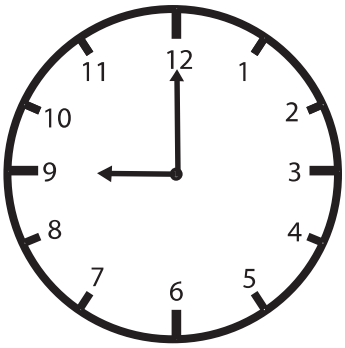

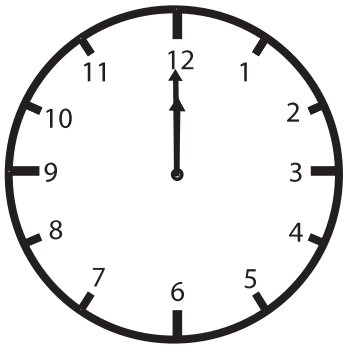

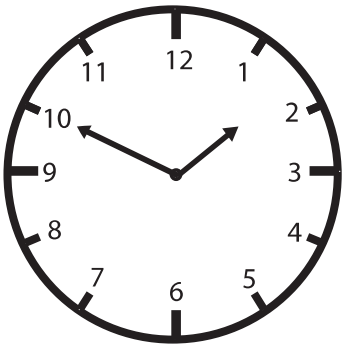

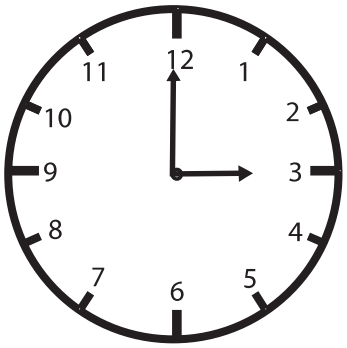

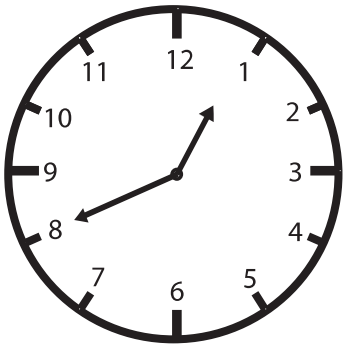

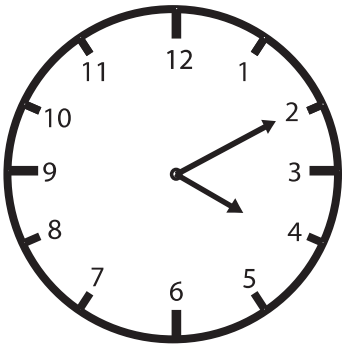

education.com Copyright © 2010-2011 by Education.com

1st Grade

Math

Time

a.m. Or p.m.

a.m. means "before midday" (12 o'clock at night to 12 o'clock noon).
p.m. means "after midday" (12 o'clock noon to 12 o'clock at night).
Read the sentences and write whether the events happened in the a.m. or p.m. See the example.

		Answer
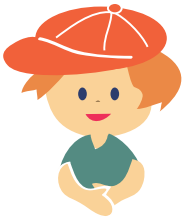	Tylor goes to school at 7 o'clock every morning.	a.m.
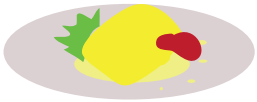	At 9 o'clock. Neil fried scramble eggs for his breakfast.	
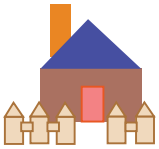	We come back from school in the afternoon.	
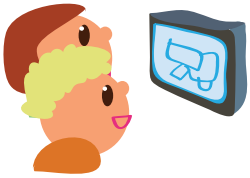	We watch television after dinner every day.	
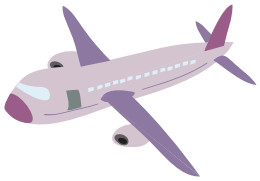	The plane will take off before noon.	
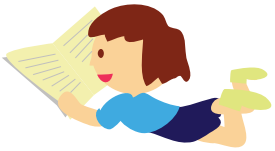	I love bedtime stories.	
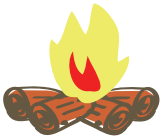	What about a campfire?	

education.com Copyright © 2010-2011 by Education.com

The Penny

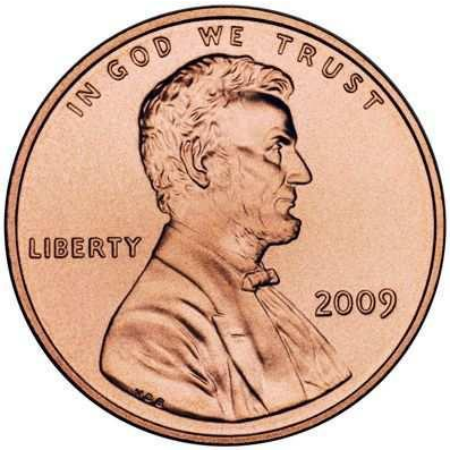

The penny is called 1¢, 1 cent, or one cent. Abraham Lincoln was our 16th President and he is on the front of the penny.

Trace the word below.

penny penny penny

Count and add up all of the coins.

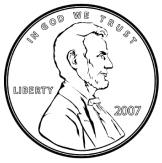

= _____¢

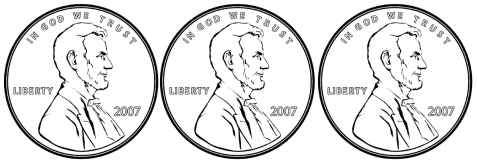

= _____¢

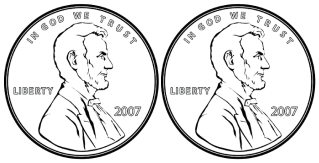

= _____¢

Color the penny.

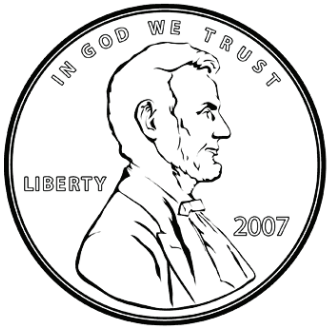

front

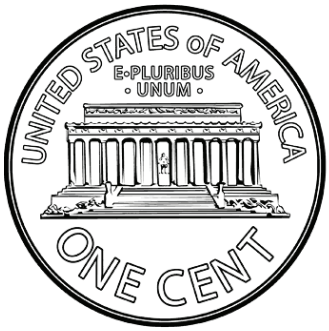

back

education.com Copyright © 2010-2011 by Education.com

The Dime

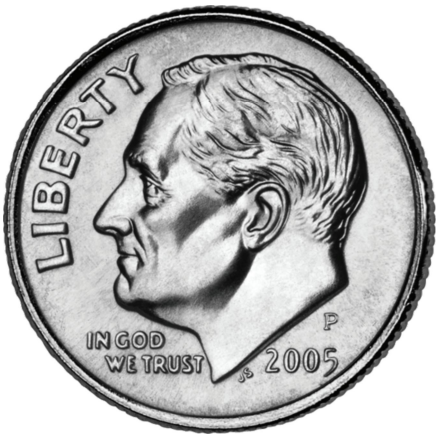

The dime is called 10¢, 10 cents, or ten cents. Franklin Roosevelt was our 32nd President and he is on the front of the dime.

Trace the word below.

dime dime dime

Count and add up all of the coins.

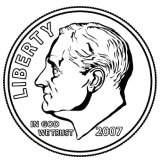

= _____¢

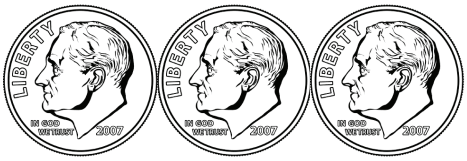

= _____¢

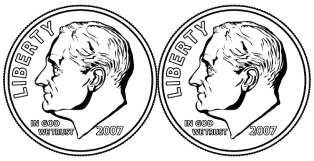

= _____¢

Color the dime.

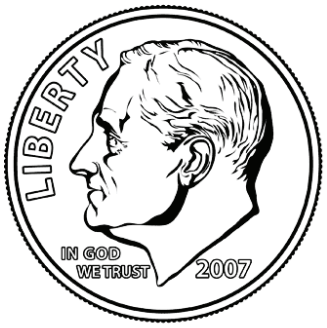

front

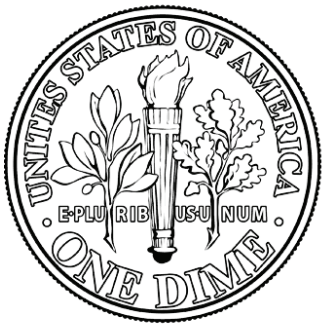

back

education.com Copyright © 2010-2011 by Education.com

The Nickel

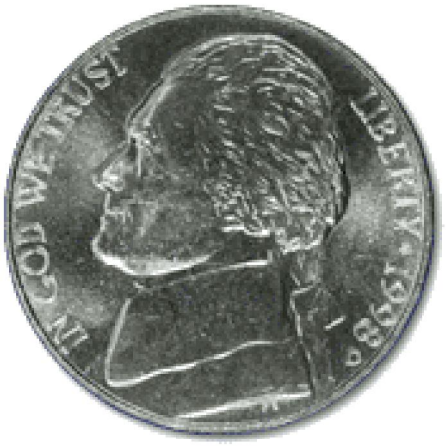

The nickel is called 5¢, 5 cents, or five cents. Thomas Jefferson was our 3rd President and he is on the front of the nickel.

Trace the words below.

nickel nickel nickel

Count and add up all of the coins.

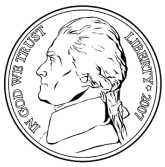

= _____ ¢

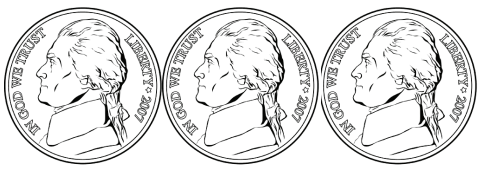

= _____ ¢

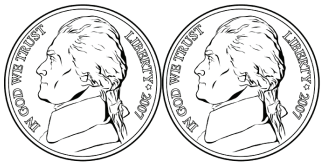

= _____ ¢

Color the nickel.

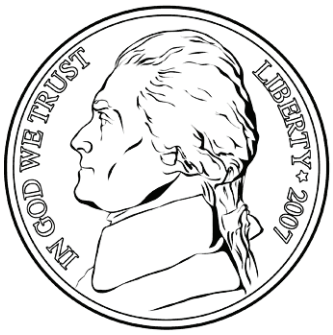

front

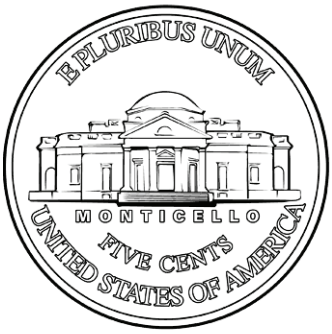

back

education.com Copyright © 2010-2011 by Education.com