31	54	34	45
39	12	53	23

How many numbers are there that are smaller than 39?

Question 5:

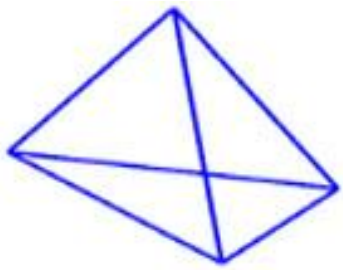

How many triangles are there in the following figure?

Question 6:

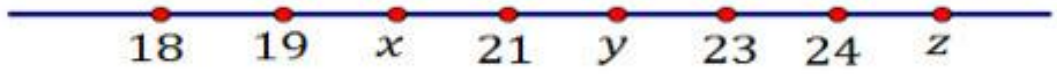

Find the sum x + y + z

Question 7:

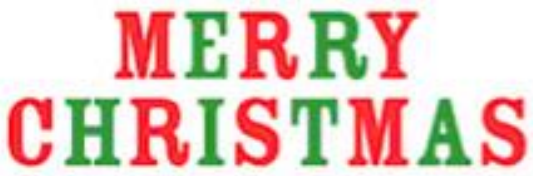

How many different letters are there in the following word?

Question 8: Mary had twenty nine eggs. She used some of them for five birthday cakes so that only nineteen were left. How many eggs did she use?

Question 9: Find the suitable number in the following blank.

37 + 62 = ... + 59

hoc360.net

Question 10:

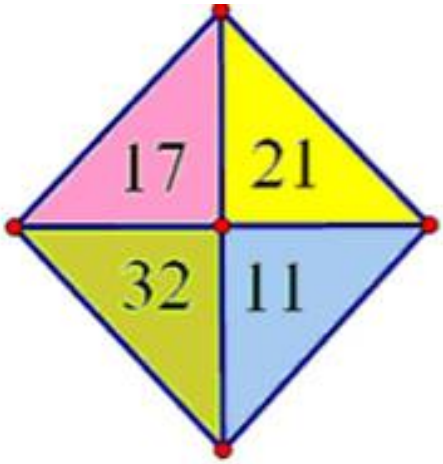

Find the sum of these numbers.

Đáp án

Exam number 1: Arrangement

(3) < (19) < (12) < (13) < (11) < (17) < (8) < (5) < (4) < (14) < (6) < (10) < (20) < (18) < (7) < (15) < (9) < (1) < (16) < (2)

Exam number 2:

1: a

2: a

3: a

4: d

5: d

6: b

7: b

8: b

9: c

10: c

hoc360.net

Exam number 3: Fill in the blank with the suitable number

1: 8

2: 41

3: 20

4: 4

5: 8

6: 67

7: 10

8: 10

9: 40

10: 81

hoc360.net